Number Line Sequences (D)

Fill in the missing numbers on each number line.

1.

			56		35	28	21	14

Common difference: _____

2.

67	60			39	32	25	18	11	4

Common difference: _____

3.

93	88				68	63		53	48

Common difference: _____

4.

1		11	16				41	46

Common difference: _____

5.

	62	57				37	32	

Common difference: _____

6.

55	56		58	59	60		62	63

Common difference: _____

7.

		35	40		50	55		

Common difference: _____

8.

64	59				39			19

Common difference: _____

Number Line Sequences (D) Answers

Fill in the missing numbers on each number line.

1. 77 70 63 56 49 42 35 28 21 14

Common difference: -7

2. 67 60 53 46 39 32 25 18 11 4

Common difference: -7

3. 93 88 83 78 73 68 63 58 53 48

Common difference: -5

4. 1 6 11 16 21 26 31 36 41 46

Common difference: 5

5. 67 62 57 52 47 42 37 32 27 22

Common difference: -5

6. 55 56 57 58 59 60 61 62 63 64

Common difference: 1

7. 25 30 35 40 45 50 55 60 65 70

Common difference: 5

8. 64 59 54 49 44 39 34 29 24 19

Common difference: -5