Number Line Sequences (F)

Fill in the missing numbers on each number line.

1. 100 92 84 76 60 52 44 36

Common difference: _____

2. 38 40 46 52 54

Common difference: _____

3. 81 72 54 36 27 9

Common difference: _____

4. 27 55 69

Common difference: _____

5. 26 33 40 47 54 61 68 75

Common difference: _____

6. 30 37 44 65 86 93

Common difference: _____

7. 73 82 91 94

Common difference: _____

8. 80 72 64 40 24

Common difference: _____

Number Line Sequences (F) Answers

Fill in the missing numbers on each number line.

1. 100 92 84 76 **68** 60 52 44 36 **28**

   Common difference: **-8**

2. **36** 38 40 **42** **44** 46 **48** **50** 52 54

   Common difference: **2**

3. **90** 81 72 **63** 54 **45** 36 27 **18** 9

   Common difference: **-9**

4. **6** **13** **20** 27 **34** **41** **48** 55 **62** 69

   Common difference: **7**

5. **19** 26 33 40 47 54 61 68 75 **82**

   Common difference: **7**

6. 30 37 44 **51** **58** 65 **72** **79** 86 93

   Common difference: **7**

7. **67** **70** 73 **76** **79** 82 **85** **88** 91 94

   Common difference: **3**

8. **88** 80 72 64 **56** **48** 40 **32** 24 **16**

   Common difference: **-8**