Number Line Sequences (F)

Fill in the missing numbers on each number line.

1. 100 92 84 76 60 52 44 36

Common difference: _____

2. 38 40 46 52 54

Common difference: _____

3. 81 72 54 36 27 9

Common difference: _____

4. 27 55 69

Common difference: _____

5. 26 33 40 47 54 61 68 75

Common difference: _____

6. 30 37 44 65 86 93

Common difference: _____

7. 73 82 91 94

Common difference: _____

8. 80 72 64 40 24

Common difference: _____