# Number Line Sequences (G)

Fill in the missing numbers on each number line.

1. 82 75 68 61 54 47 26 19

Common difference: _____

2. 47 41 39

Common difference: _____

3. 94 88 85 76 67

Common difference: _____

4. 88 90 94 98 100

Common difference: _____

5. 77 81 83 89

Common difference: _____

6. 11 20 29 38 65 74 83 92

Common difference: _____

7. 48 54 57 63

Common difference: _____

8. 34 38 44 48 52

Common difference: _____

# Number Line Sequences (G) Answers

Fill in the missing numbers on each number line.

1. 82 75 68 61 54 47 40 33 26 19

Common difference: -7

2. 51 49 47 45 43 41 39 37 35 33

Common difference: -2

3. 94 91 88 85 82 79 76 73 70 67

Common difference: -3

4. 82 84 86 88 90 92 94 96 98 100

Common difference: 2

5. 75 77 79 81 83 85 87 89 91 93

Common difference: 2

6. 11 20 29 38 47 56 65 74 83 92

Common difference: 9

7. 42 45 48 51 54 57 60 63 66 69

Common difference: 3

8. 34 36 38 40 42 44 46 48 50 52

Common difference: 2