Placing Numbers on Number Lines (B)

Name: _____ Date: _____ Score: _____

Draw a star at the place on the number line where you would find each number.

2000

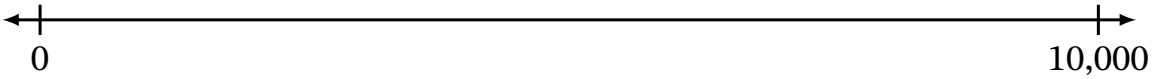

10,000

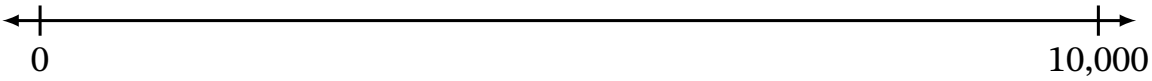

8000

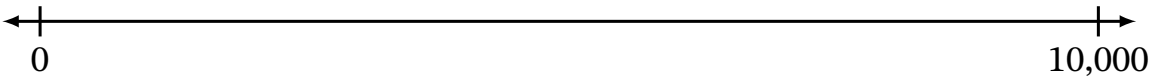

7000

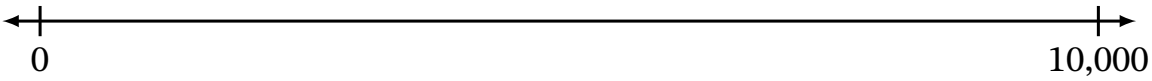

0

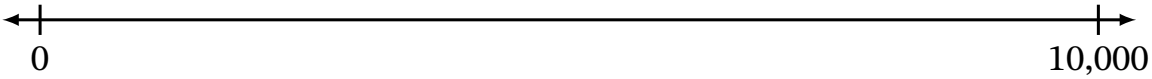

5000

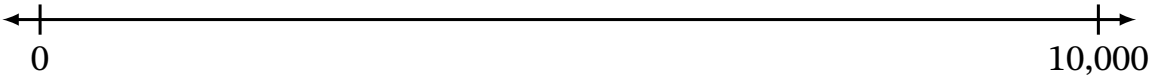

3000

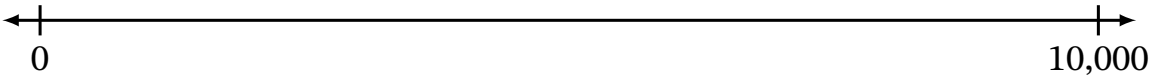

9000

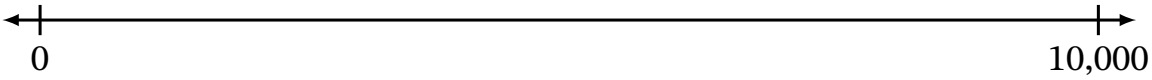

4000

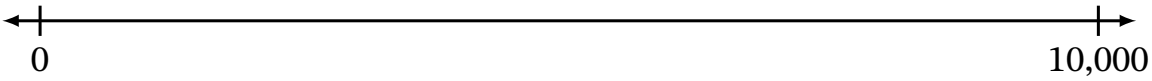

6000

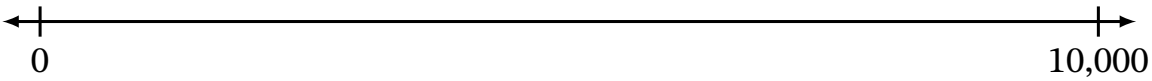

Placing Numbers on Number Lines (B) Answers

Name: _____ Date: _____ Score: _____

Draw a star at the place on the number line where you would find each number.

2000

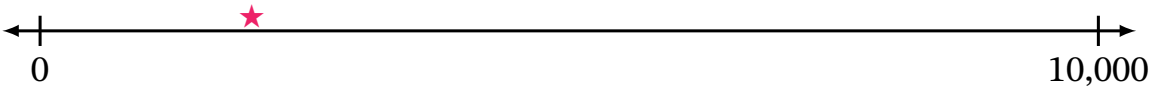

10,000

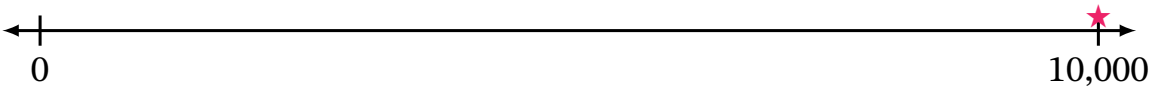

8000

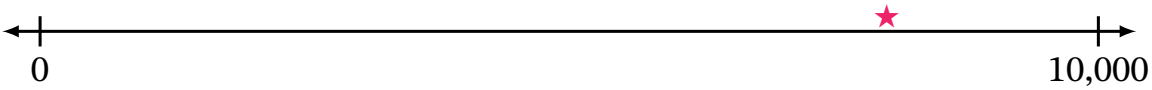

7000

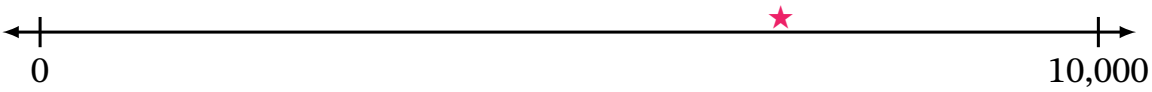

0

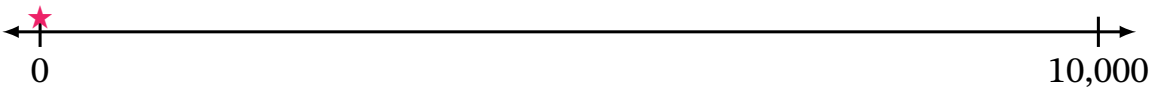

5000

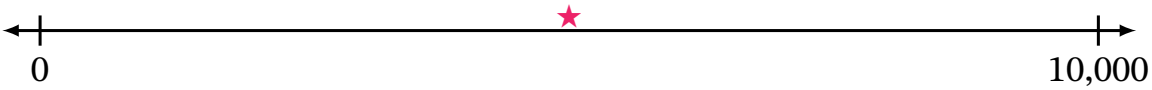

3000

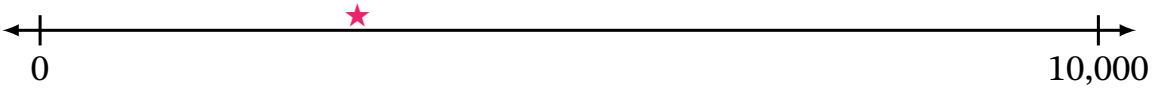

9000

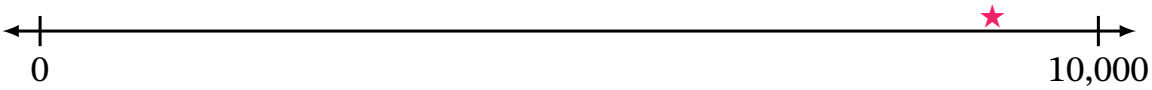

4000

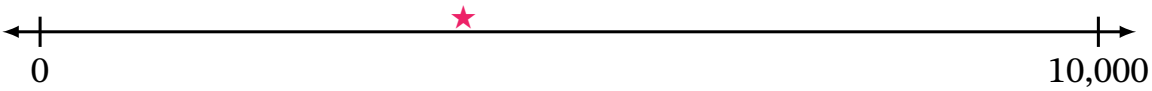

6000

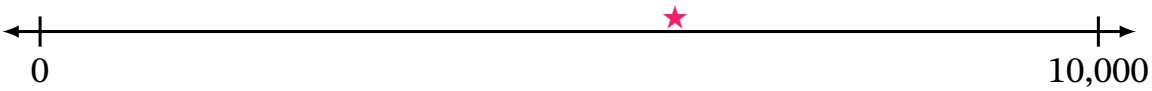