Placing Numbers on Number Lines (D)

Name: _____ Date: _____ Score: _____

Draw a star at the place on the number line where you would find each number.

2000

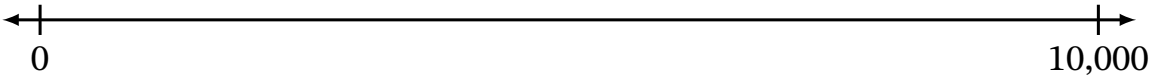

5000

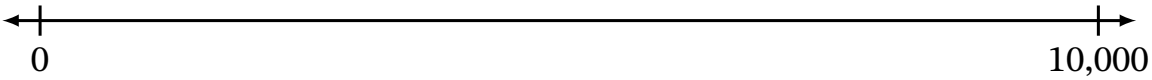

6000

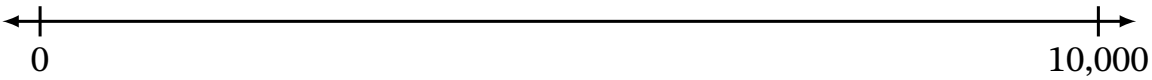

3000

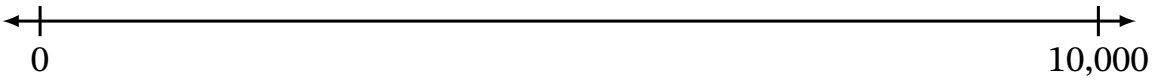

4000

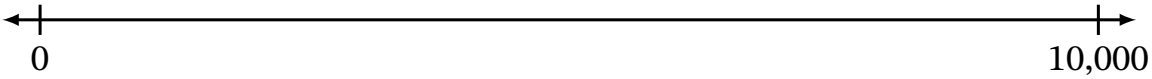

8000

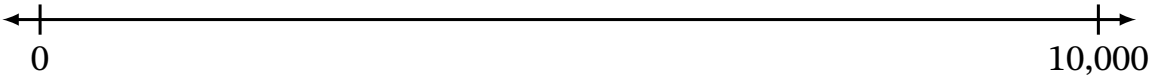

10,000

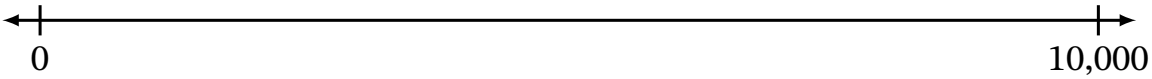

9000

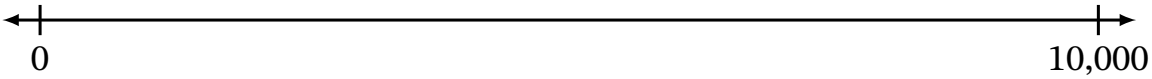

1000

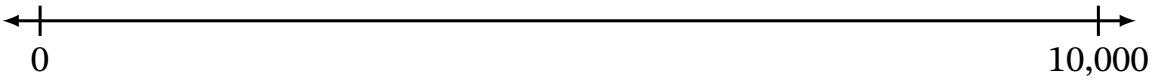

7000

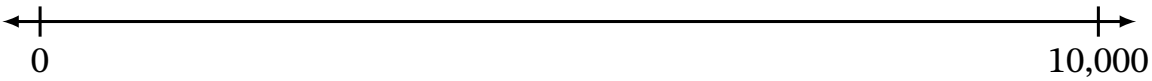

Placing Numbers on Number Lines (D) Answers

Name: _____ Date: _____ Score: _____

Draw a star at the place on the number line where you would find each number.

2000

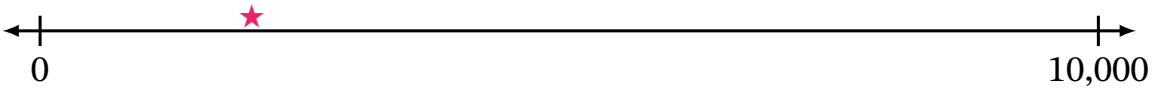

5000

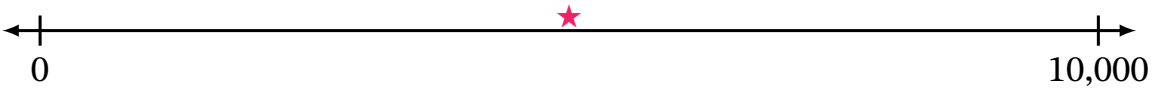

6000

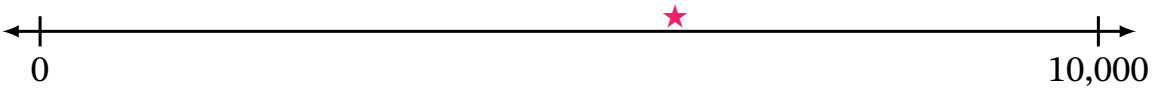

3000

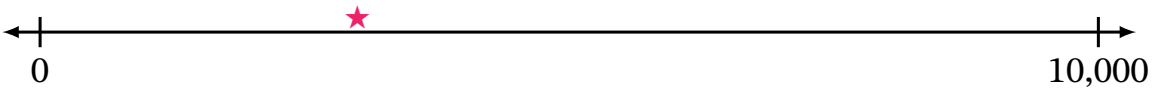

4000

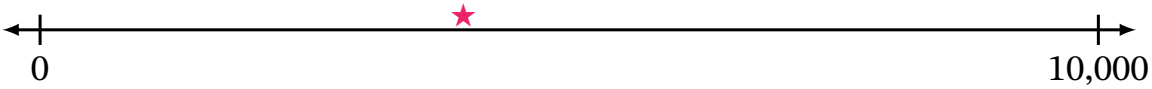

8000

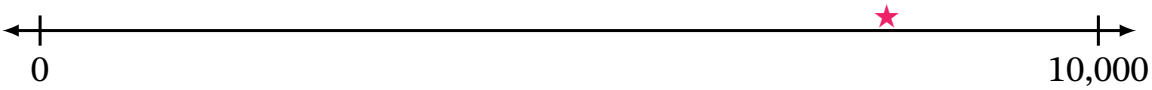

10,000

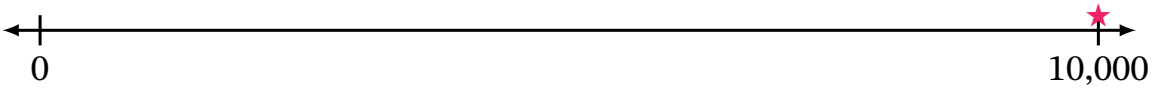

9000

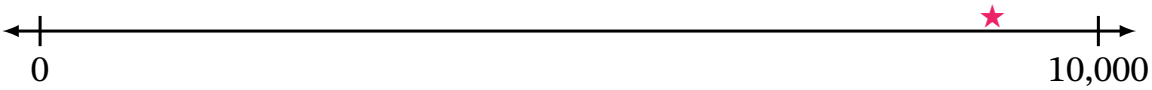

1000

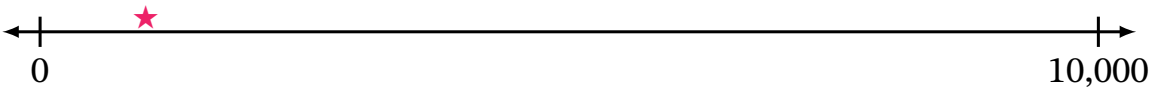

7000

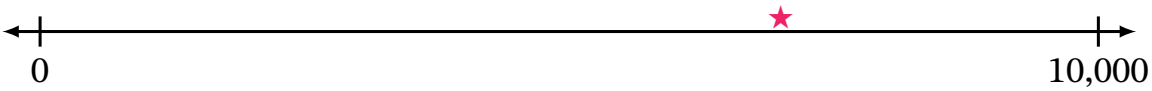