Placing Numbers on Number Lines (E)

Name: _____ Date: _____ Score: _____

Draw a star at the place on the number line where you would find each number.

6000

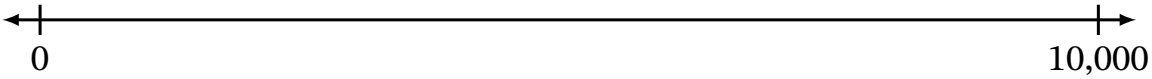

1000

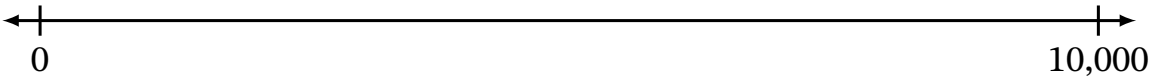

9000

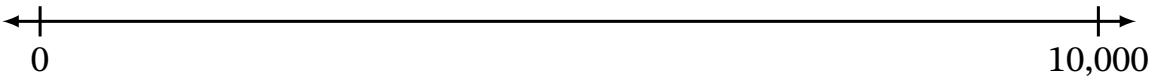

5000

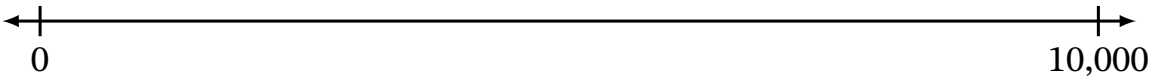

2000

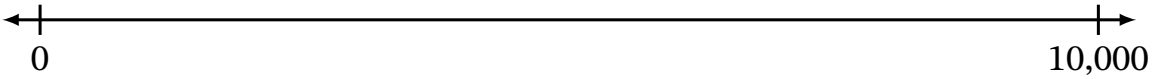

10,000

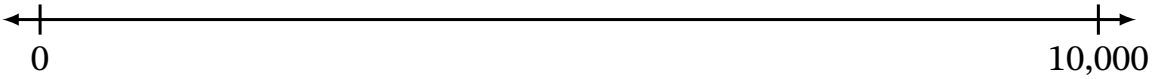

4000

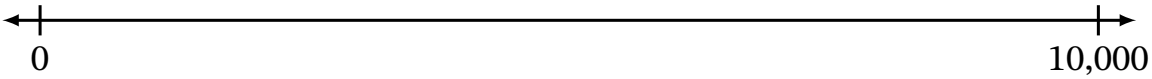

3000

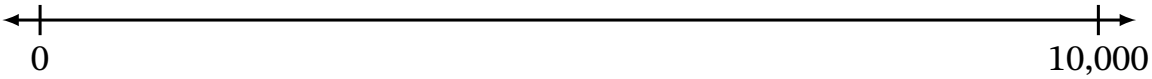

8000

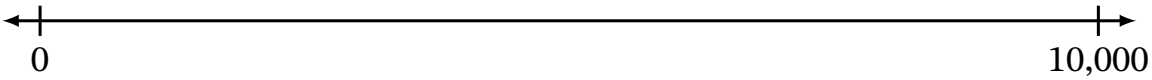

7000

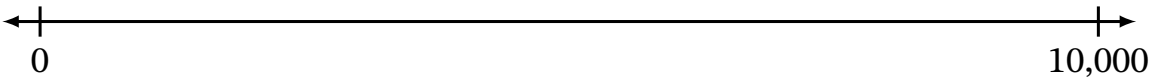

Placing Numbers on Number Lines (E) Answers

Name: _____ Date: _____ Score: _____

Draw a star at the place on the number line where you would find each number.

6000

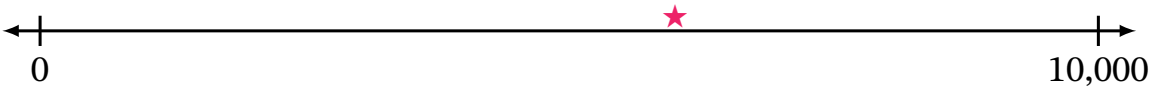

1000

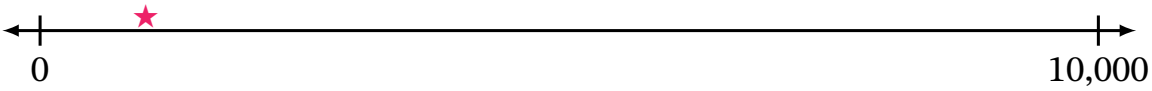

9000

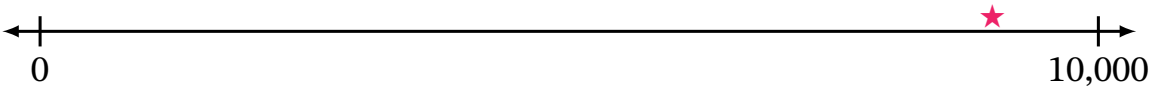

5000

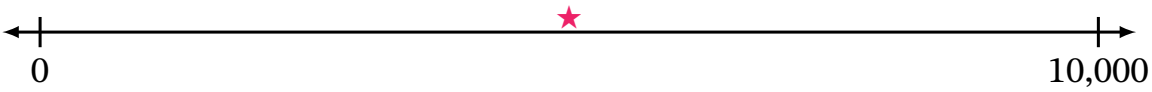

2000

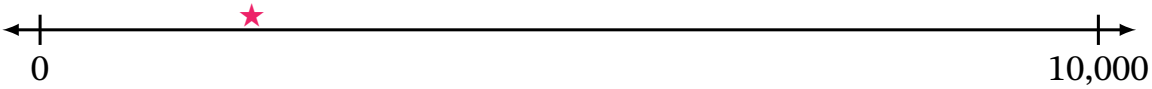

10,000

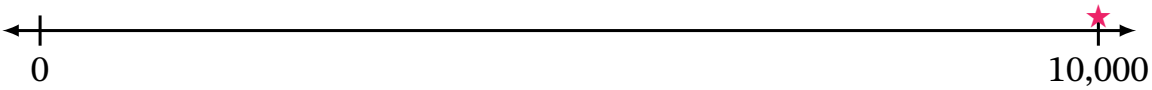

4000

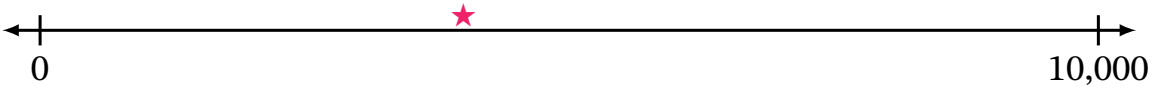

3000

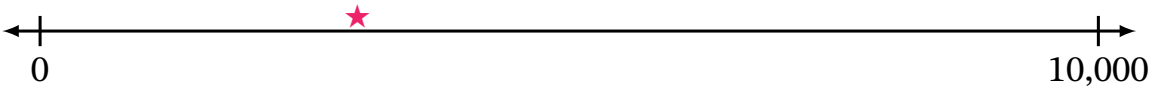

8000

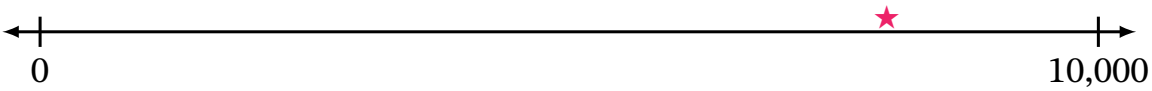

7000

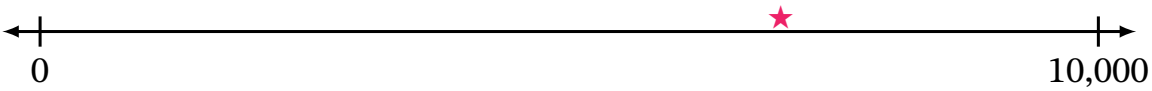