Placing Numbers on Number Lines (G)

Name: _____ Date: _____ Score: _____

Draw a star at the place on the number line where you would find each number.

9000

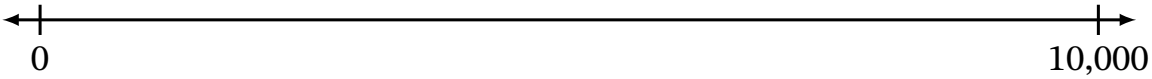

5000

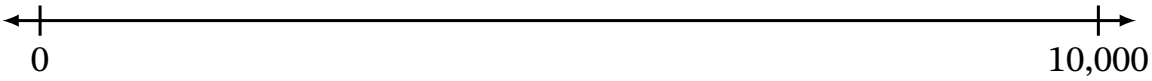

2000

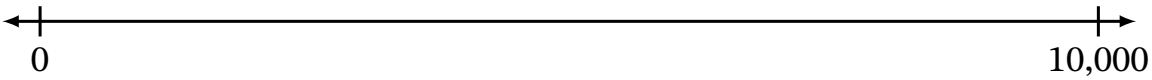

0

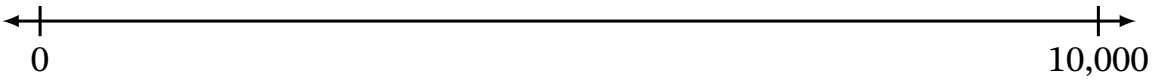

3000

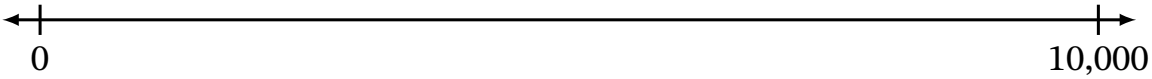

7000

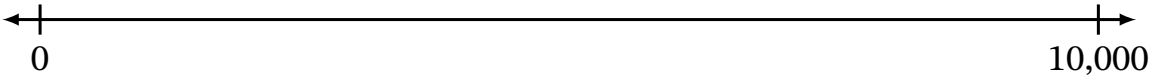

8000

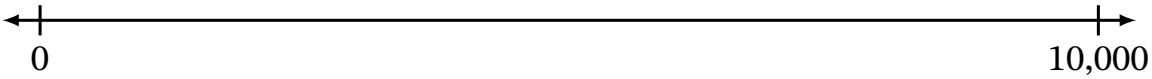

6000

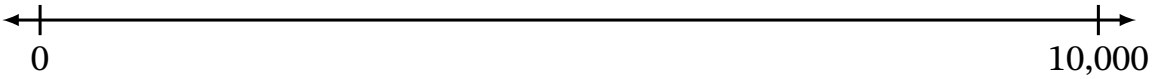

10,000

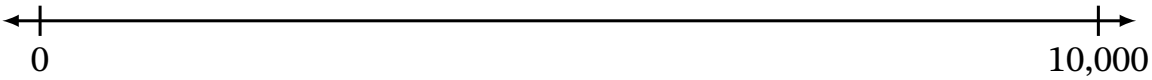

4000

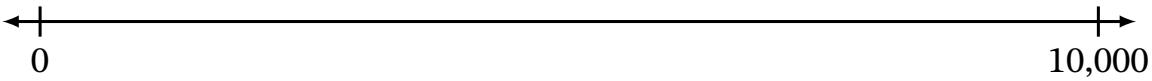

Placing Numbers on Number Lines (G) Answers

Name: _____ Date: _____ Score: _____

Draw a star at the place on the number line where you would find each number.

9000

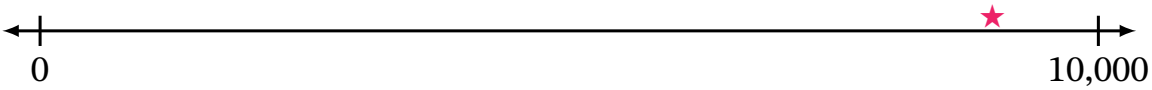

5000

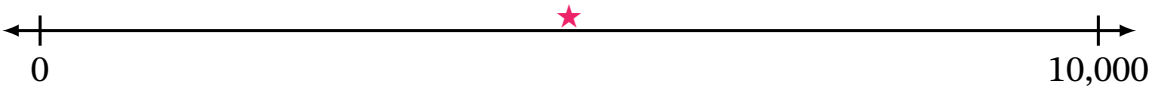

2000

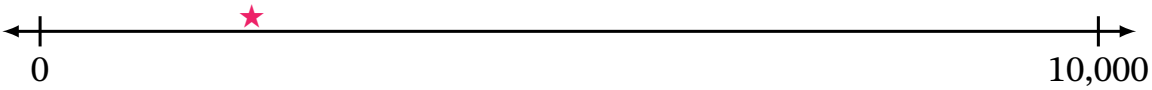

0

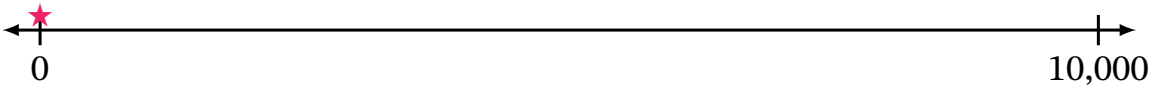

3000

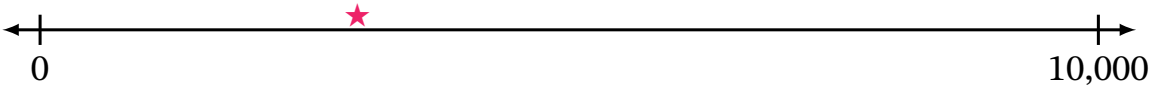

7000

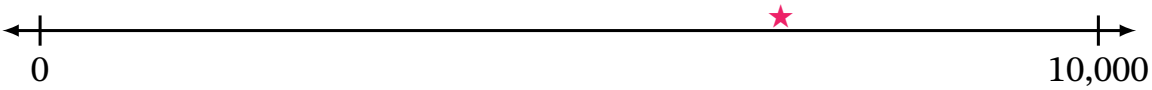

8000

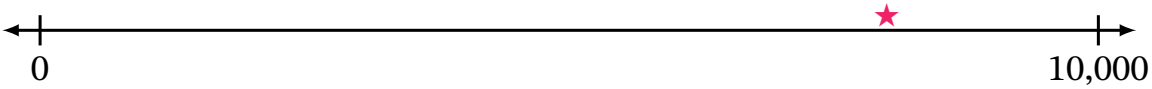

6000

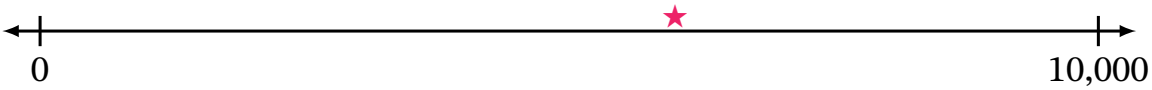

10,000

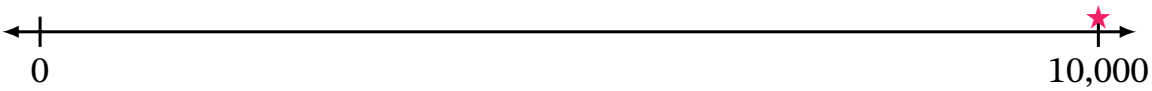

4000

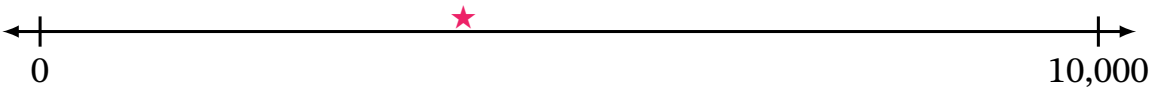