Placing Numbers on Number Lines (G)

Name: _____ Date: _____ Score: _____

Draw a star at the place on the number line where you would find each number.

50

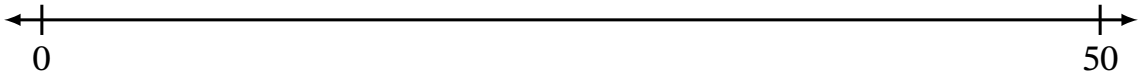

11

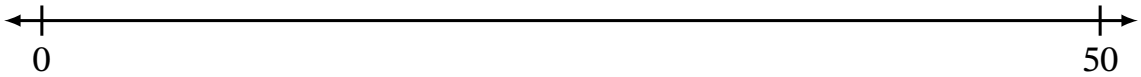

5

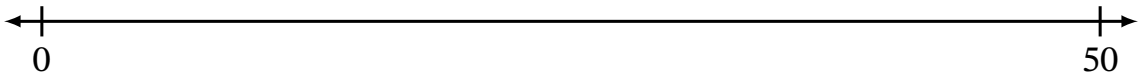

17

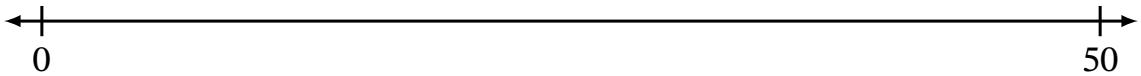

42

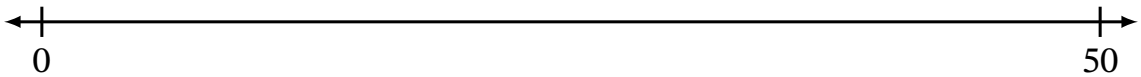

10

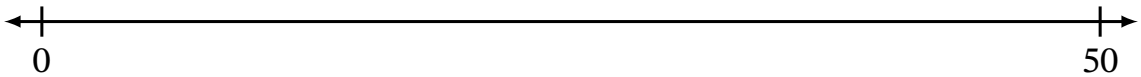

40

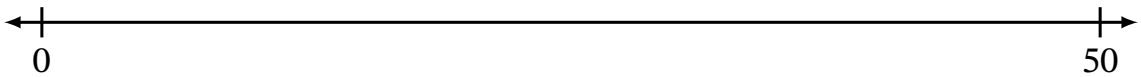

22

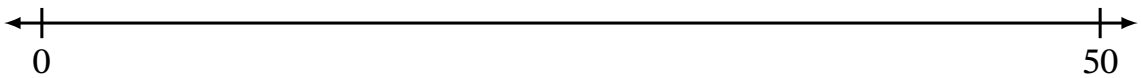

33

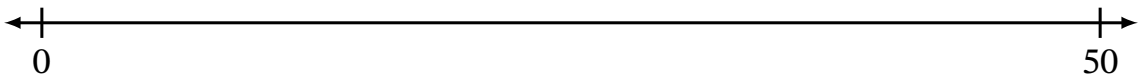

28

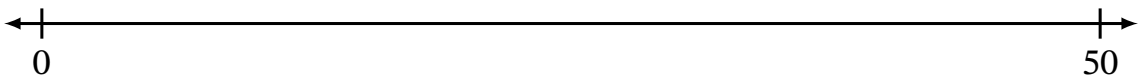

Placing Numbers on Number Lines (G) Answers

Name: _____ Date: _____ Score: _____

Draw a star at the place on the number line where you would find each number.

50

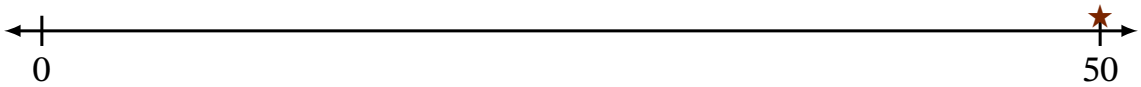

11

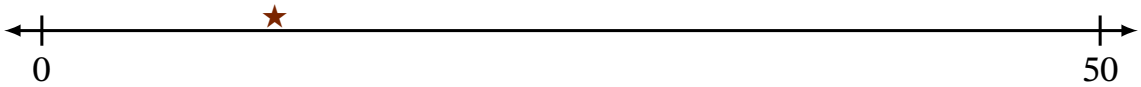

5

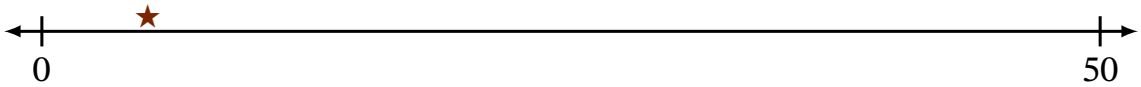

17

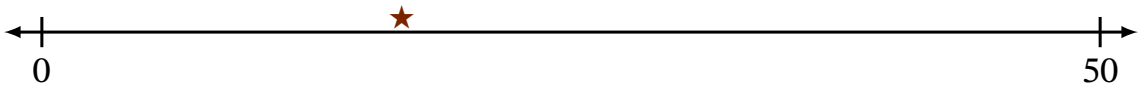

42

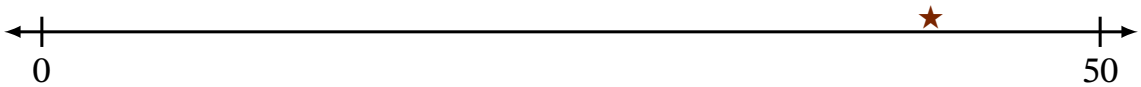

10

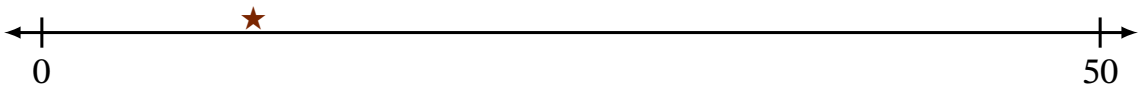

40

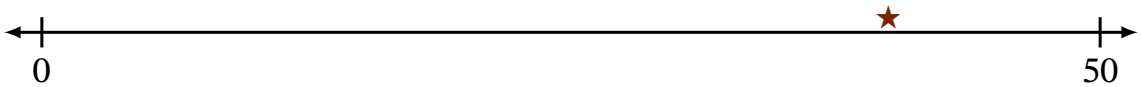

22

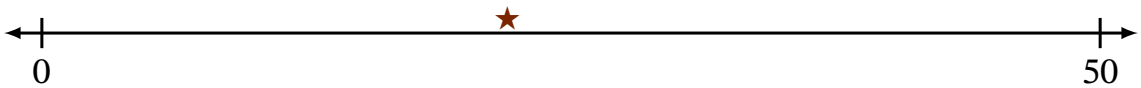

33

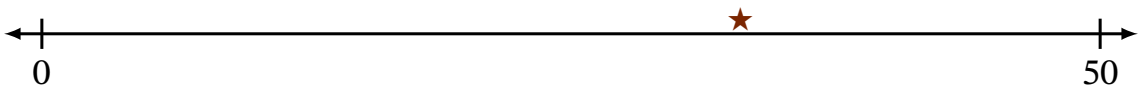

28

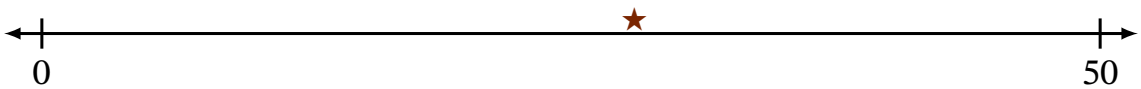