Placing Numbers on Number Lines (H)

Name: _____ Date: _____ Score: _____

Draw a star at the place on the number line where you would find each number.

23

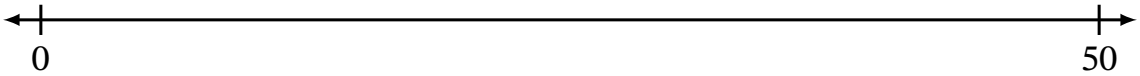

44

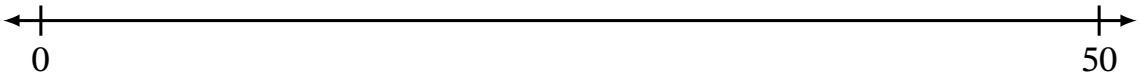

39

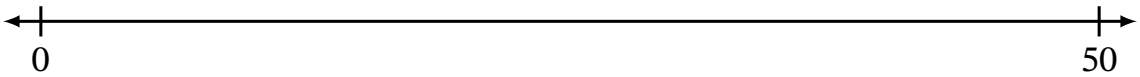

17

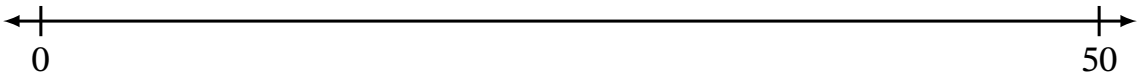

50

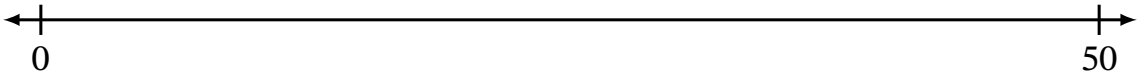

30

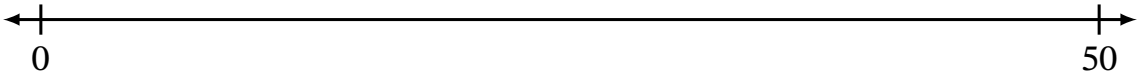

15

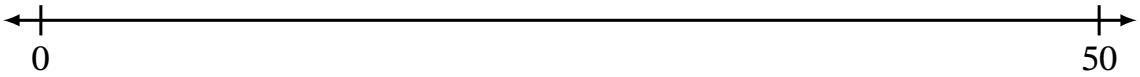

4

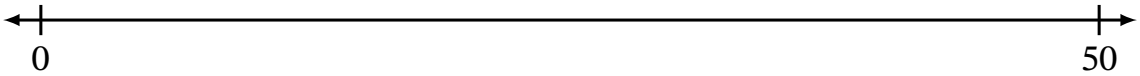

35

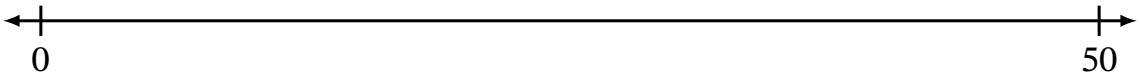

10

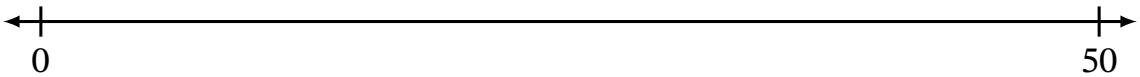

Placing Numbers on Number Lines (H) Answers

Name: _____ Date: _____ Score: _____

Draw a star at the place on the number line where you would find each number.

23

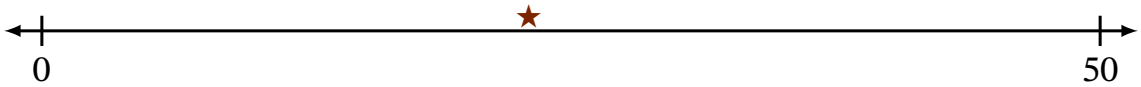

44

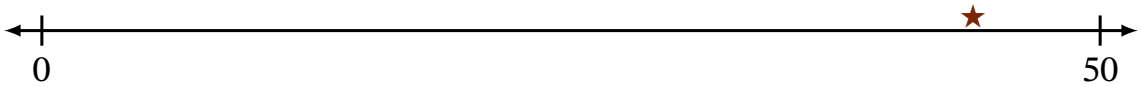

39

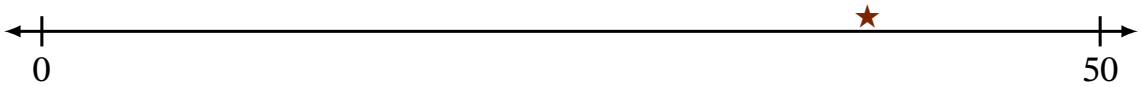

17

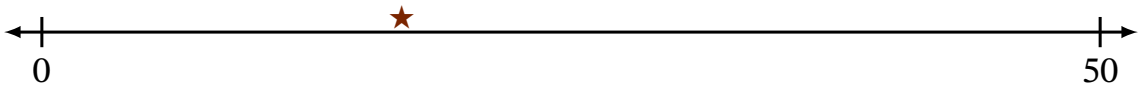

50

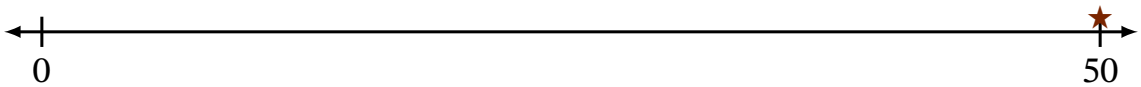

30

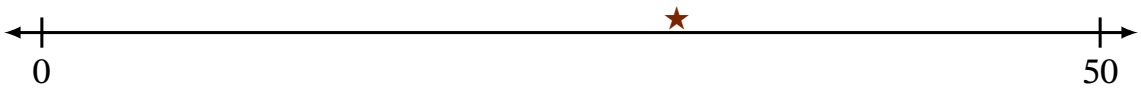

15

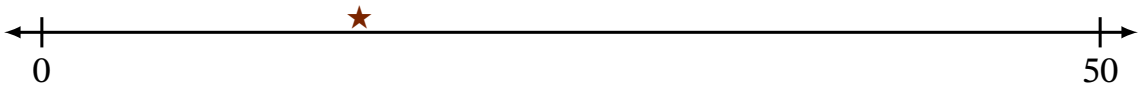

4

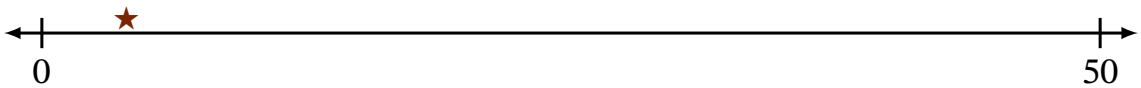

35

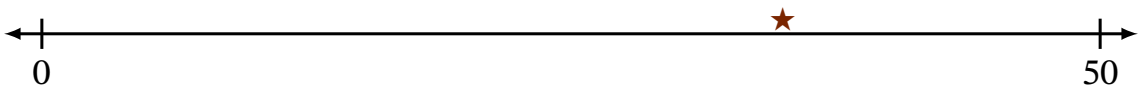

10

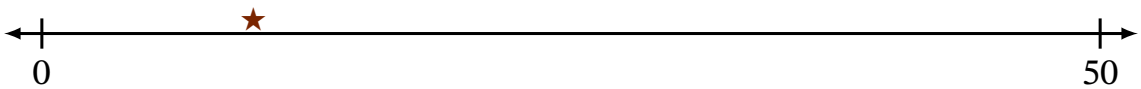