Placing Numbers on Number Lines (I)

Name: _____ Date: _____ Score: _____

Draw a star at the place on the number line where you would find each number.

22

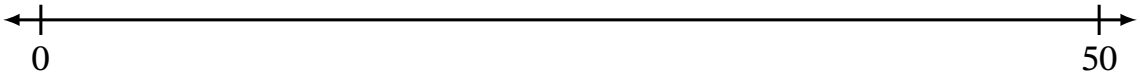

37

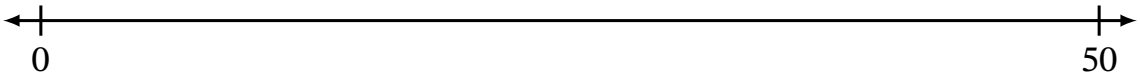

28

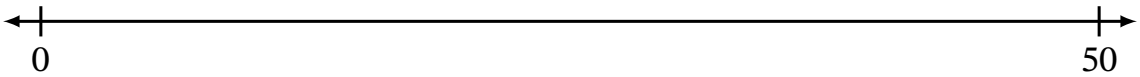

8

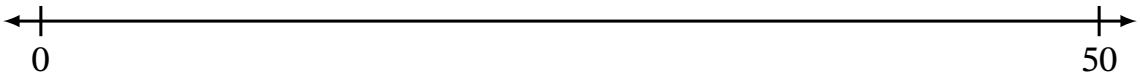

12

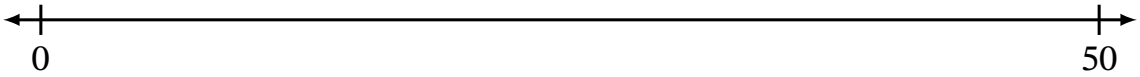

32

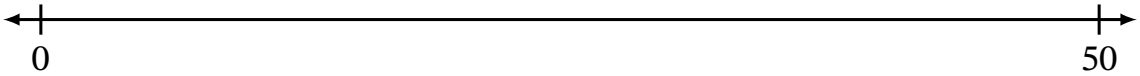

42

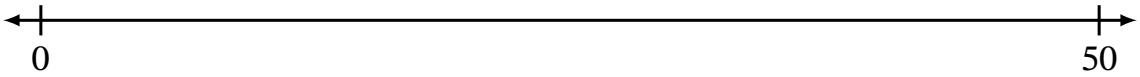

48

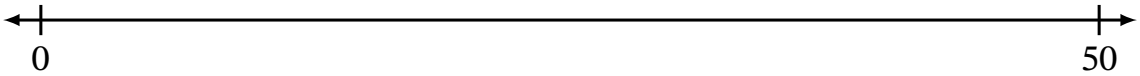

17

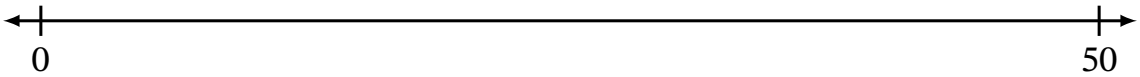

5

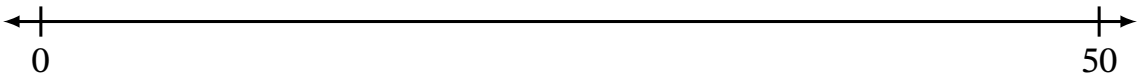

Placing Numbers on Number Lines (I) Answers

Name: _____ Date: _____ Score: _____

Draw a star at the place on the number line where you would find each number.

22

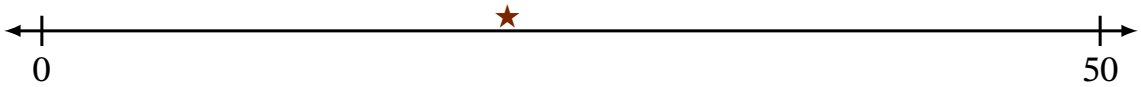

37

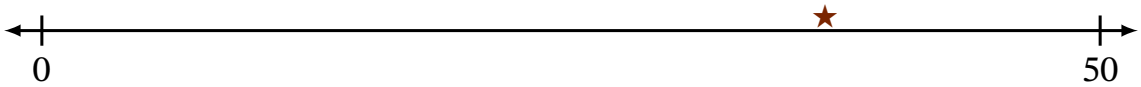

28

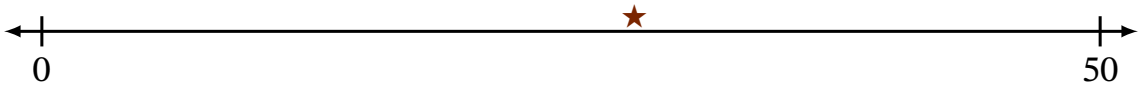

8

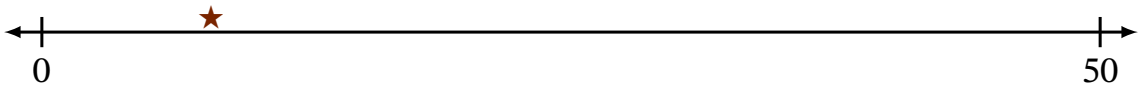

12

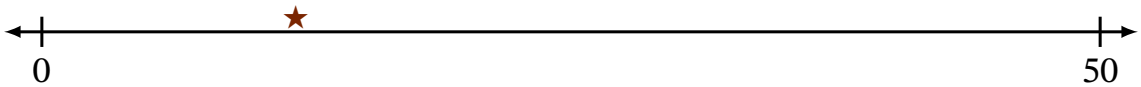

32

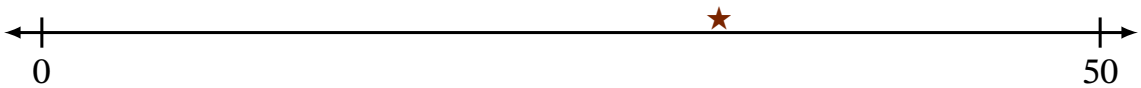

42

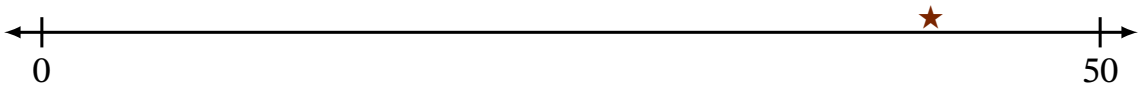

48

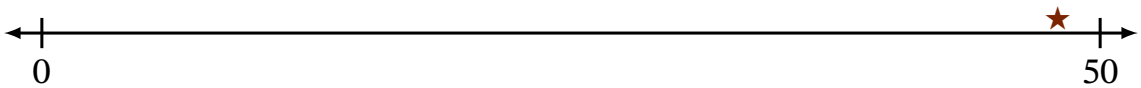

17

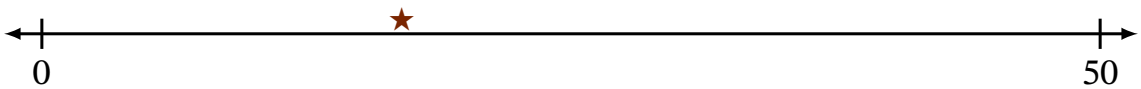

5

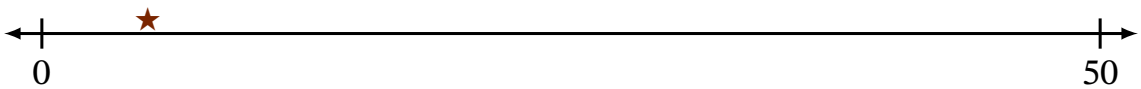