# Placing Numbers on Number Lines (B)

Name: _____ Date: _____ Score: _____

Draw a star at the place on the number line where you would find each number.

3

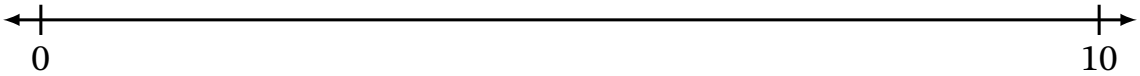


9

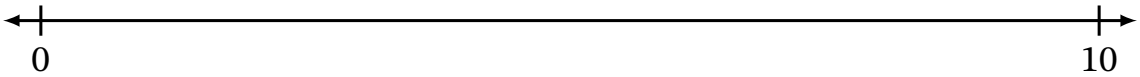


10

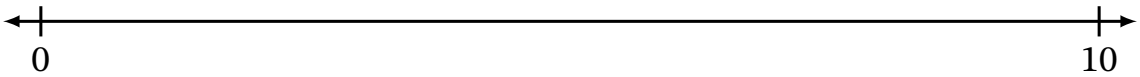


5

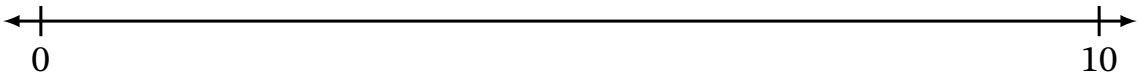


6

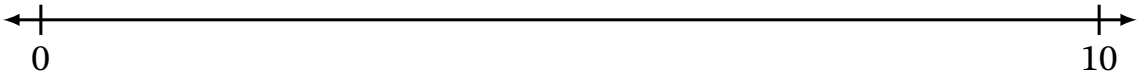


1

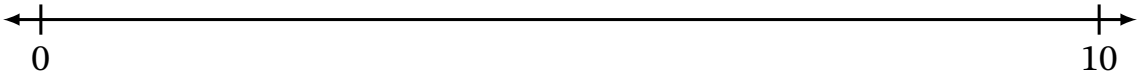


7

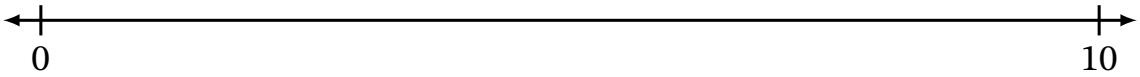


4

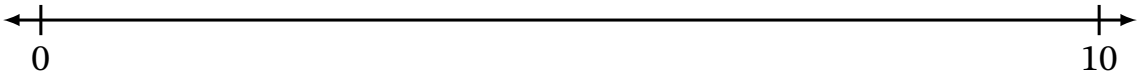


8

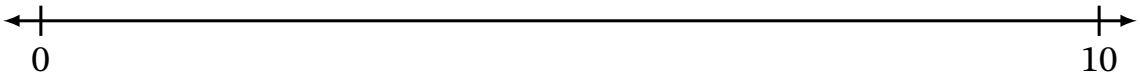


2

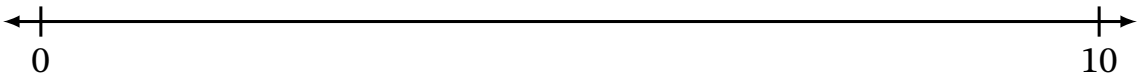

# Placing Numbers on Number Lines (B) Answers

Name: _____ Date: _____ Score: _____

Draw a star at the place on the number line where you would find each number.

3

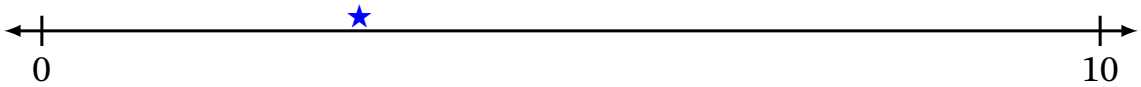


9

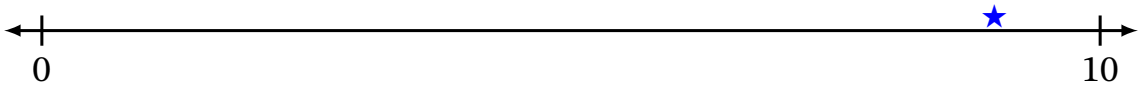


10

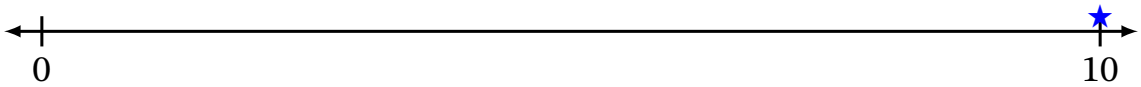


5

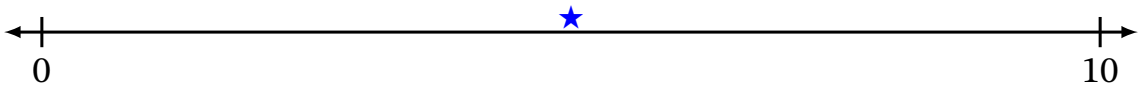


6

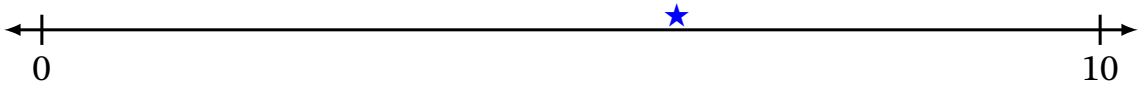


1

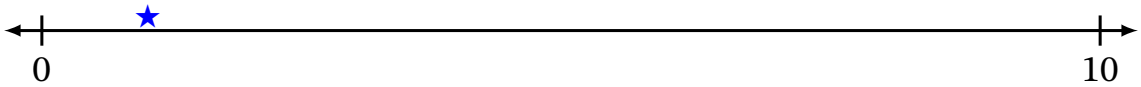


7

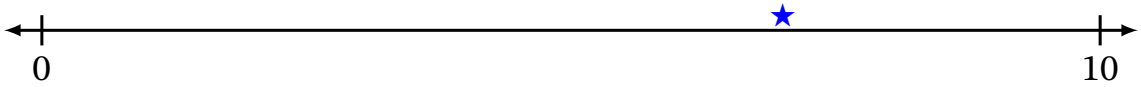


4

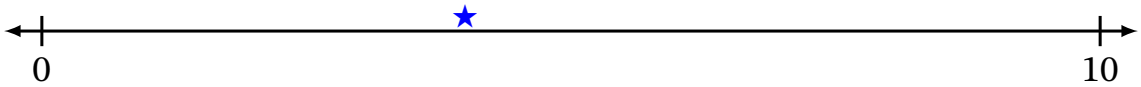


8

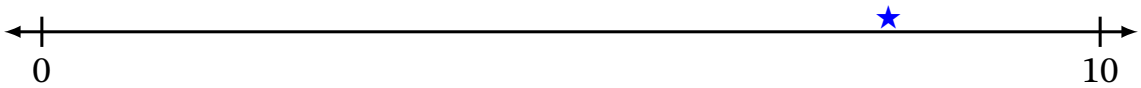


2

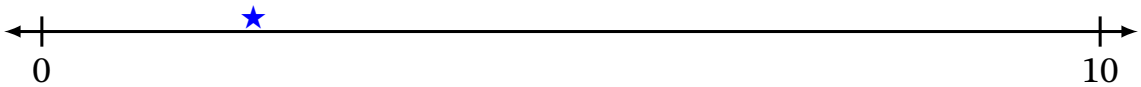