Placing Numbers on Number Lines (C)

Name: _____ Date: _____ Score: _____

Draw a star at the place on the number line where you would find each number.

3

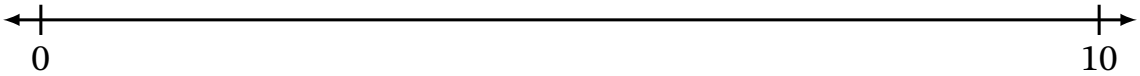

9

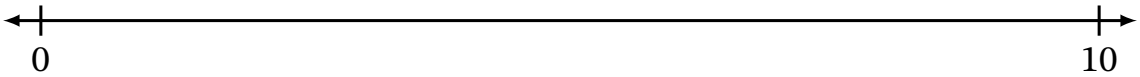

10

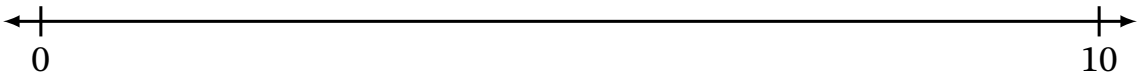

4

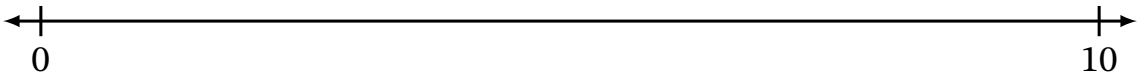

8

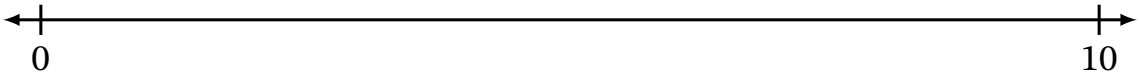

5

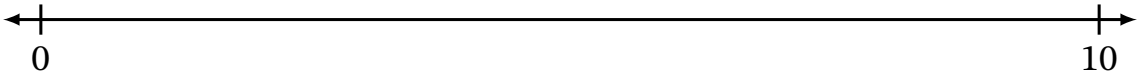

7

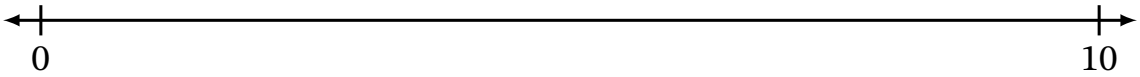

1

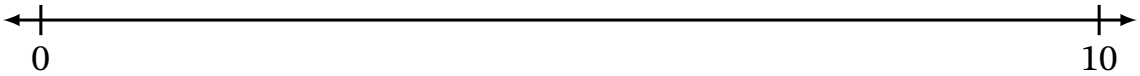

2

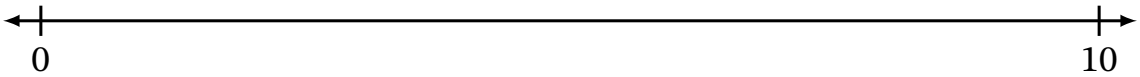

6

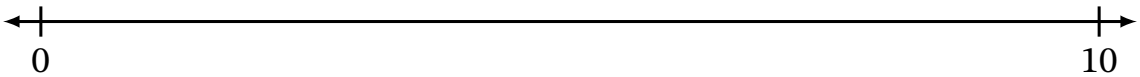

Placing Numbers on Number Lines (C) Answers

Name: _____ Date: _____ Score: _____

Draw a star at the place on the number line where you would find each number.

3

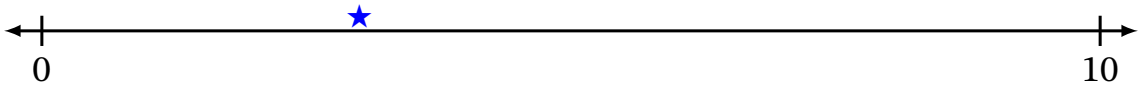

9

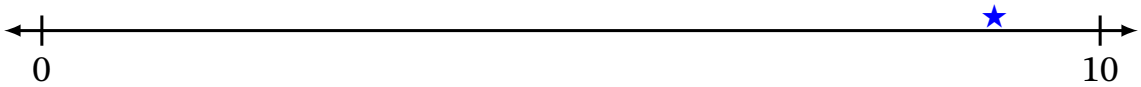

10

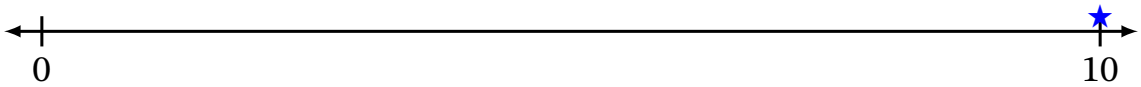

4

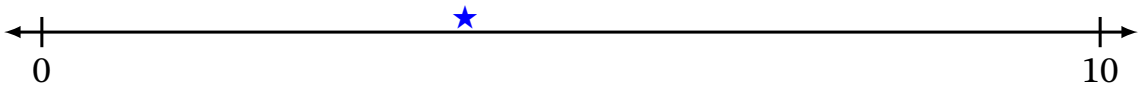

8

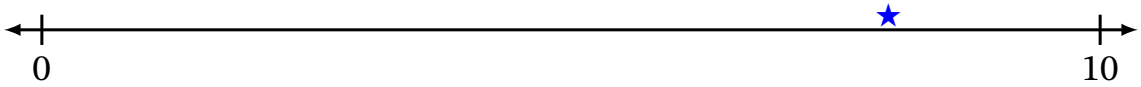

5

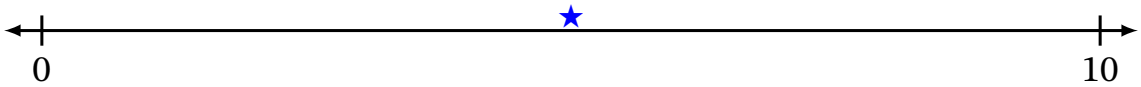

7

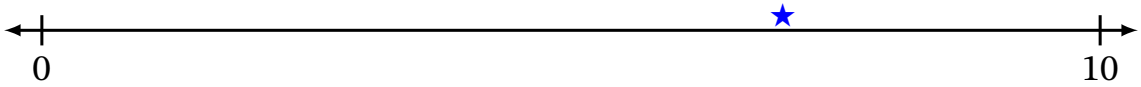

1

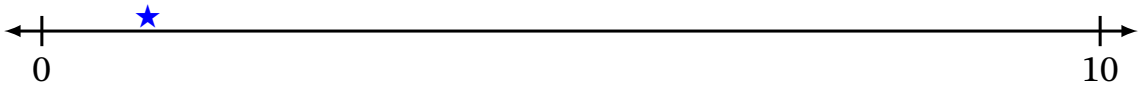

2

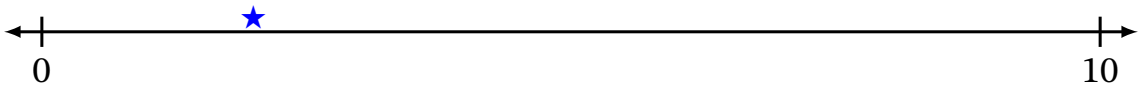

6

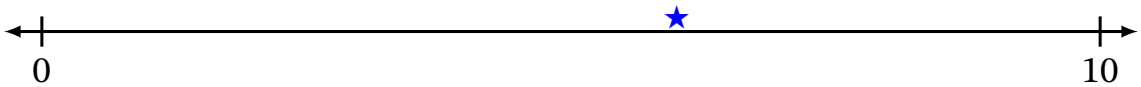