Placing Numbers on Number Lines (D)

Name: _____ Date: _____ Score: _____

Draw a star at the place on the number line where you would find each number.

9

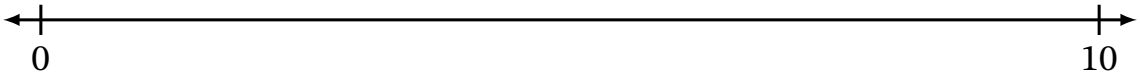

3

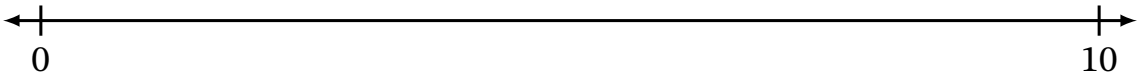

1

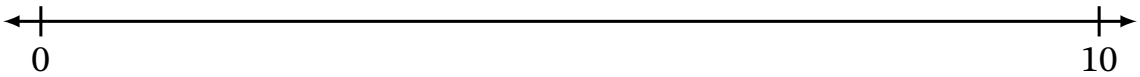

10

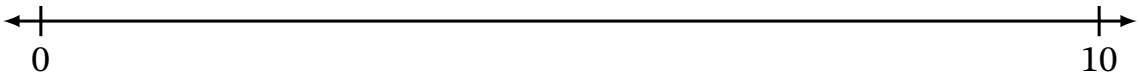

2

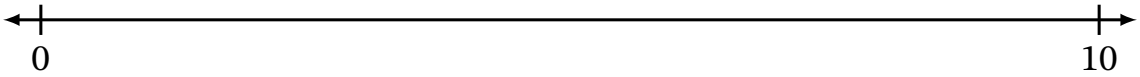

6

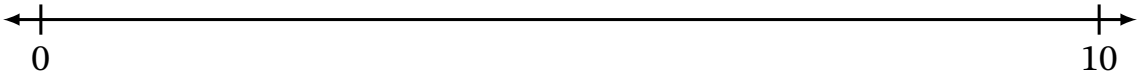

7

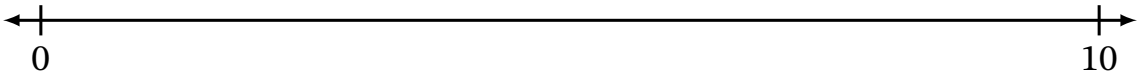

5

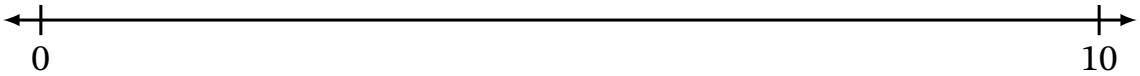

8

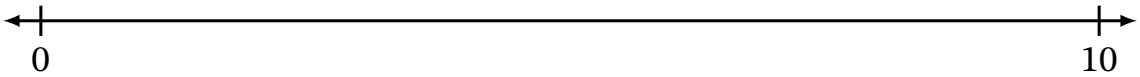

4

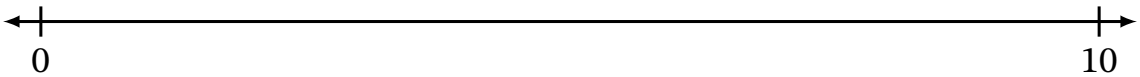