Placing Numbers on Number Lines (H)

Name: _____ Date: _____ Score: _____

Draw a star at the place on the number line where you would find each number.

6
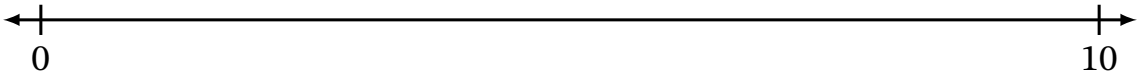

7
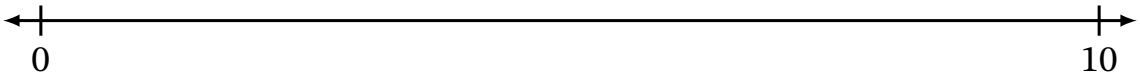

9
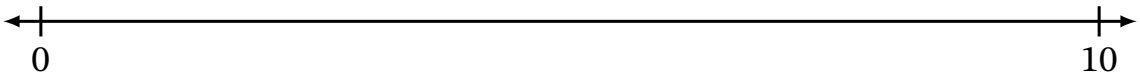

10
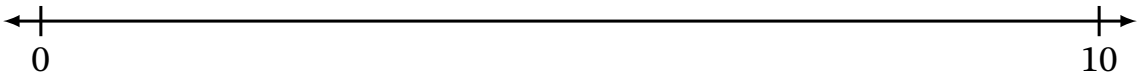

0
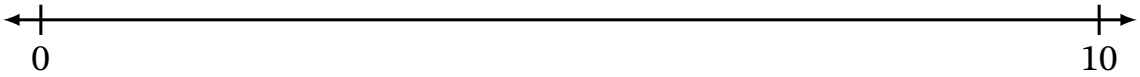

5
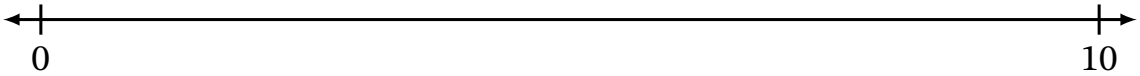

2
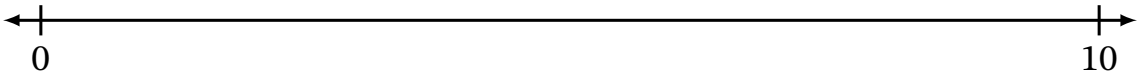

4
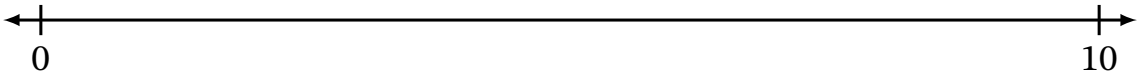

8
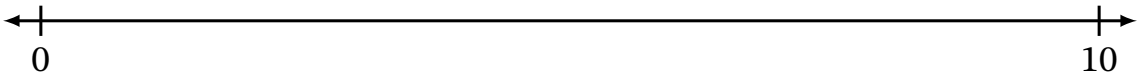

3
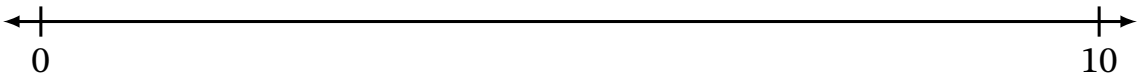

Placing Numbers on Number Lines (H) Answers

Name: _____ Date: _____ Score: _____

Draw a star at the place on the number line where you would find each number.

6

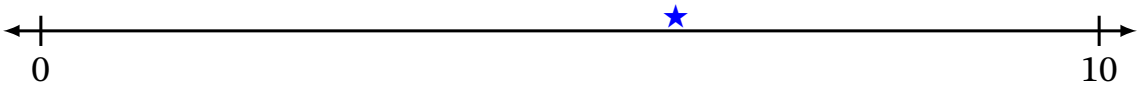

7

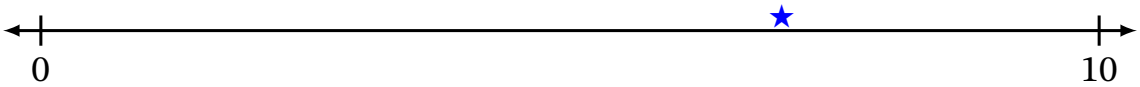

9

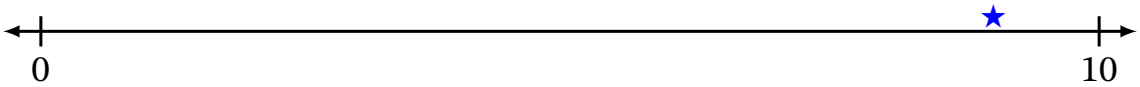

10

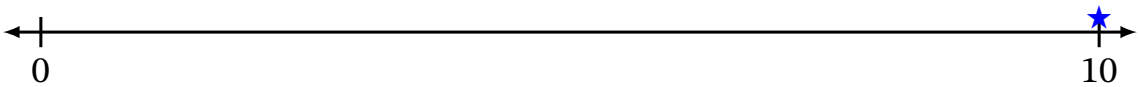

0

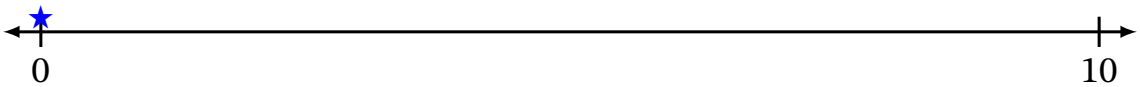

5

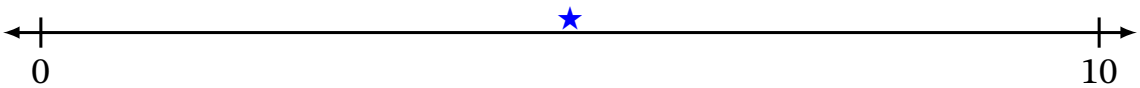

2

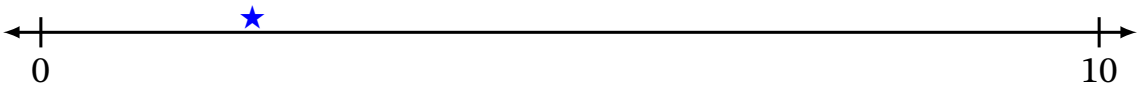

4

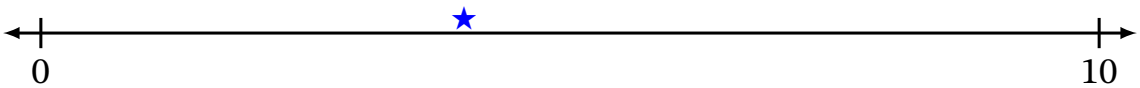

8

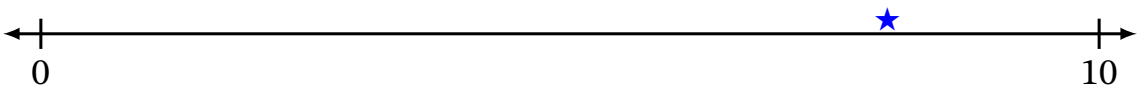

3

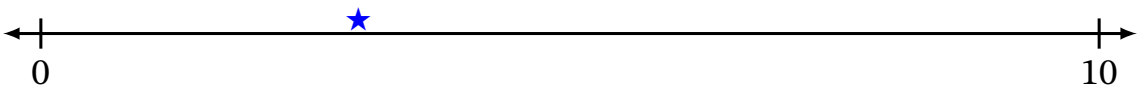