Placing Numbers on Number Lines (I)

Name: _____ Date: _____ Score: _____

Draw a star at the place on the number line where you would find each number.

4

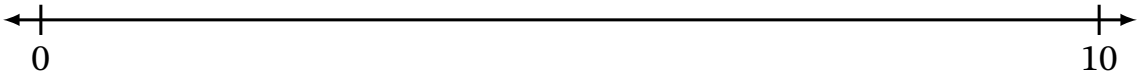

5

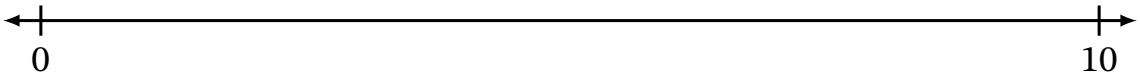

2

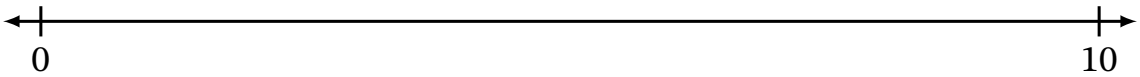

9

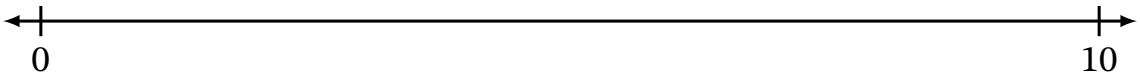

0

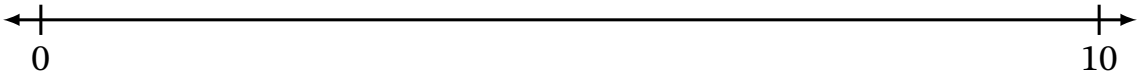

6

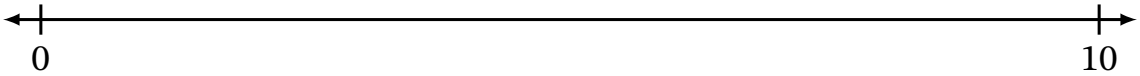

10

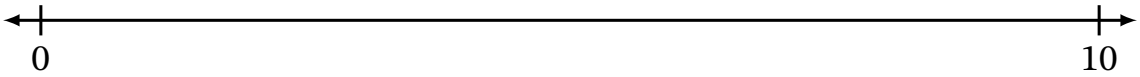

3

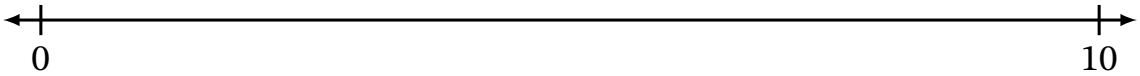

8

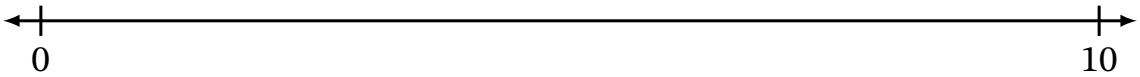

7

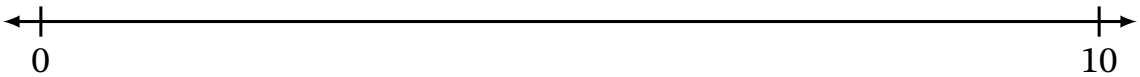

Placing Numbers on Number Lines (I) Answers

Name: _____ Date: _____ Score: _____

Draw a star at the place on the number line where you would find each number.

4

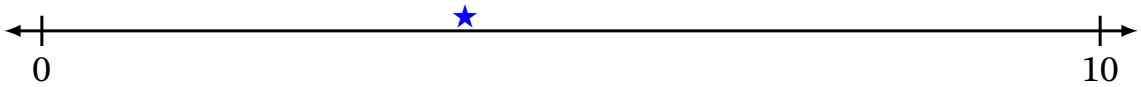

5

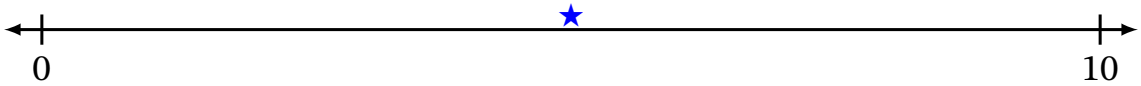

2

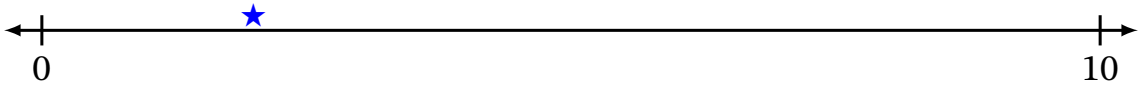

9

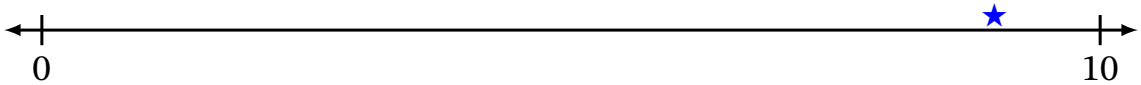

0

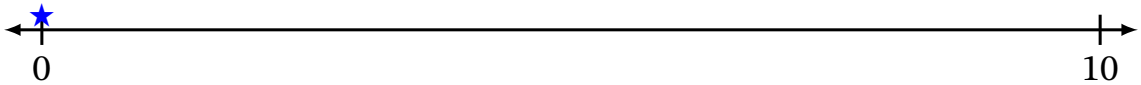

6

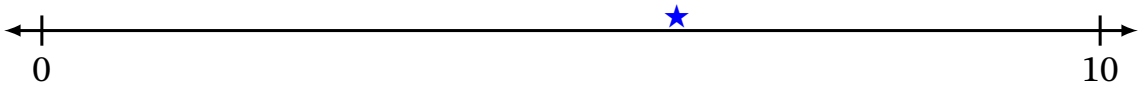

10

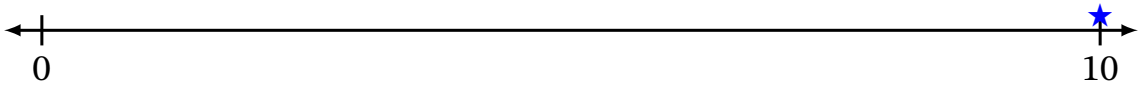

3

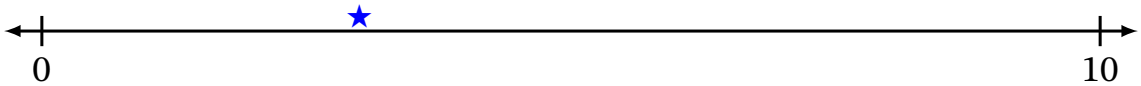

8

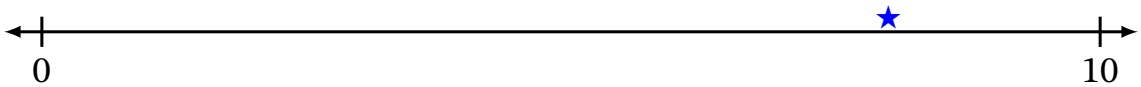

7

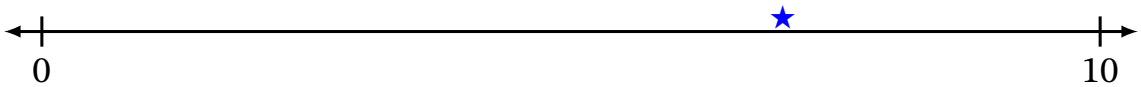