Placing Numbers on Number Lines (A)

Name: _____ Date: _____ Score: _____

Draw a star at the place on the number line where you would find each number.

6

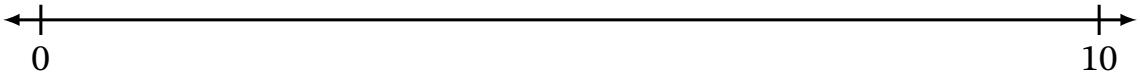

10

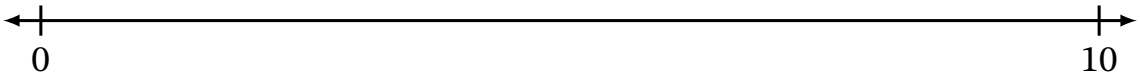

1

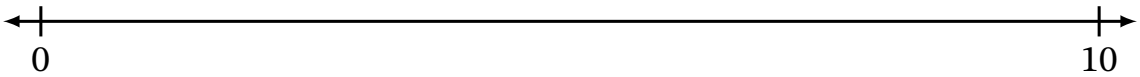

4

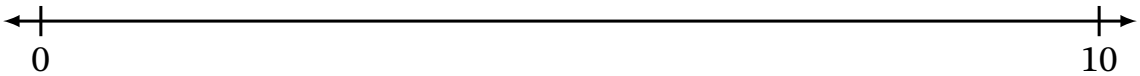

3

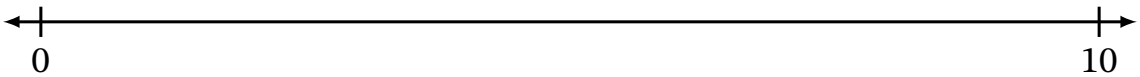

5

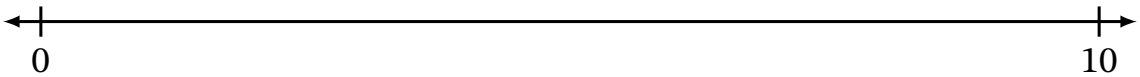

9

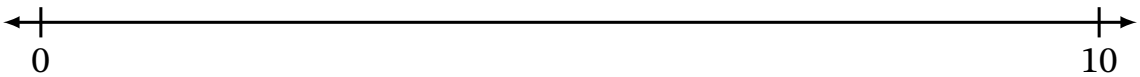

8

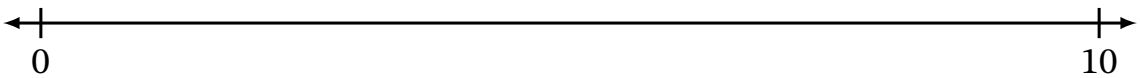

2

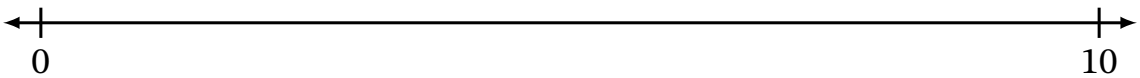

7

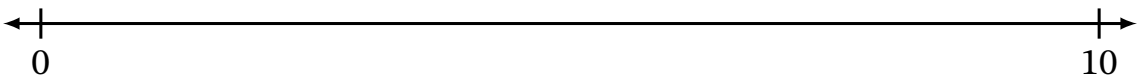

Placing Numbers on Number Lines (A) Answers

Name: _____ Date: _____ Score: _____

Draw a star at the place on the number line where you would find each number.

6

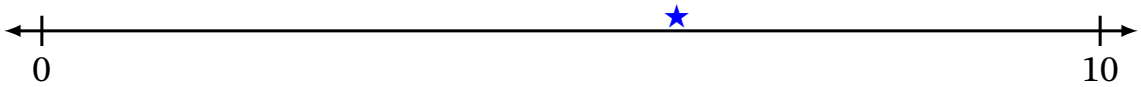

10

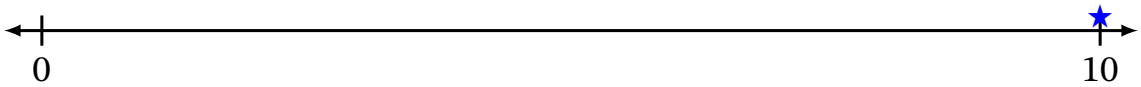

1

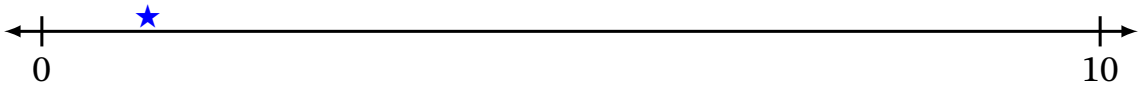

4

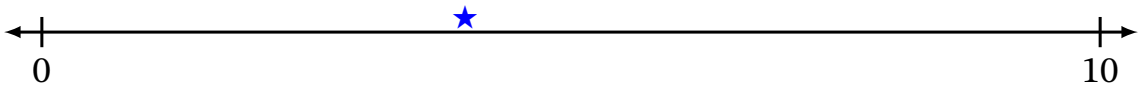

3

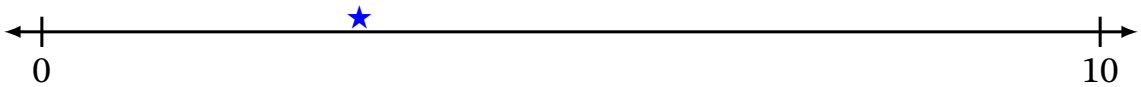

5

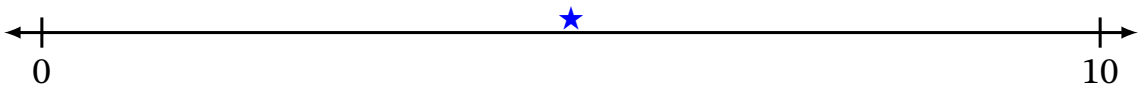

9

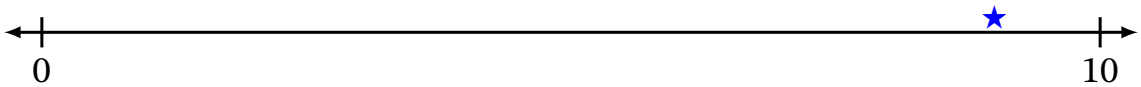

8

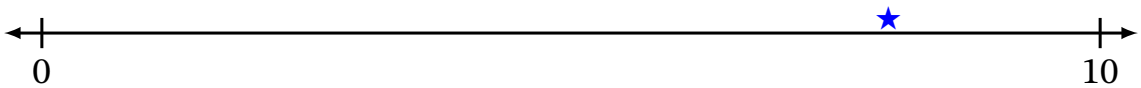

2

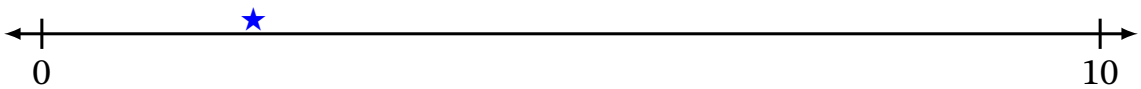

7

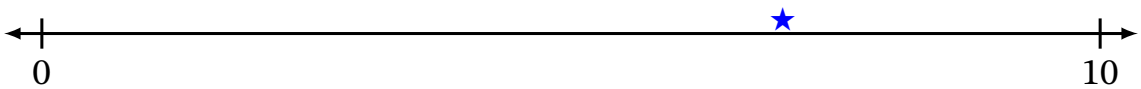

Placing Numbers on Number Lines (B)

Name: _____ Date: _____ Score: _____

Draw a star at the place on the number line where you would find each number.

3

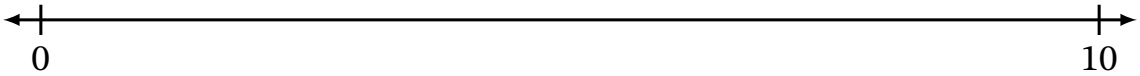

9

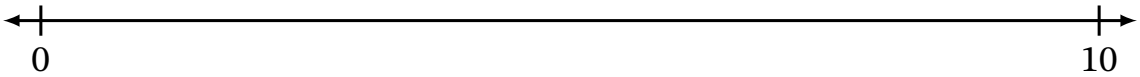

10

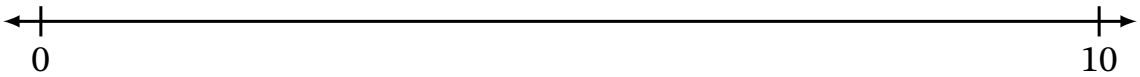

5

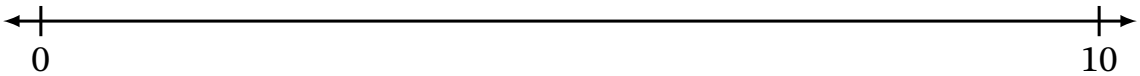

6

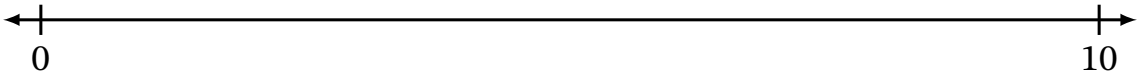

1

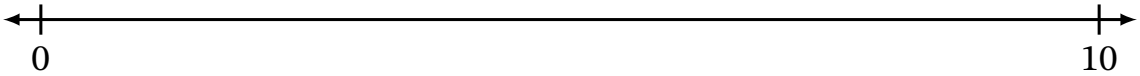

7

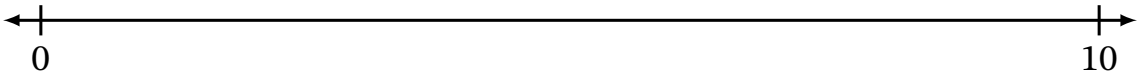

4

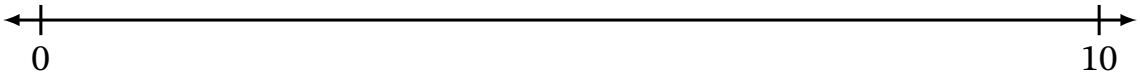

8

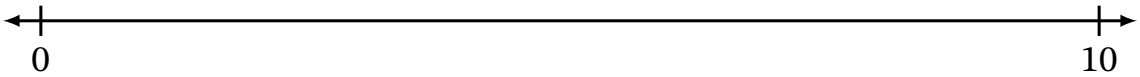

2

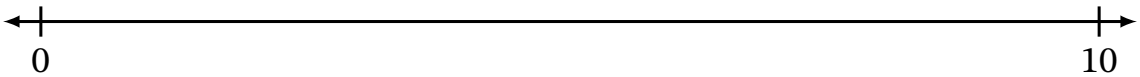

Placing Numbers on Number Lines (B) Answers

Name: _____ Date: _____ Score: _____

Draw a star at the place on the number line where you would find each number.

3

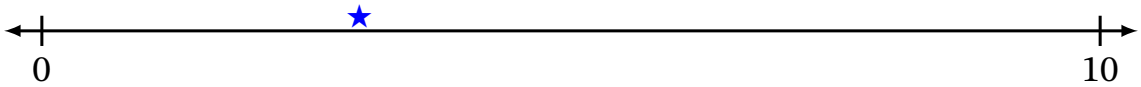

9

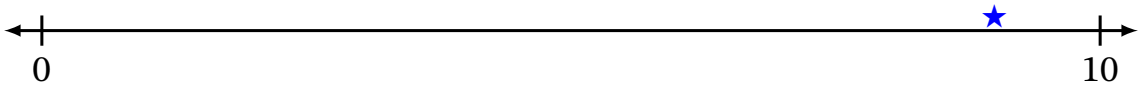

10

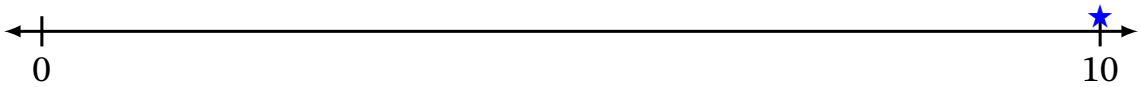

5

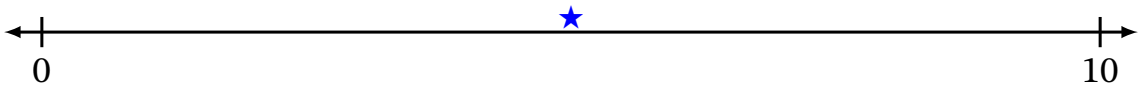

6

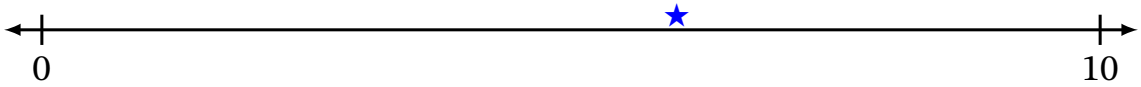

1

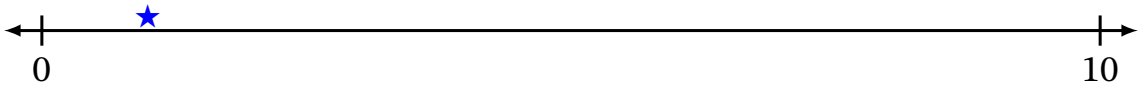

7

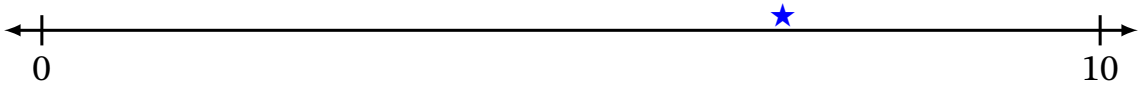

4

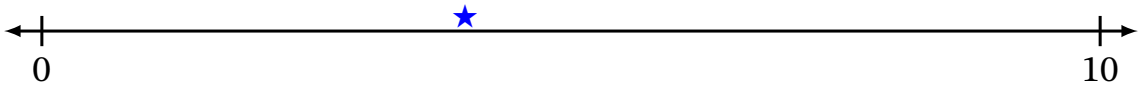

8

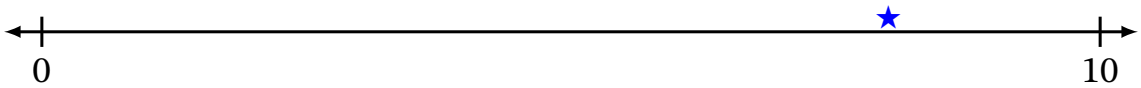

2

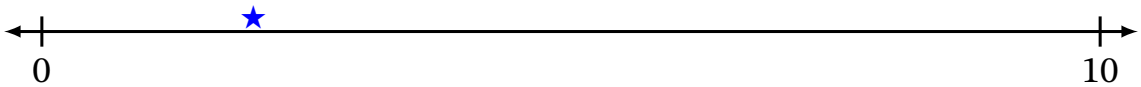

Placing Numbers on Number Lines (C)

Name: _____ Date: _____ Score: _____

Draw a star at the place on the number line where you would find each number.

3

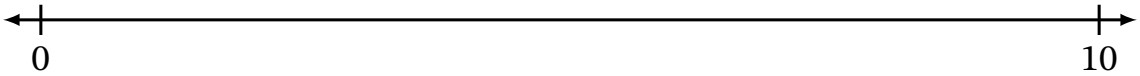

9

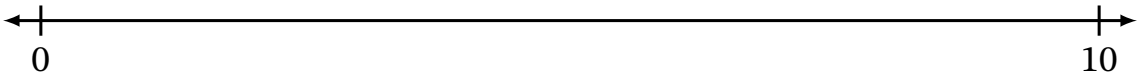

10

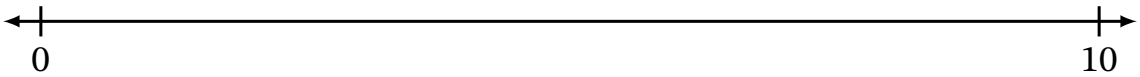

4

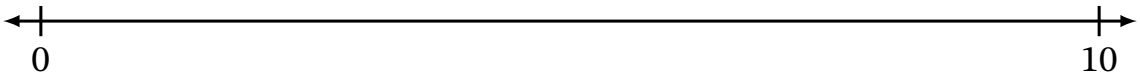

8

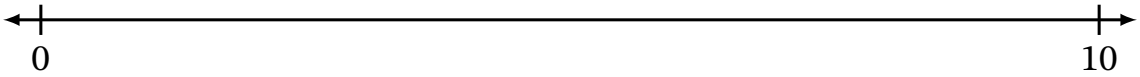

5

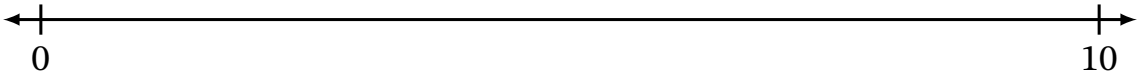

7

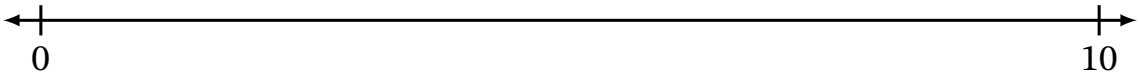

1

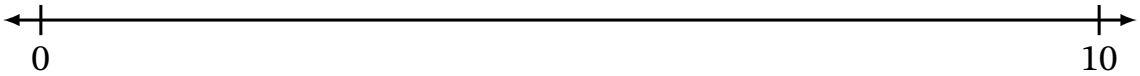

2

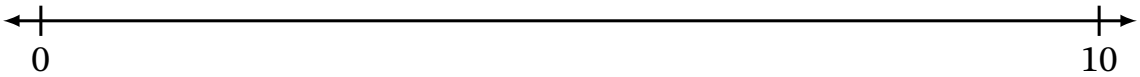

6

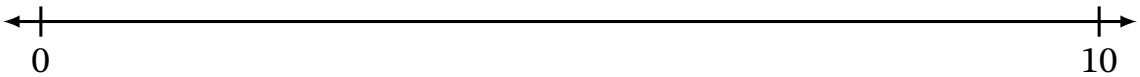

Placing Numbers on Number Lines (C) Answers

Name: _____ Date: _____ Score: _____

Draw a star at the place on the number line where you would find each number.

3

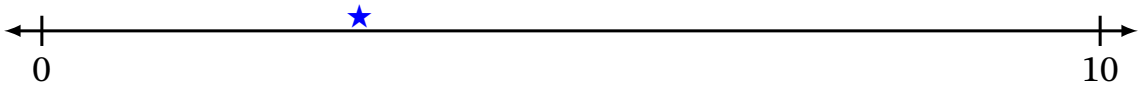

9

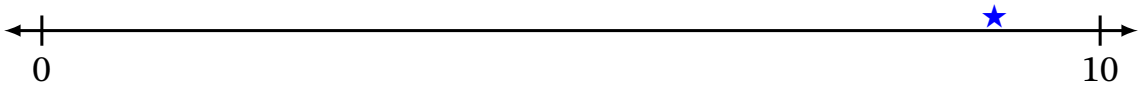

10

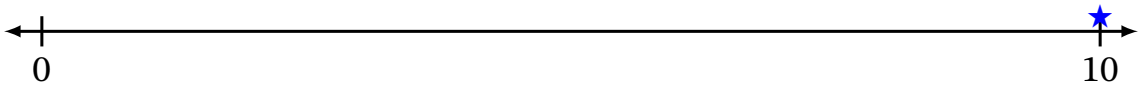

4

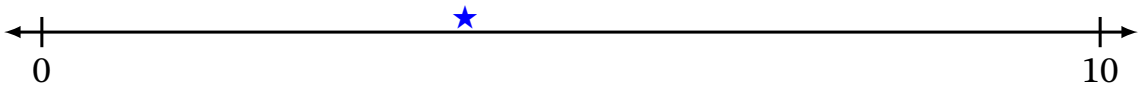

8

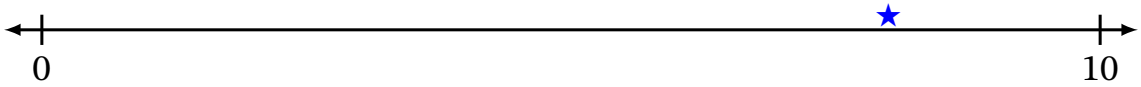

5

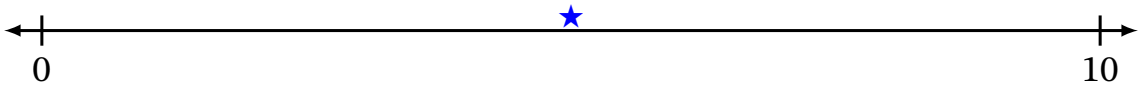

7

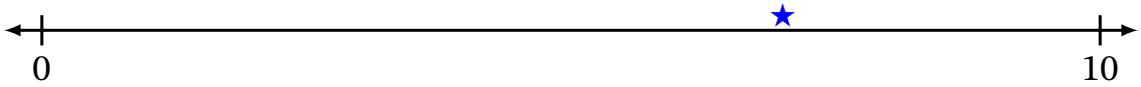

1

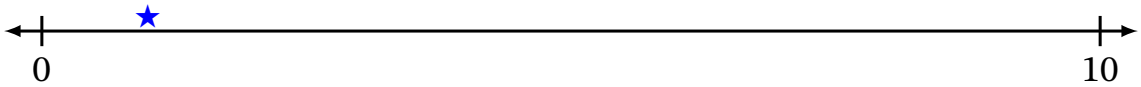

2

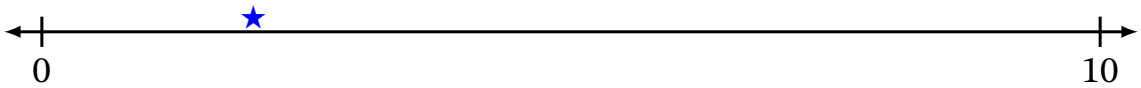

6

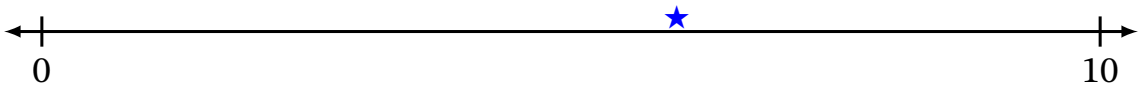

Placing Numbers on Number Lines (D)

Name: _____ Date: _____ Score: _____

Draw a star at the place on the number line where you would find each number.

9

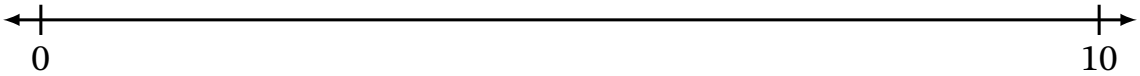

3

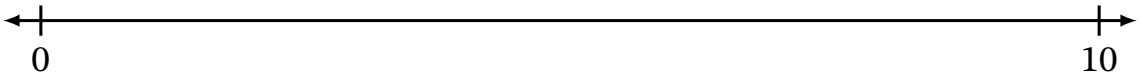

1

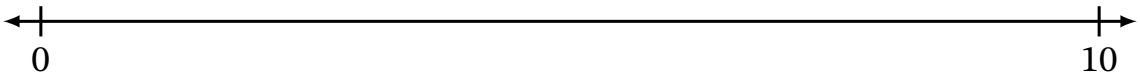

10

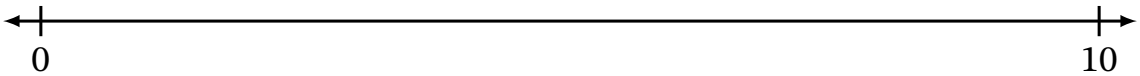

2

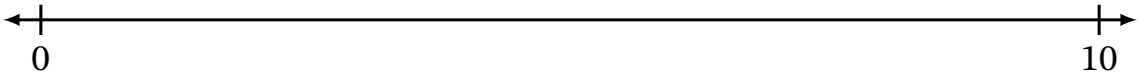

6

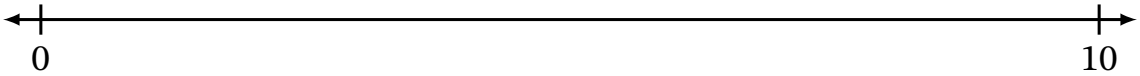

7

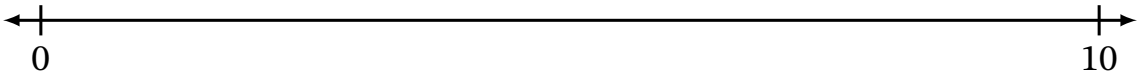

5

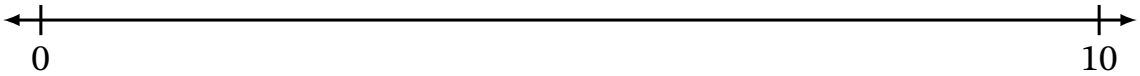

8

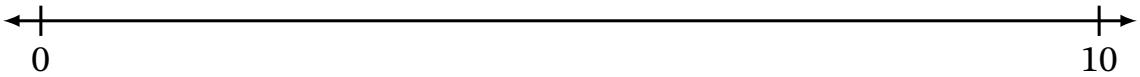

4

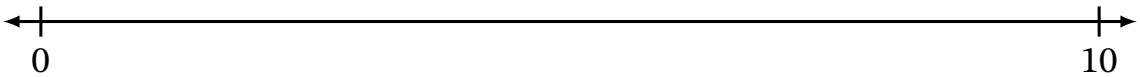

Placing Numbers on Number Lines (D) Answers

Name: _____ Date: _____ Score: _____

Draw a star at the place on the number line where you would find each number.

9

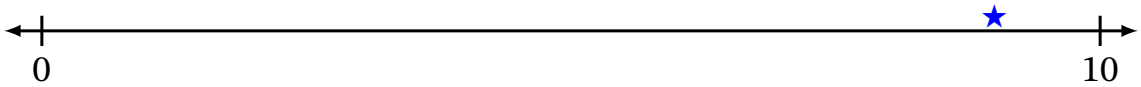

3

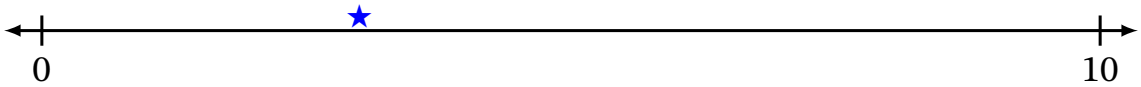

1

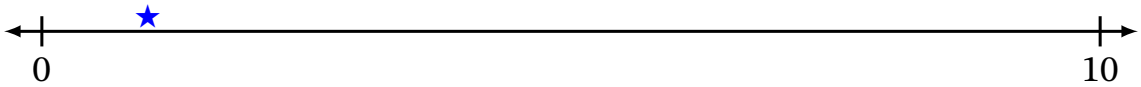

10

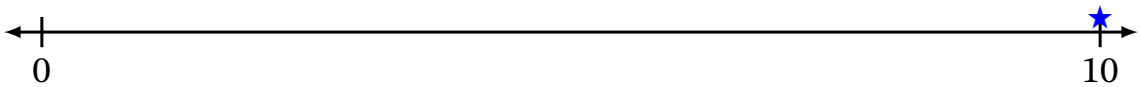

2

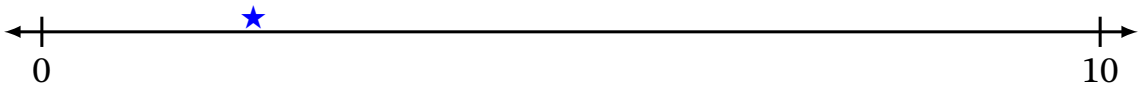

6

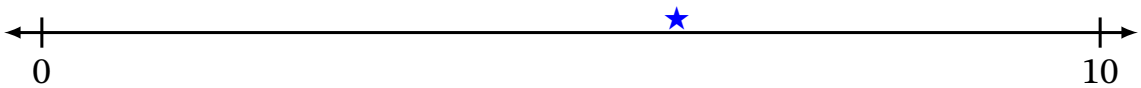

7

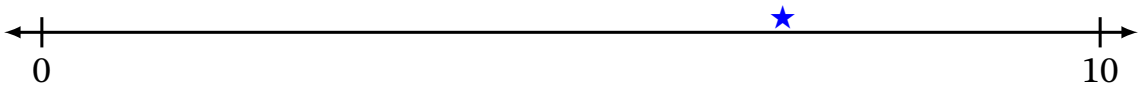

5

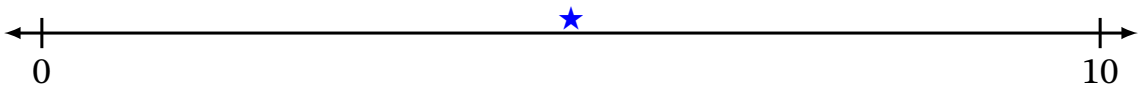

8

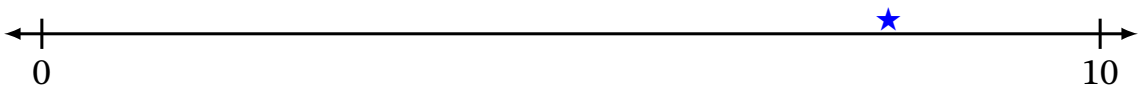

4

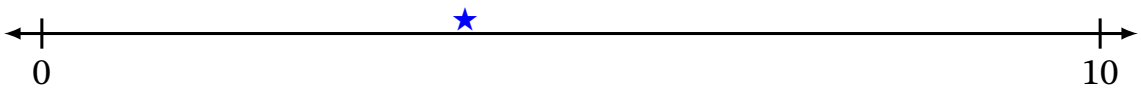

Placing Numbers on Number Lines (E)

Name: _____ Date: _____ Score: _____

Draw a star at the place on the number line where you would find each number.

3

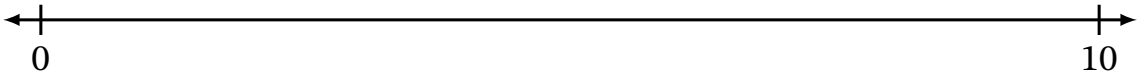

4

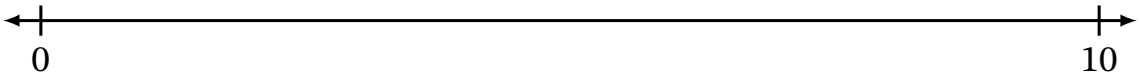

10

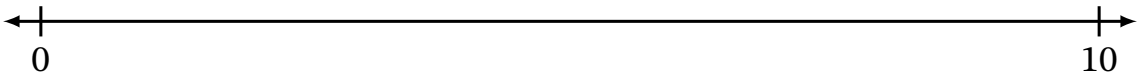

5

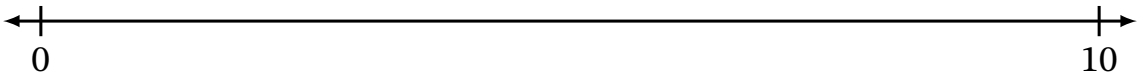

6

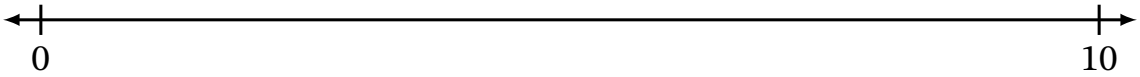

9

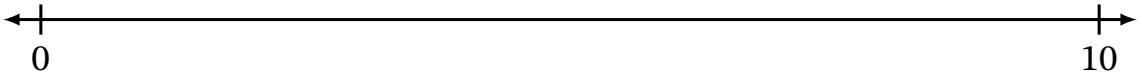

2

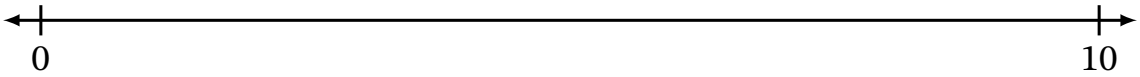

1

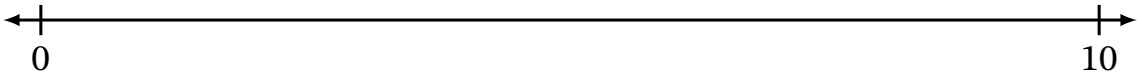

8

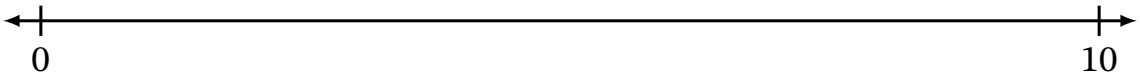

7

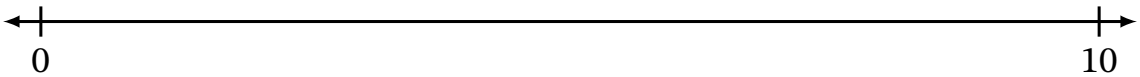

Placing Numbers on Number Lines (E) Answers

Name: _____ Date: _____ Score: _____

Draw a star at the place on the number line where you would find each number.

3

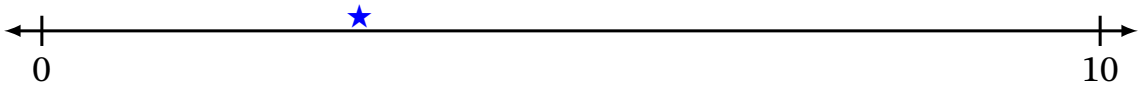

4

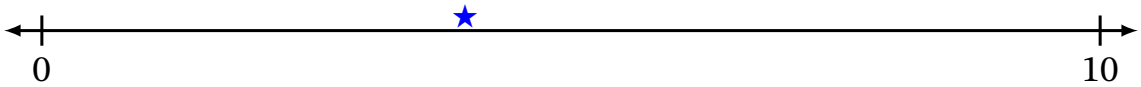

10

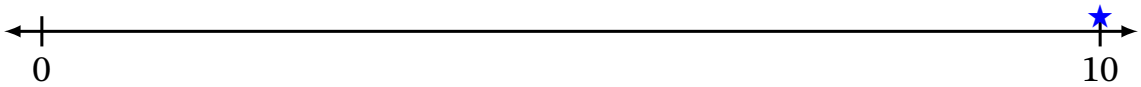

5

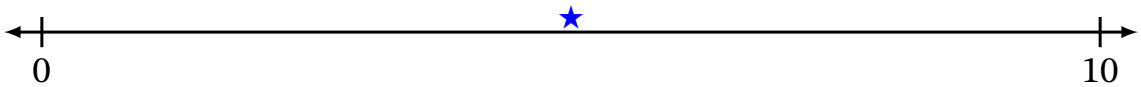

6

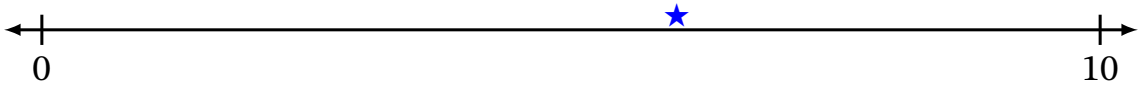

9

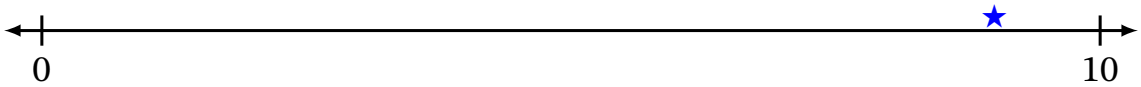

2

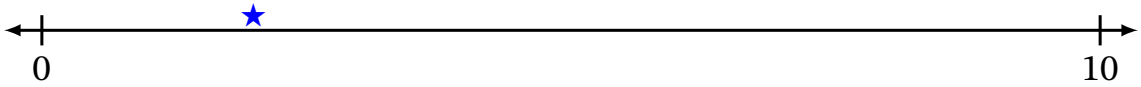

1

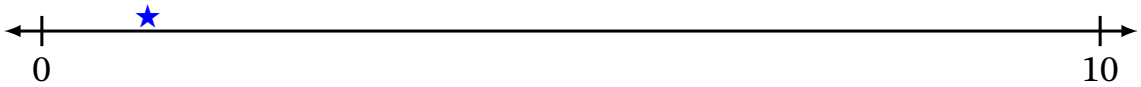

8

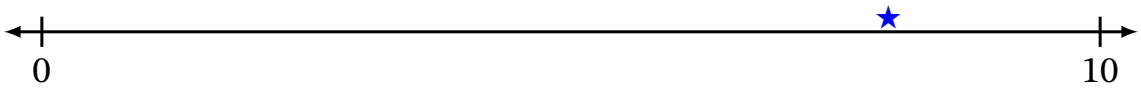

7

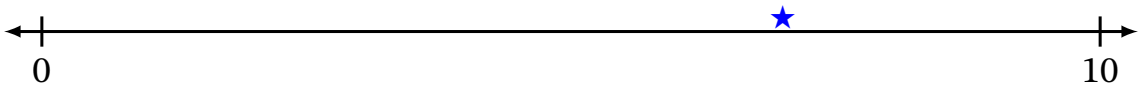

Placing Numbers on Number Lines (F)

Name: _____ Date: _____ Score: _____

Draw a star at the place on the number line where you would find each number.

9

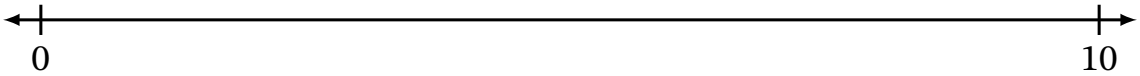

1

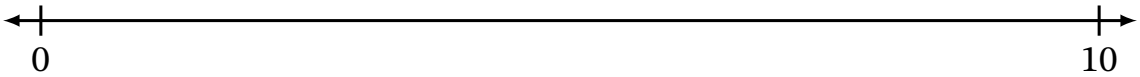

8

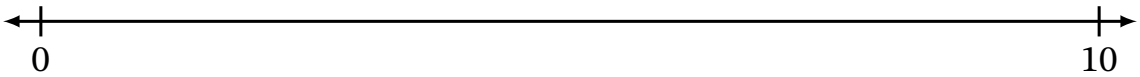

3

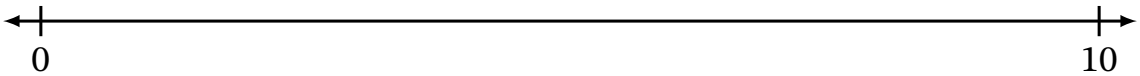

5

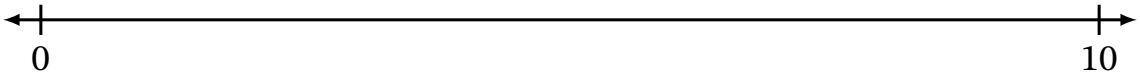

7

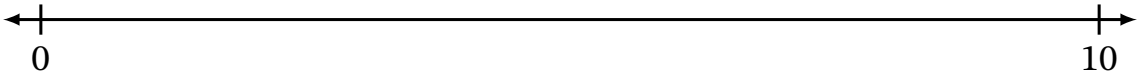

10

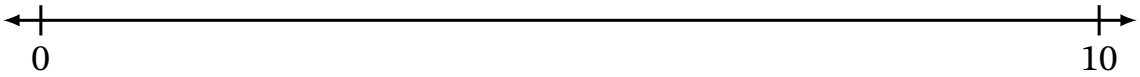

6

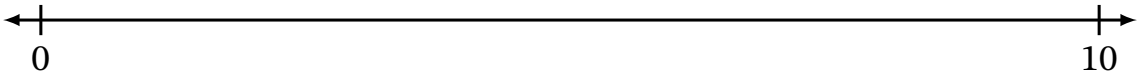

2

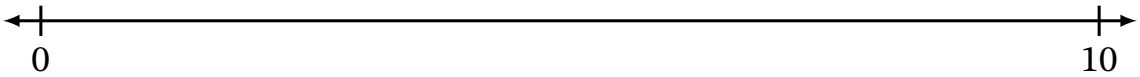

4

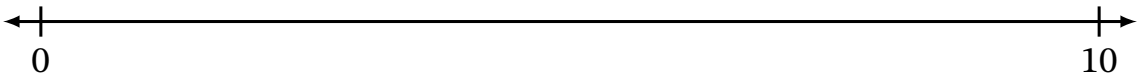

Placing Numbers on Number Lines (F) Answers

Name: _____ Date: _____ Score: _____

Draw a star at the place on the number line where you would find each number.

9

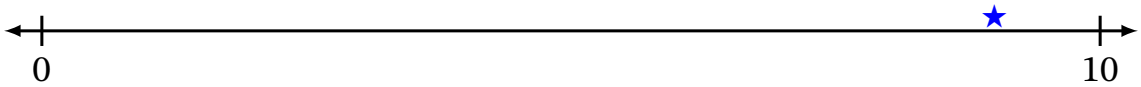

1

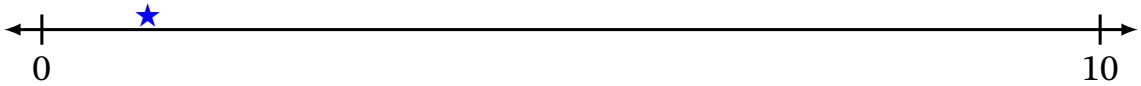

8

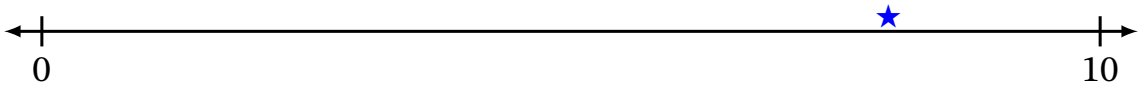

3

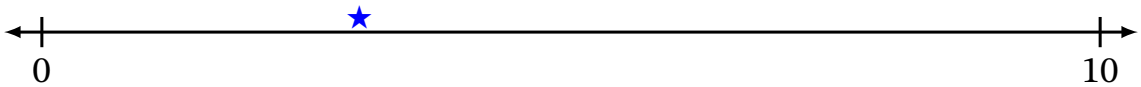

5

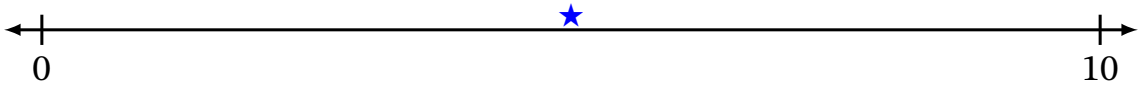

7

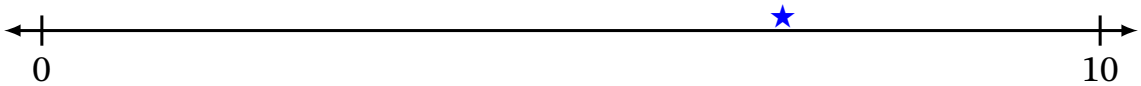

10

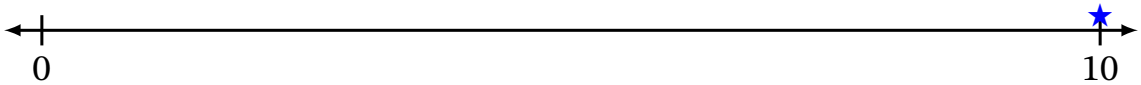

6

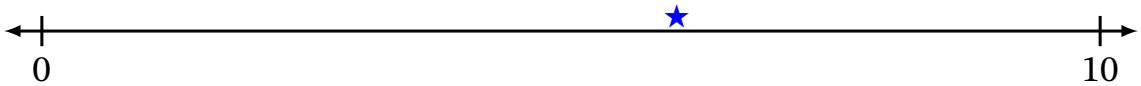

2

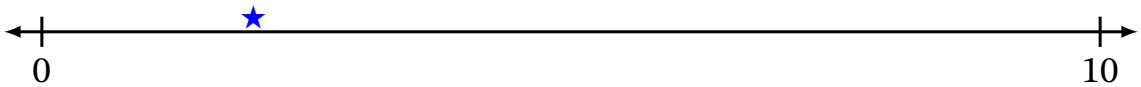

4

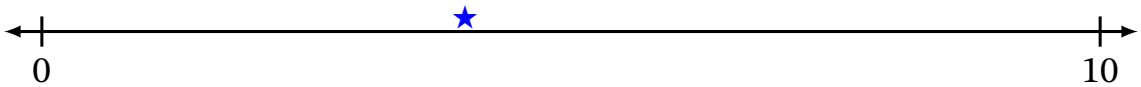

Placing Numbers on Number Lines (G)

Name: _____ Date: _____ Score: _____

Draw a star at the place on the number line where you would find each number.

10

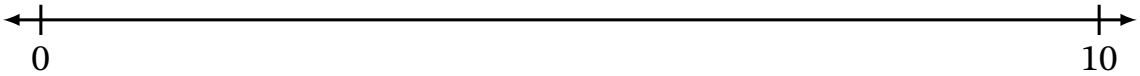

5

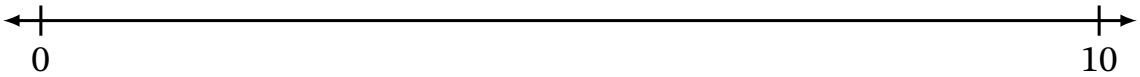

3

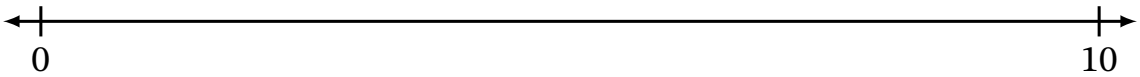

7

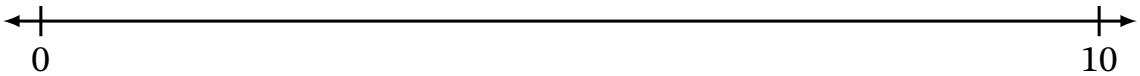

0

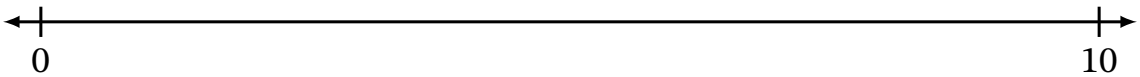

6

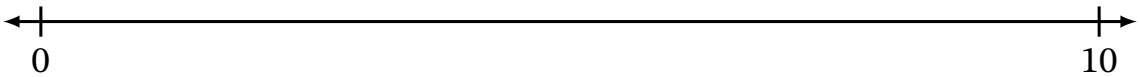

4

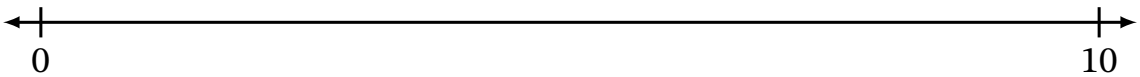

8

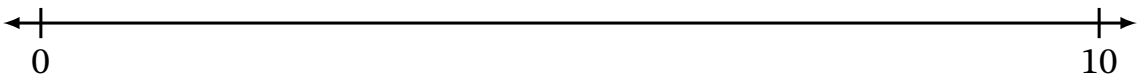

9

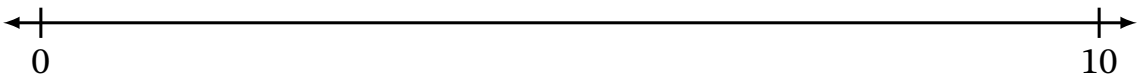

2

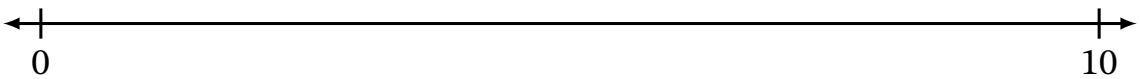

Placing Numbers on Number Lines (G) Answers

Name: _____ Date: _____ Score: _____

Draw a star at the place on the number line where you would find each number.

10

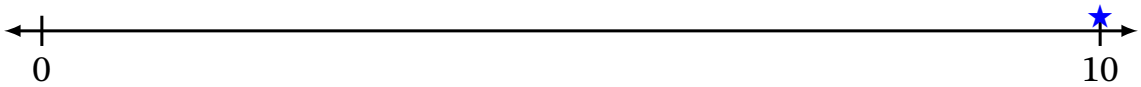

5

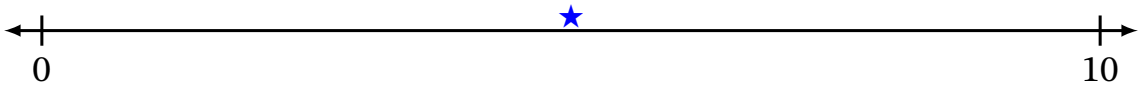

3

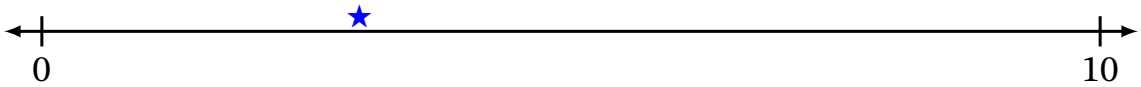

7

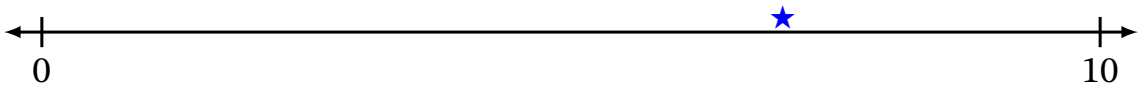

0

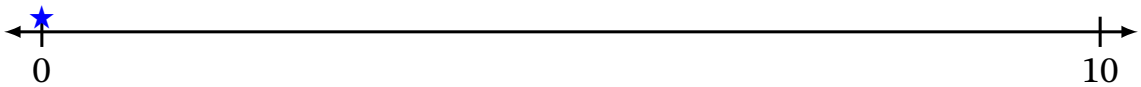

6

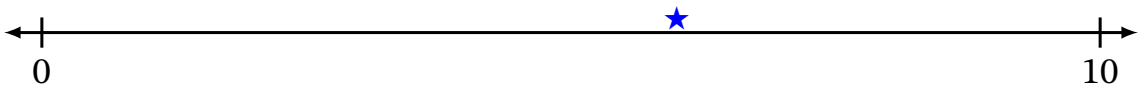

4

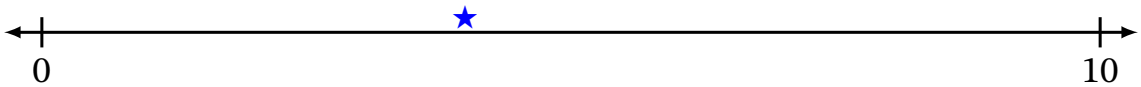

8

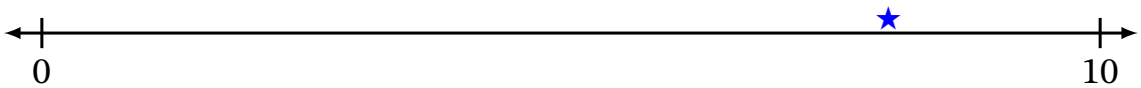

9

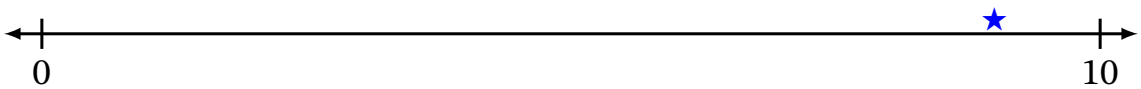

2

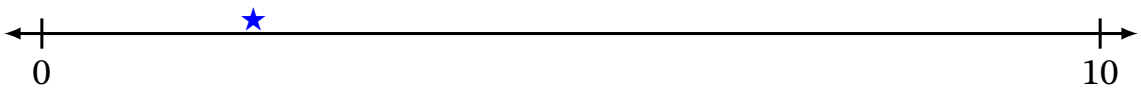

Placing Numbers on Number Lines (H)

Name: _____ Date: _____ Score: _____

Draw a star at the place on the number line where you would find each number.

6
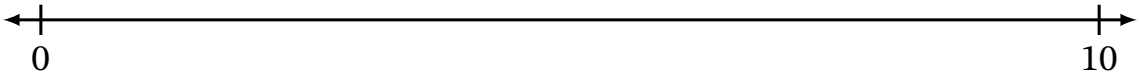

7
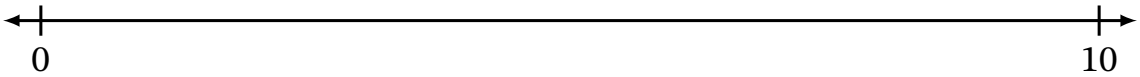

9
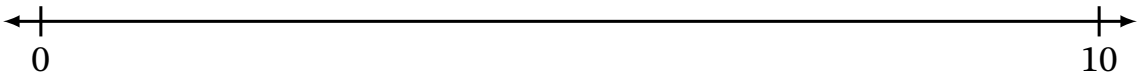

10
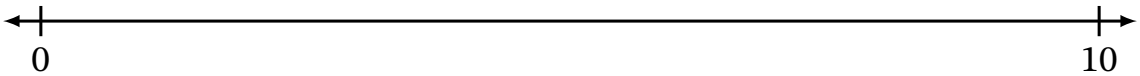

0
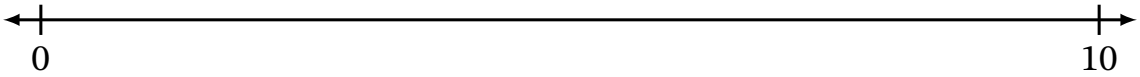

5
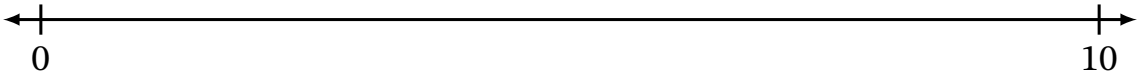

2
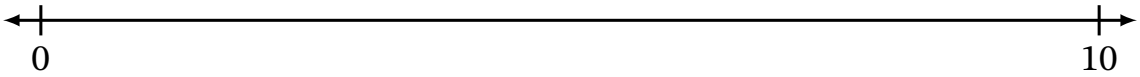

4
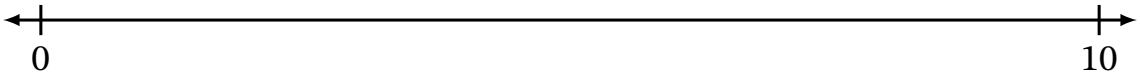

8
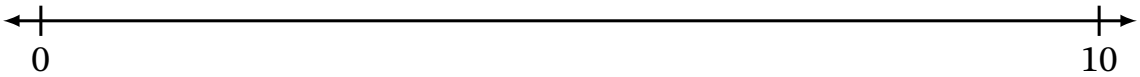

3
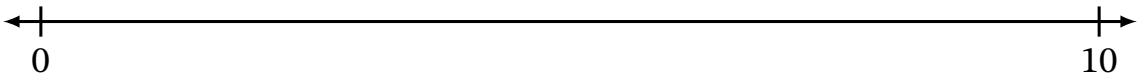

Placing Numbers on Number Lines (H) Answers

Name: _____ Date: _____ Score: _____

Draw a star at the place on the number line where you would find each number.

6

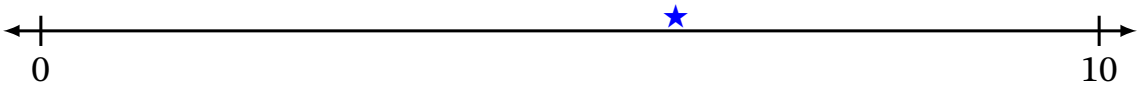

7

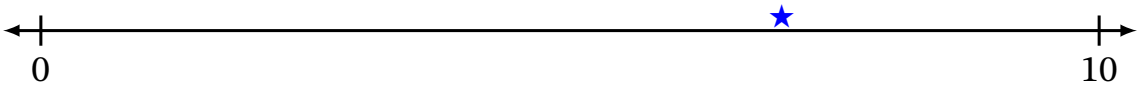

9

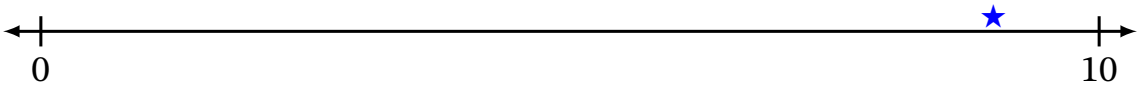

10

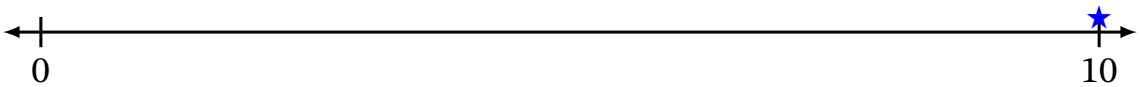

0

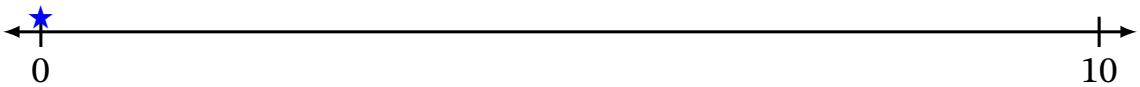

5

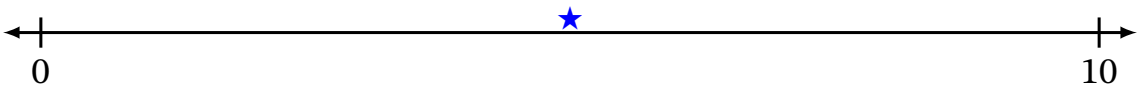

2

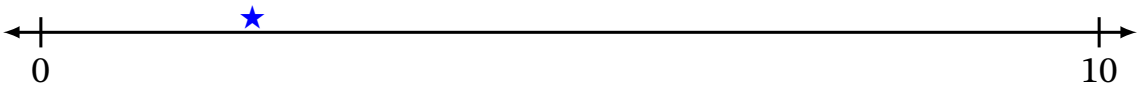

4

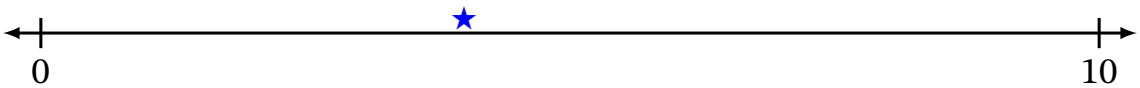

8

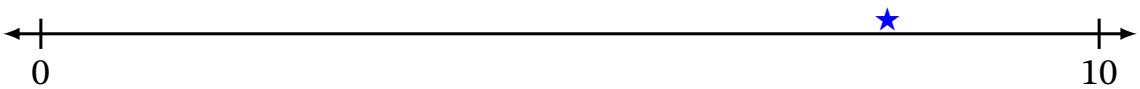

3

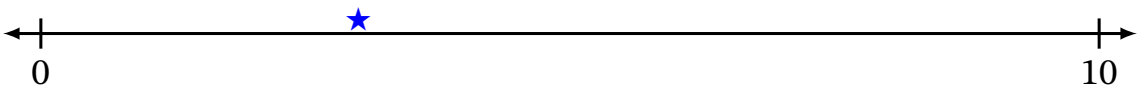

Placing Numbers on Number Lines (I)

Name: _____ Date: _____ Score: _____

Draw a star at the place on the number line where you would find each number.

4

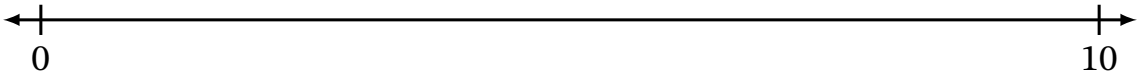

5

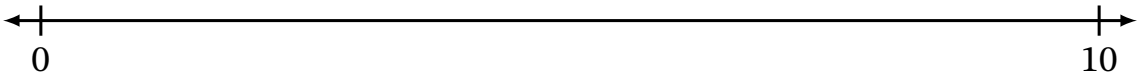

2

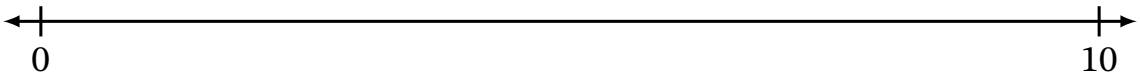

9

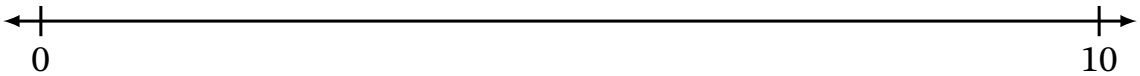

0

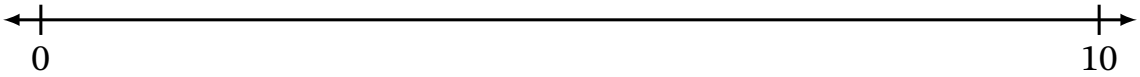

6

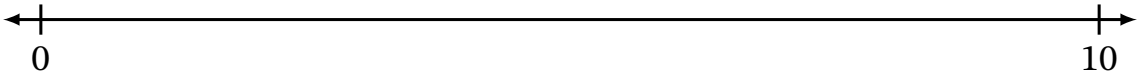

10

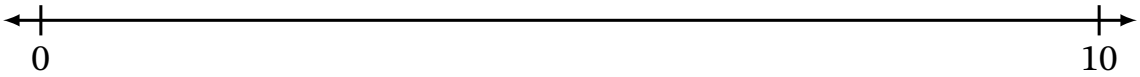

3

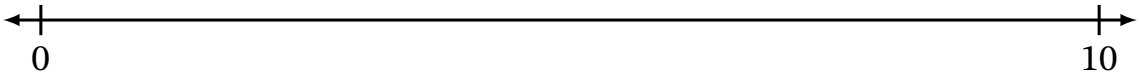

8

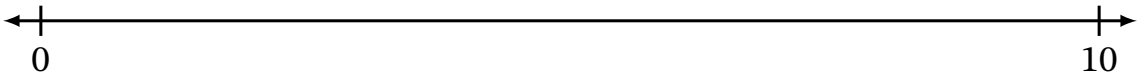

7

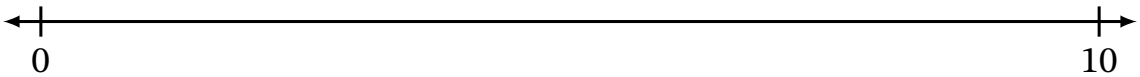

Placing Numbers on Number Lines (I) Answers

Name: _____ Date: _____ Score: _____

Draw a star at the place on the number line where you would find each number.

4

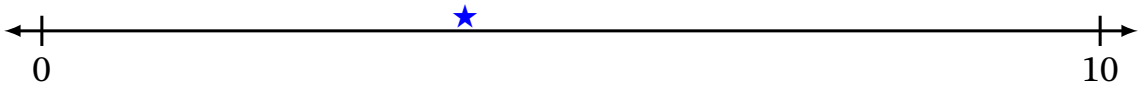

5

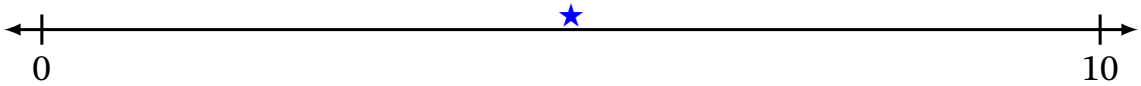

2

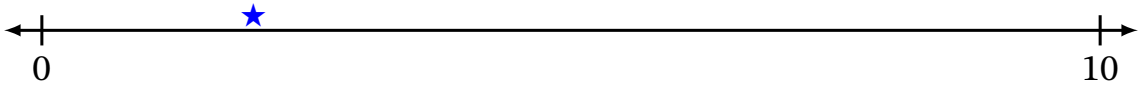

9

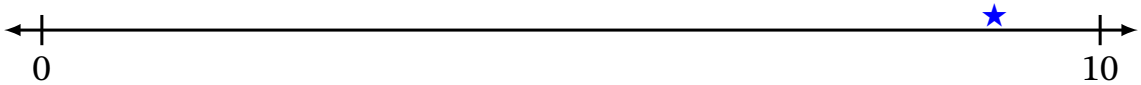

0

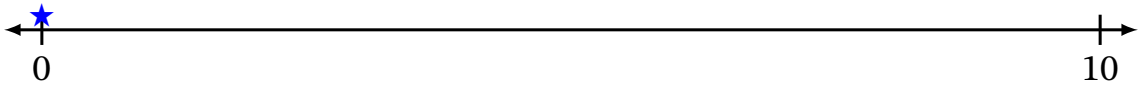

6

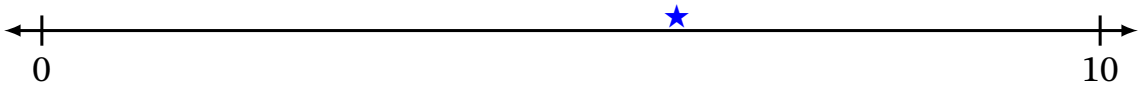

10

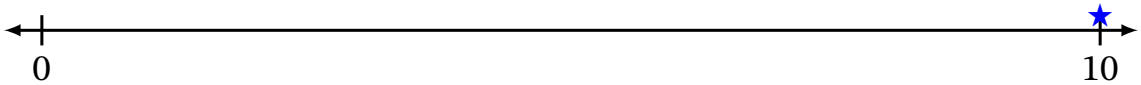

3

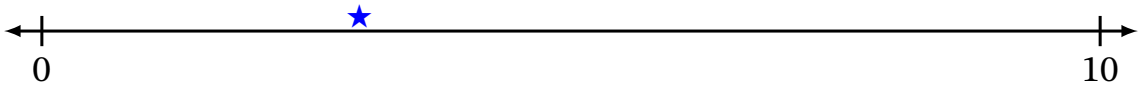

8

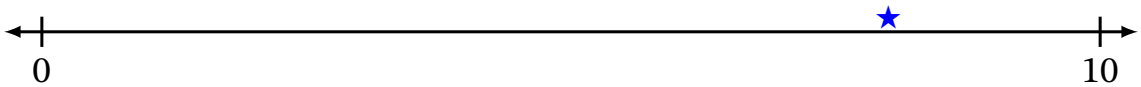

7

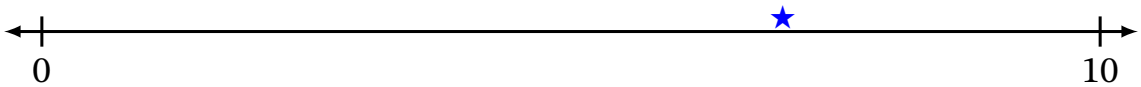

Placing Numbers on Number Lines (J)

Name: _____ Date: _____ Score: _____

Draw a star at the place on the number line where you would find each number.

5

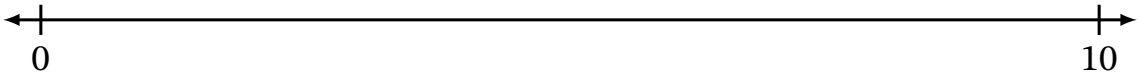

2

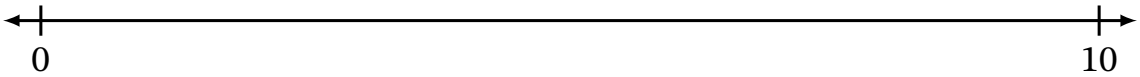

9

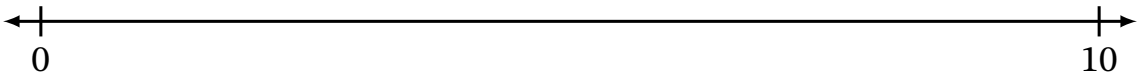

4

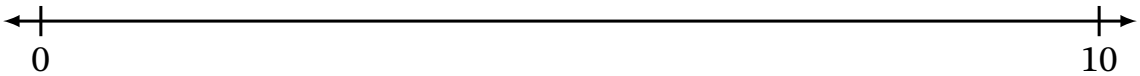

10

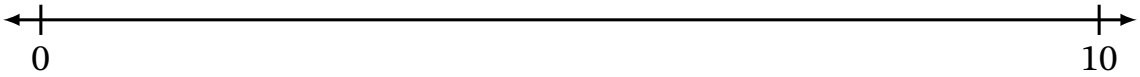

7

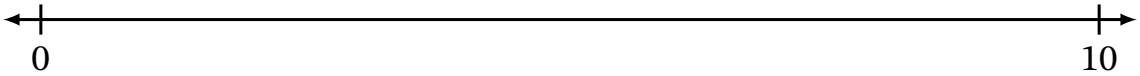

6

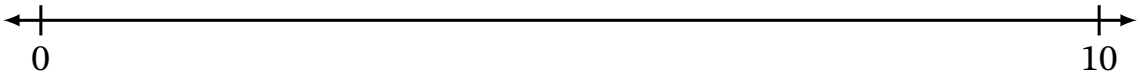

8

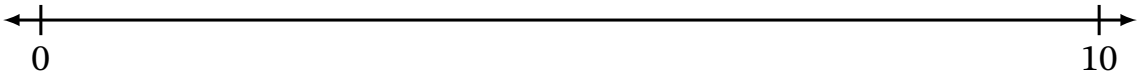

3

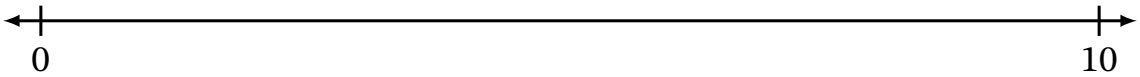

1

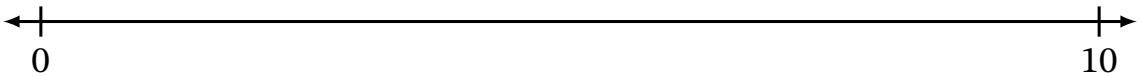

Placing Numbers on Number Lines (J) Answers

Name: _____ Date: _____ Score: _____

Draw a star at the place on the number line where you would find each number.

5

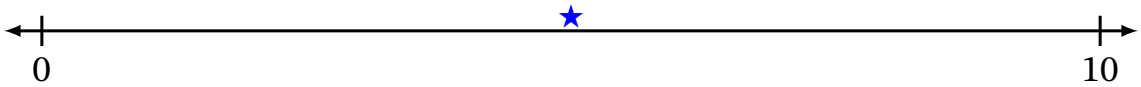

2

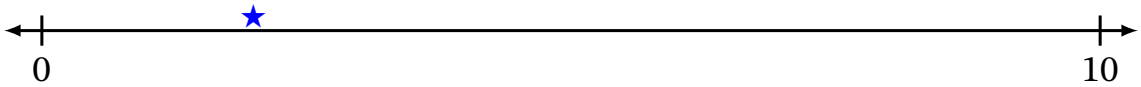

9

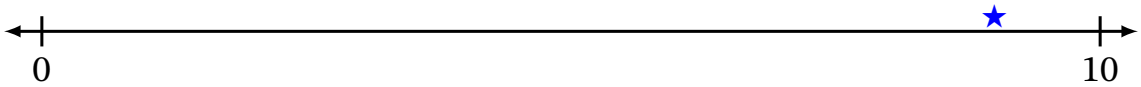

4

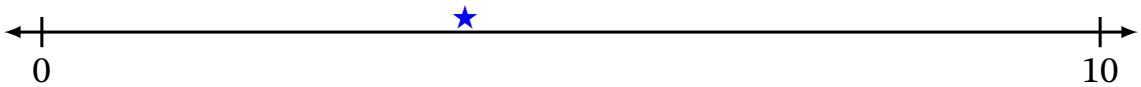

10

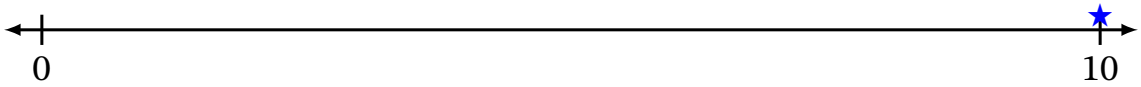

7

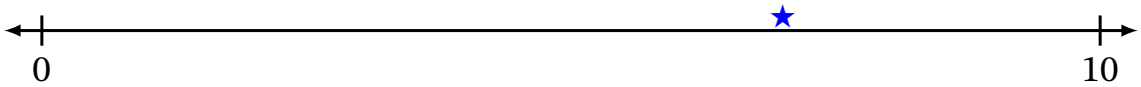

6

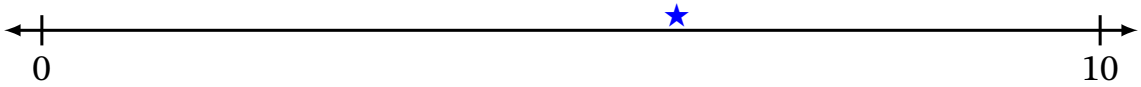

8

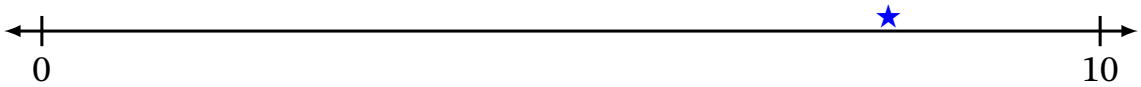

3

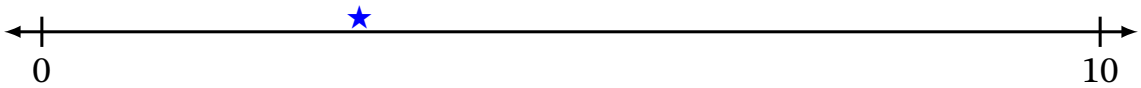

1

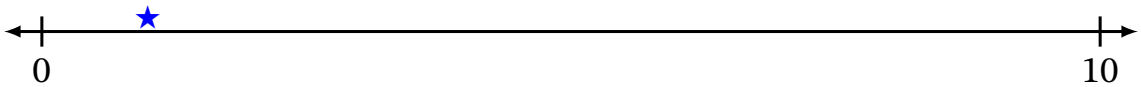