Placing Numbers on Number Lines (C)

Name: _____ Date: _____ Score: _____

Draw a star at the place on the number line where you would find each number.

63

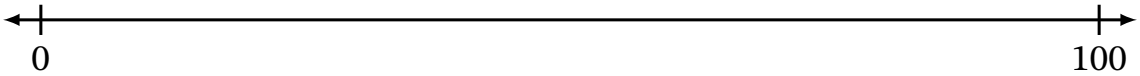

89

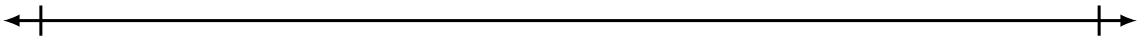

25

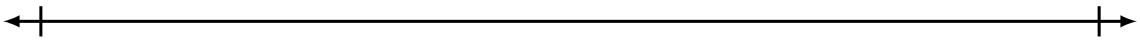

94

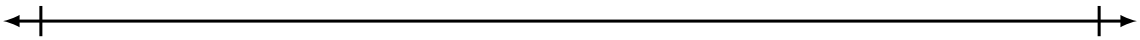

56

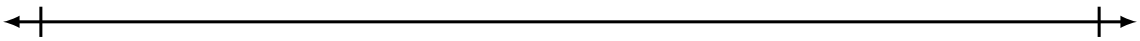

74

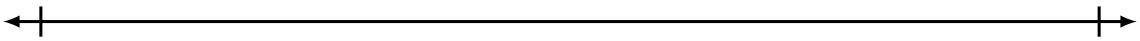

33

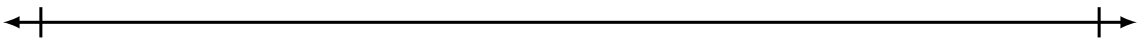

19

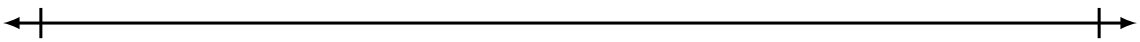

7

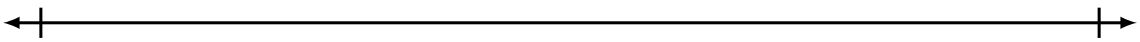

47

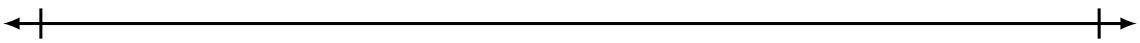

Placing Numbers on Number Lines (C) Answers

Name: _____ Date: _____ Score: _____

Draw a star at the place on the number line where you would find each number.

63

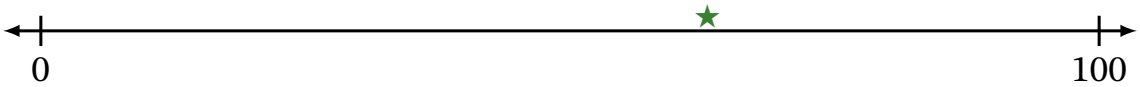

89

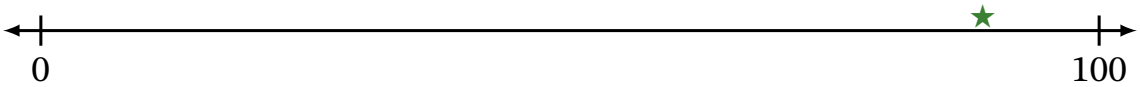

25

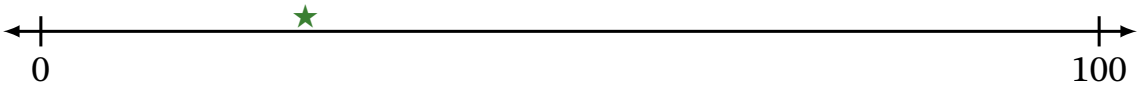

94

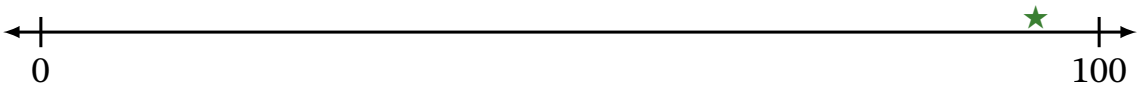

56

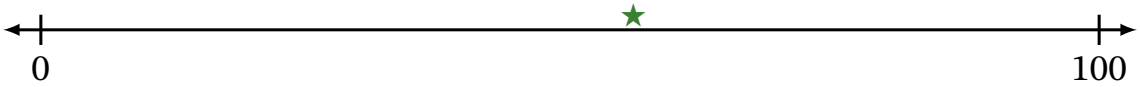

74

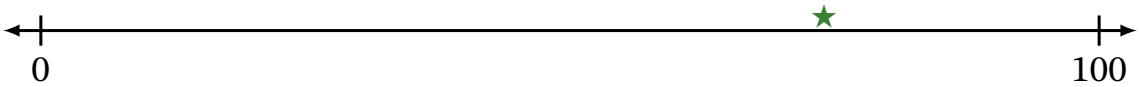

33

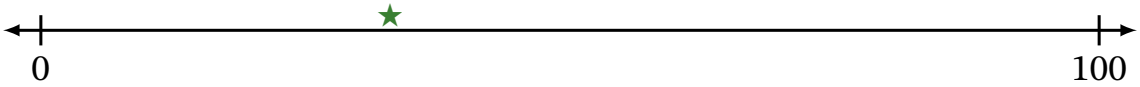

19

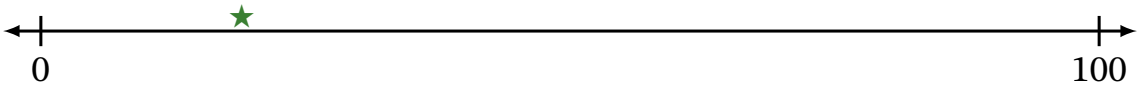

7

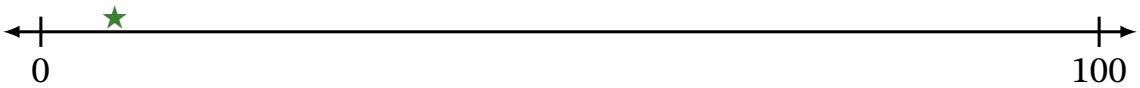

47

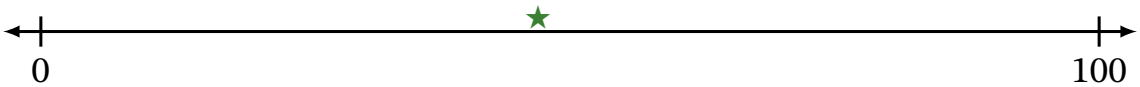