Placing Numbers on Number Lines (G)

Name: _____ Date: _____ Score: _____

Draw a star at the place on the number line where you would find each number.

82
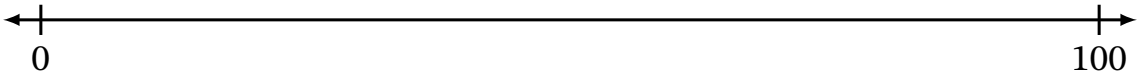

95
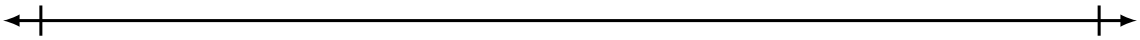

35
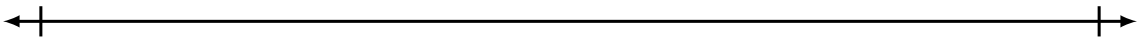

80
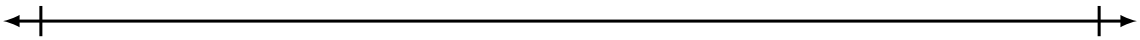

65
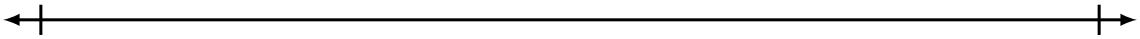

47
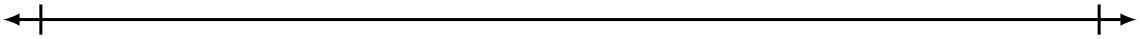

23
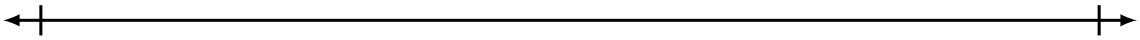

1
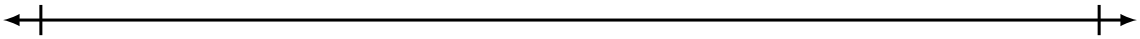

14
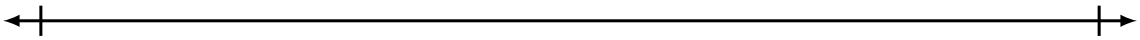

51
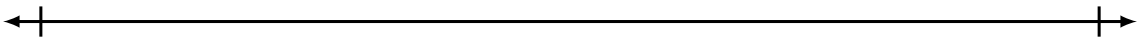

Placing Numbers on Number Lines (G) Answers

Name: _____ Date: _____ Score: _____

Draw a star at the place on the number line where you would find each number.

82

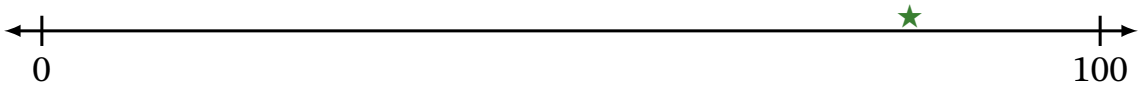

95

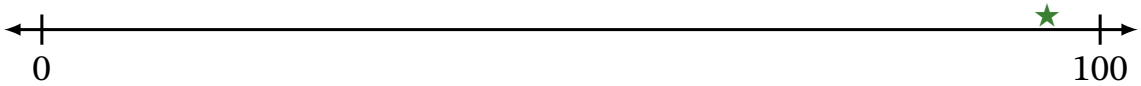

35

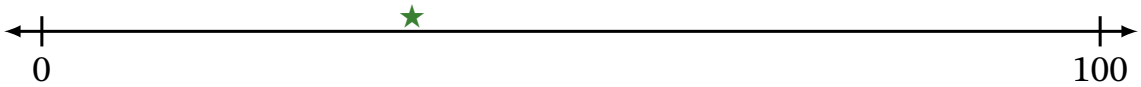

80

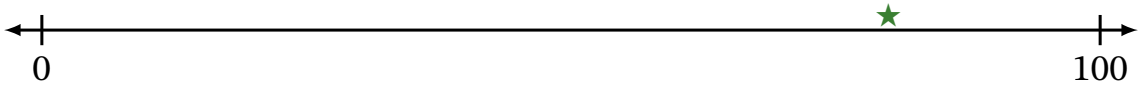

65

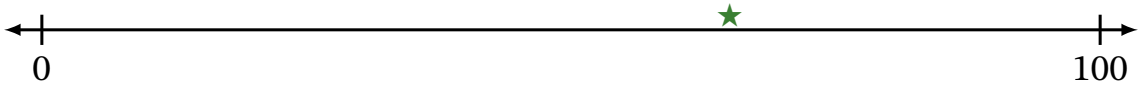

47

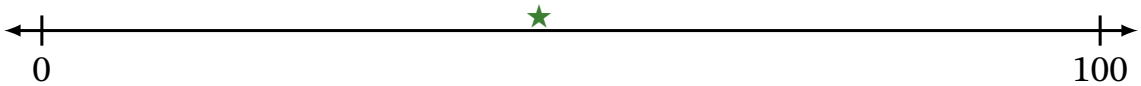

23

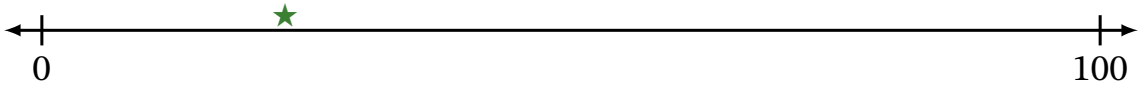

1

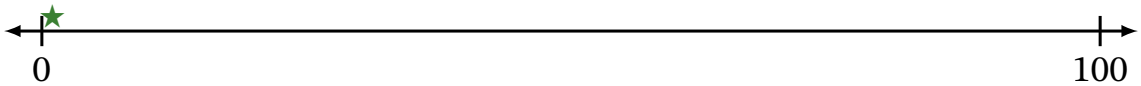

14

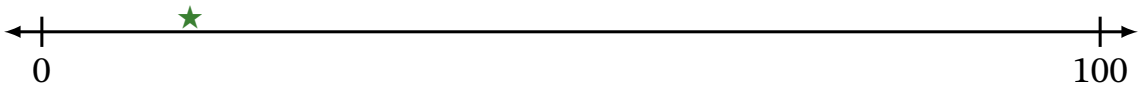

51

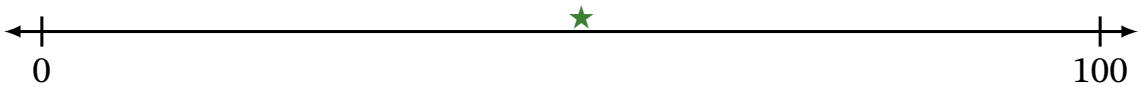