Placing Numbers on Number Lines (H)

Name: _____ Date: _____ Score: _____

Draw a star at the place on the number line where you would find each number.

97

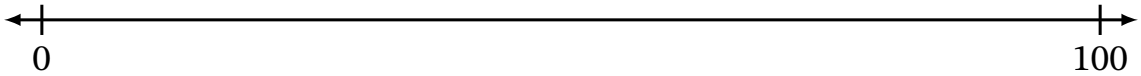

65

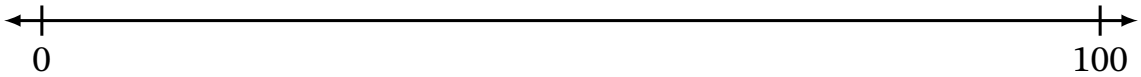

17

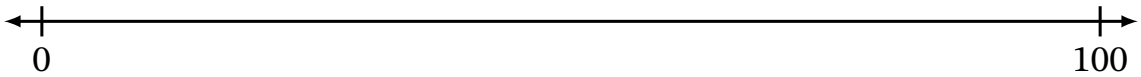

59

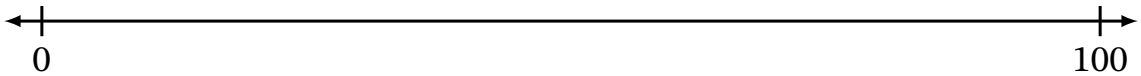

36

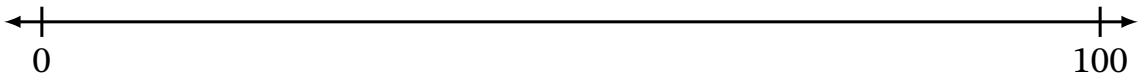

3

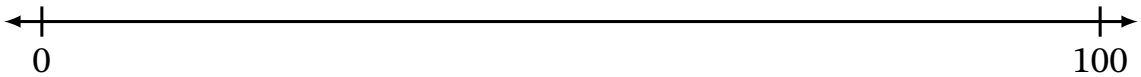

77

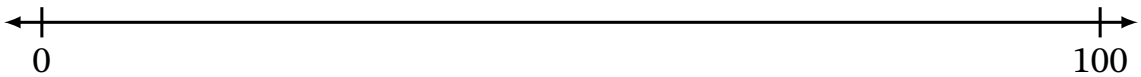

46

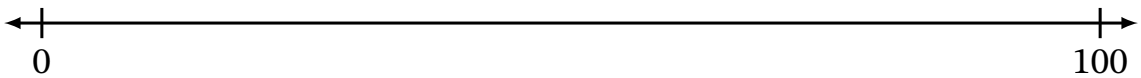

86

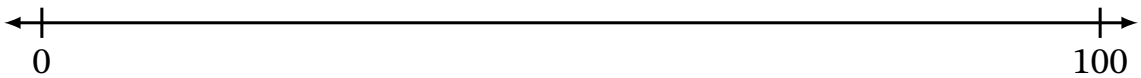

24

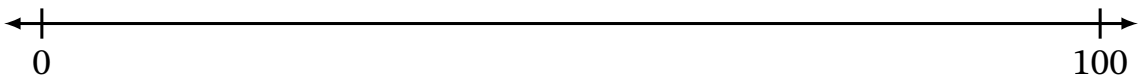

Placing Numbers on Number Lines (H) Answers

Name: _____ Date: _____ Score: _____

Draw a star at the place on the number line where you would find each number.

97

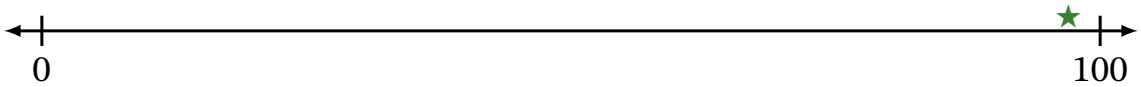

65

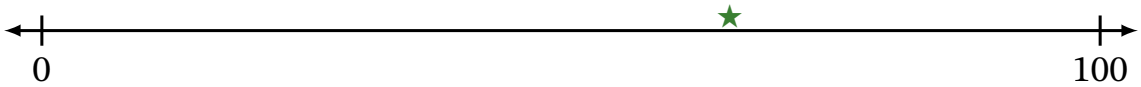

17

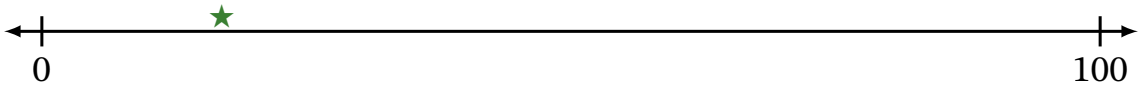

59

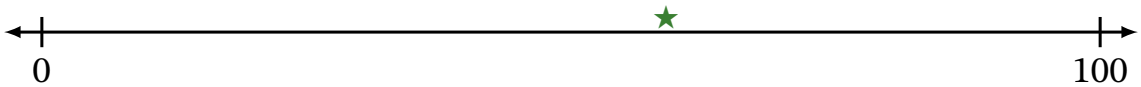

36

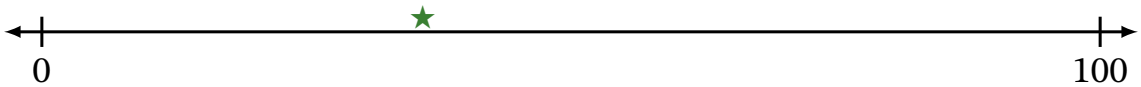

3

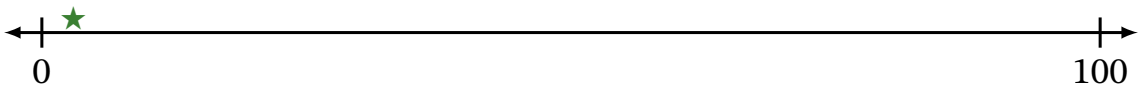

77

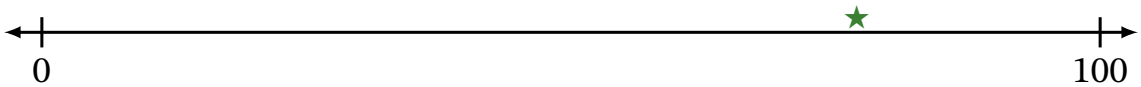

46

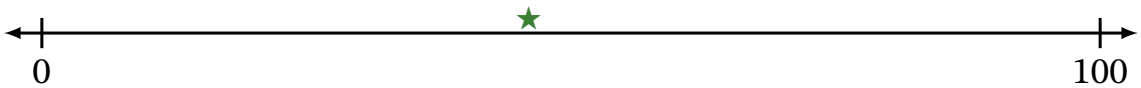

86

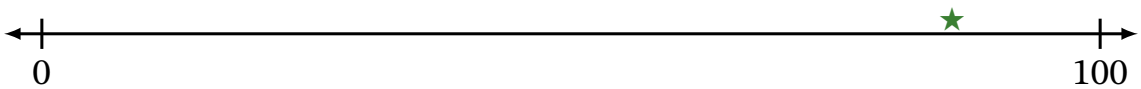

24

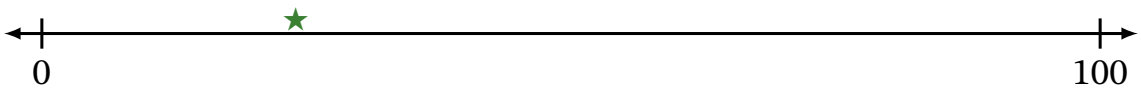