Placing Numbers on Number Lines (I)

Name: _____ Date: _____ Score: _____

Draw a star at the place on the number line where you would find each number.

58

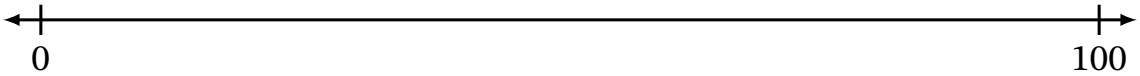

47

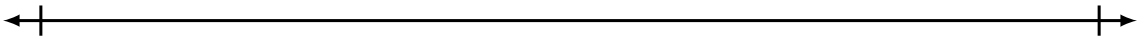

18

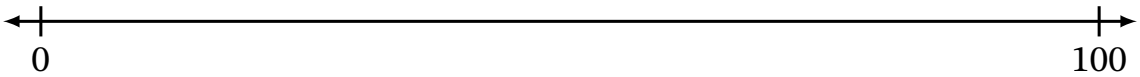

77

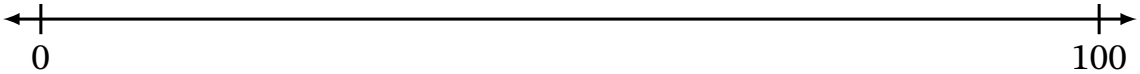

95

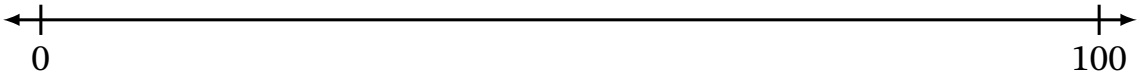

85

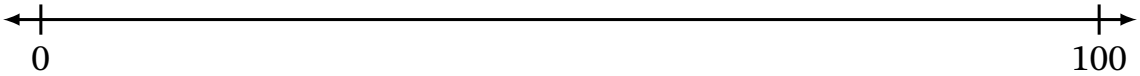

32

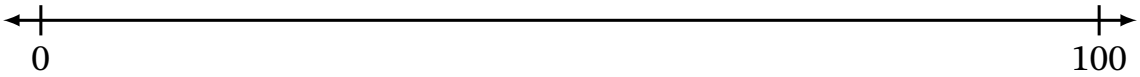

66

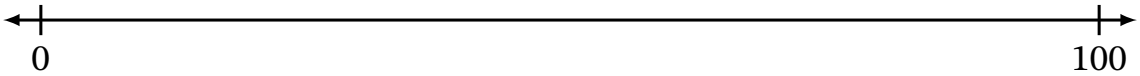

2

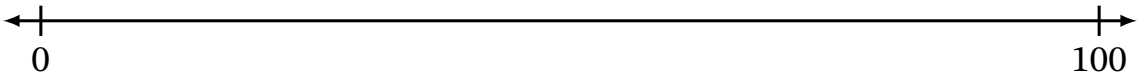

27

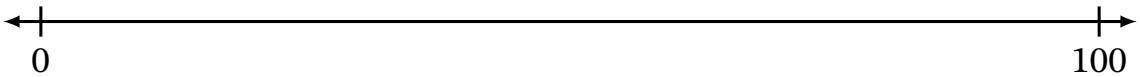

Placing Numbers on Number Lines (I) Answers

Name: _____ Date: _____ Score: _____

Draw a star at the place on the number line where you would find each number.

58

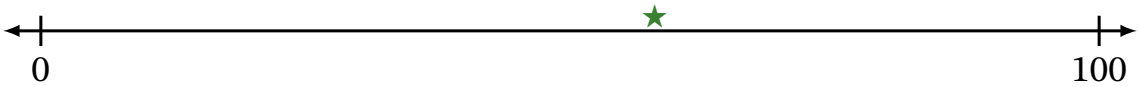

47

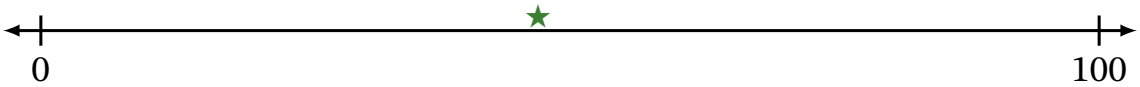

18

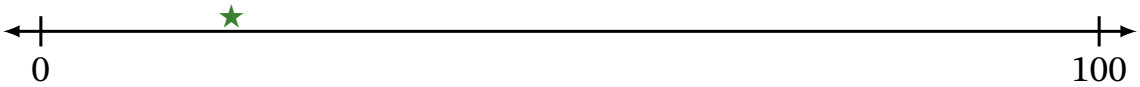

77

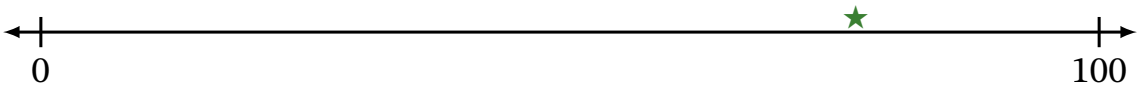

95

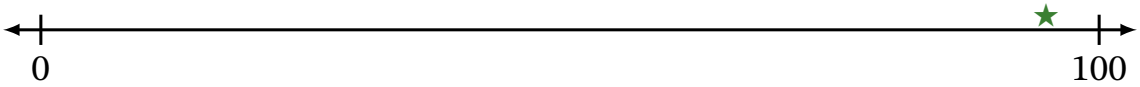

85

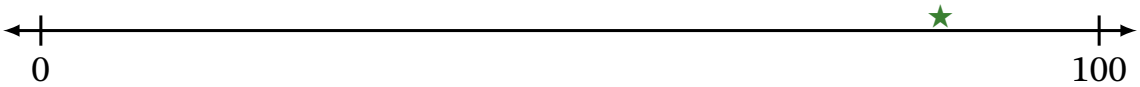

32

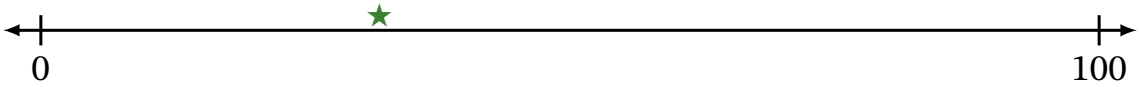

66

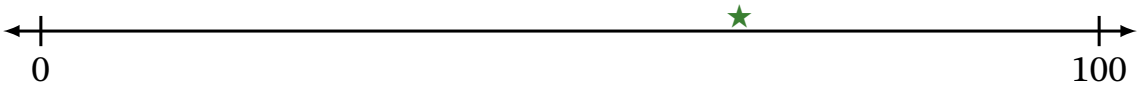

2

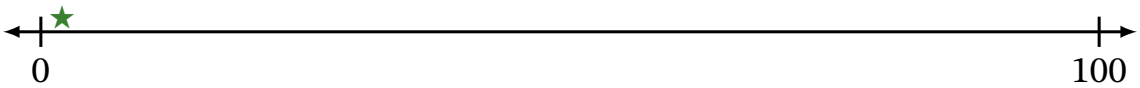

27

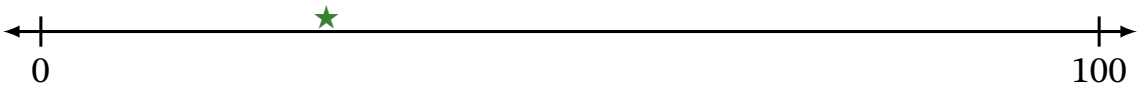