Placing Numbers on Number Lines (D)

Name: _____ Date: _____ Score: _____

Draw a star at the place on the number line where you would find each number.

158
0 1000

374
0 1000

562
0 1000

908
0 1000

28
0 1000

291
0 1000

839
0 1000

631
0 1000

476
0 1000

765
0 1000

Placing Numbers on Number Lines (D) Answers

Name: _____ Date: _____ Score: _____

Draw a star at the place on the number line where you would find each number.

158

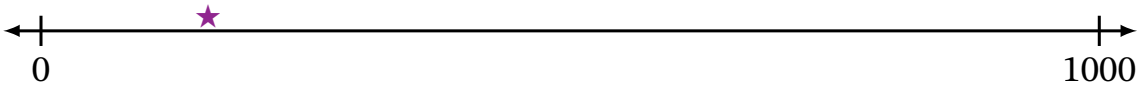

374

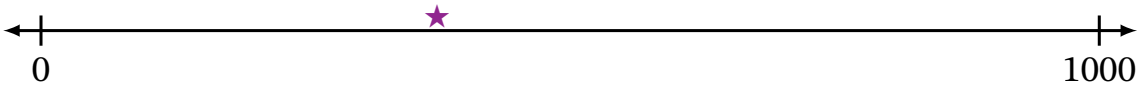

562

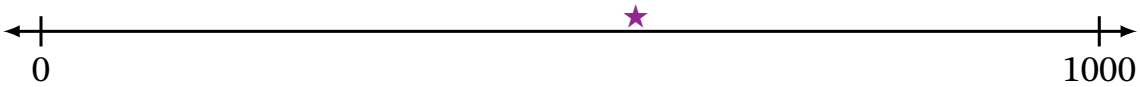

908

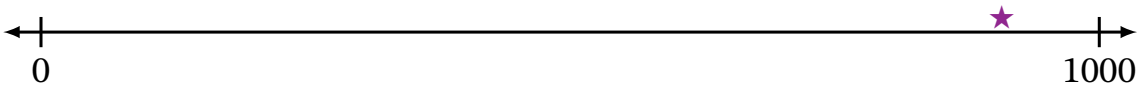

28

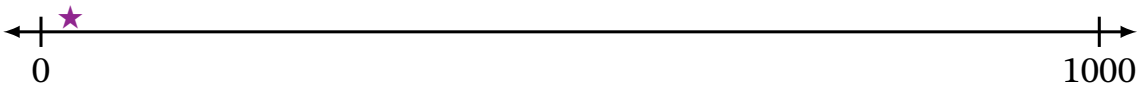

291

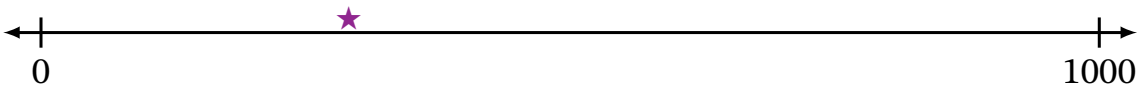

839

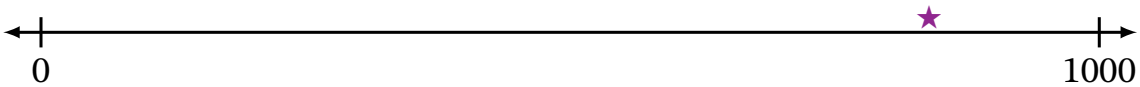

631

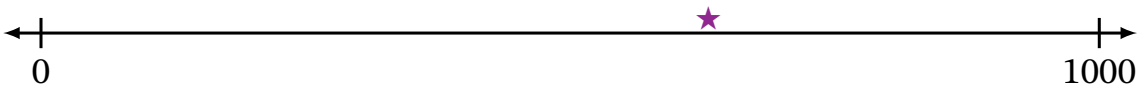

476

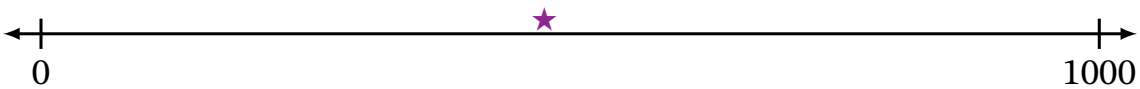

765

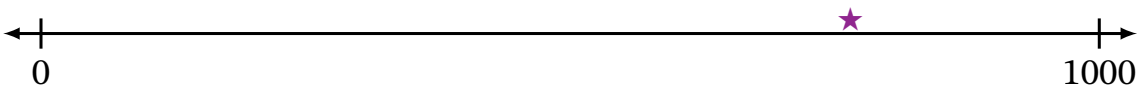