Placing Numbers on Number Lines (G)

Name: _____ Date: _____ Score: _____

Draw a star at the place on the number line where you would find each number.

926
0 1000

343
0 1000

851
0 1000

513
0 1000

185
0 1000

283
0 1000

430
0 1000

82
0 1000

726
0 1000

677
0 1000

Placing Numbers on Number Lines (G) Answers

Name: _____ Date: _____ Score: _____

Draw a star at the place on the number line where you would find each number.

926

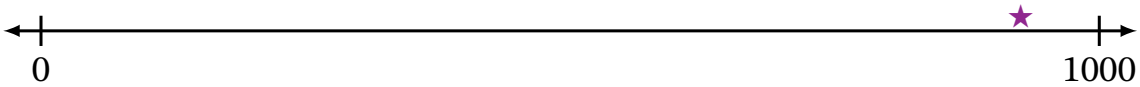

343

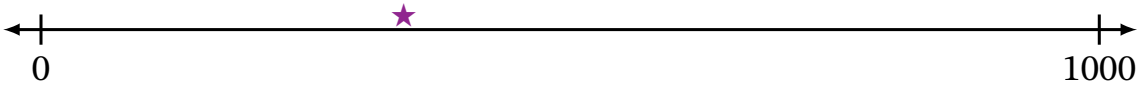

851

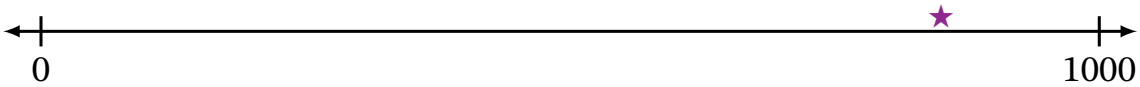

513

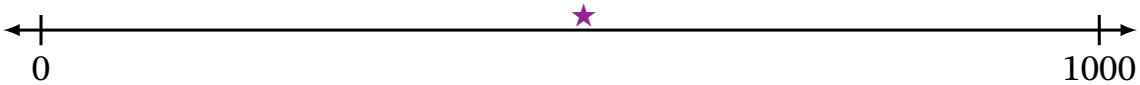

185

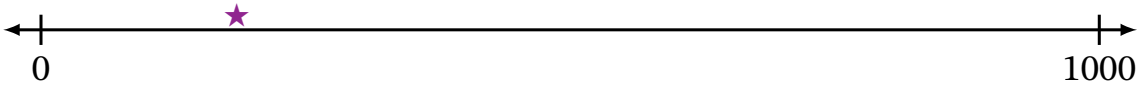

283

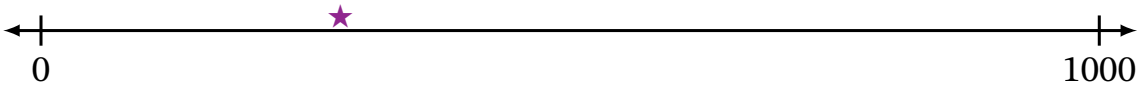

430

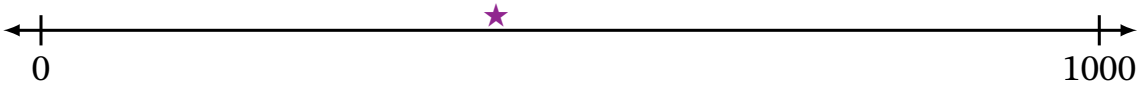

82

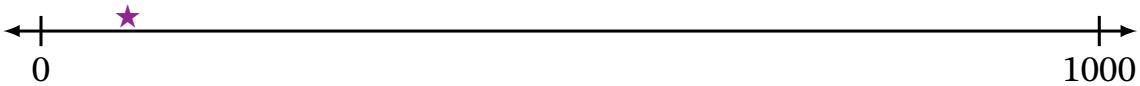

726

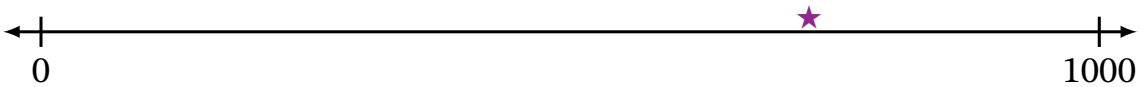

677

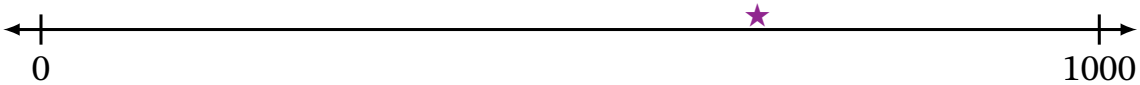