Placing Numbers on Number Lines (H)

Name: _____ Date: _____ Score: _____

Draw a star at the place on the number line where you would find each number.

493

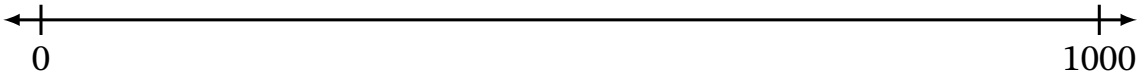

543

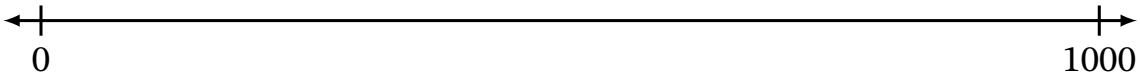

989

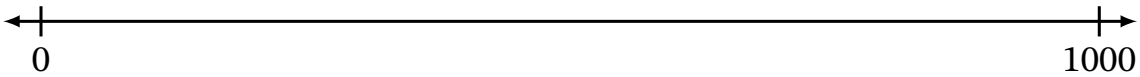

716

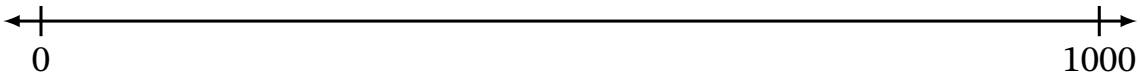

86

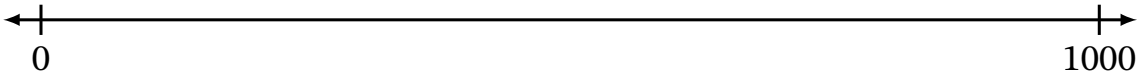

632

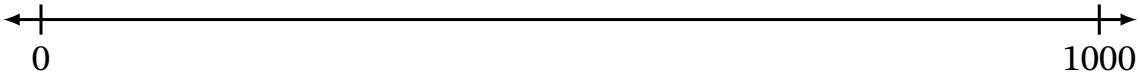

203

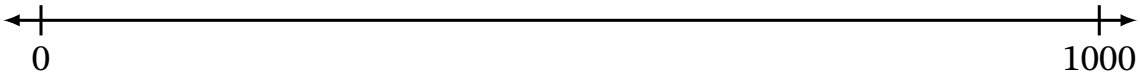

839

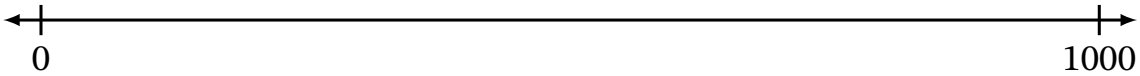

143

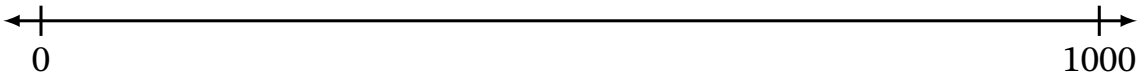

377

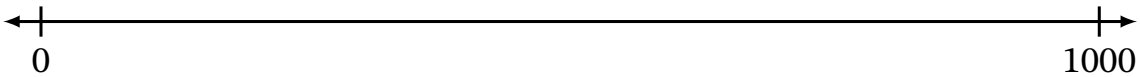

Placing Numbers on Number Lines (H) Answers

Name: _____ Date: _____ Score: _____

Draw a star at the place on the number line where you would find each number.

493

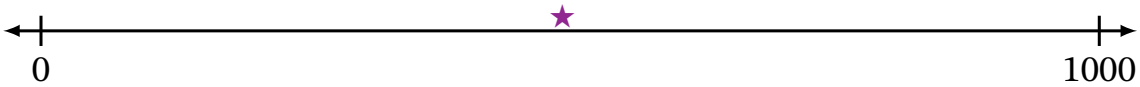

543

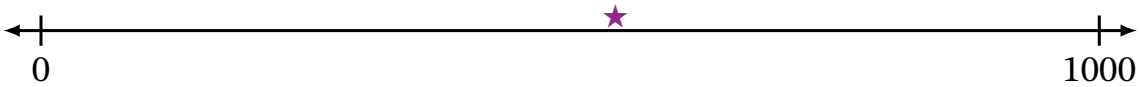

989

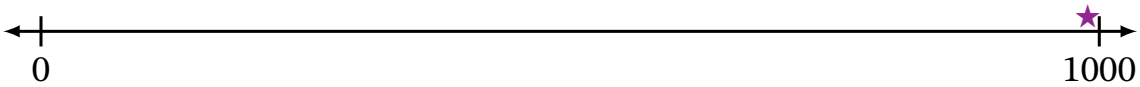

716

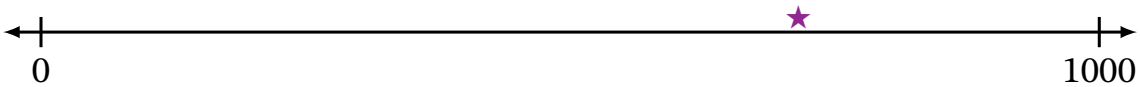

86

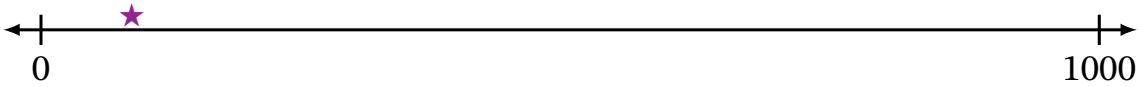

632

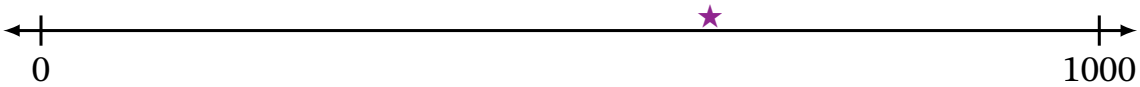

203

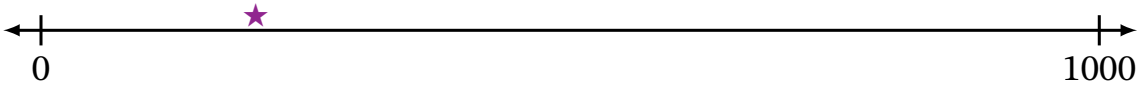

839

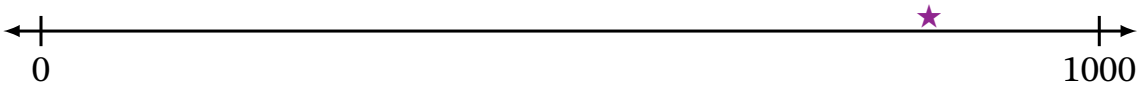

143

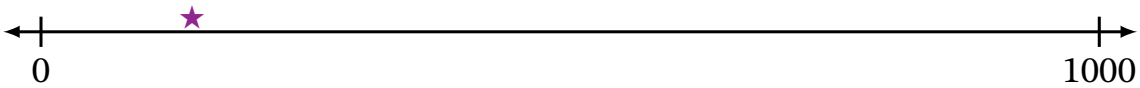

377

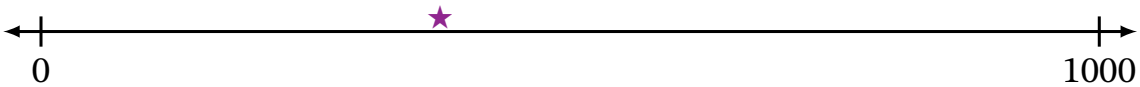