# Placing Numbers on Number Lines (I)

Name: _____ Date: _____ Score: _____

Draw a star at the place on the number line where you would find each number.

346

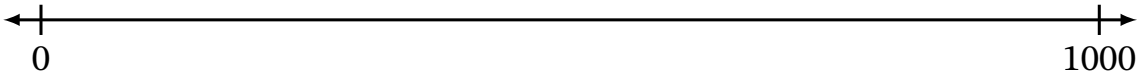


659

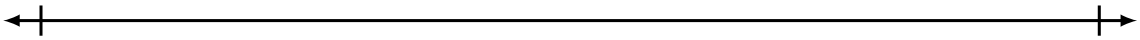


206

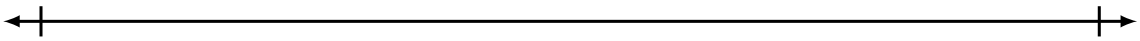


35

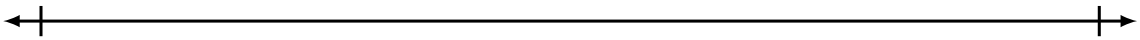


735

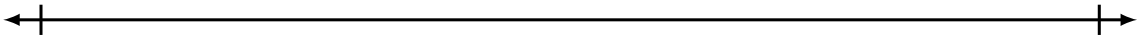


468

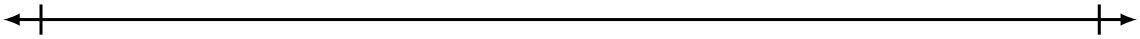


923

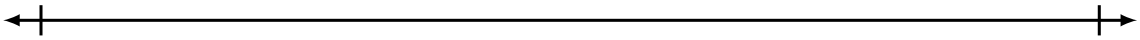


803

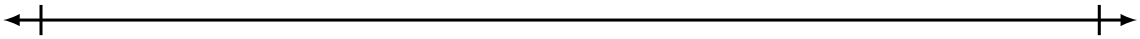


560

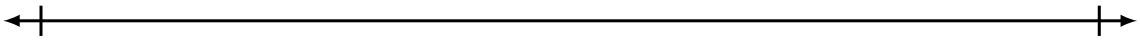


145

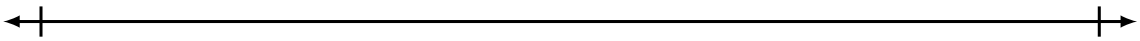

# Placing Numbers on Number Lines (I) Answers

Name: _____ Date: _____ Score: _____

Draw a star at the place on the number line where you would find each number.

346

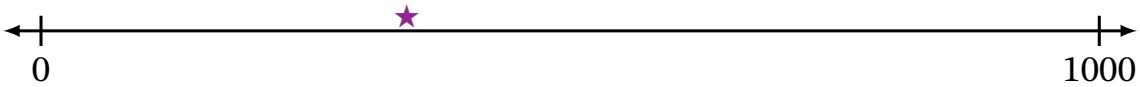


659

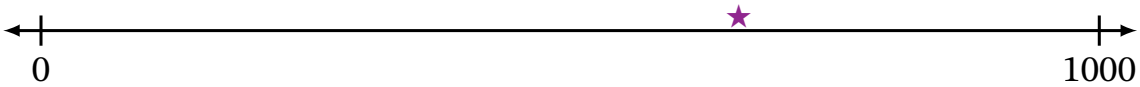


206

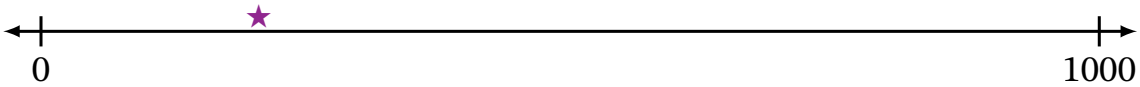


35

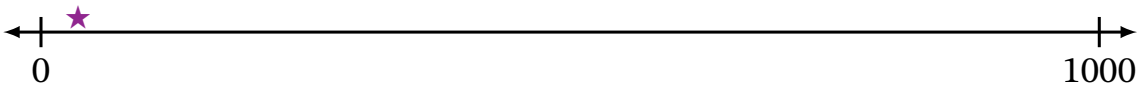


735

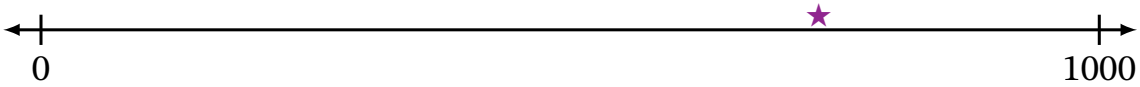


468

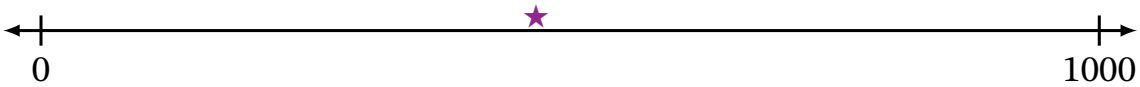


923

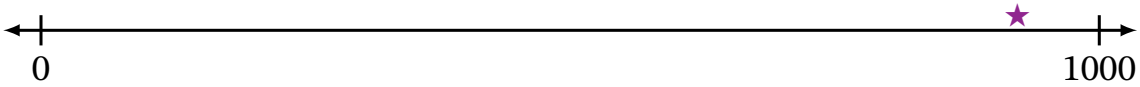


803

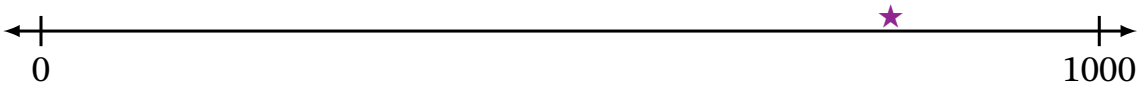


560

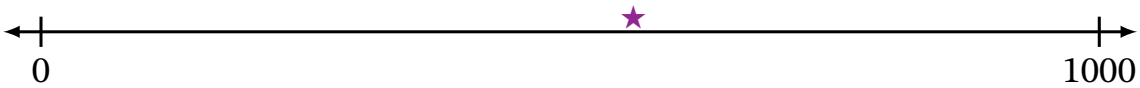


145

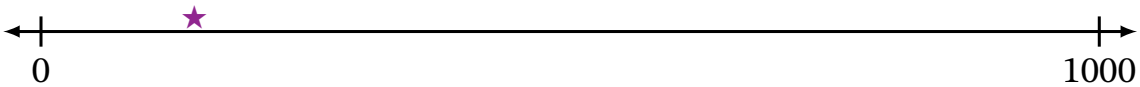