Placing Numbers on Number Lines (A)

Name: _____ Date: _____ Score: _____

Draw a star at the place on the number line where you would find each number.

879

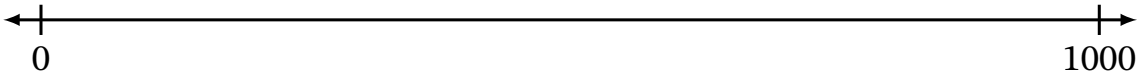

409

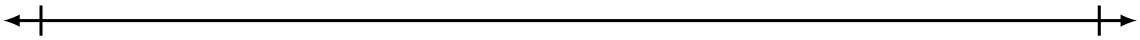

379

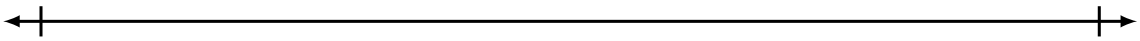

89

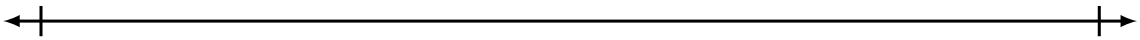

783

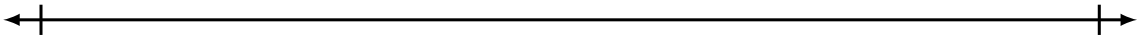

155

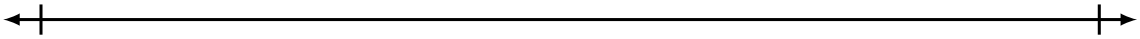

677

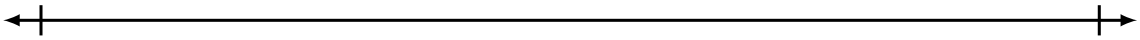

245

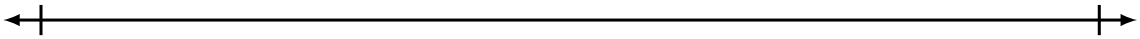

534

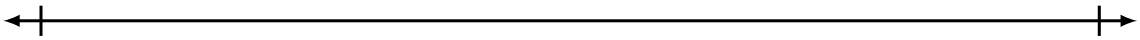

929

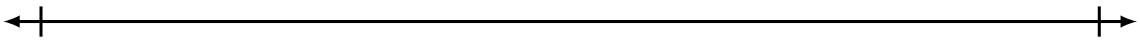

Placing Numbers on Number Lines (A) Answers

Name: _____ Date: _____ Score: _____

Draw a star at the place on the number line where you would find each number.

879

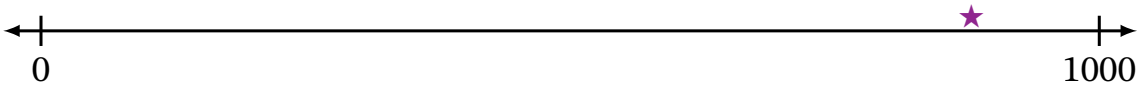

409

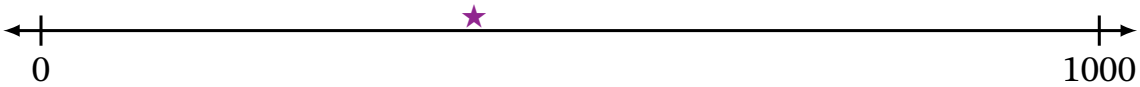

379

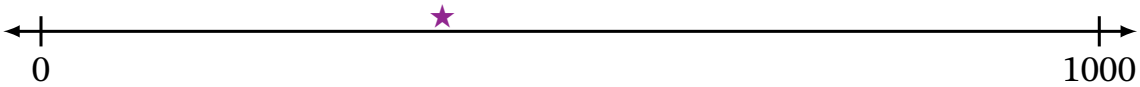

89

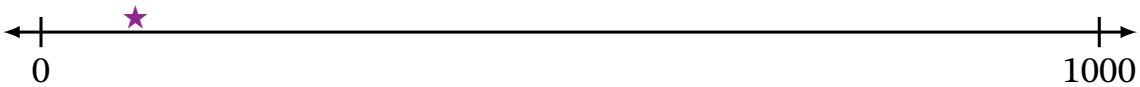

783

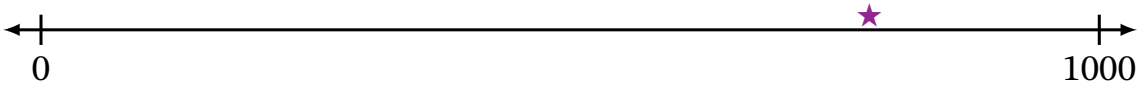

155

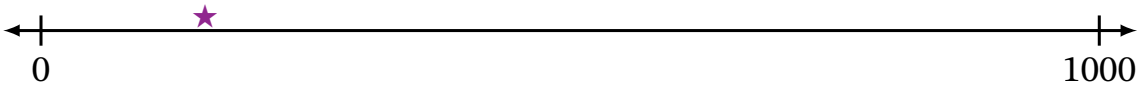

677

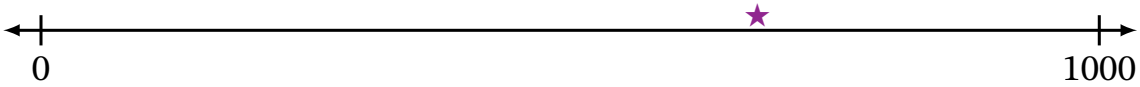

245

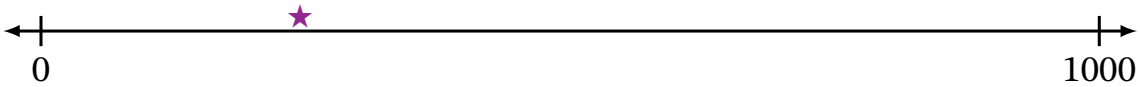

534

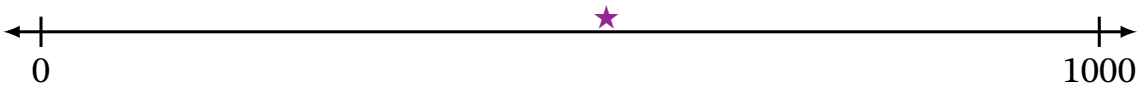

929

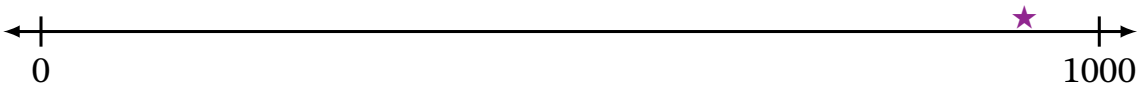

Placing Numbers on Number Lines (B)

Name: _____ Date: _____ Score: _____

Draw a star at the place on the number line where you would find each number.

91

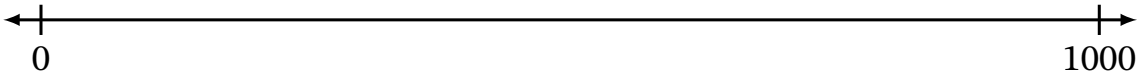

772

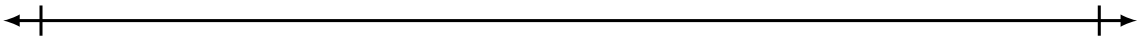

378

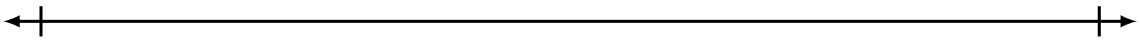

158

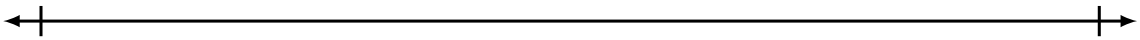

450

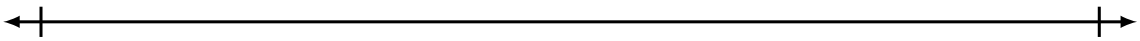

879

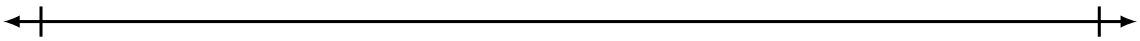

520

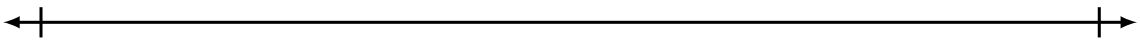

669

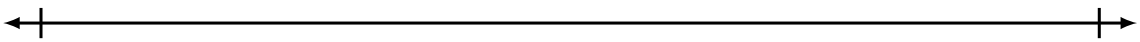

980

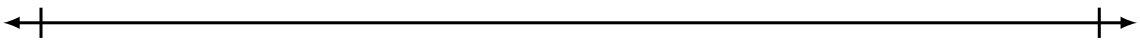

288

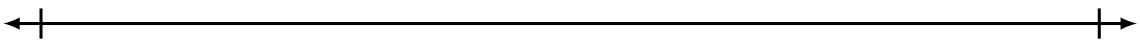

Placing Numbers on Number Lines (B) Answers

Name: _____ Date: _____ Score: _____

Draw a star at the place on the number line where you would find each number.

91

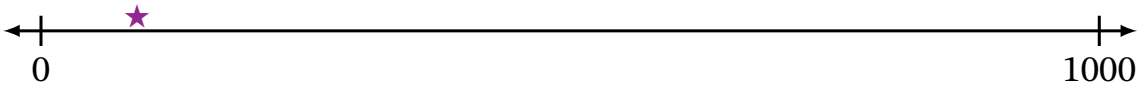

772

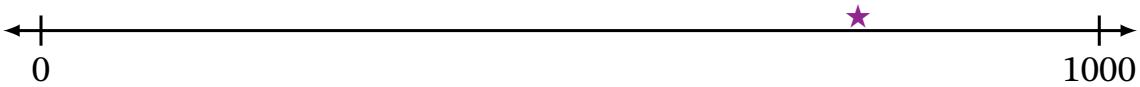

378

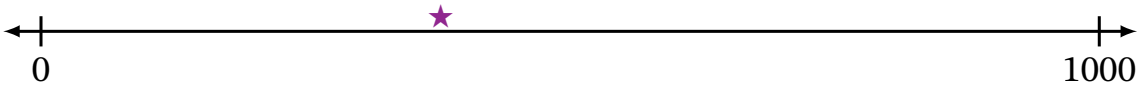

158

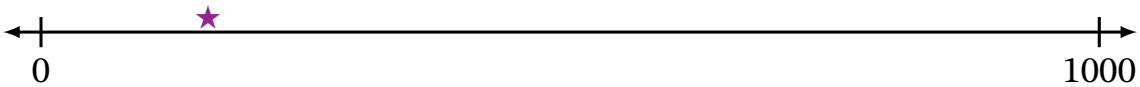

450

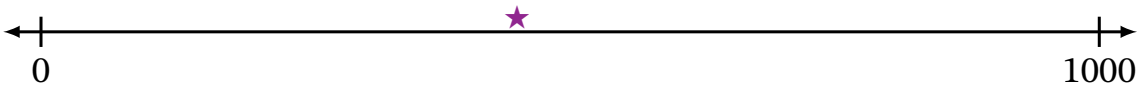

879

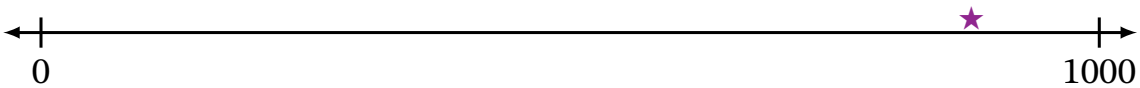

520

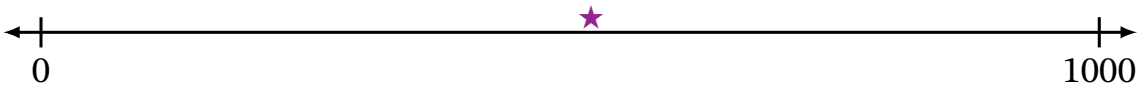

669

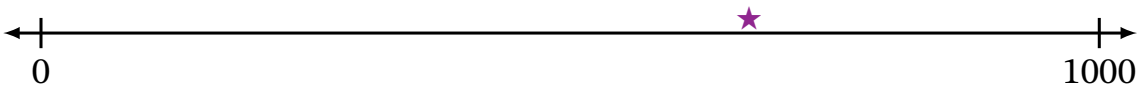

980

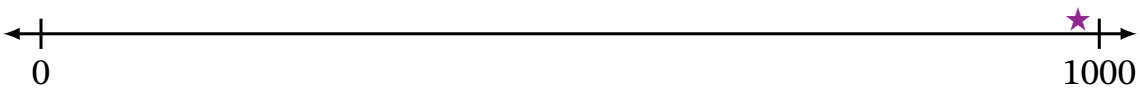

288

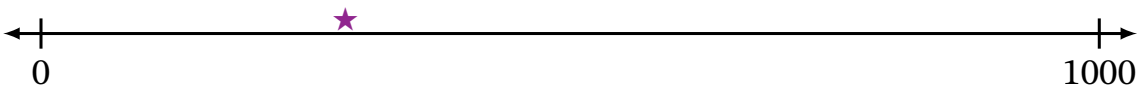

Placing Numbers on Number Lines (C)

Name: _____ Date: _____ Score: _____

Draw a star at the place on the number line where you would find each number.

382

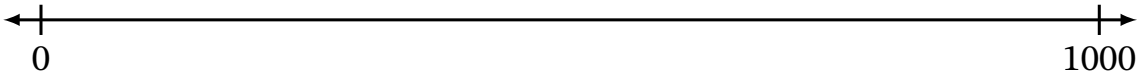

526

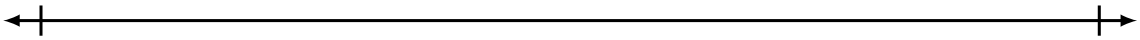

199

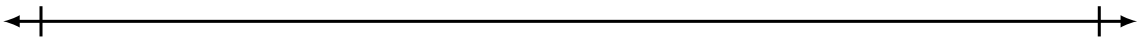

219

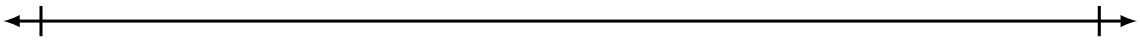

848

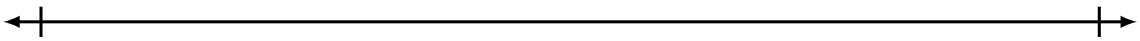

935

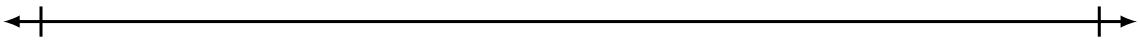

474

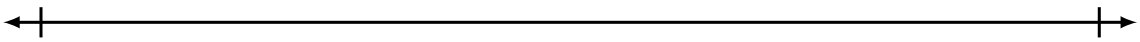

757

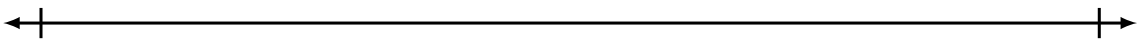

54

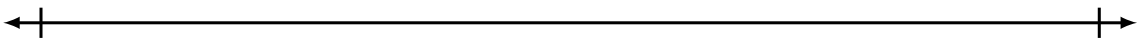

685

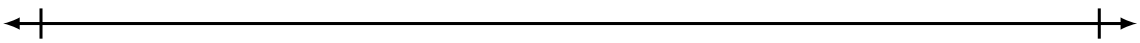

Placing Numbers on Number Lines (C) Answers

Name: _____ Date: _____ Score: _____

Draw a star at the place on the number line where you would find each number.

382

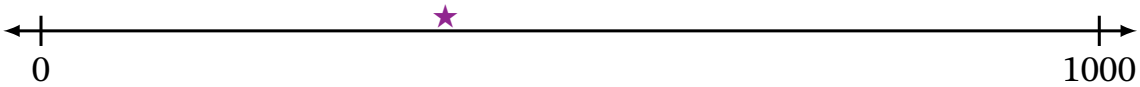

526

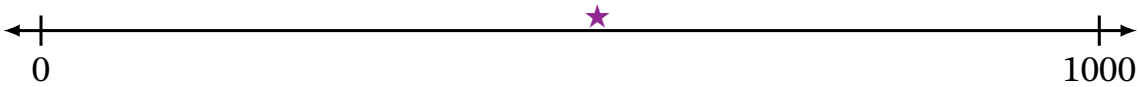

199

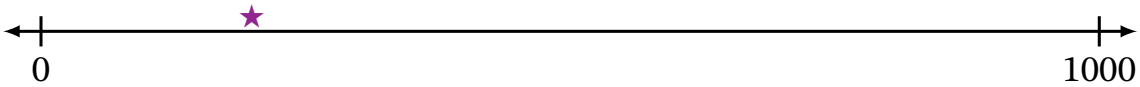

219

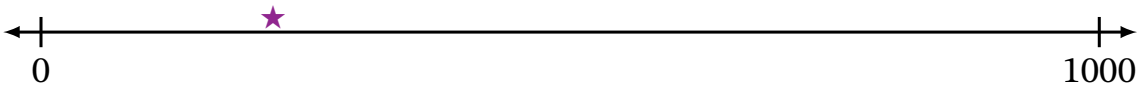

848

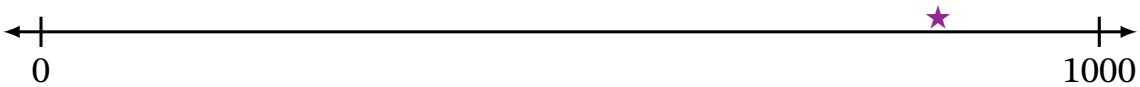

935

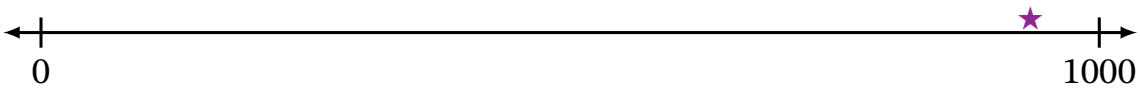

474

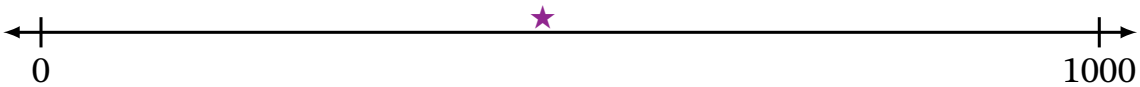

757

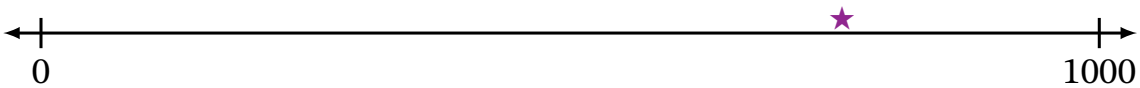

54

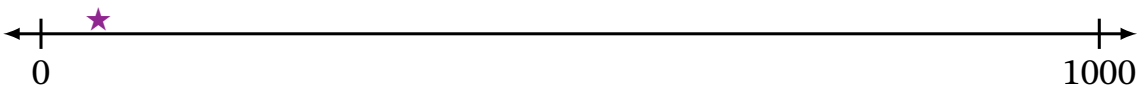

685

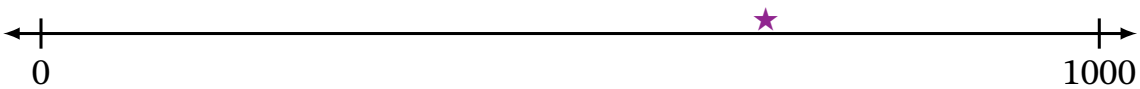

Placing Numbers on Number Lines (D)

Name: _____ Date: _____ Score: _____

Draw a star at the place on the number line where you would find each number.

158
0 1000

374
0 1000

562
0 1000

908
0 1000

28
0 1000

291
0 1000

839
0 1000

631
0 1000

476
0 1000

765
0 1000

Placing Numbers on Number Lines (D) Answers

Name: _____ Date: _____ Score: _____

Draw a star at the place on the number line where you would find each number.

158

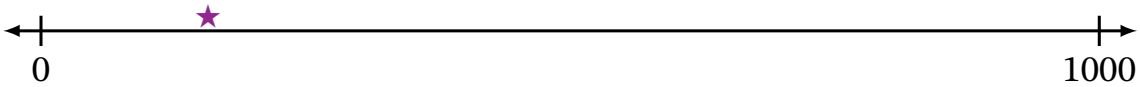

374

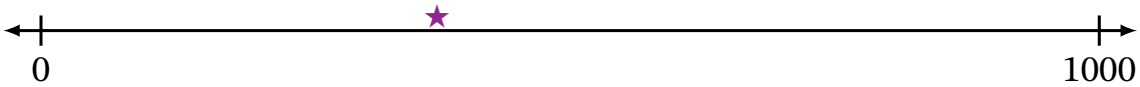

562

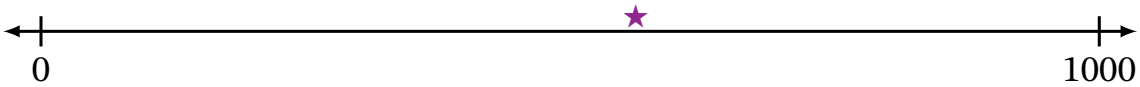

908

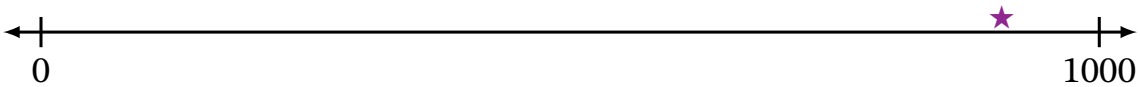

28

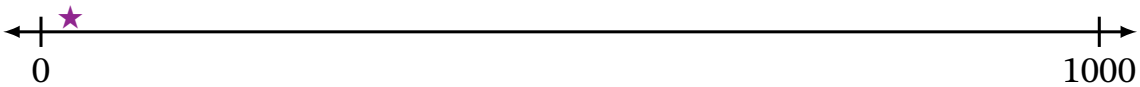

291

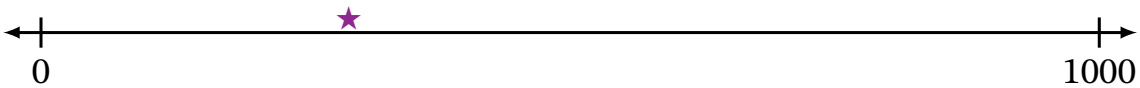

839

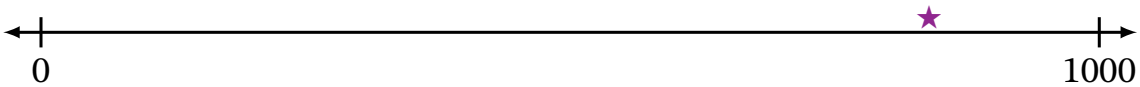

631

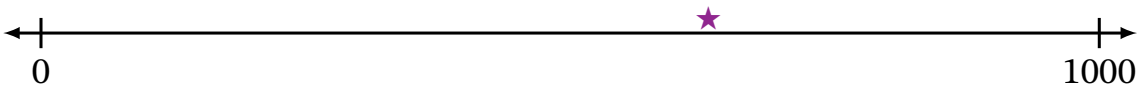

476

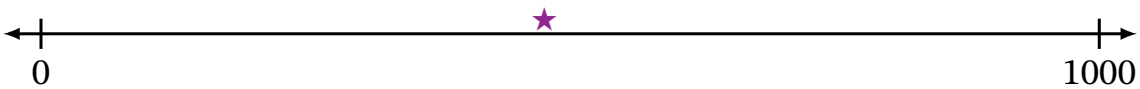

765

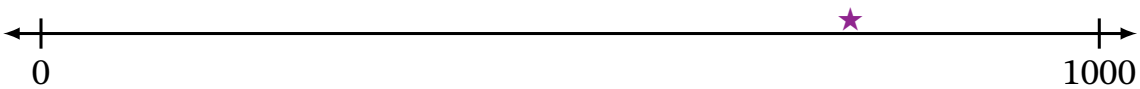

Placing Numbers on Number Lines (E)

Name: _____ Date: _____ Score: _____

Draw a star at the place on the number line where you would find each number.

156

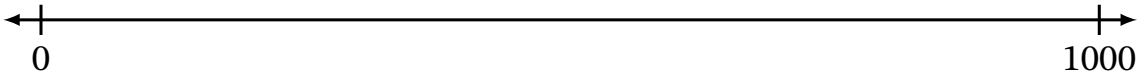

366

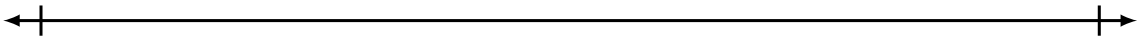

695

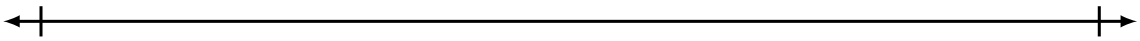

446

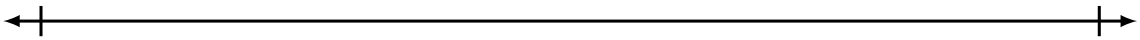

786

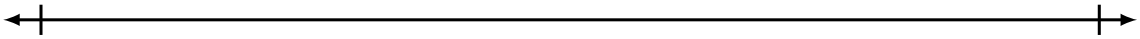

518

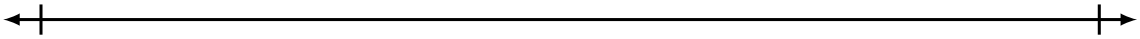

230

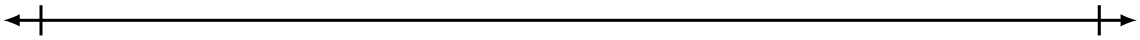

31

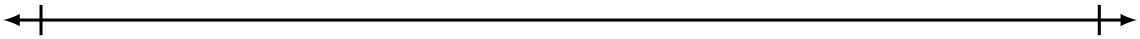

828

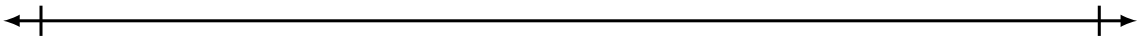

929

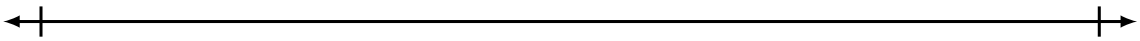

Placing Numbers on Number Lines (E) Answers

Name: _____ Date: _____ Score: _____

Draw a star at the place on the number line where you would find each number.

156

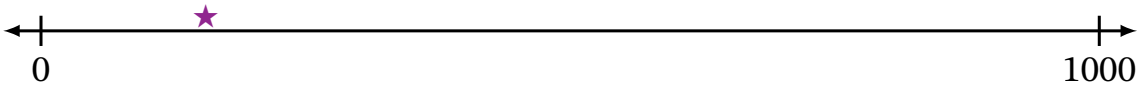

366

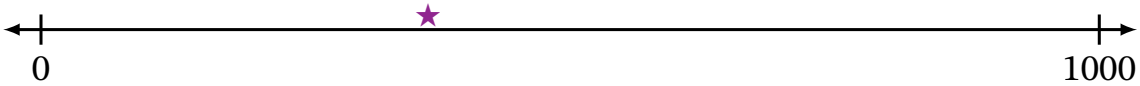

695

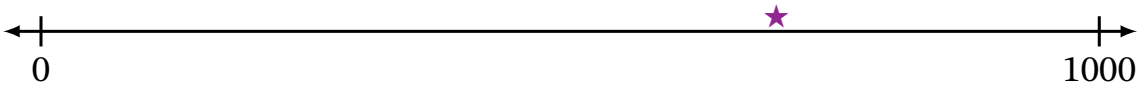

446

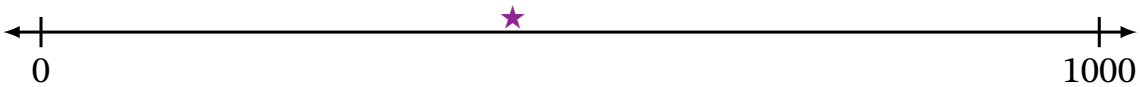

786

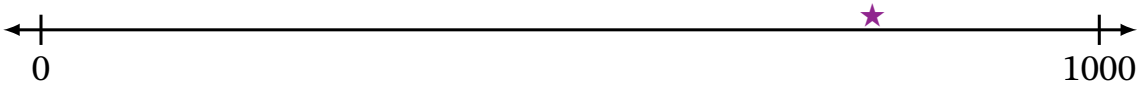

518

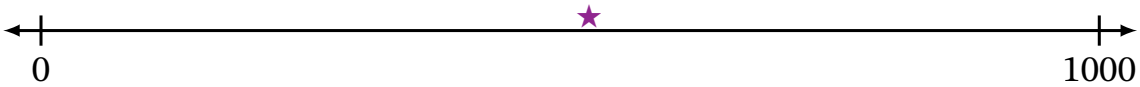

230

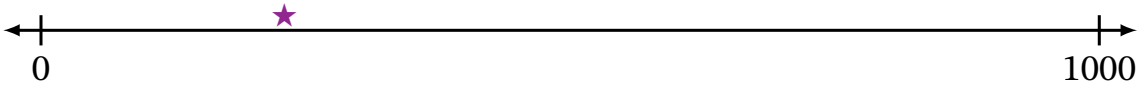

31

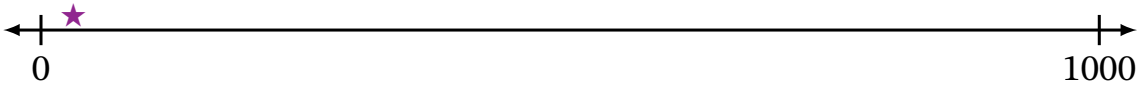

828

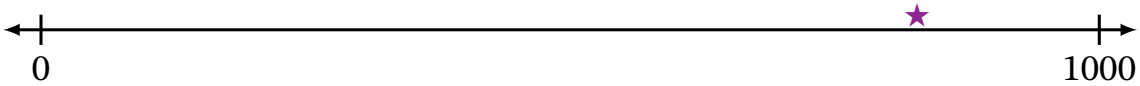

929

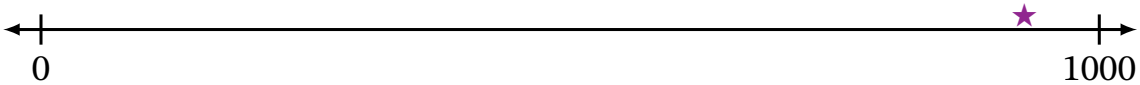

Placing Numbers on Number Lines (F)

Name: _____ Date: _____ Score: _____

Draw a star at the place on the number line where you would find each number.

992
0 1000

214
0 1000

571
0 1000

349
0 1000

481
0 1000

116
0 1000

794
0 1000

889
0 1000

662
0 1000

6
0 1000

Placing Numbers on Number Lines (F) Answers

Name: _____ Date: _____ Score: _____

Draw a star at the place on the number line where you would find each number.

992

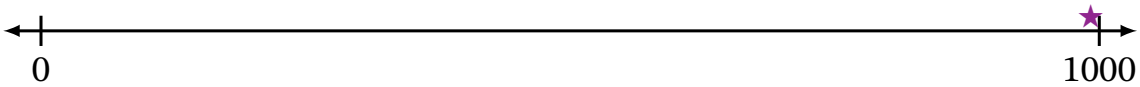

214

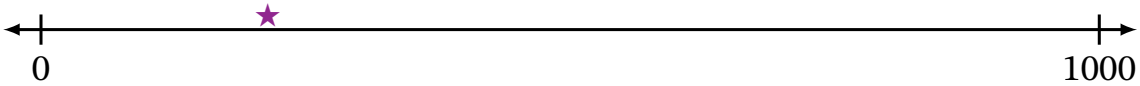

571

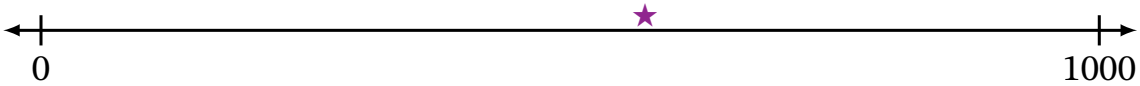

349

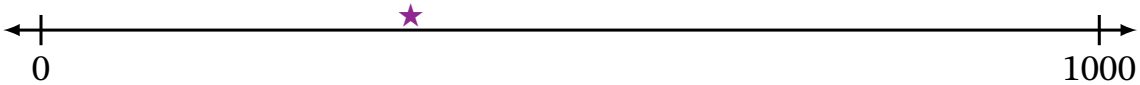

481

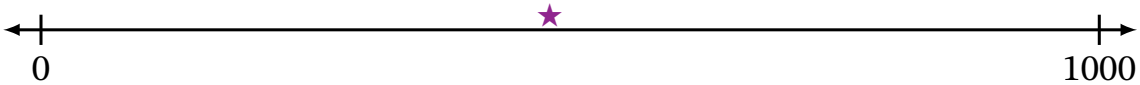

116

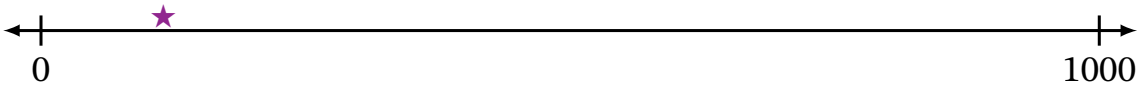

794

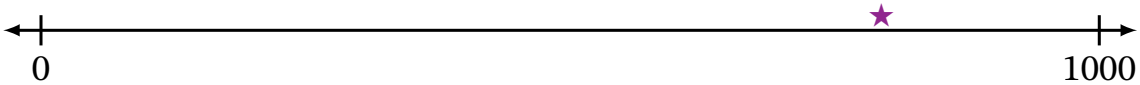

889

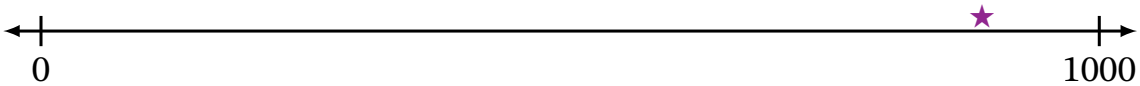

662

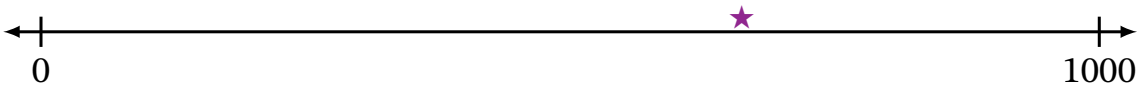

6

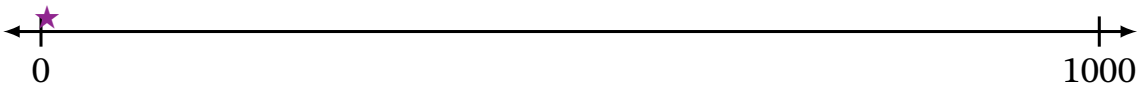

Placing Numbers on Number Lines (G)

Name: _____ Date: _____ Score: _____

Draw a star at the place on the number line where you would find each number.

926
0 1000

343
0 1000

851
0 1000

513
0 1000

185
0 1000

283
0 1000

430
0 1000

82
0 1000

726
0 1000

677
0 1000

Placing Numbers on Number Lines (G) Answers

Name: _____ Date: _____ Score: _____

Draw a star at the place on the number line where you would find each number.

926

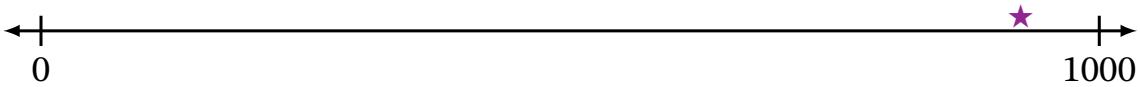

343

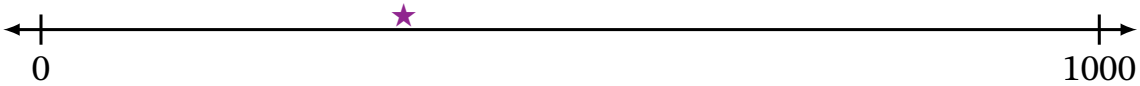

851

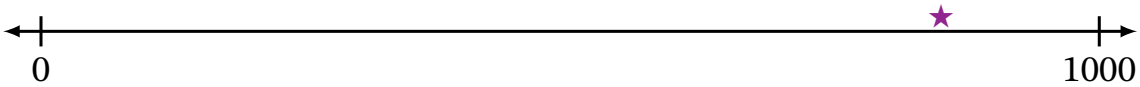

513

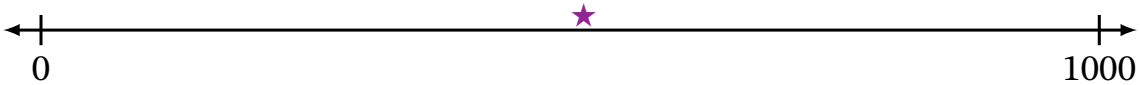

185

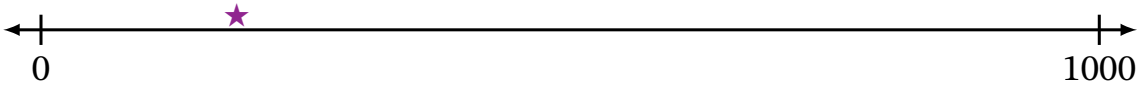

283

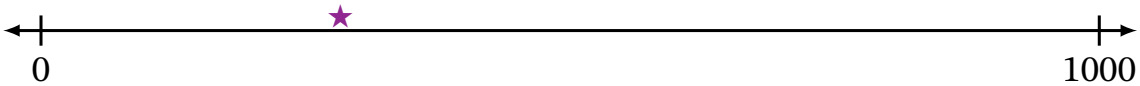

430

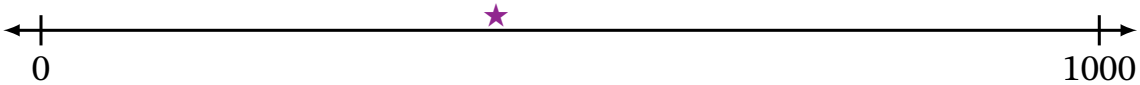

82

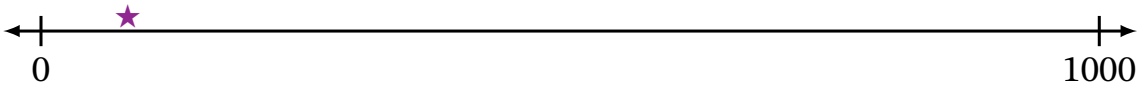

726

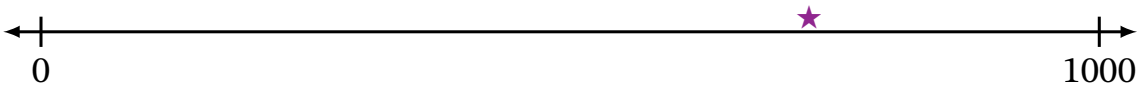

677

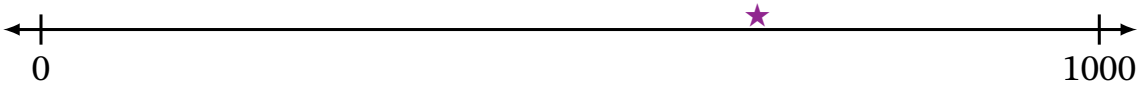

Placing Numbers on Number Lines (H)

Name: _____ Date: _____ Score: _____

Draw a star at the place on the number line where you would find each number.

493

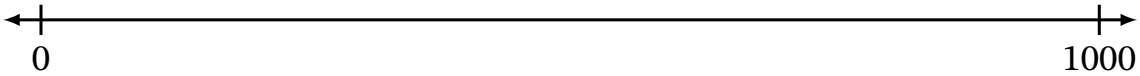

543

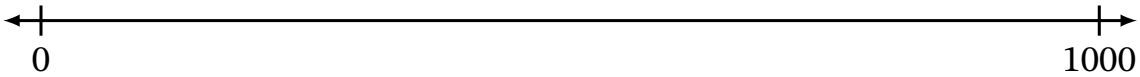

989

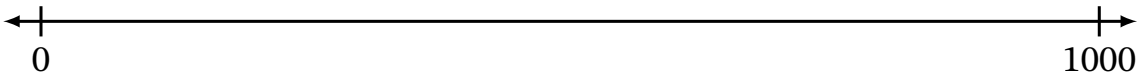

716

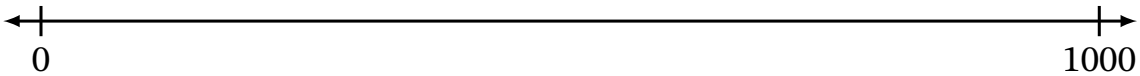

86

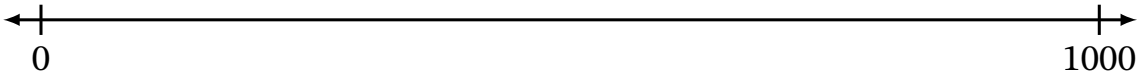

632

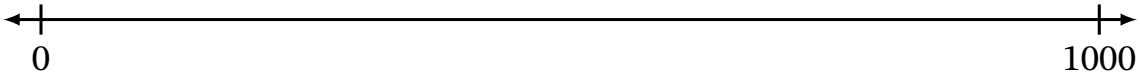

203

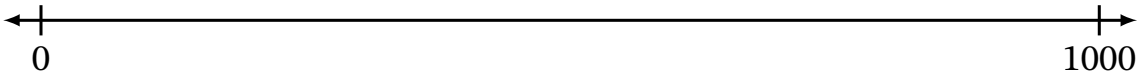

839

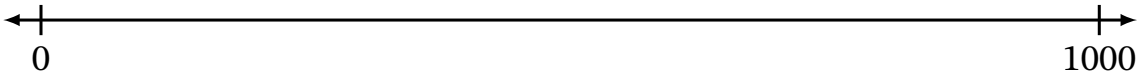

143

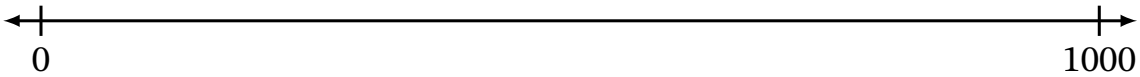

377

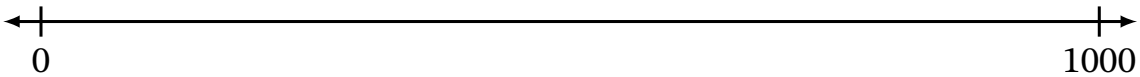

Placing Numbers on Number Lines (H) Answers

Name: _____ Date: _____ Score: _____

Draw a star at the place on the number line where you would find each number.

493

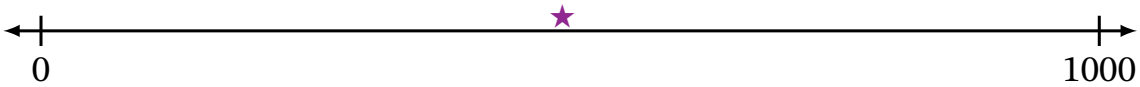

543

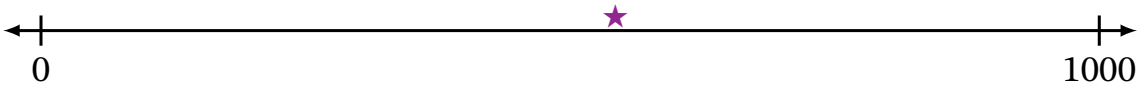

989

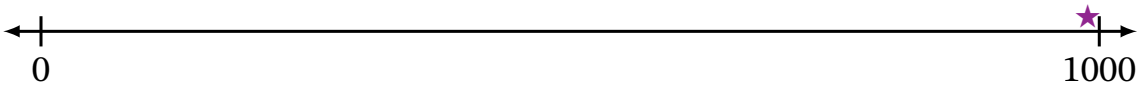

716

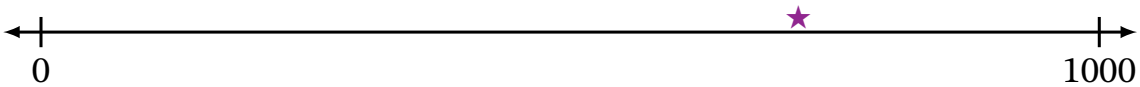

86

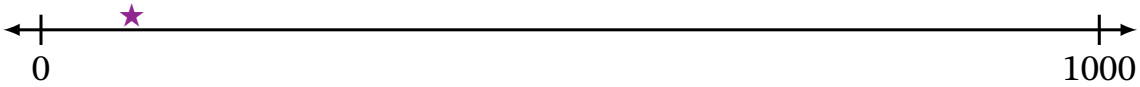

632

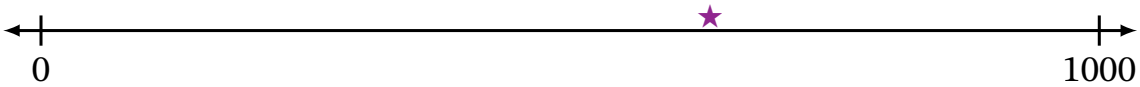

203

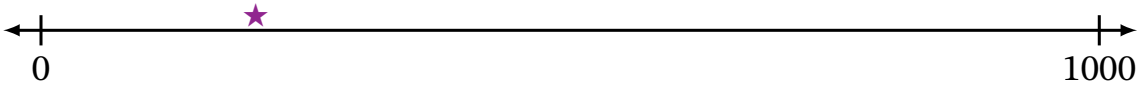

839

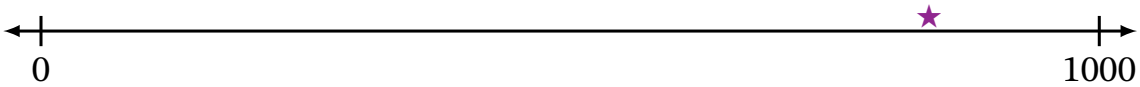

143

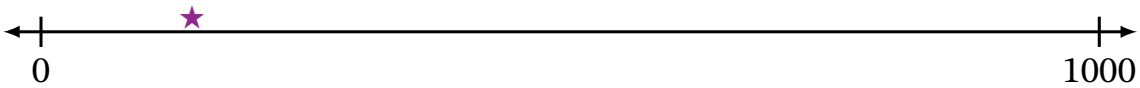

377

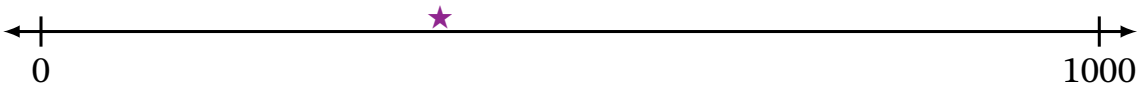

Placing Numbers on Number Lines (I)

Name: _____ Date: _____ Score: _____

Draw a star at the place on the number line where you would find each number.

346

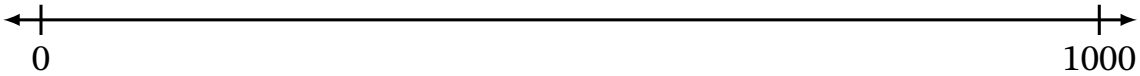

659

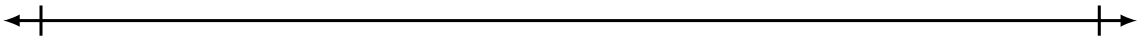

206

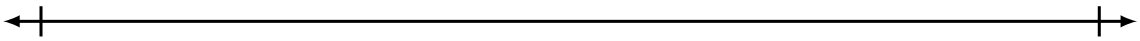

35

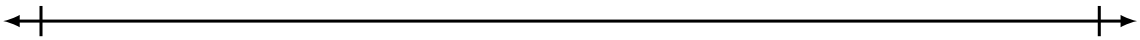

735

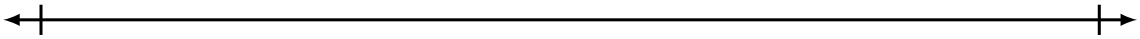

468

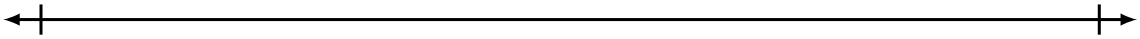

923

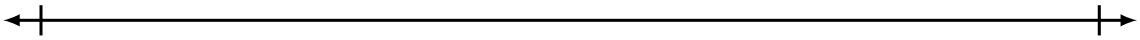

803

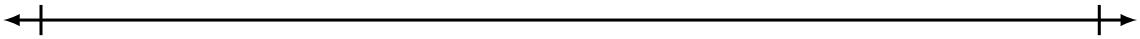

560

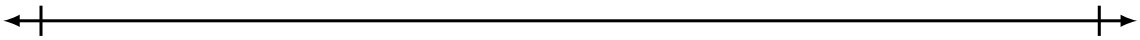

145

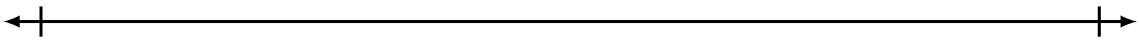

Placing Numbers on Number Lines (I) Answers

Name: _____ Date: _____ Score: _____

Draw a star at the place on the number line where you would find each number.

346

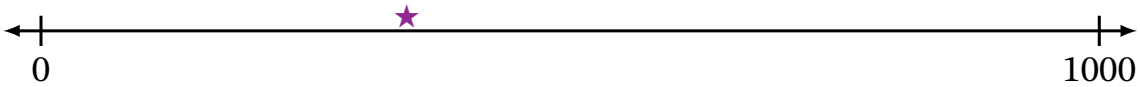

659

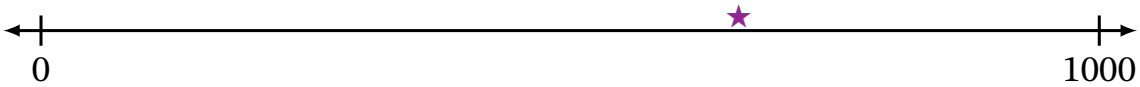

206

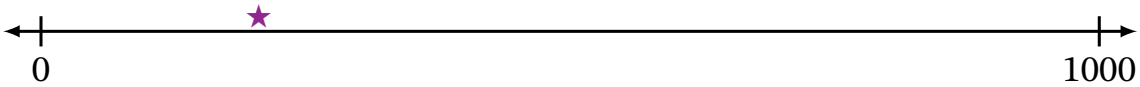

35

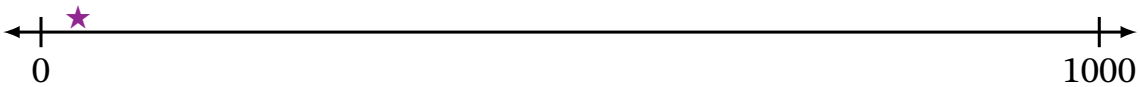

735

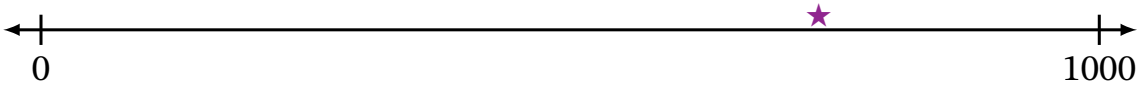

468

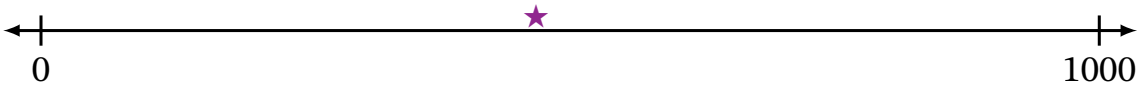

923

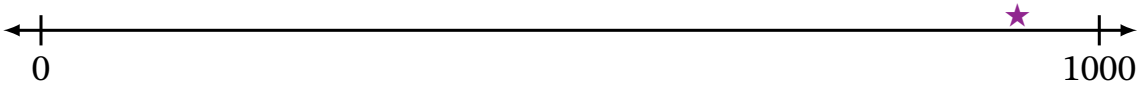

803

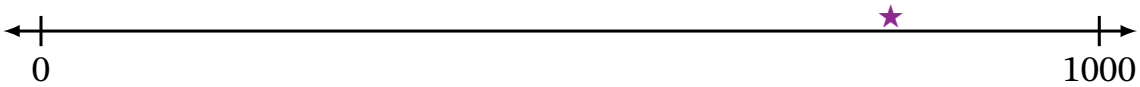

560

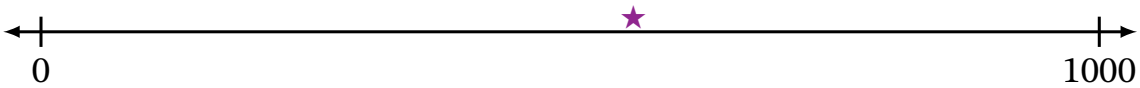

145

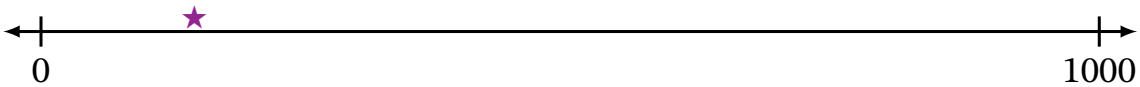

Placing Numbers on Number Lines (J)

Name: _____ Date: _____ Score: _____

Draw a star at the place on the number line where you would find each number.

156
0 1000

922
0 1000

475
0 1000

355
0 1000

685
0 1000

87
0 1000

563
0 1000

284
0 1000

716
0 1000

827
0 1000

Placing Numbers on Number Lines (J) Answers

Name: _____ Date: _____ Score: _____

Draw a star at the place on the number line where you would find each number.

156

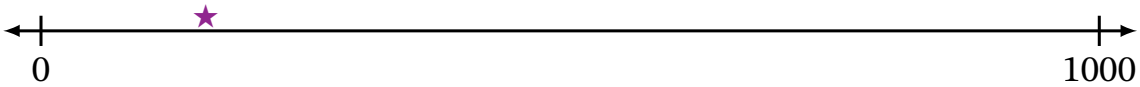

922

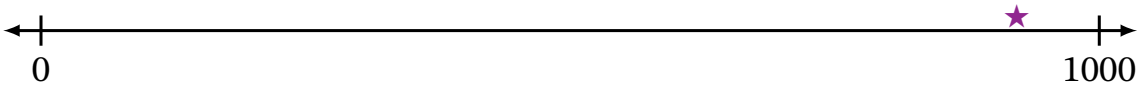

475

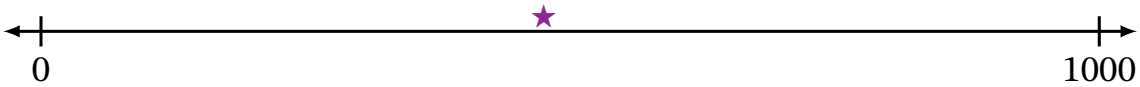

355

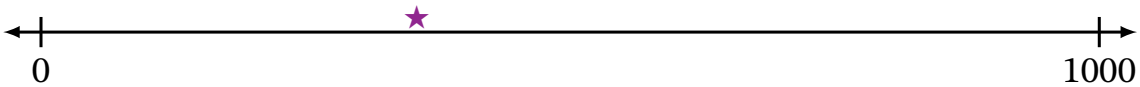

685

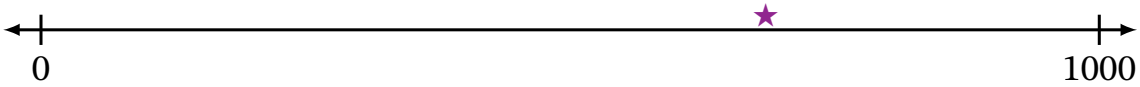

87

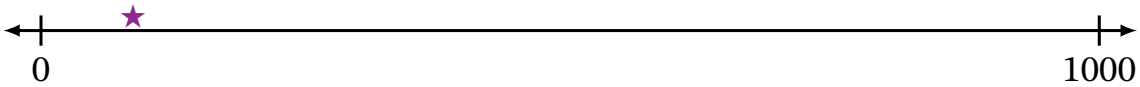

563

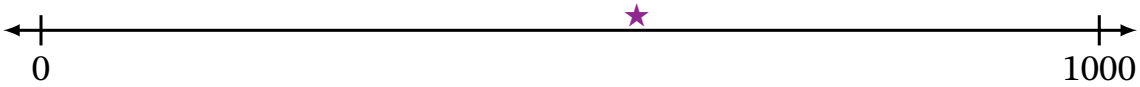

284

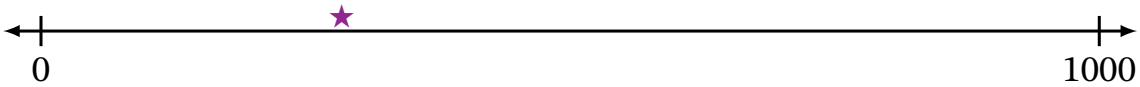

716

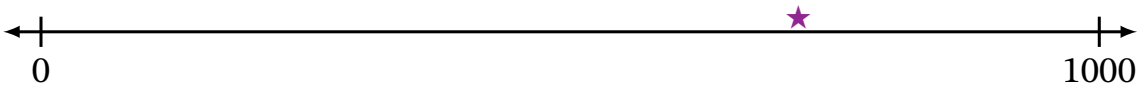

827

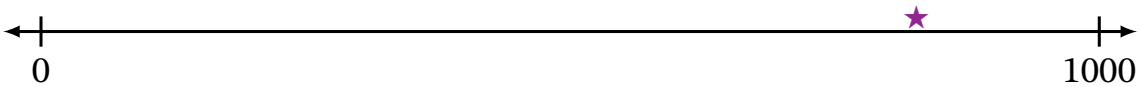