Placing Numbers on Number Lines (B)

Name: _____ Date: _____ Score: _____

Draw a star at the place on the number line where you would find each number.

4701

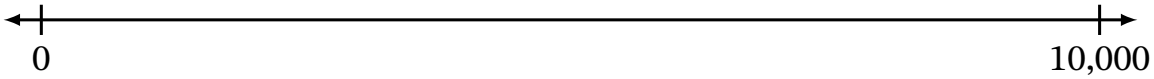

9124

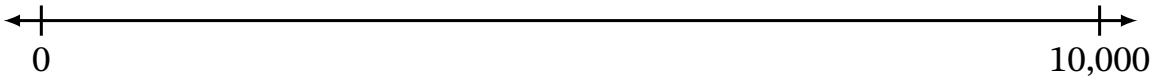

1792

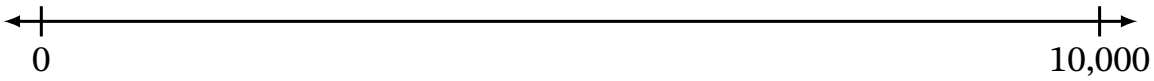

8598

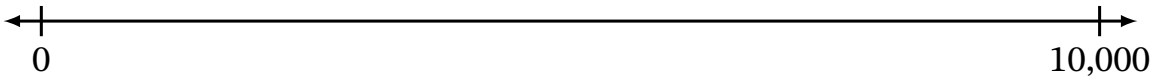

2094

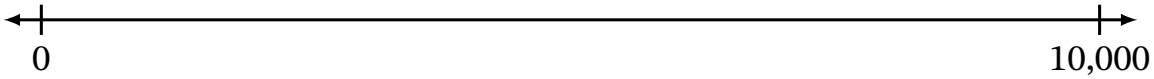

7174

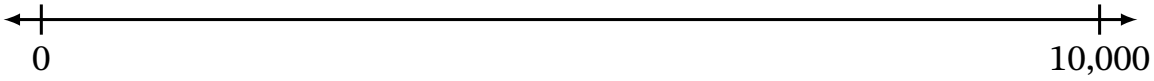

5523

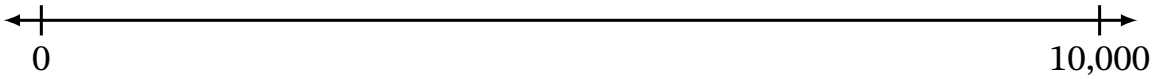

233

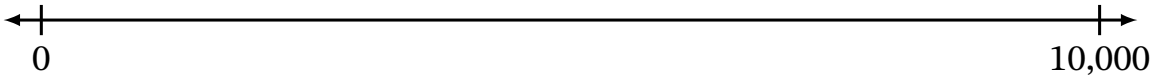

6823

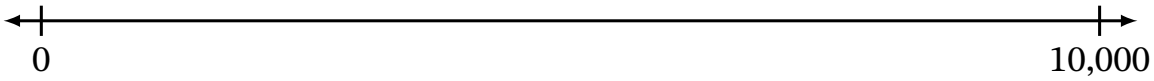

3555

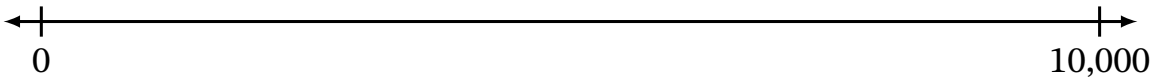

Placing Numbers on Number Lines (B) Answers

Name: _____ Date: _____ Score: _____

Draw a star at the place on the number line where you would find each number.

4701

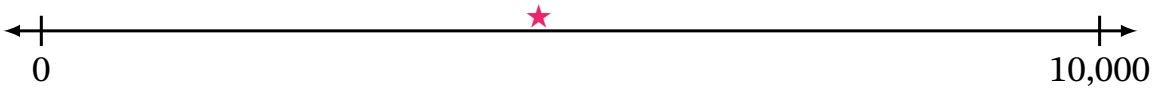

9124

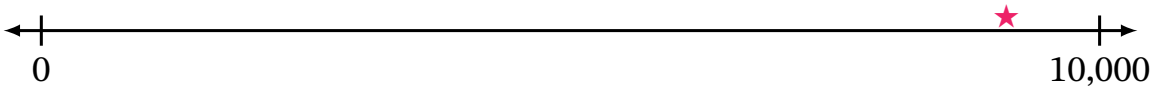

1792

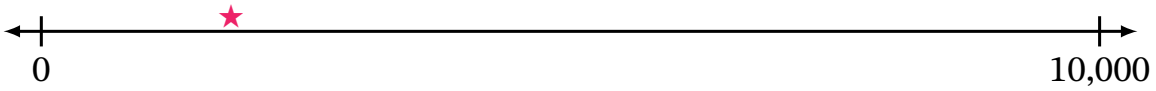

8598

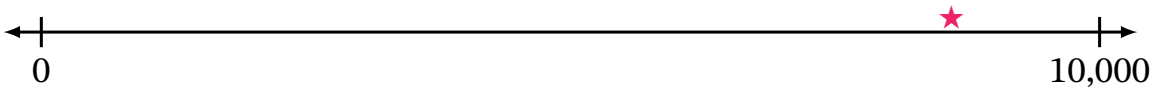

2094

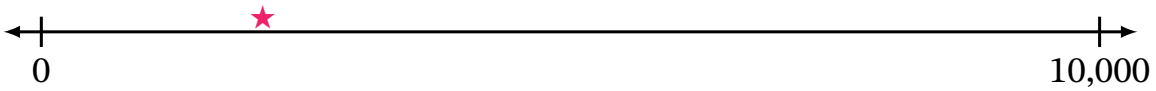

7174

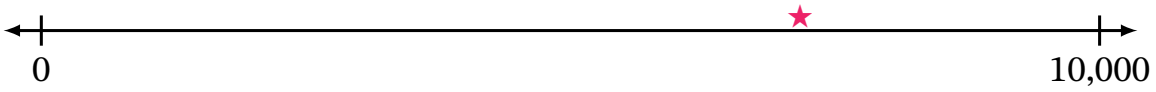

5523

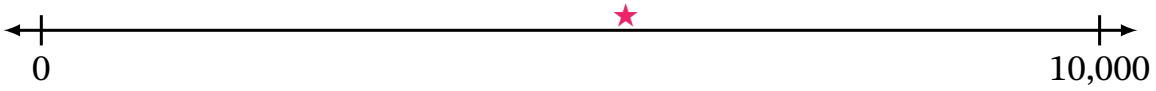

233

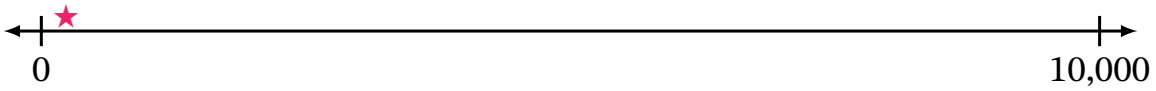

6823

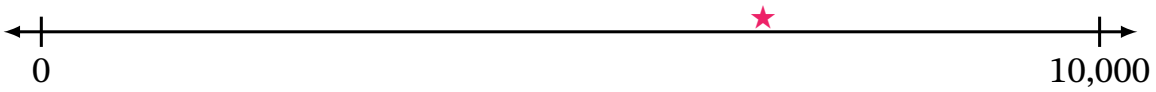

3555

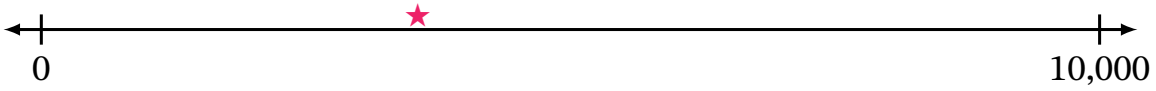