Placing Numbers on Number Lines (D)

Name: _____ Date: _____ Score: _____

Draw a star at the place on the number line where you would find each number.

4389

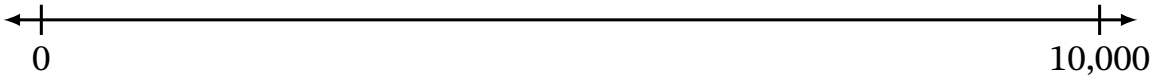

8538

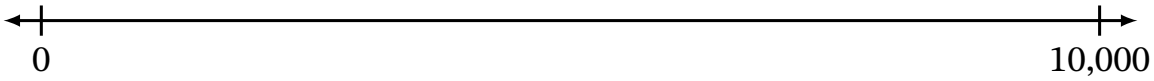

2352

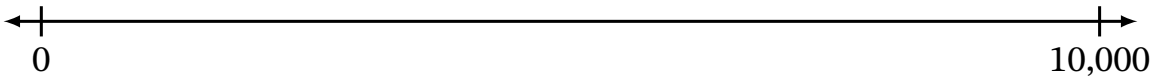

7919

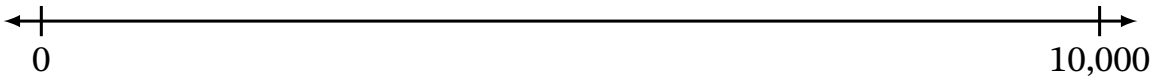

9298

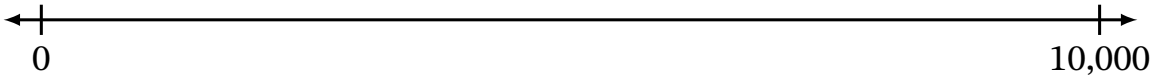

6193

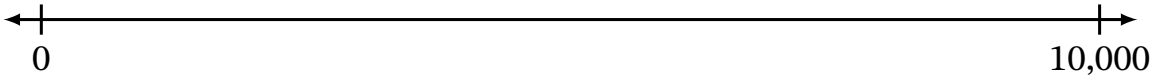

5983

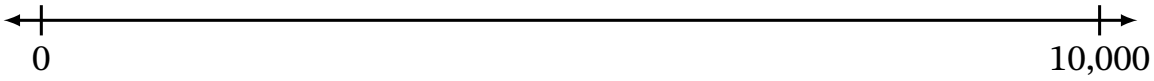

3333

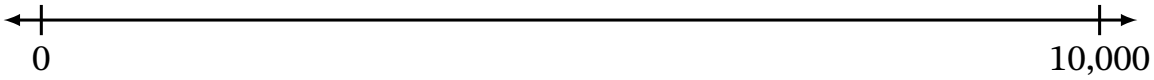

962

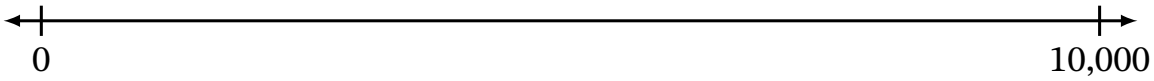

1761

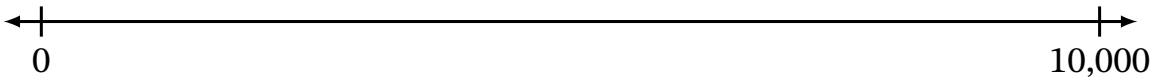

Placing Numbers on Number Lines (D) Answers

Name: _____ Date: _____ Score: _____

Draw a star at the place on the number line where you would find each number.

4389

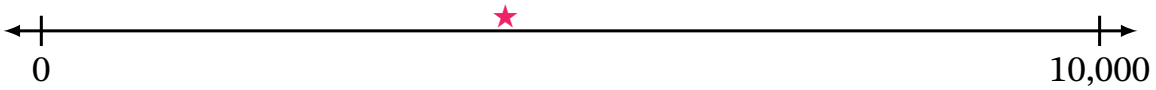

8538

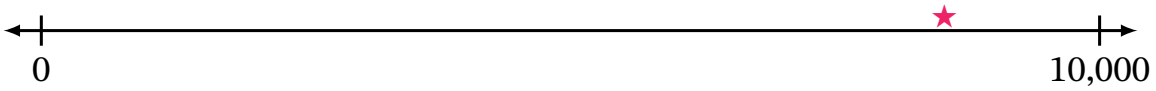

2352

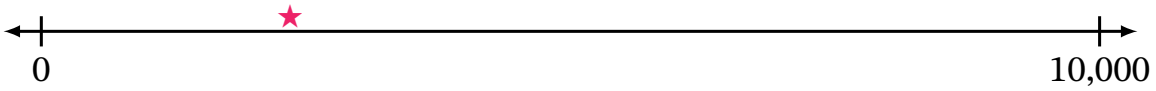

7919

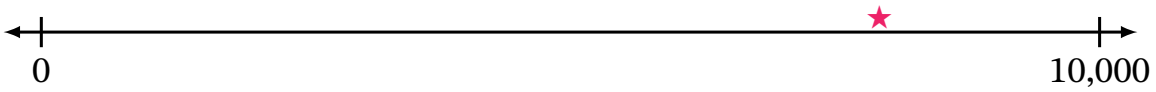

9298

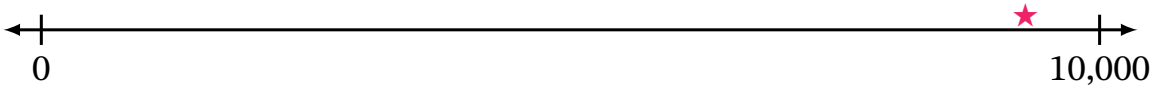

6193

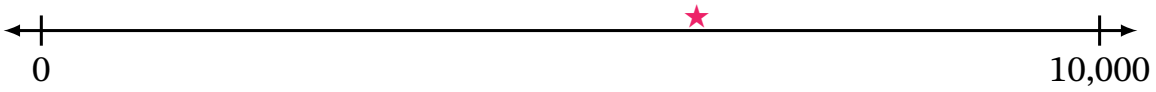

5983

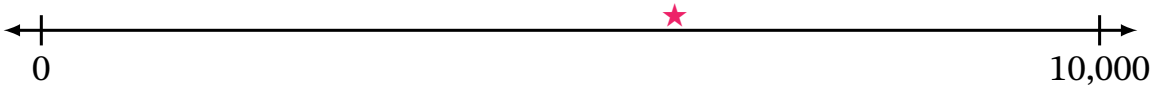

3333

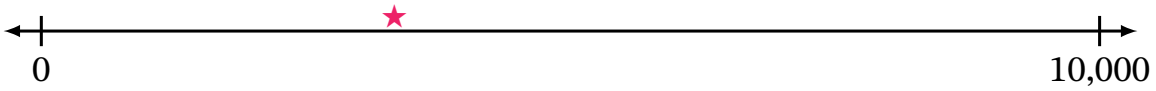

962

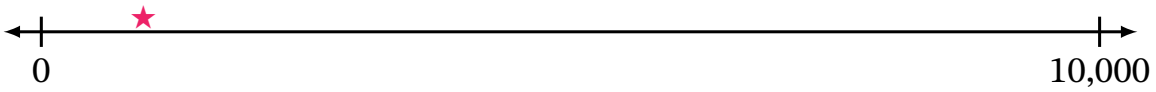

1761

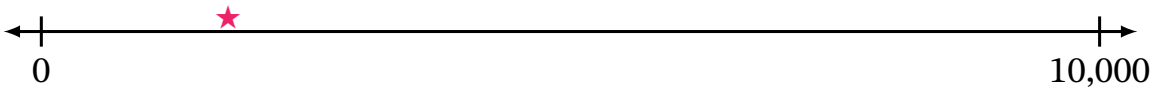