Placing Numbers on Number Lines (G)

Name: _____ Date: _____ Score: _____

Draw a star at the place on the number line where you would find each number.

3370

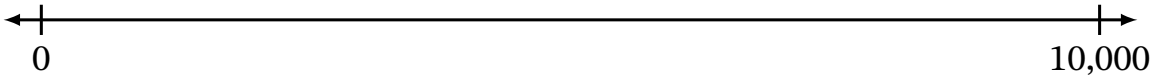

4266

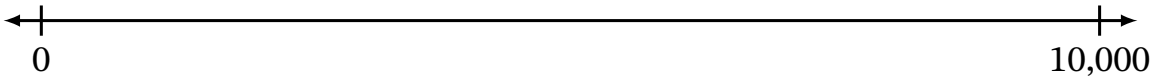

7514

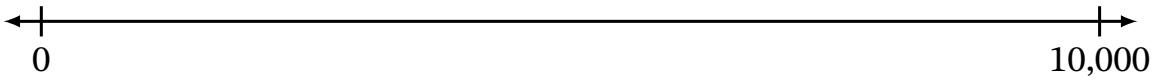

598

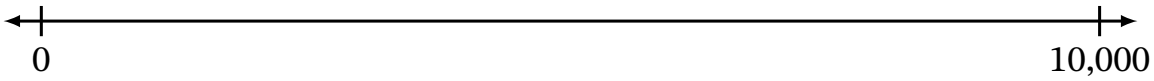

5407

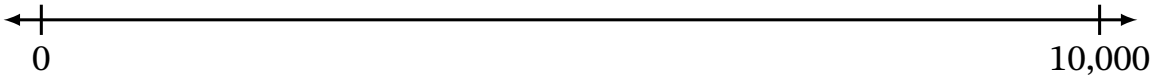

8091

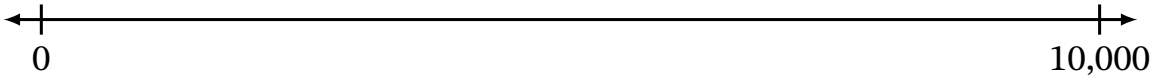

2315

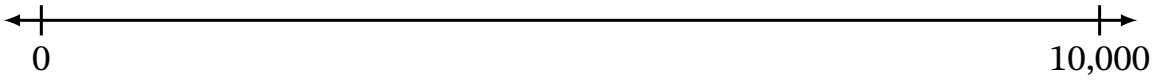

6575

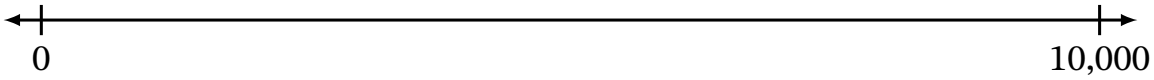

9119

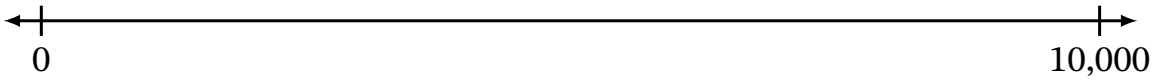

1232

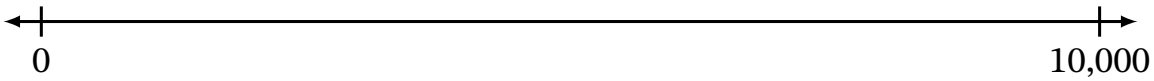

Placing Numbers on Number Lines (G) Answers

Name: _____ Date: _____ Score: _____

Draw a star at the place on the number line where you would find each number.

3370

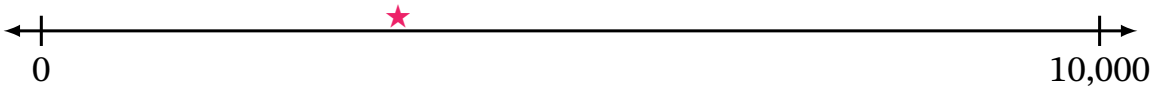

4266

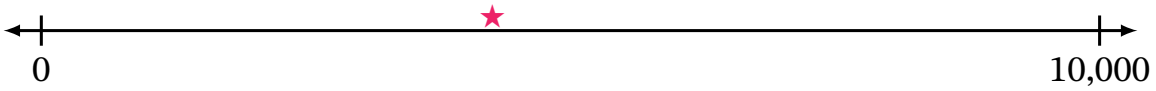

7514

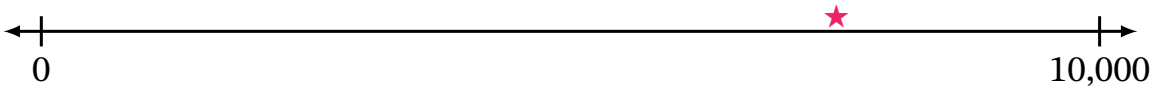

598

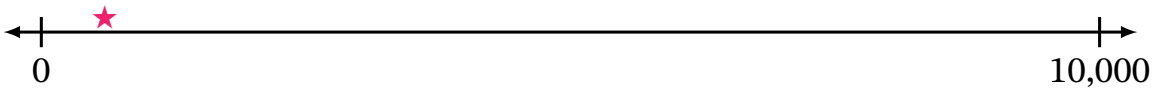

5407

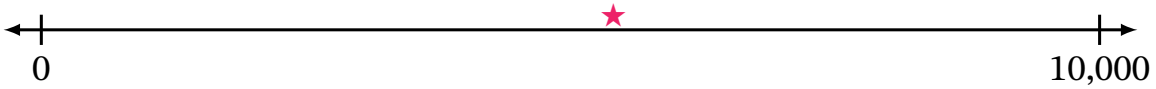

8091

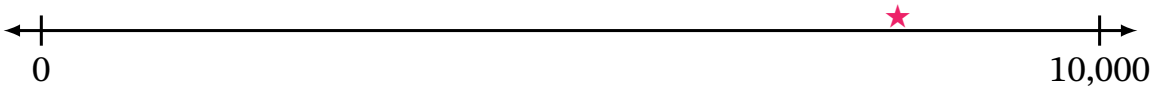

2315

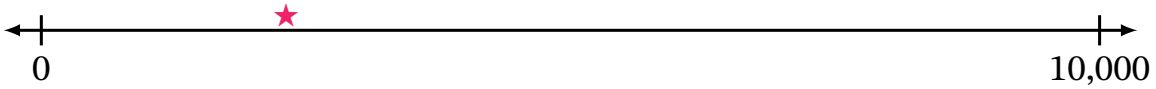

6575

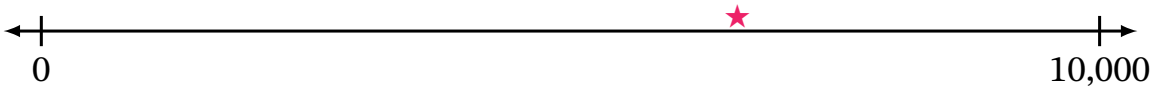

9119

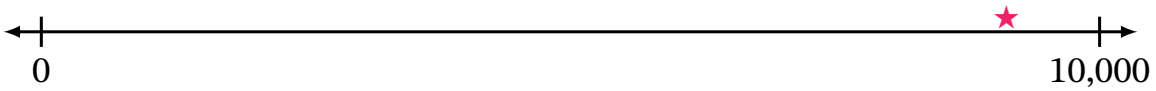

1232

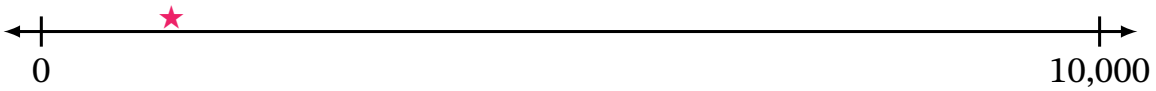