Placing Numbers on Number Lines (H)

Name: _____ Date: _____ Score: _____

Draw a star at the place on the number line where you would find each number.

6802

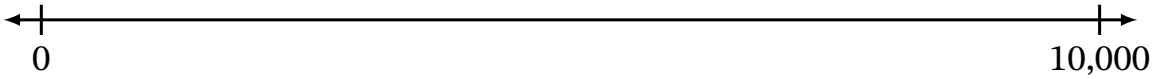

3963

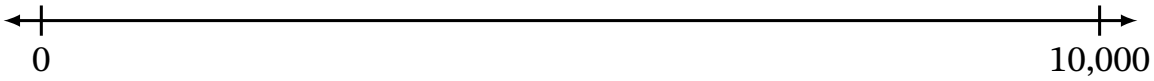

4073

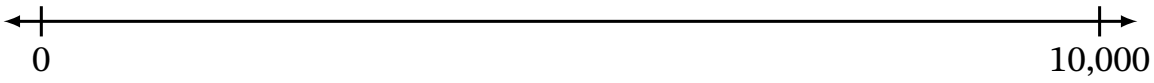

2387

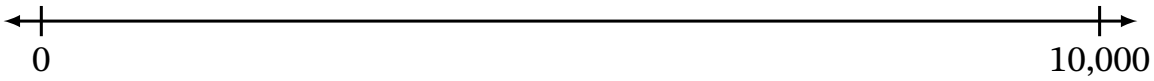

7755

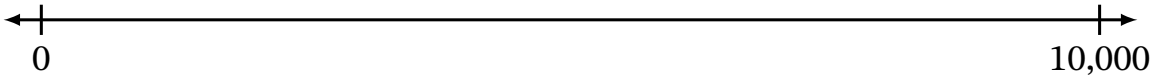

5653

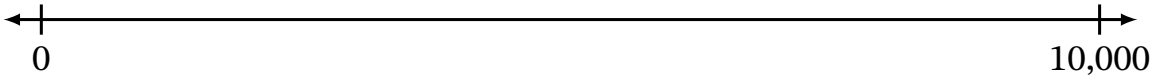

9009

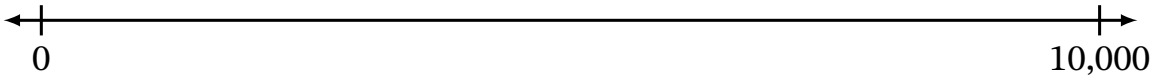

1233

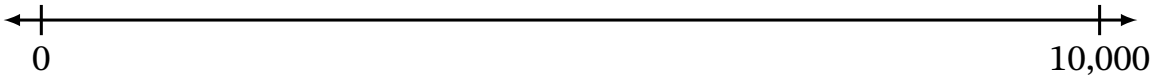

8202

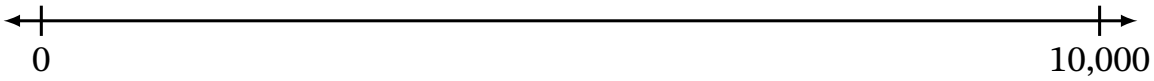

330

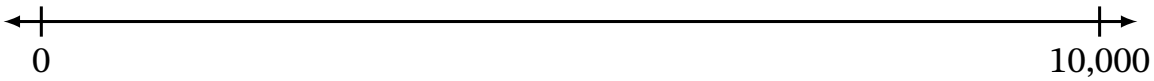

Placing Numbers on Number Lines (H) Answers

Name: _____ Date: _____ Score: _____

Draw a star at the place on the number line where you would find each number.

6802

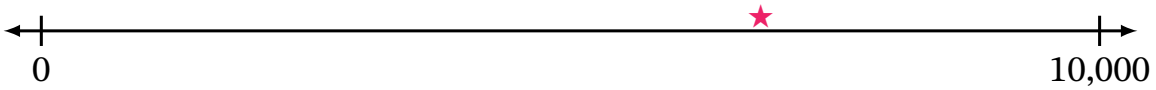

3963

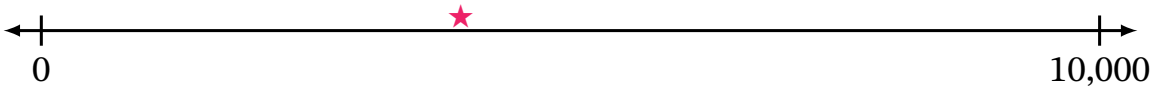

4073

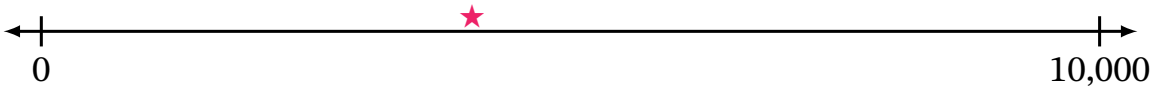

2387

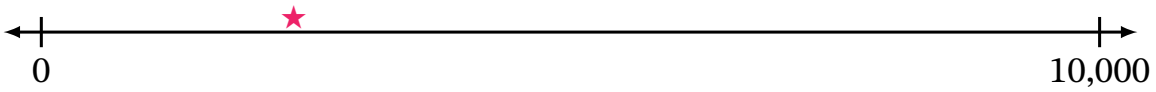

7755

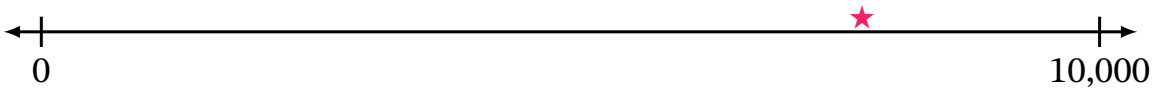

5653

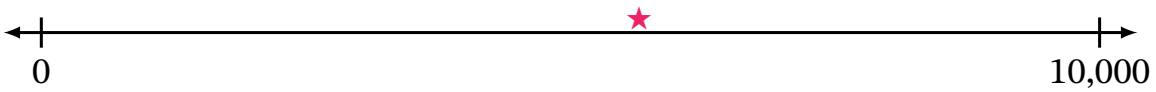

9009

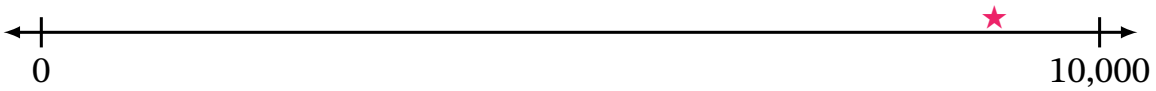

1233

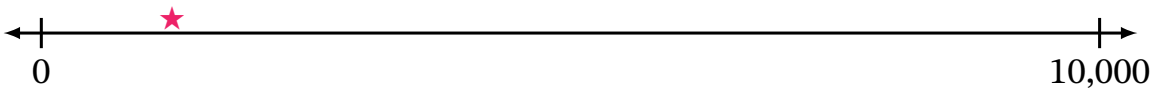

8202

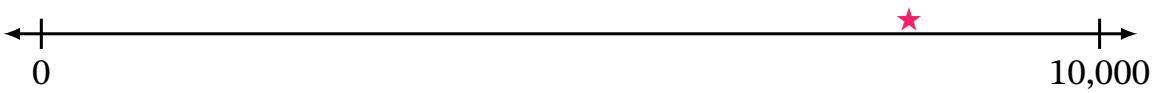

330

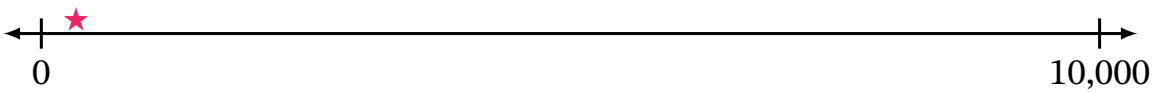