Placing Numbers on Number Lines (I)

Name: _____ Date: _____ Score: _____

Draw a star at the place on the number line where you would find each number.

1953

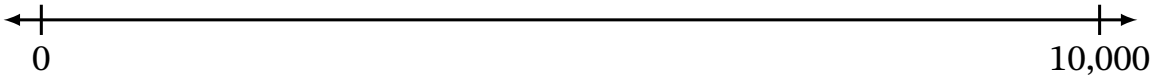

7543

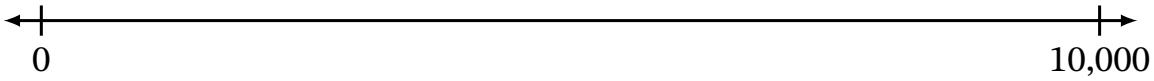

8052

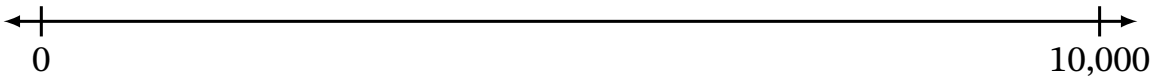

6205

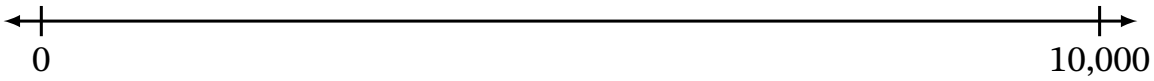

646

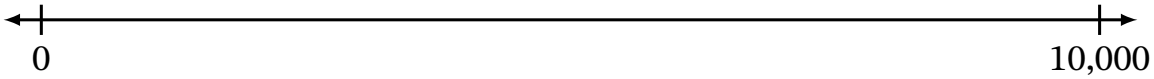

9394

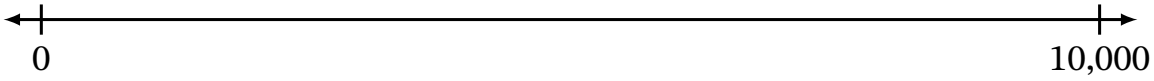

5686

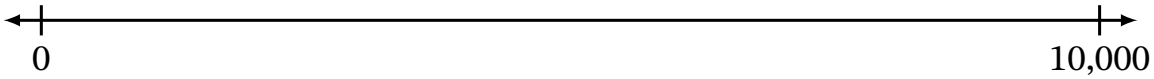

2931

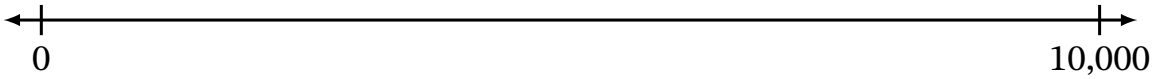

3217

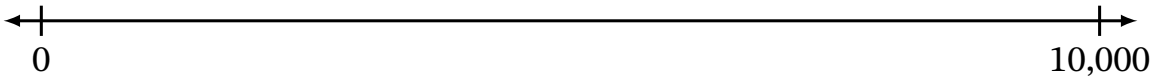

4855

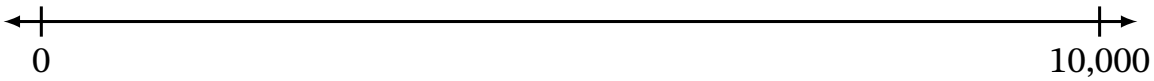

Placing Numbers on Number Lines (I) Answers

Name: _____ Date: _____ Score: _____

Draw a star at the place on the number line where you would find each number.

1953

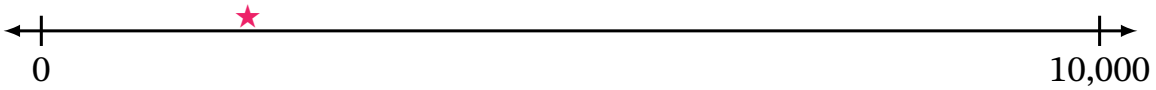

7543

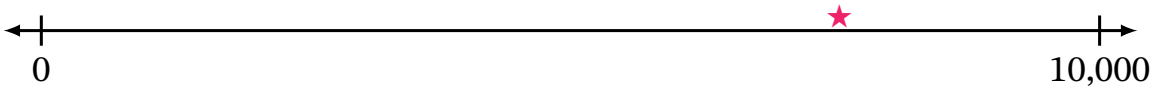

8052

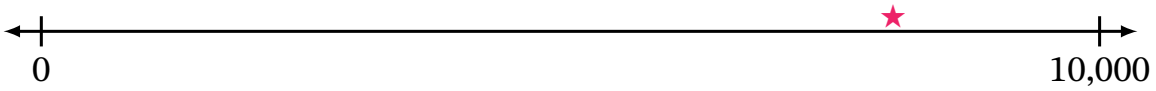

6205

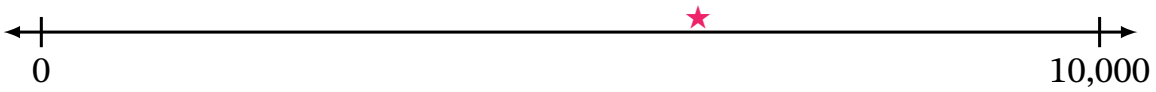

646

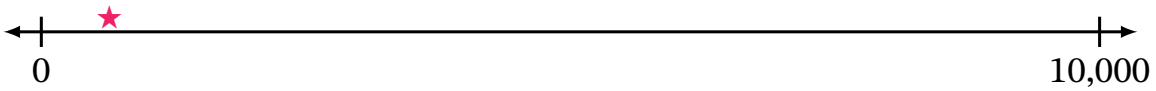

9394

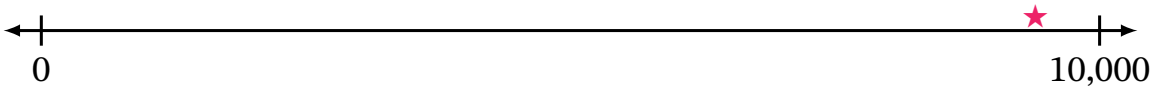

5686

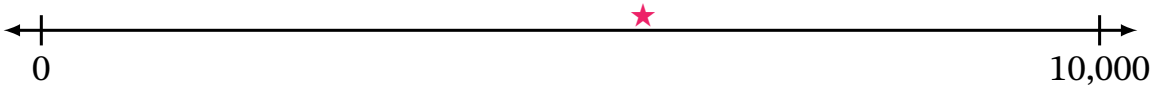

2931

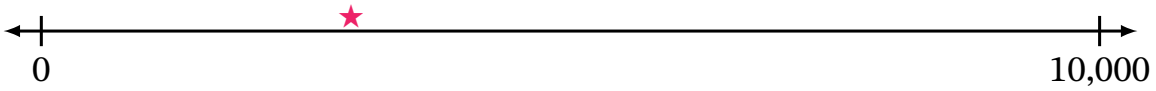

3217

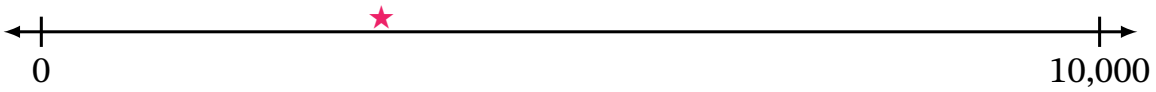

4855

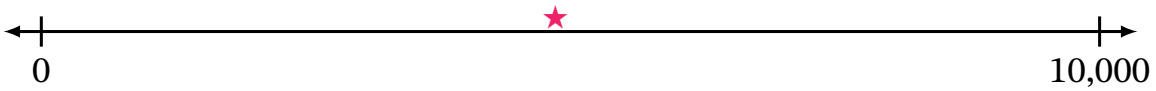