Placing Numbers on Number Lines (B)

Name: _____ Date: _____ Score: _____

Draw a star at the place on the number line where you would find each number.

5901

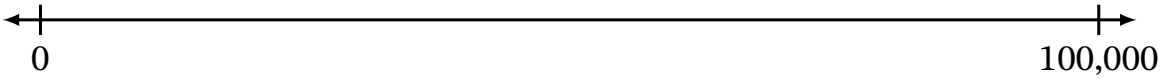

74,884

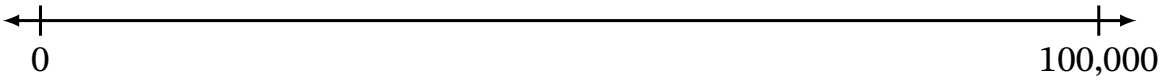

93,989

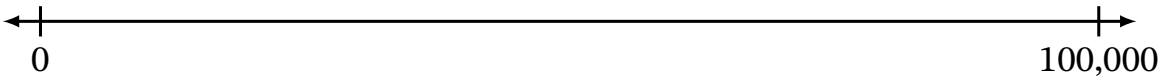

59,264

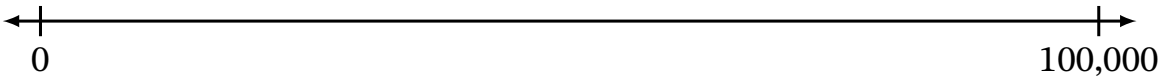

17,279

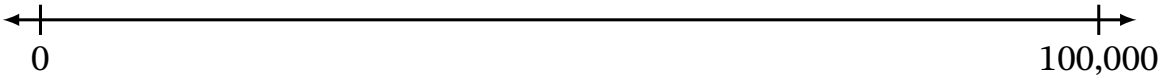

65,883

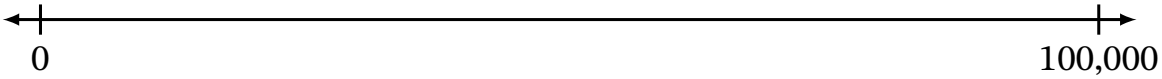

21,229

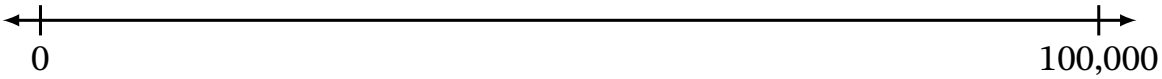

87,129

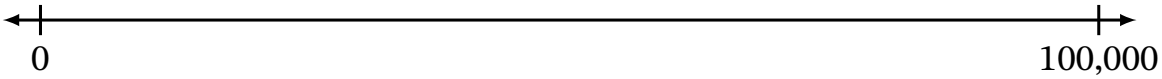

43,697

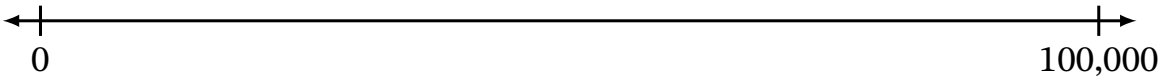

31,235

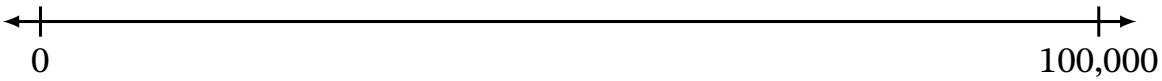

Placing Numbers on Number Lines (B) Answers

Name: _____ Date: _____ Score: _____

Draw a star at the place on the number line where you would find each number.

5901

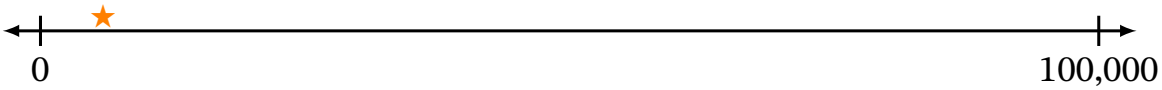

74,884

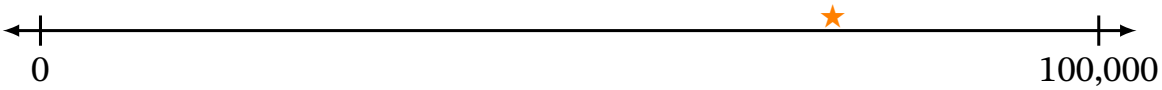

93,989

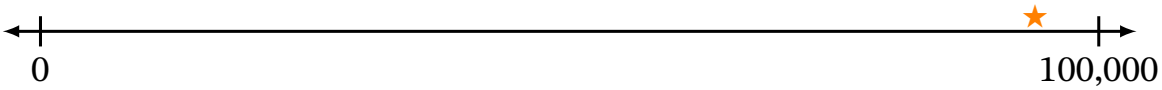

59,264

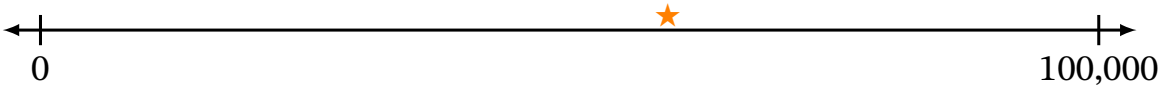

17,279

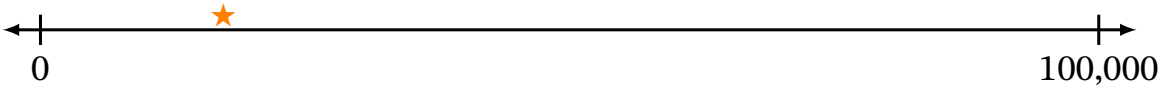

65,883

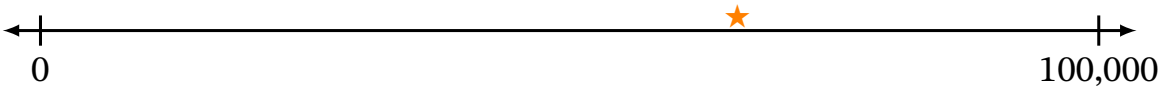

21,229

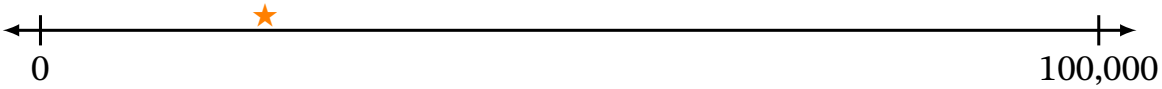

87,129

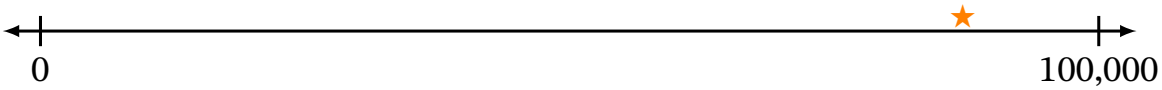

43,697

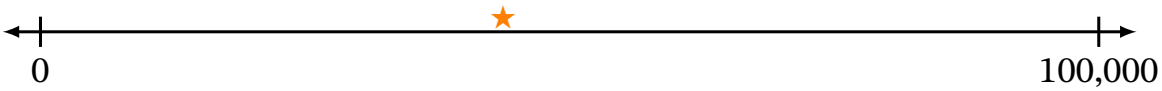

31,235

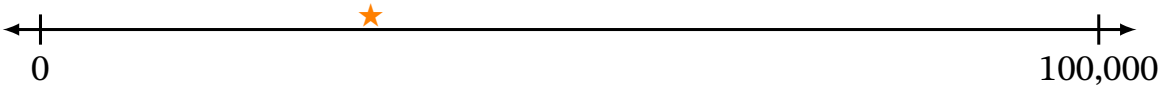