Placing Numbers on Number Lines (C)

Name: _____ Date: _____ Score: _____

Draw a star at the place on the number line where you would find each number.

67,916

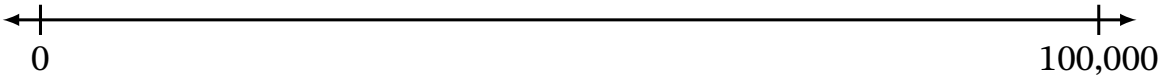

18,109

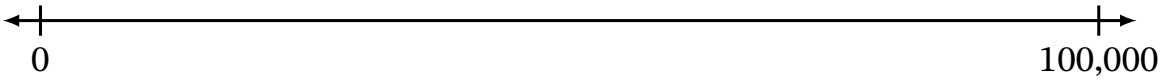

3775

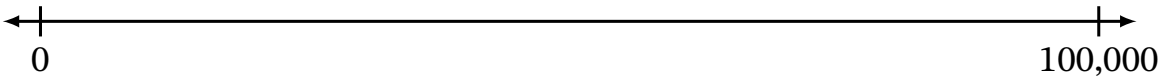

31,619

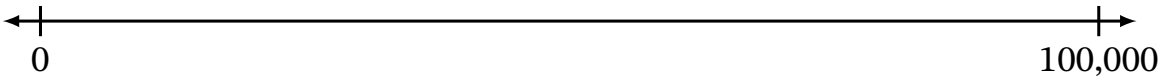

78,471

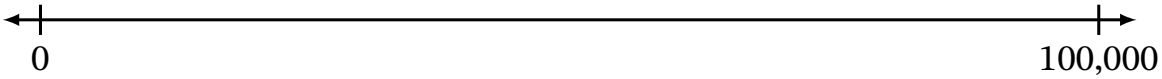

22,692

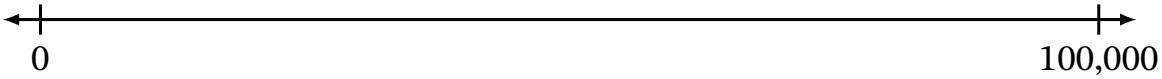

88,159

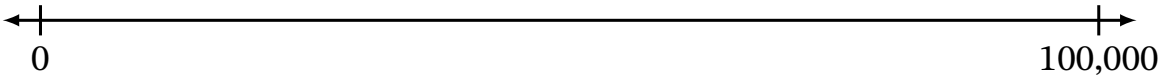

54,201

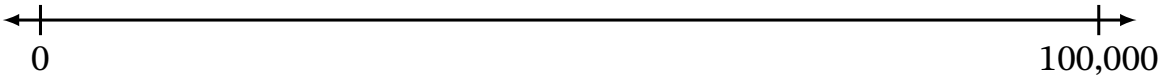

99,130

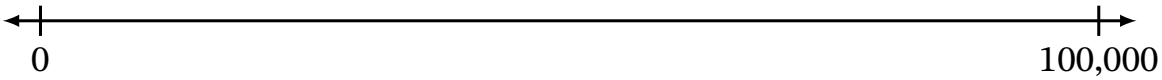

49,352

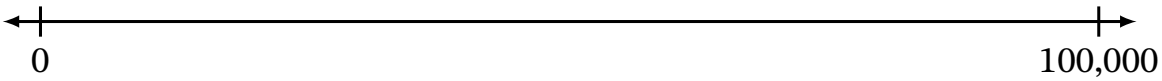

Placing Numbers on Number Lines (C) Answers

Name: _____ Date: _____ Score: _____

Draw a star at the place on the number line where you would find each number.

67,916

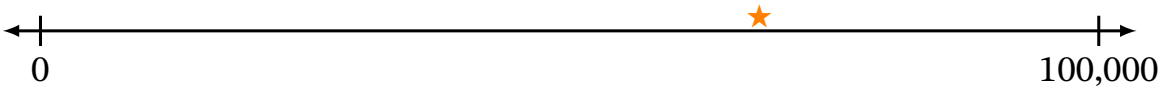

18,109

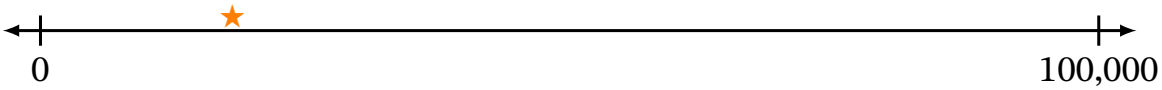

3775

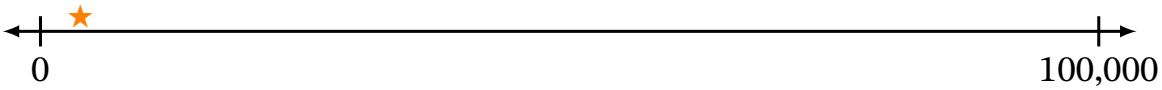

31,619

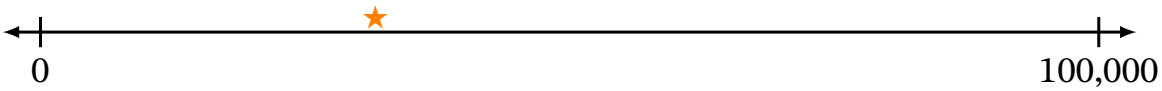

78,471

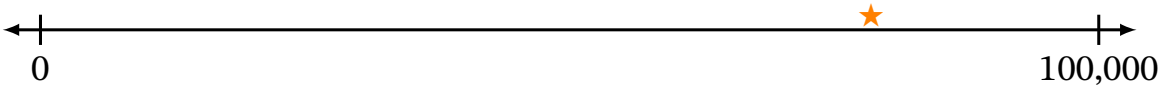

22,692

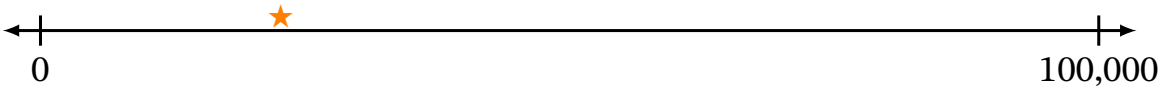

88,159

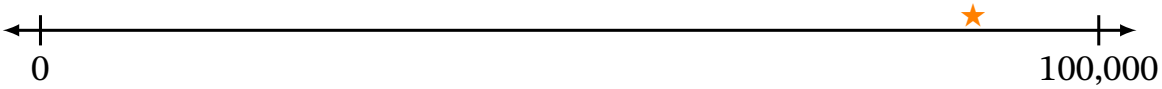

54,201

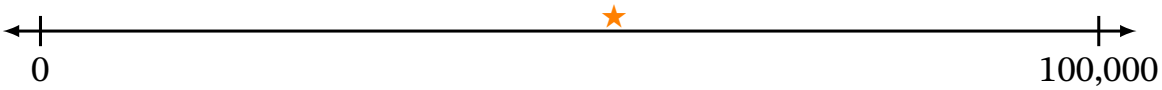

99,130

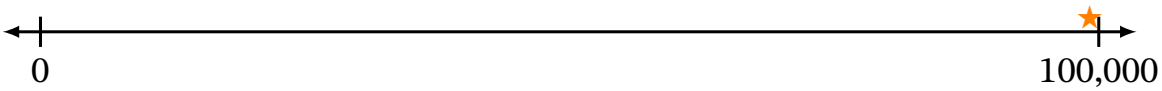

49,352

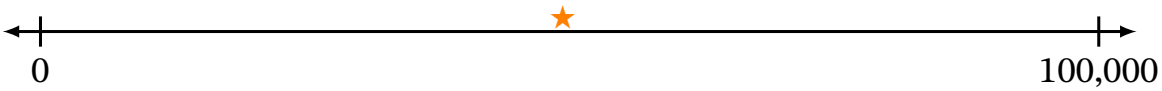