# Placing Numbers on Number Lines (F)

Name: _____ Date: _____ Score: _____

Draw a star at the place on the number line where you would find each number.

69,990

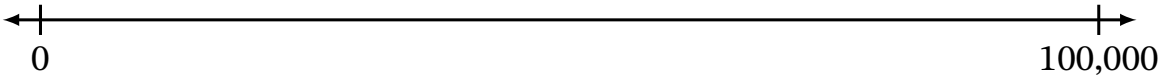


33,176

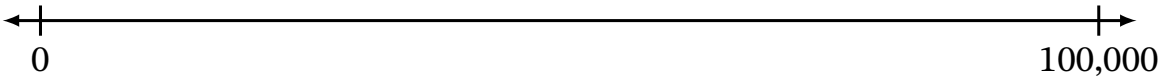


47,298

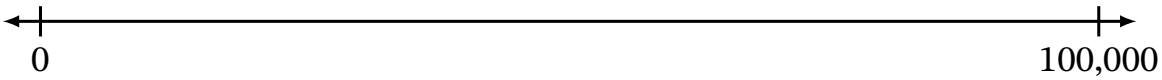


20,080

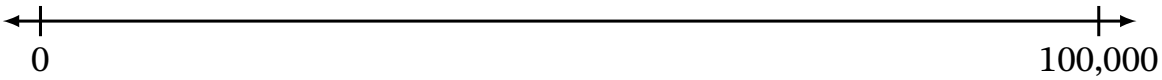


19,070

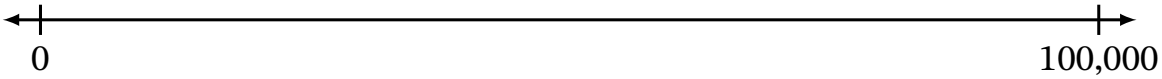


57,801

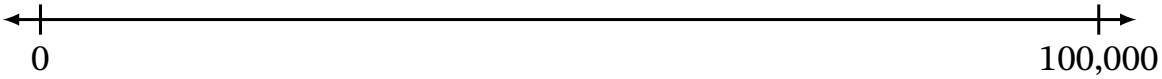


1558

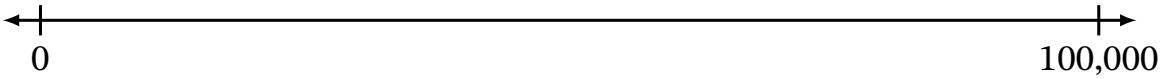


93,286

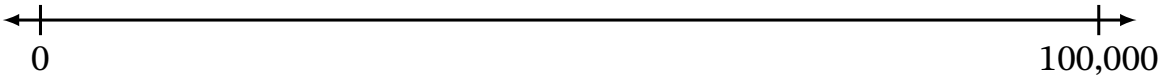


86,796

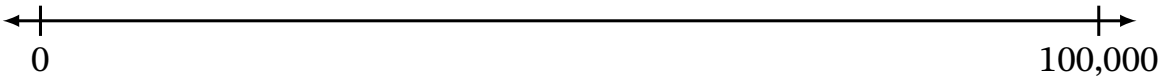


79,264

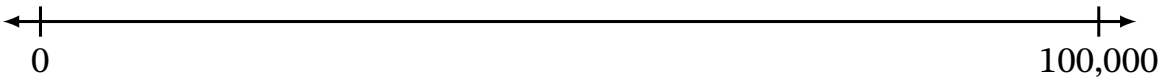

# Placing Numbers on Number Lines (F) Answers

Name: _____ Date: _____ Score: _____

Draw a star at the place on the number line where you would find each number.

69,990

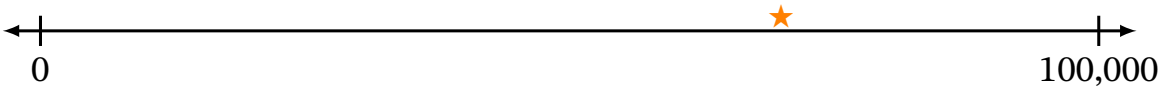


33,176

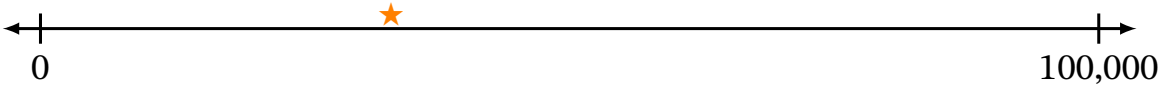


47,298

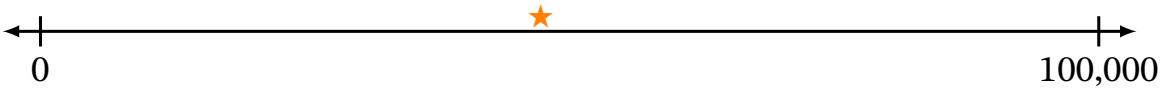


20,080

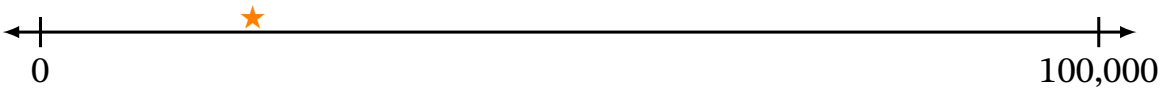


19,070

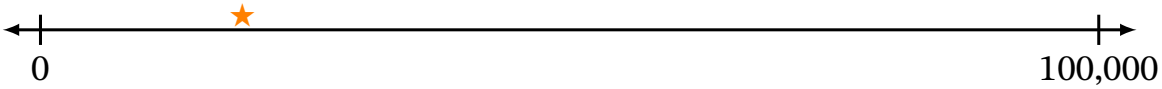


57,801

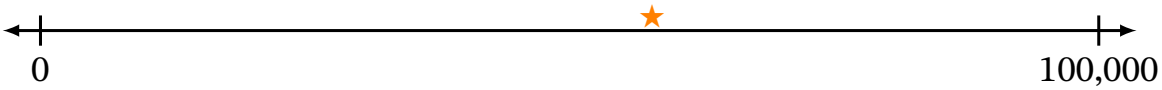


1558

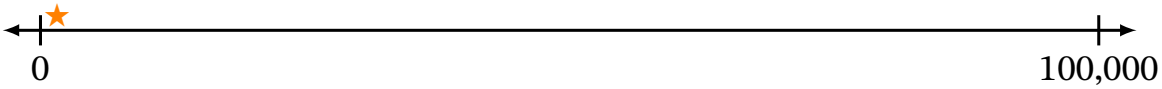


93,286

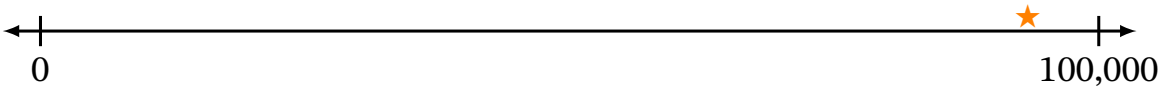


86,796

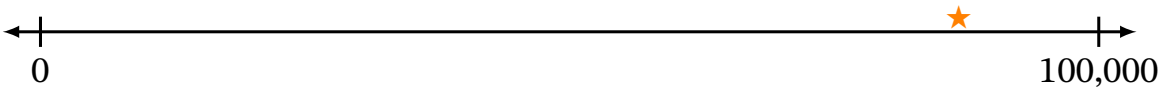


79,264

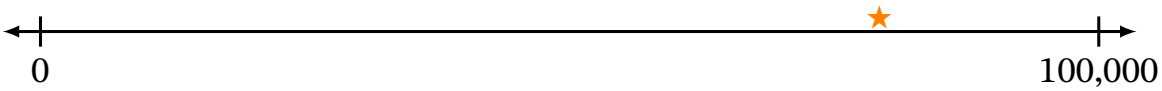