Placing Numbers on Number Lines (G)

Name: _____ Date: _____ Score: _____

Draw a star at the place on the number line where you would find each number.

98,920

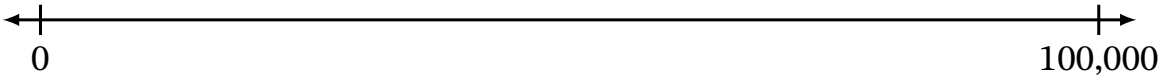

47,239

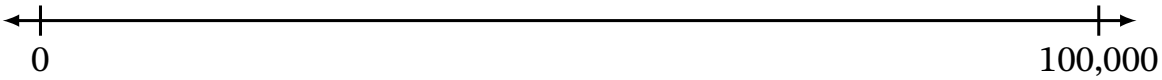

79,233

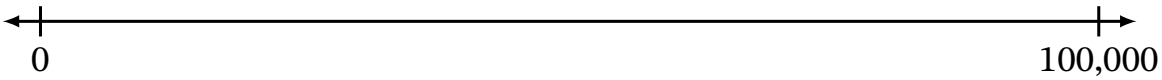

9697

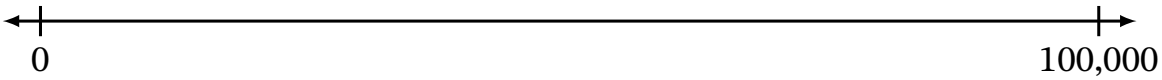

82,341

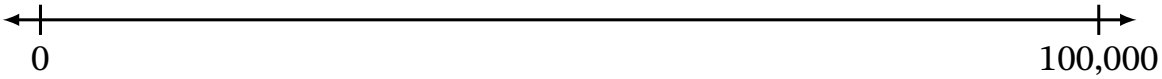

26,265

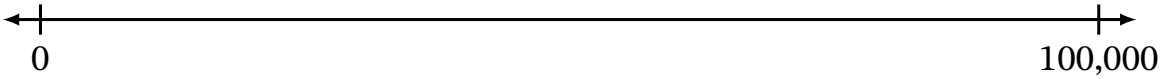

15,624

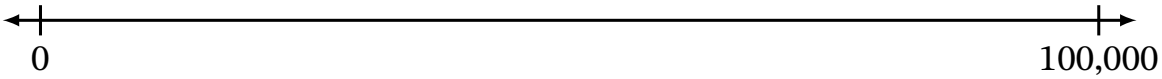

63,283

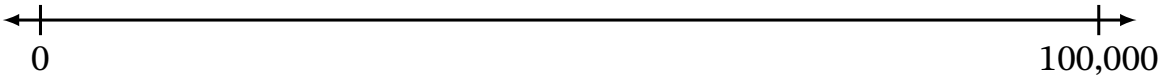

57,279

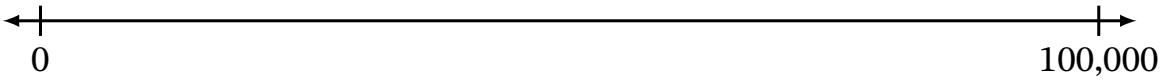

33,989

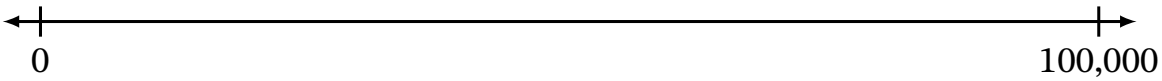

Placing Numbers on Number Lines (G) Answers

Name: _____ Date: _____ Score: _____

Draw a star at the place on the number line where you would find each number.

98,920

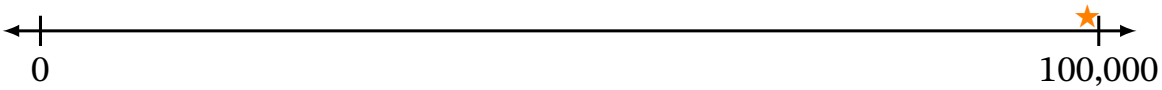

47,239

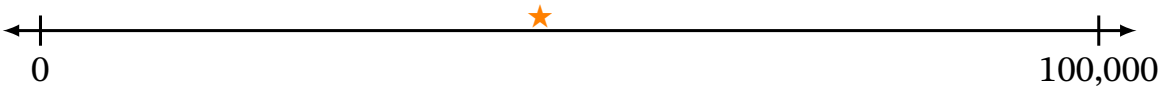

79,233

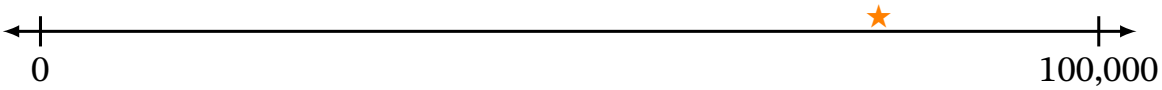

9697

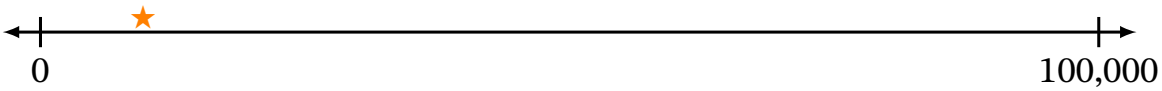

82,341

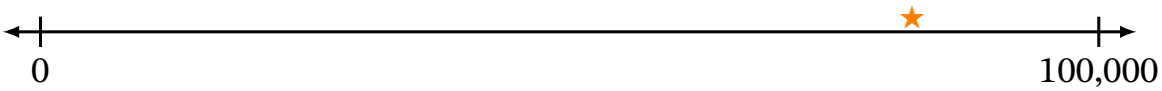

26,265

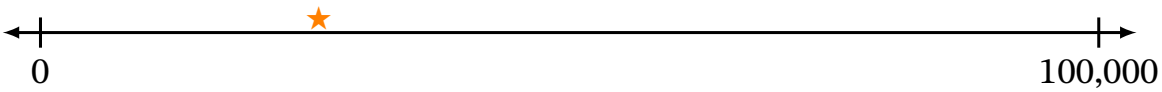

15,624

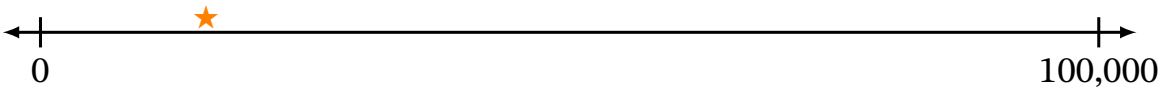

63,283

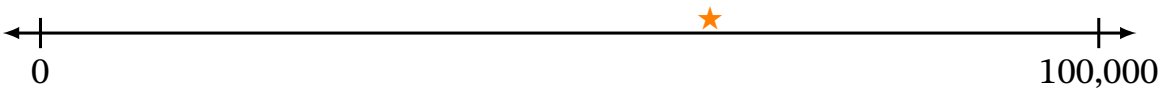

57,279

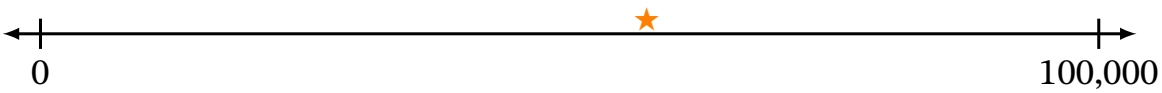

33,989

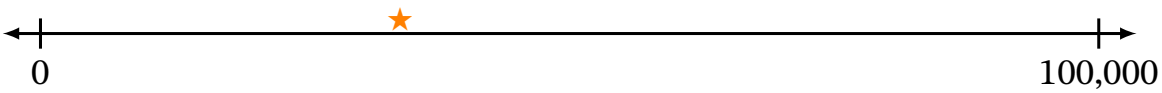