Placing Numbers on Number Lines (H)

Name: _____ Date: _____ Score: _____

Draw a star at the place on the number line where you would find each number.

20,159

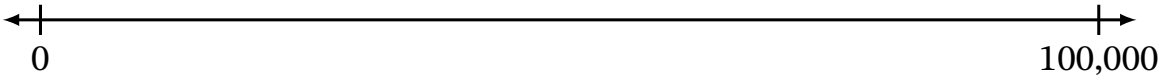

18,609

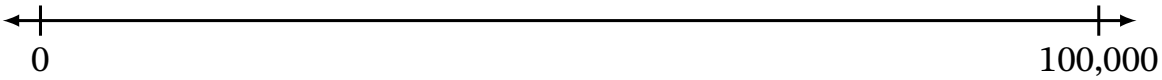

96,762

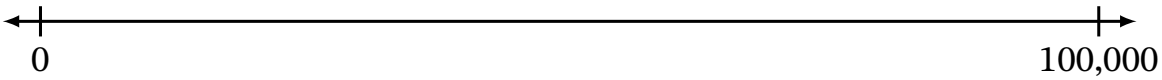

46,216

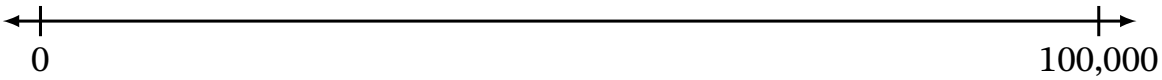

61,691

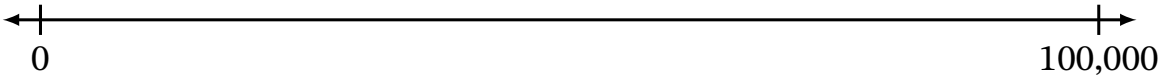

71,321

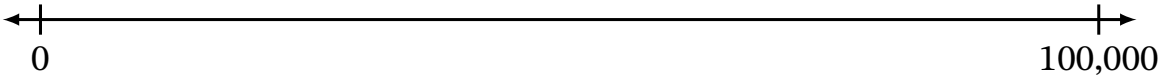

30,367

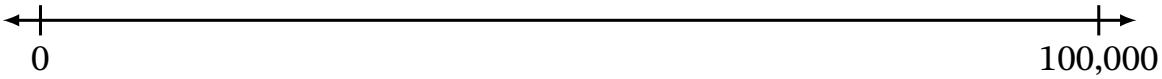

57,624

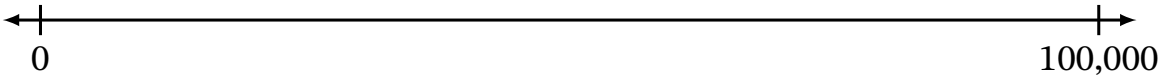

1797

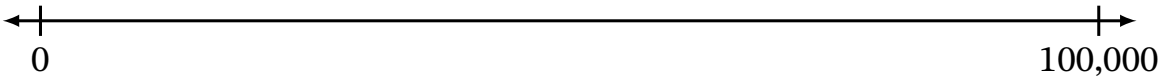

81,820

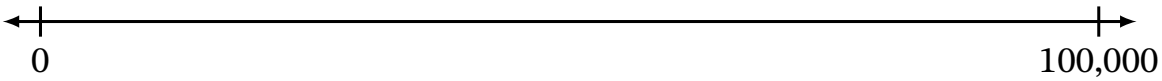

Placing Numbers on Number Lines (H) Answers

Name: _____ Date: _____ Score: _____

Draw a star at the place on the number line where you would find each number.

20,159

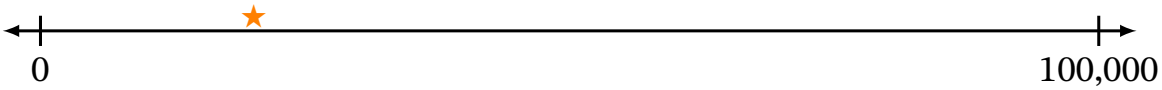

18,609

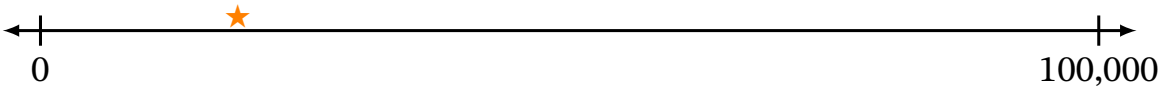

96,762

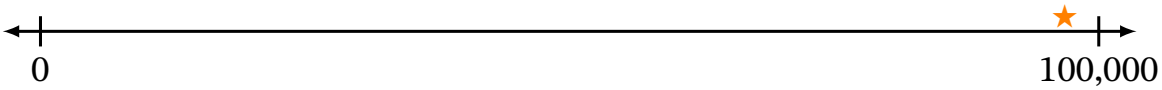

46,216

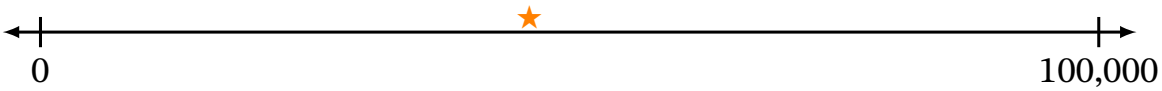

61,691

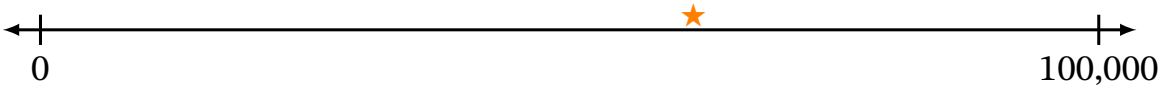

71,321

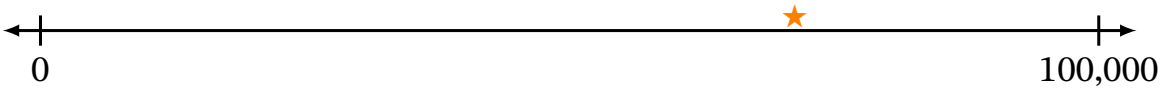

30,367

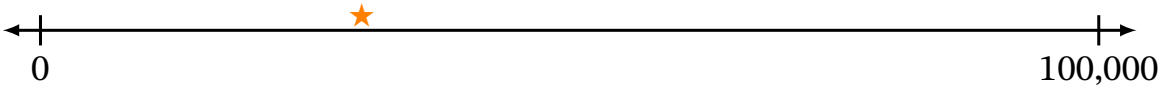

57,624

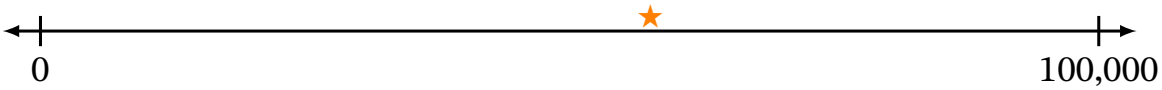

1797

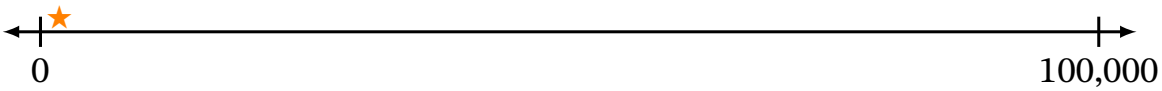

81,820

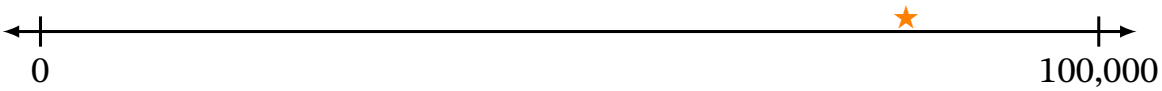