Placing Numbers on Number Lines (I)

Name: _____ Date: _____ Score: _____

Draw a star at the place on the number line where you would find each number.

15,602

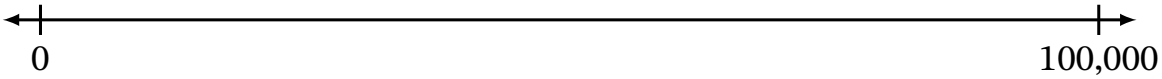

71,887

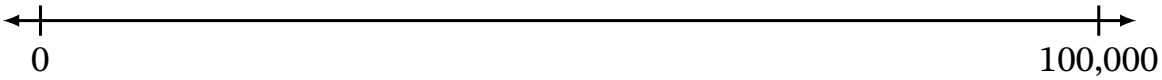

40,533

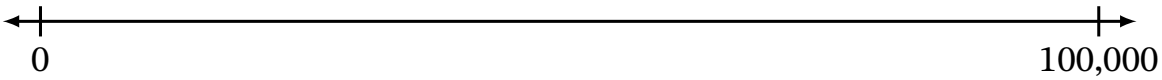

67,456

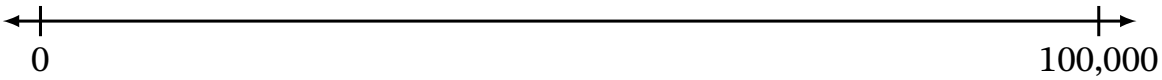

29,981

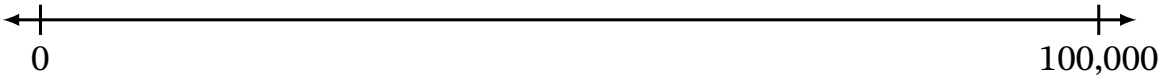

39,837

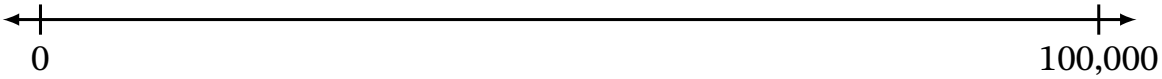

86,775

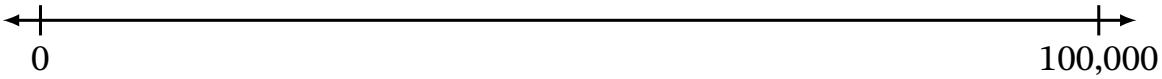

92,396

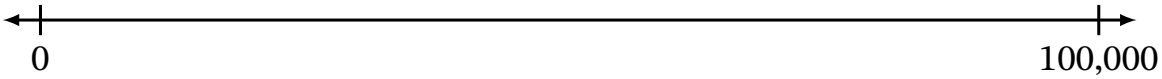

8364

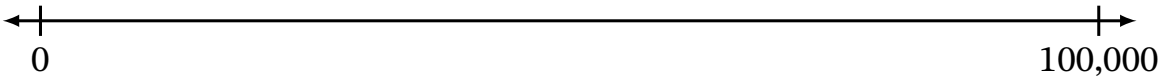

50,442

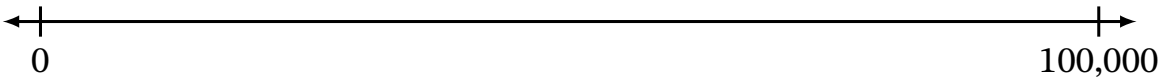

Placing Numbers on Number Lines (I) Answers

Name: _____ Date: _____ Score: _____

Draw a star at the place on the number line where you would find each number.

15,602

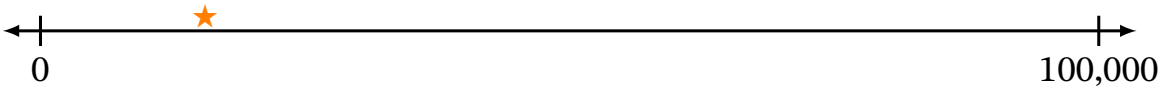

71,887

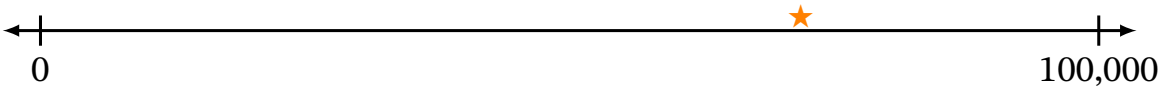

40,533

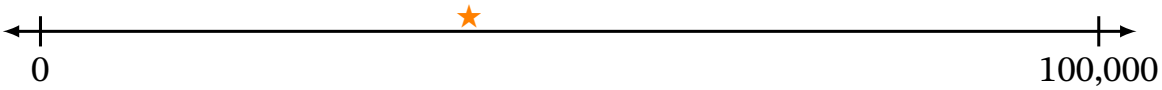

67,456

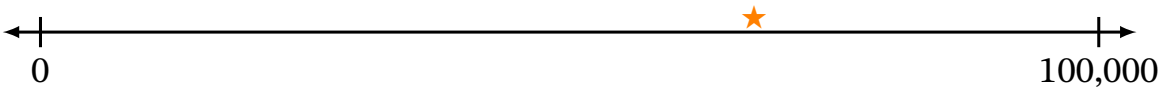

29,981

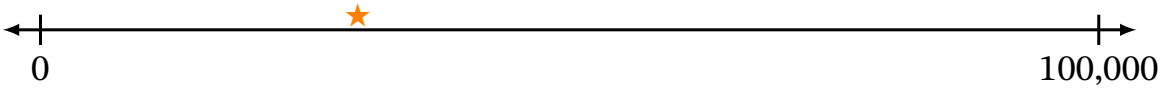

39,837

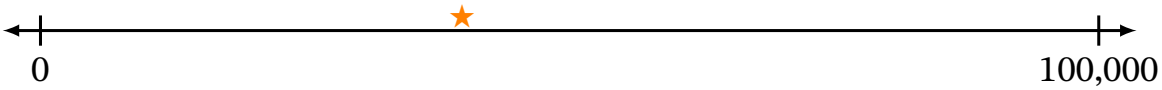

86,775

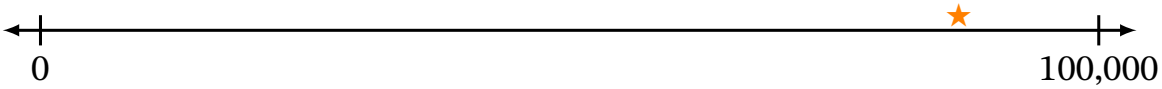

92,396

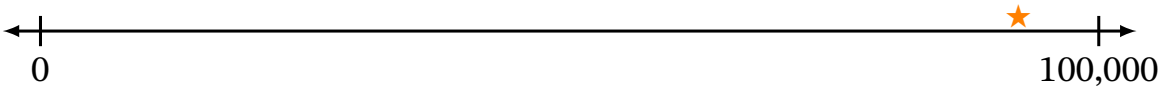

8364

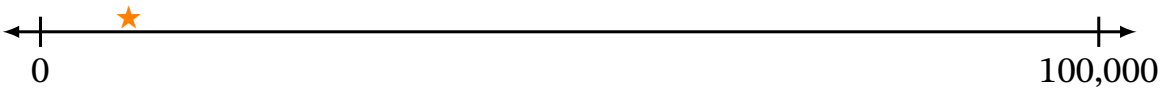

50,442

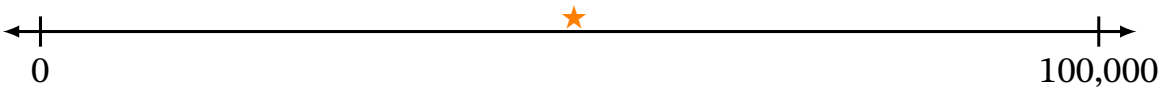