Counting Animals (C)

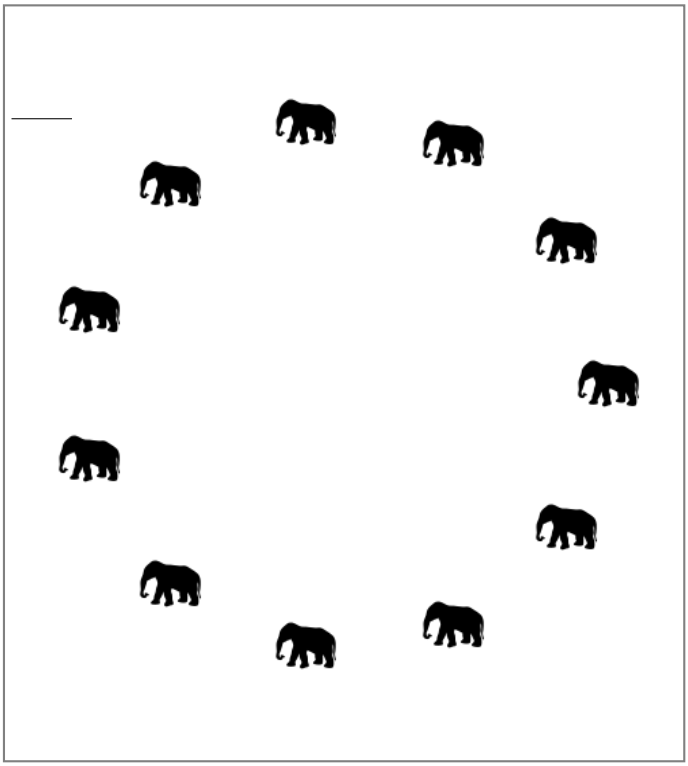

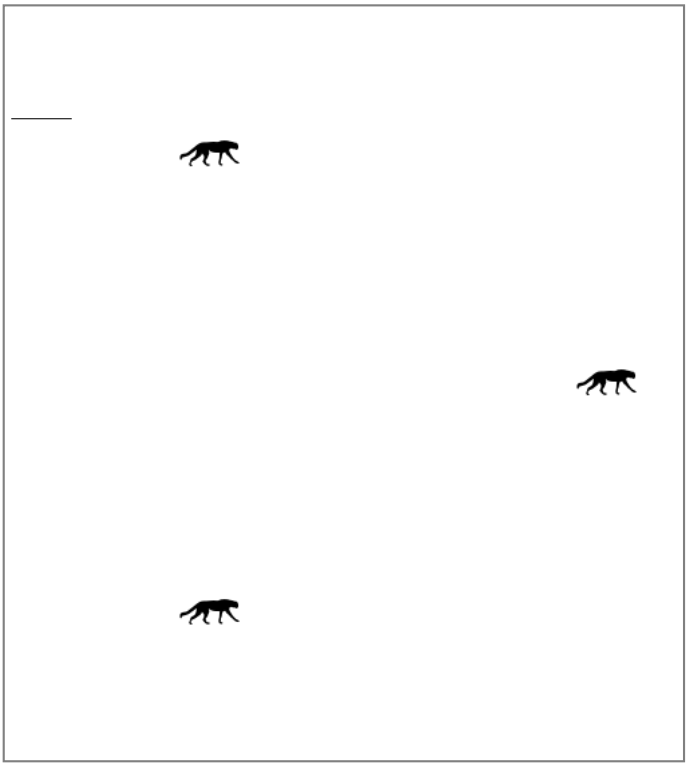

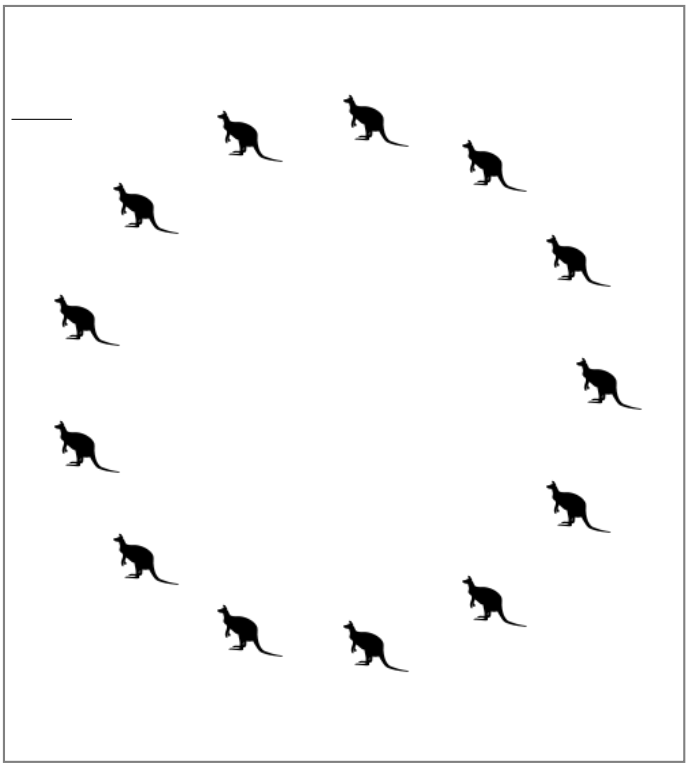

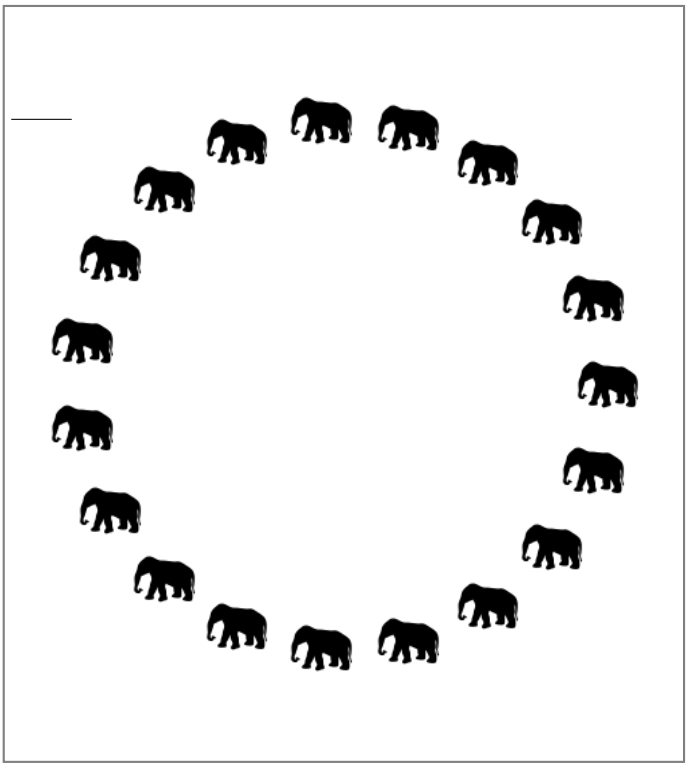

Count the number of animals in each group.

Counting Animals (C) Answers

Count the number of animals in each group.

11

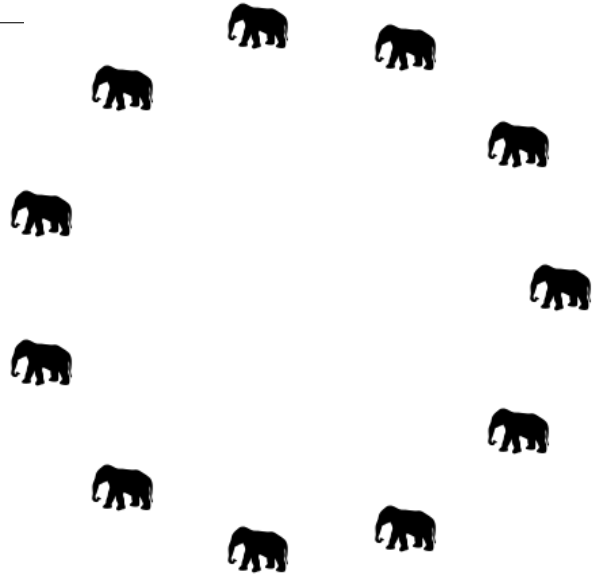

3

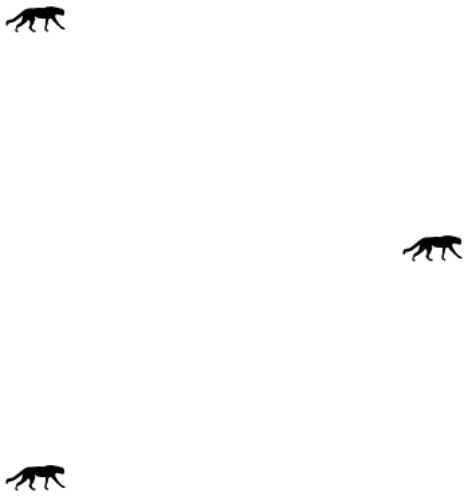

13

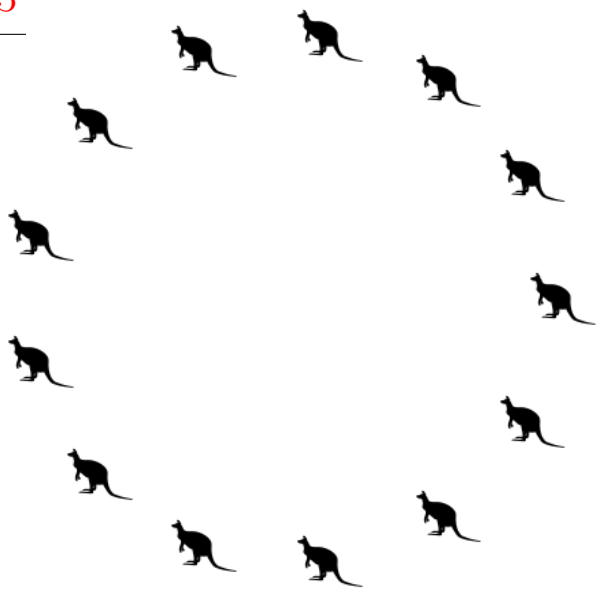

19

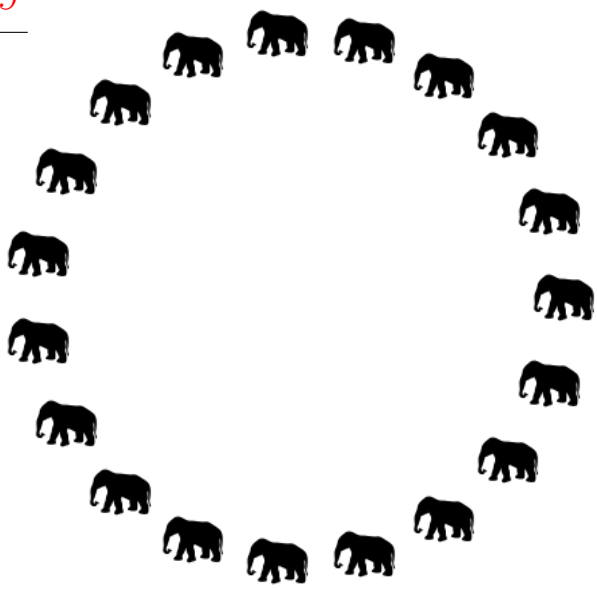