# Counting Animals (E)

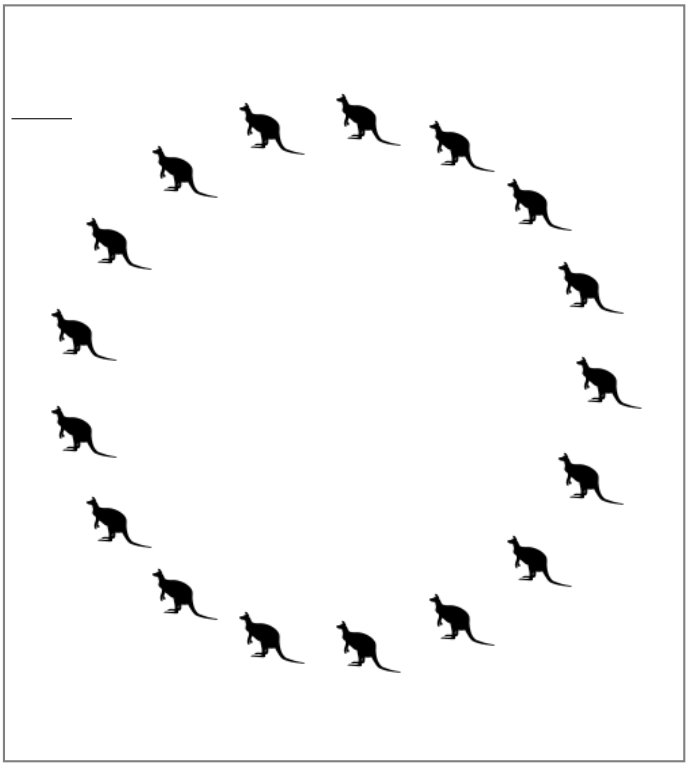

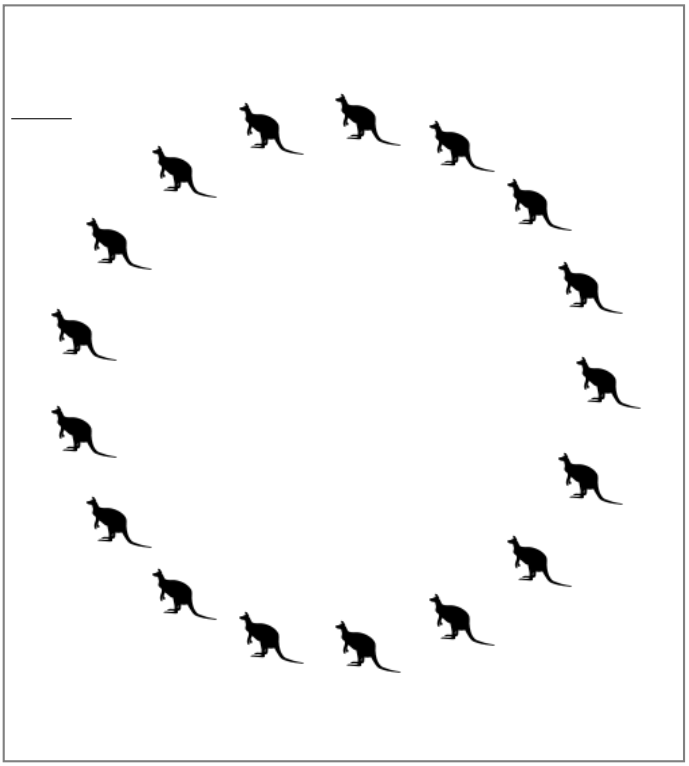

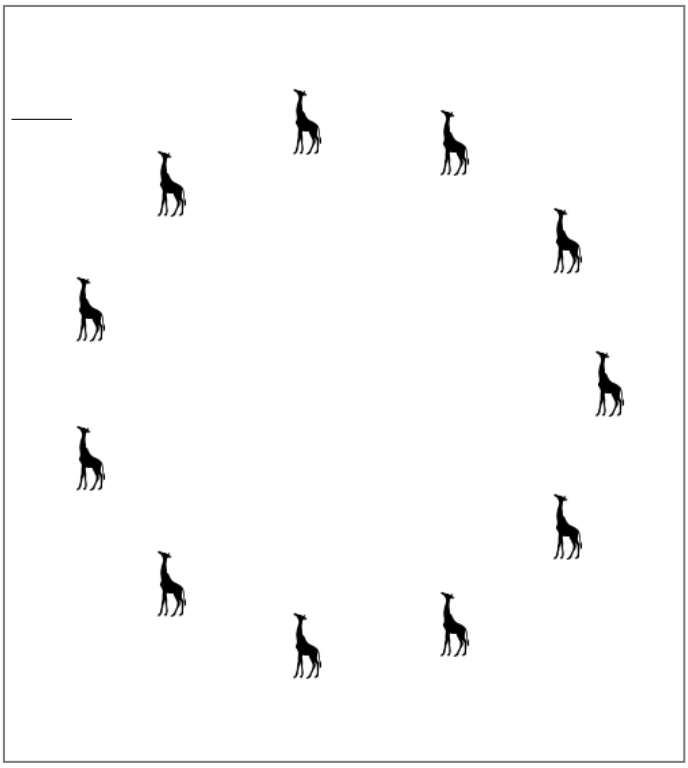

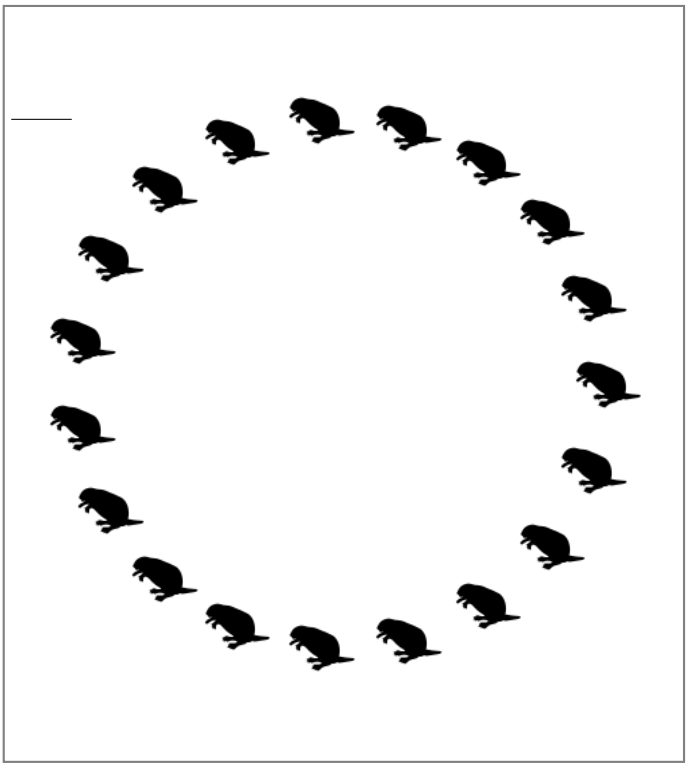

Count the number of animals in each group.

# Counting Animals (E) Answers

Count the number of animals in each group.

17

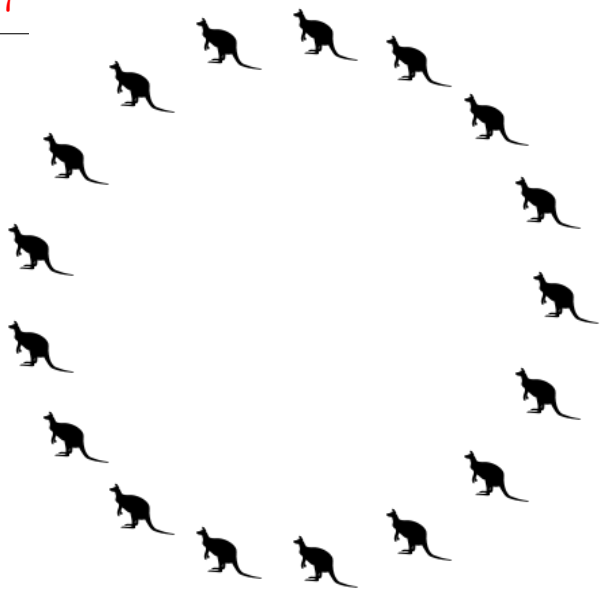

17

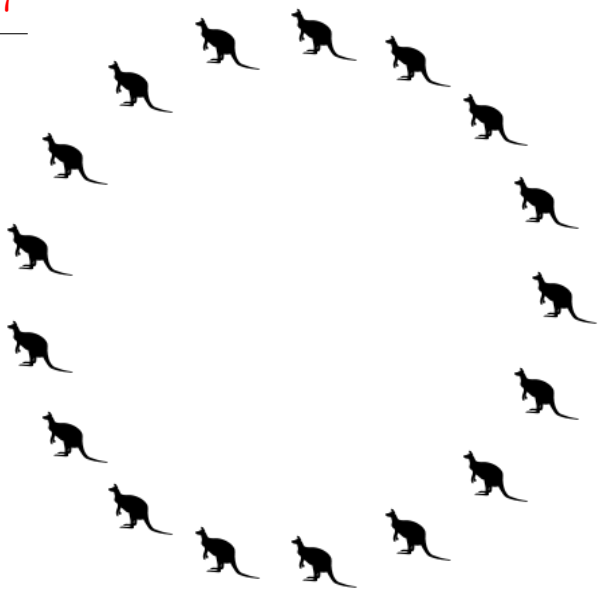

11

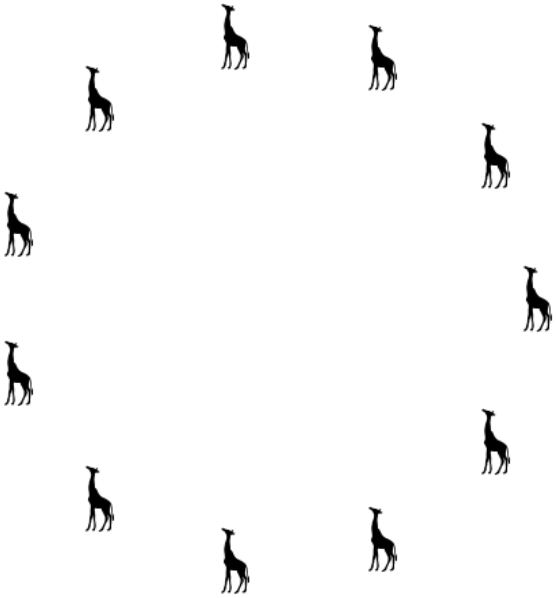

19

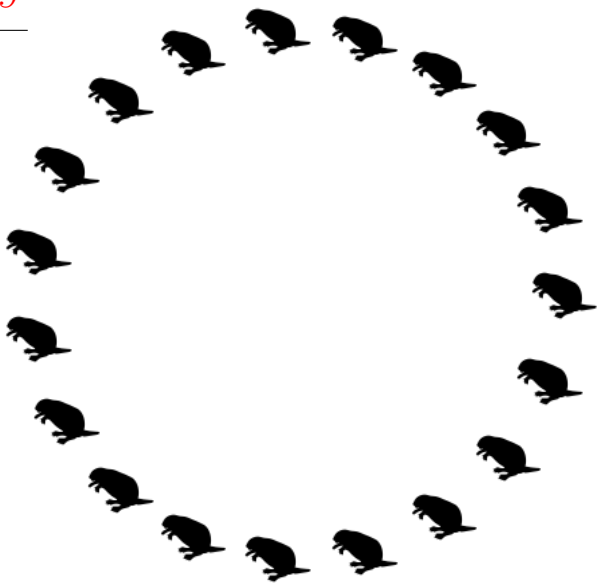