Counting Animals (G)

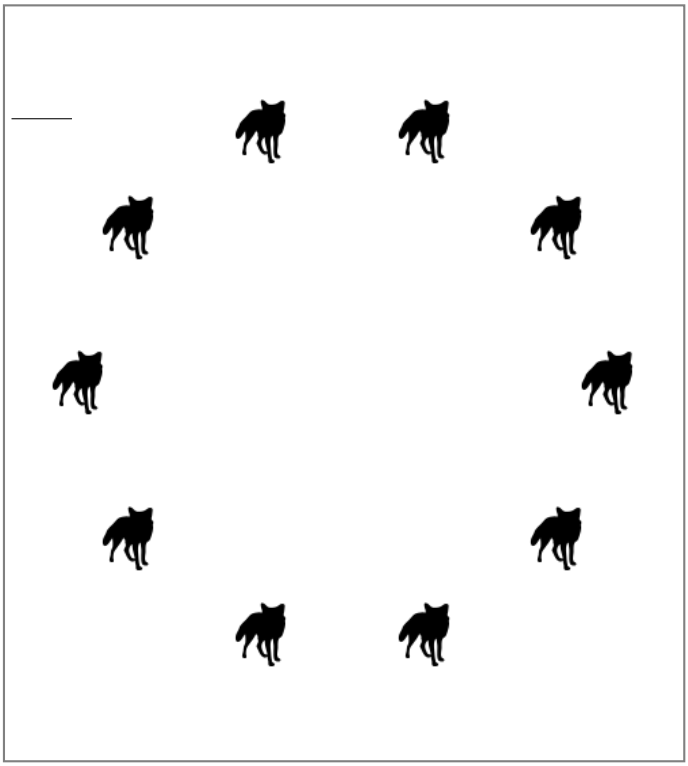

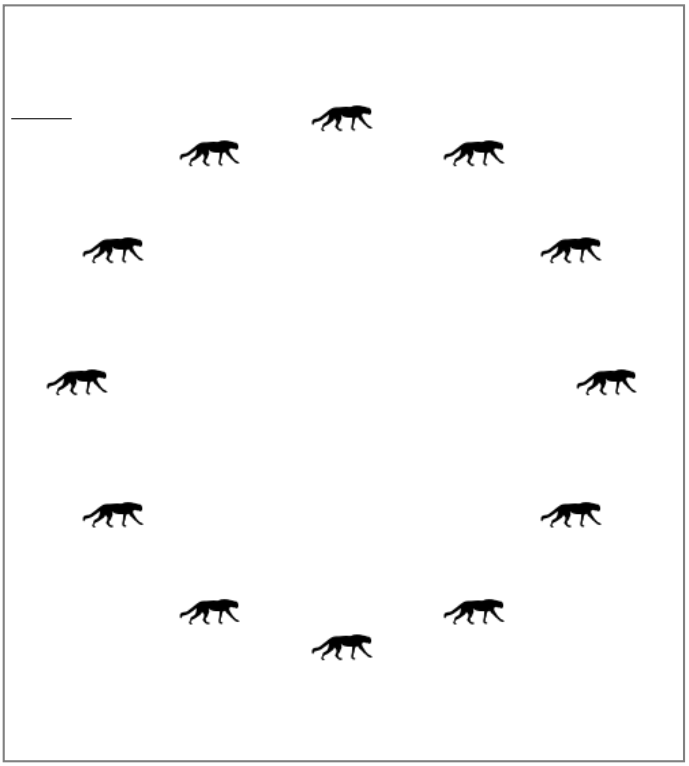

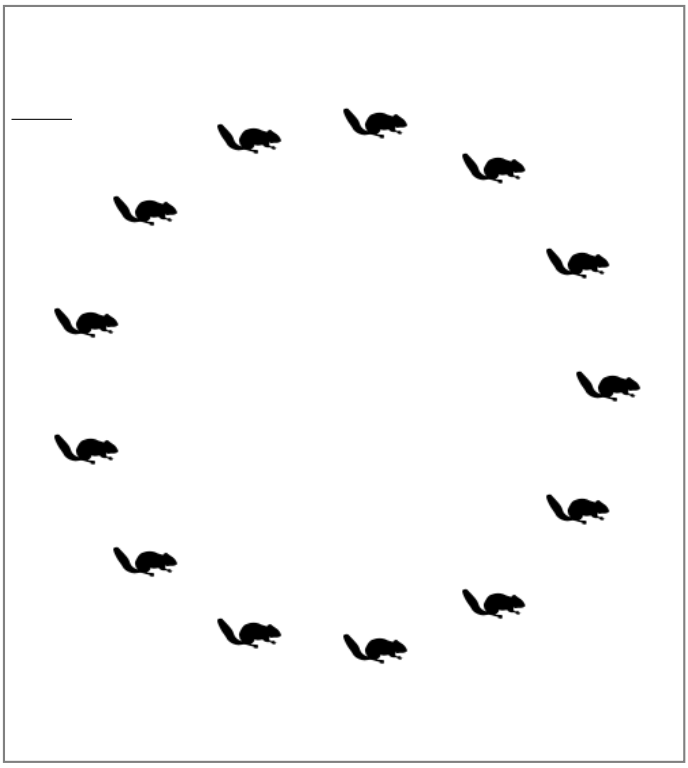

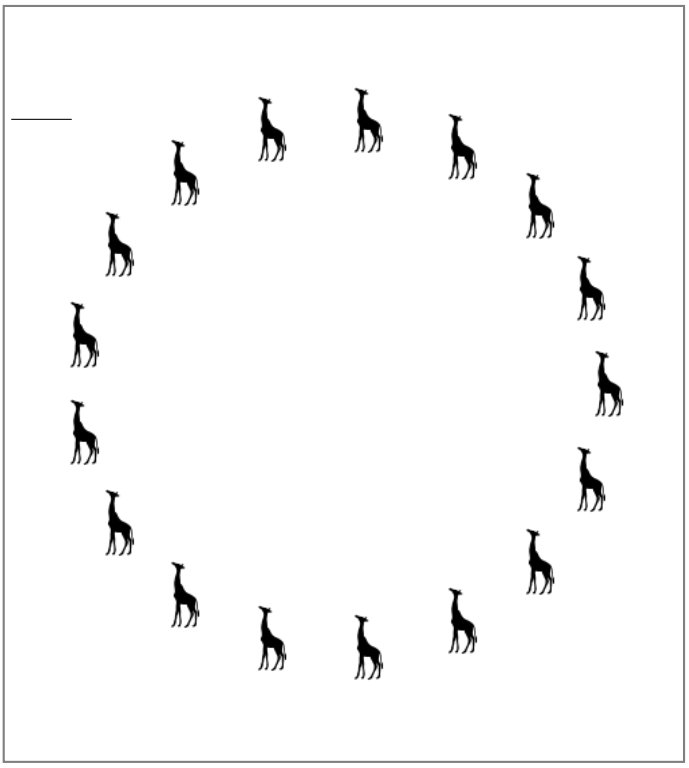

Count the number of animals in each group.

Counting Animals (G) Answers

Count the number of animals in each group.

10

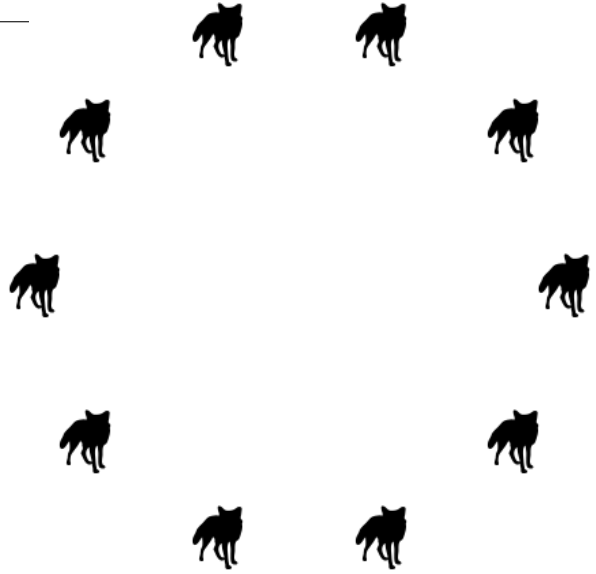

12

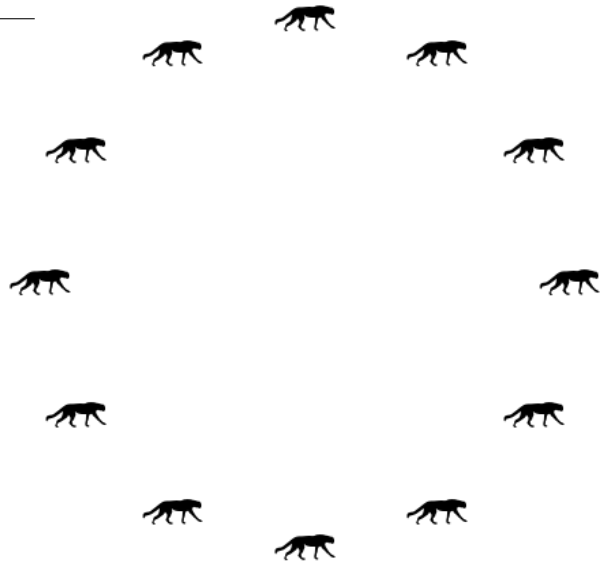

13

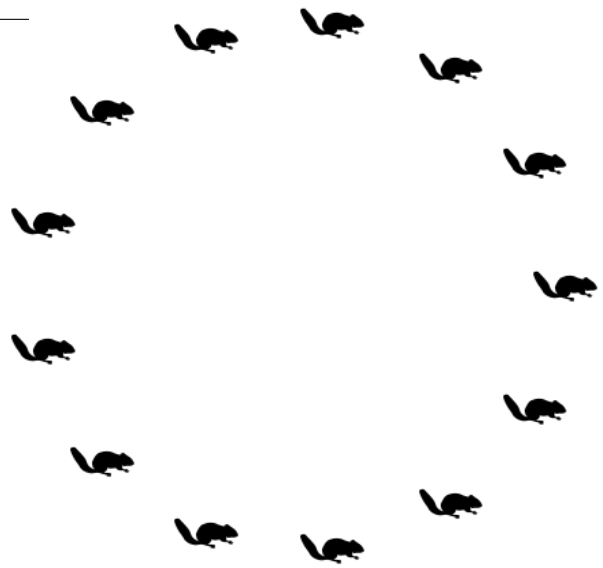

17

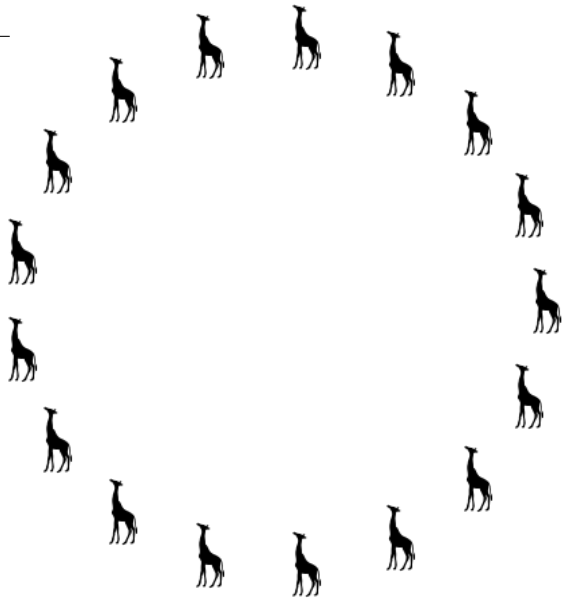