Counting Animals (I)

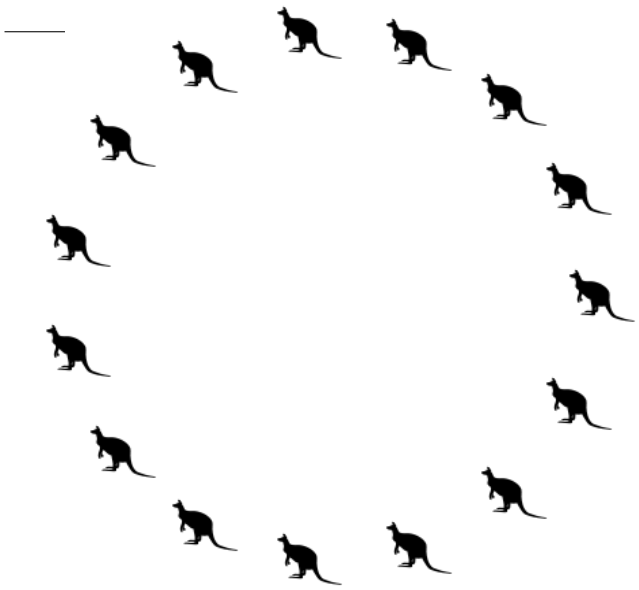

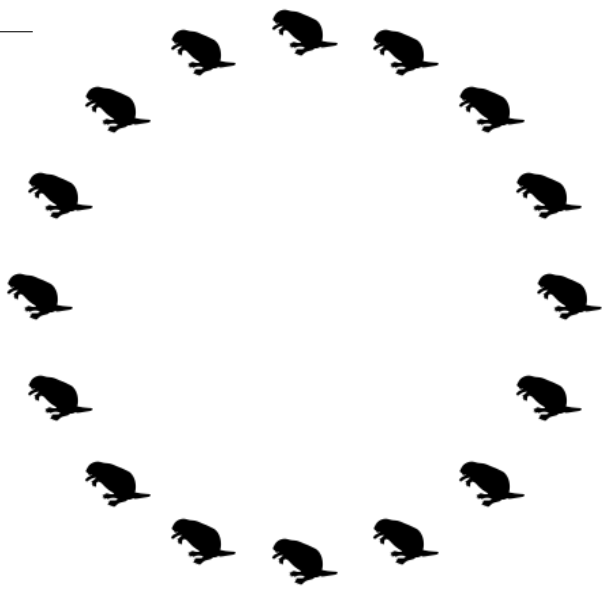

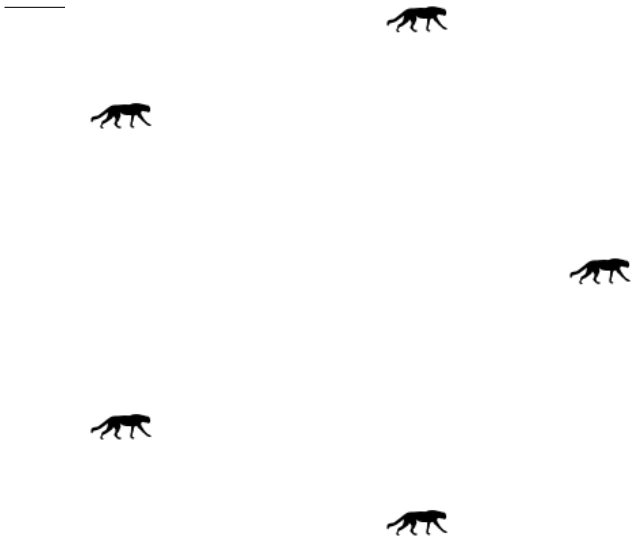

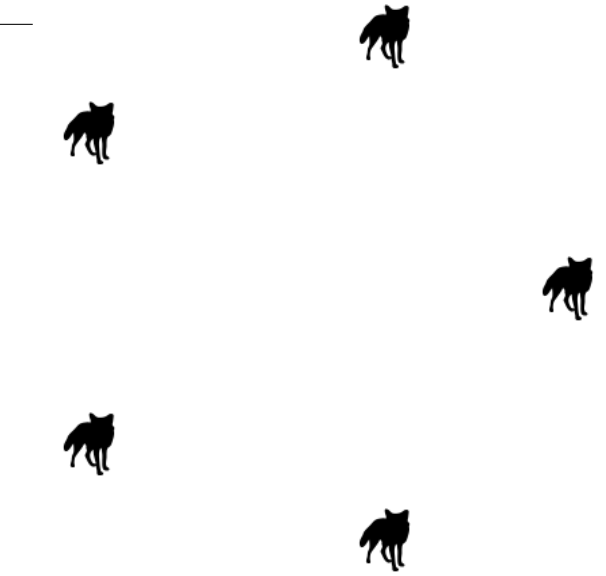

Count the number of animals in each group.

Counting Animals (I) Answers

Count the number of animals in each group.

15

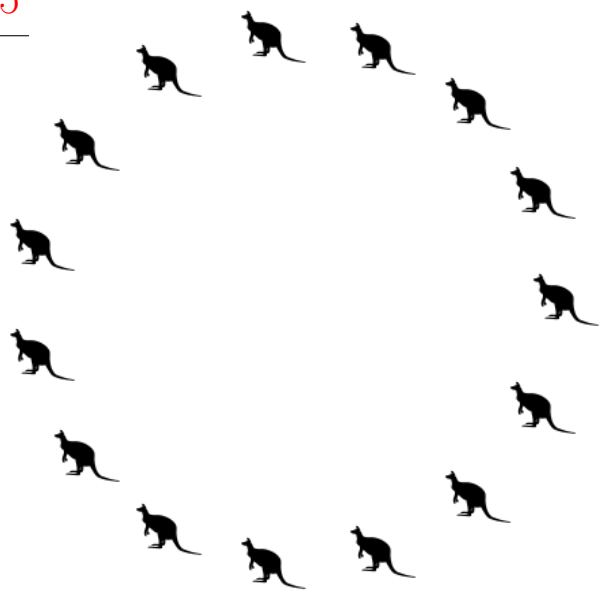

16

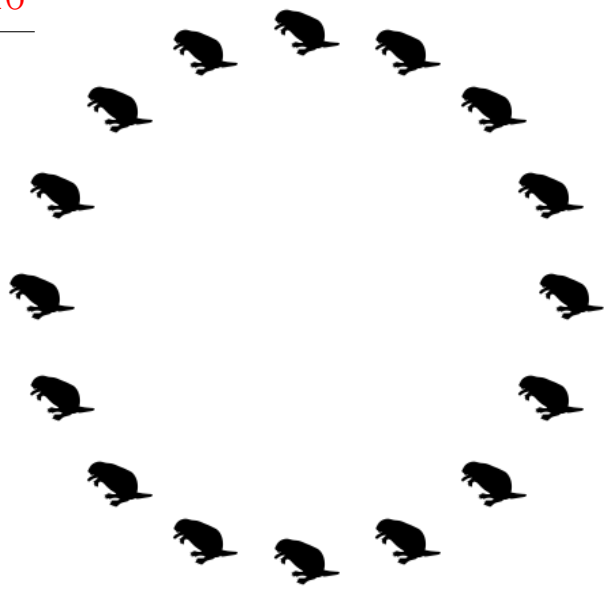

5

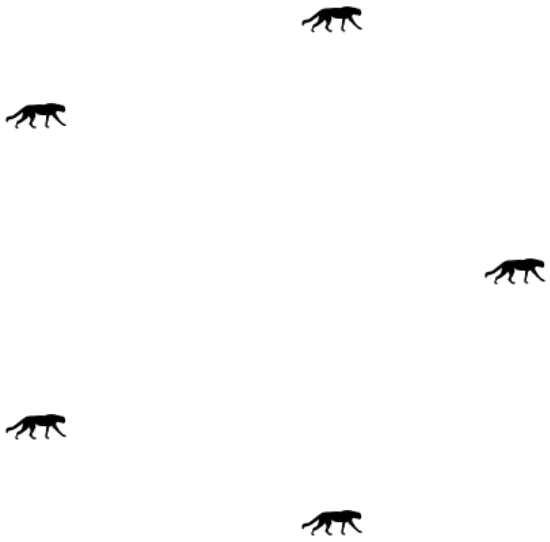

5

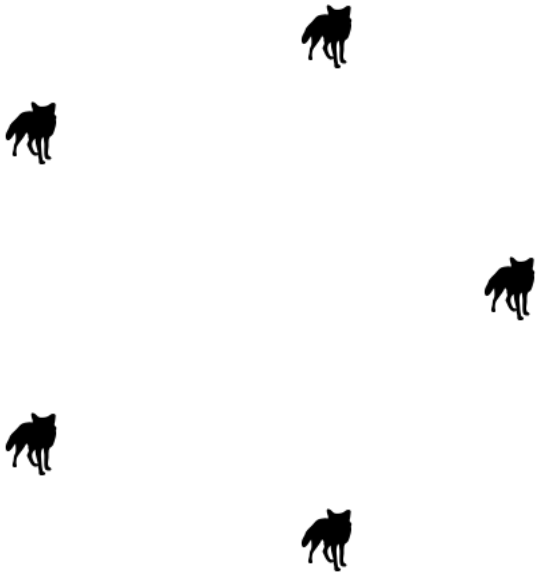