Counting Animals (A)

Count the number of animals in each group.

____

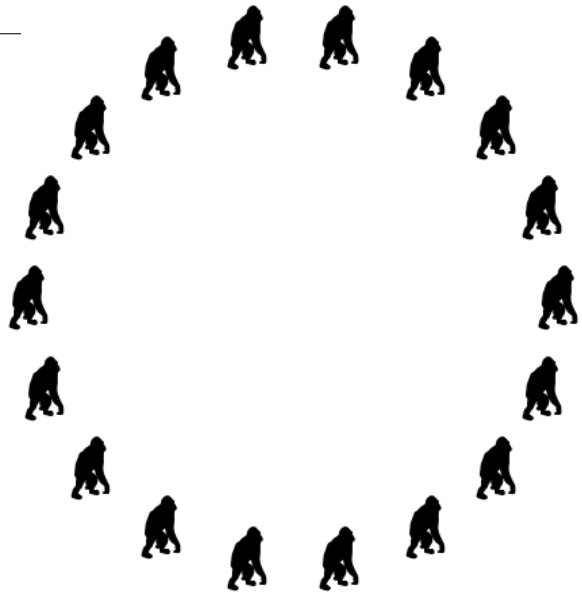

____

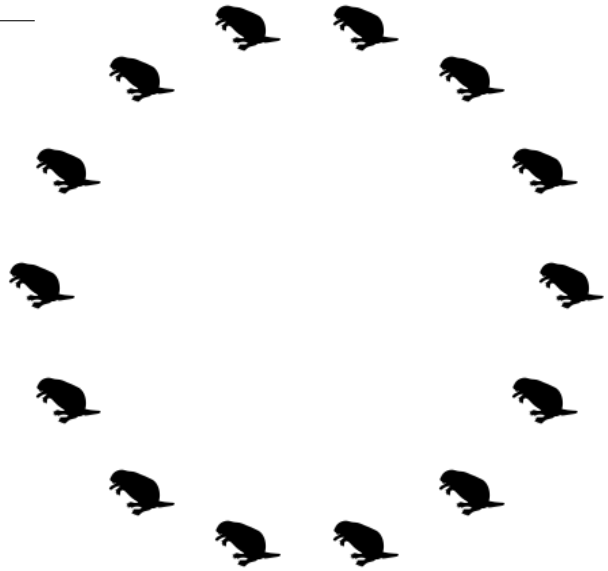

____

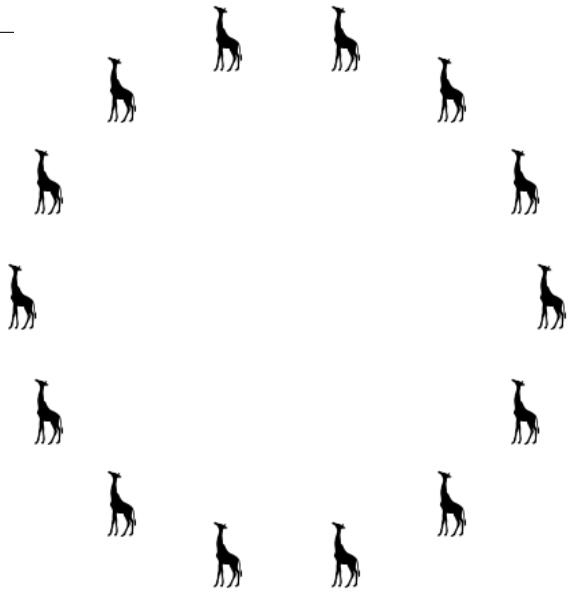

____

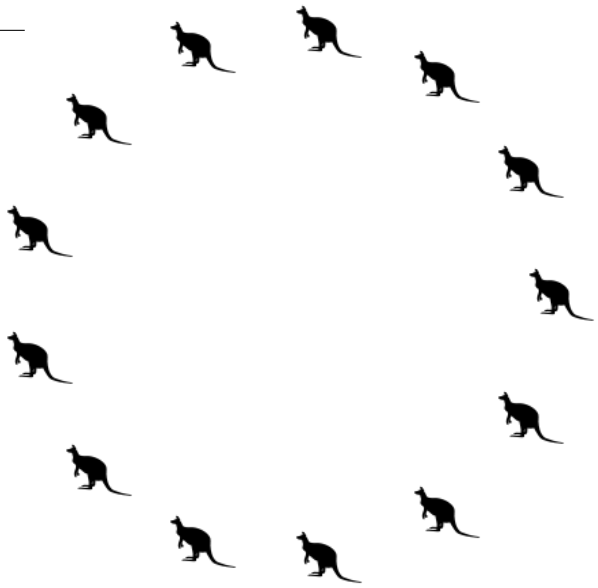

Counting Animals (A) Answers

Count the number of animals in each group.

18

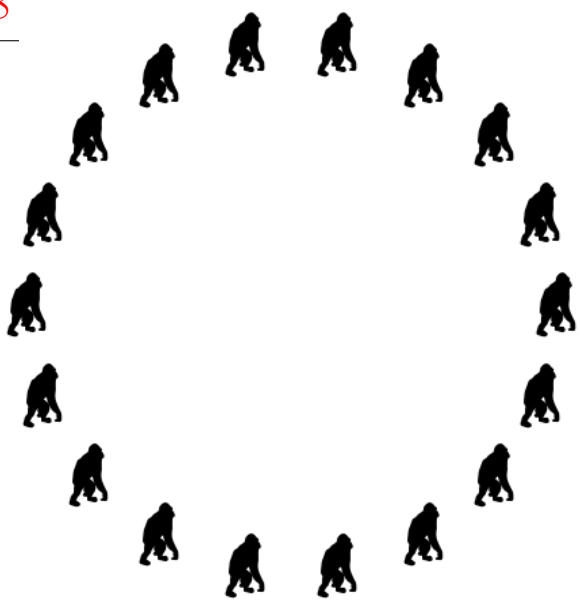

14

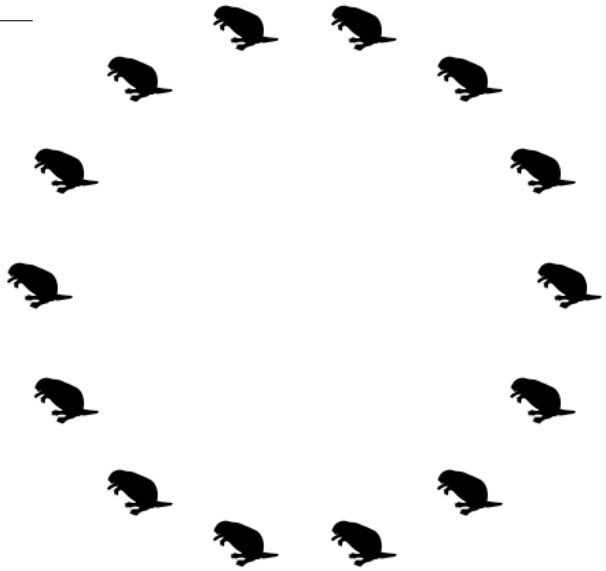

14

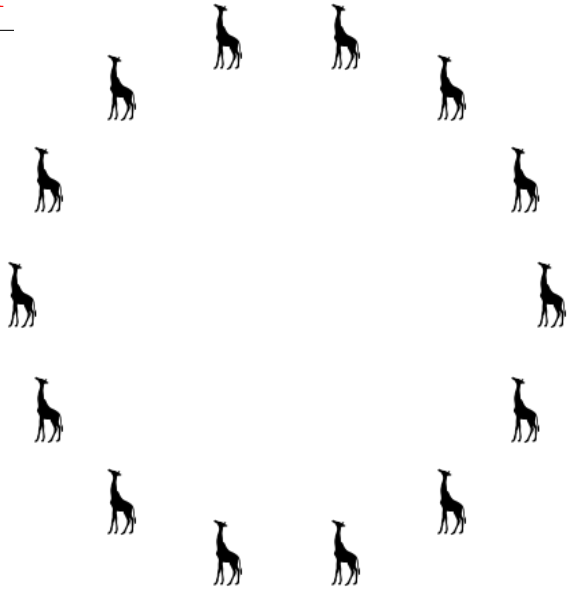

13

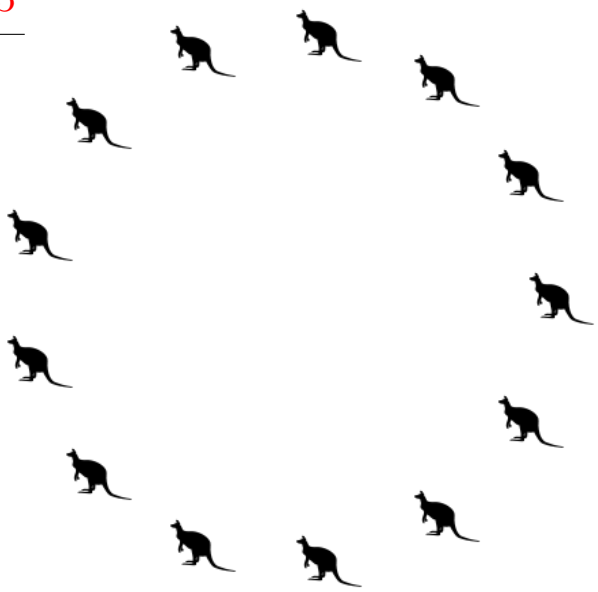

Counting Animals (B)

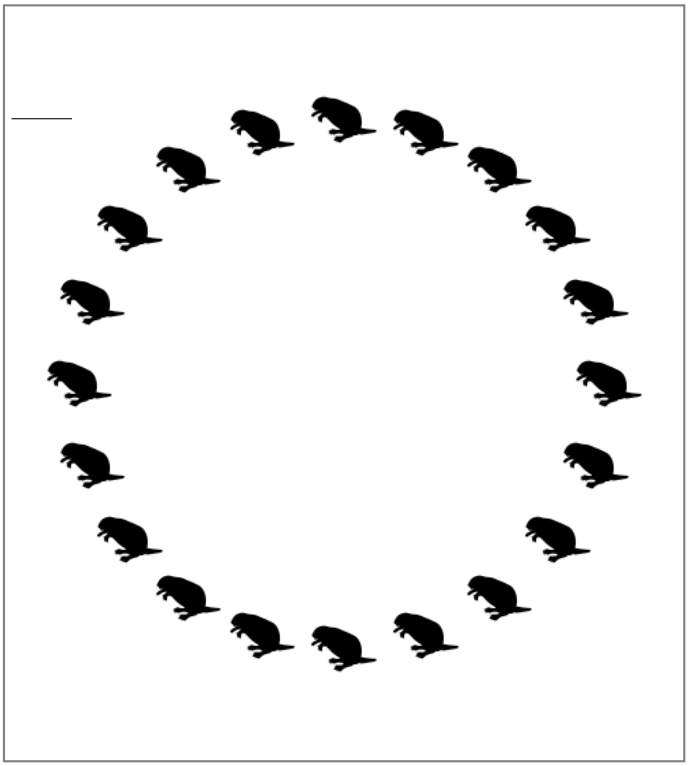

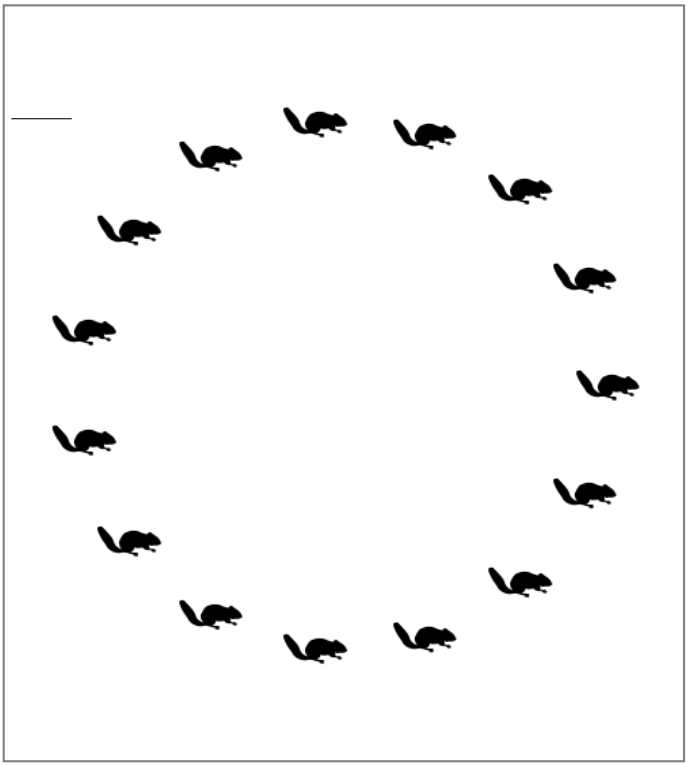

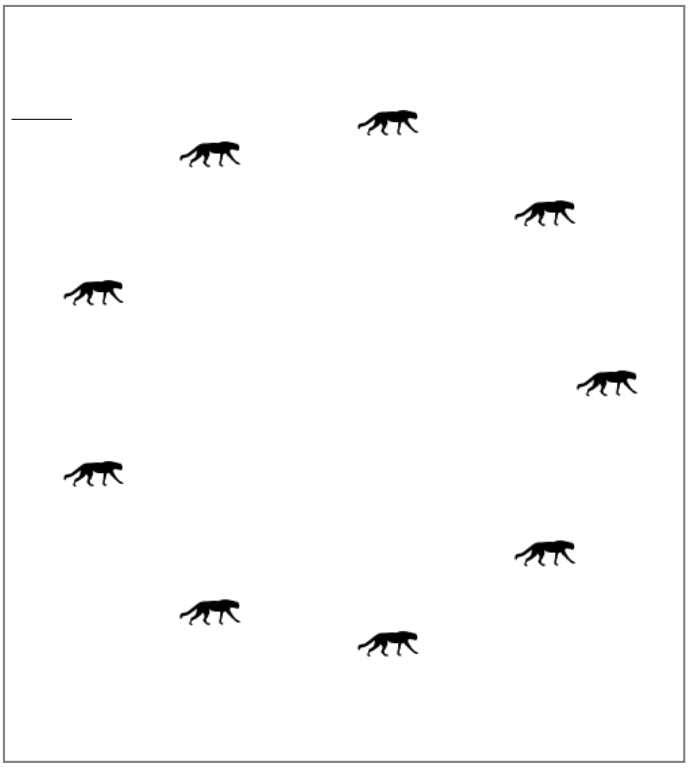

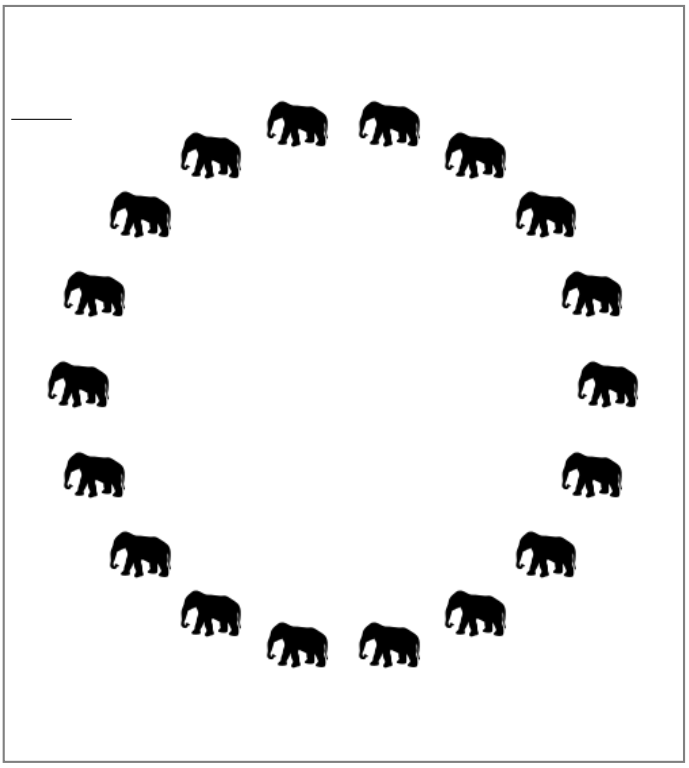

Count the number of animals in each group.

Counting Animals (B) Answers

Count the number of animals in each group.

20

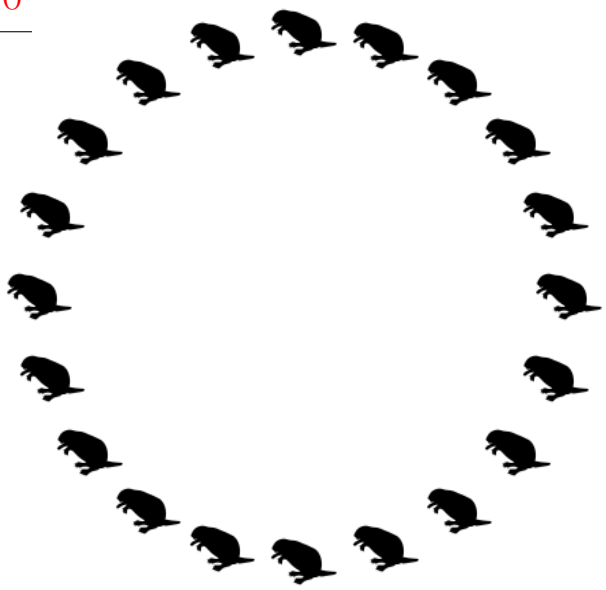

15

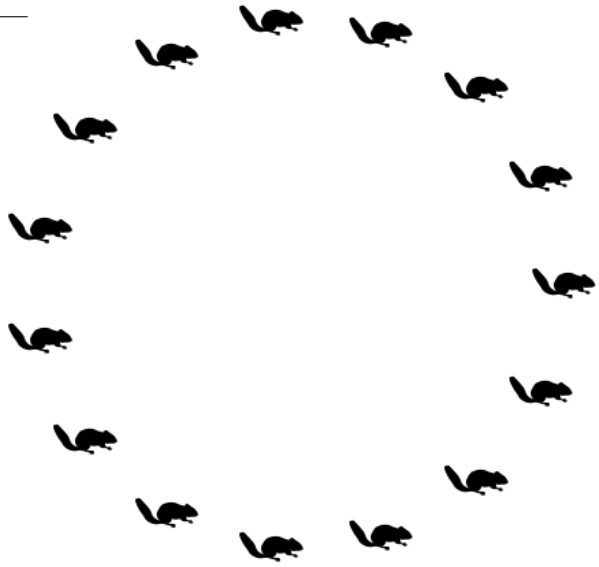

9

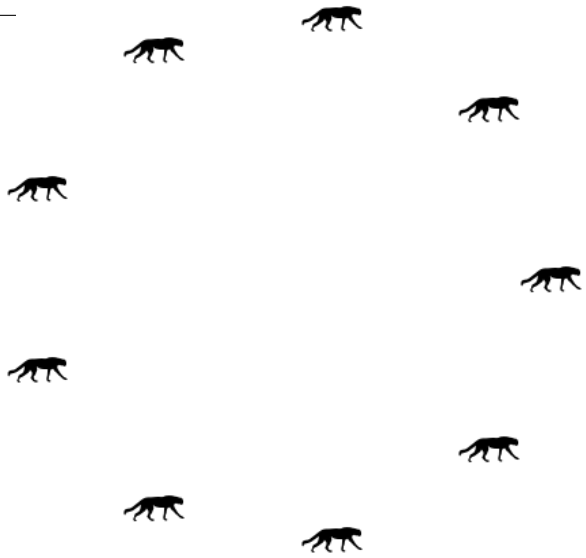

18

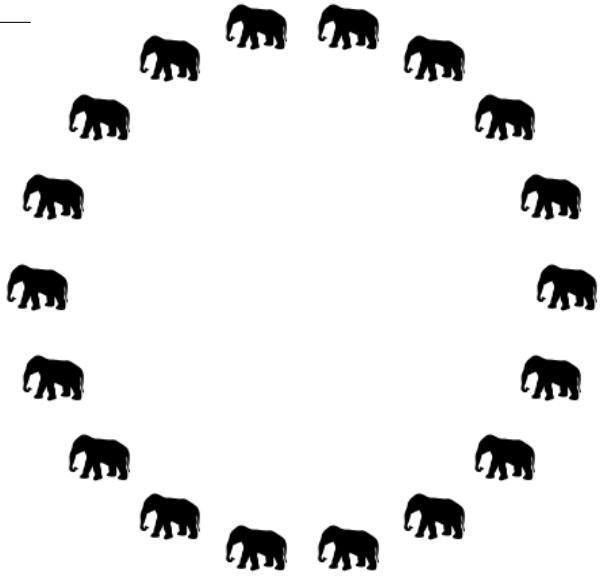

Counting Animals (C)

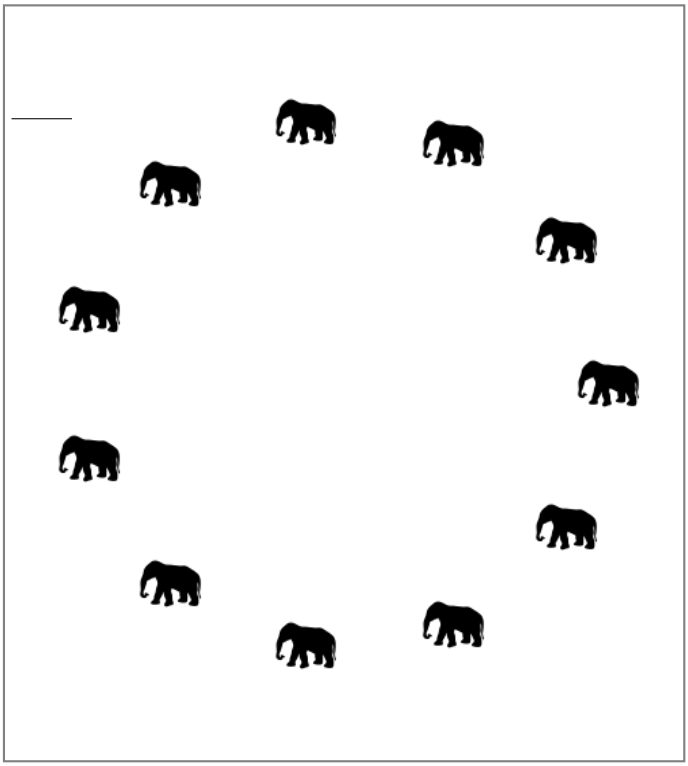

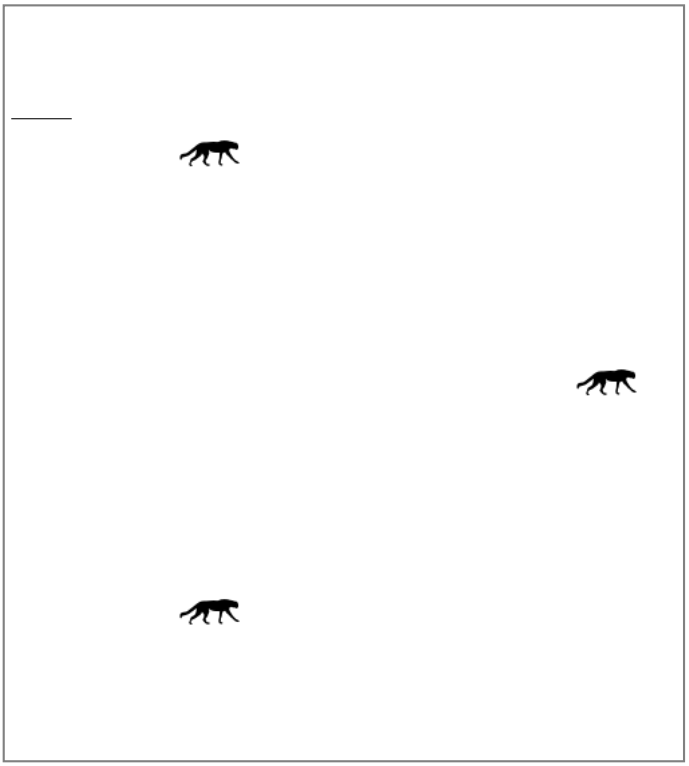

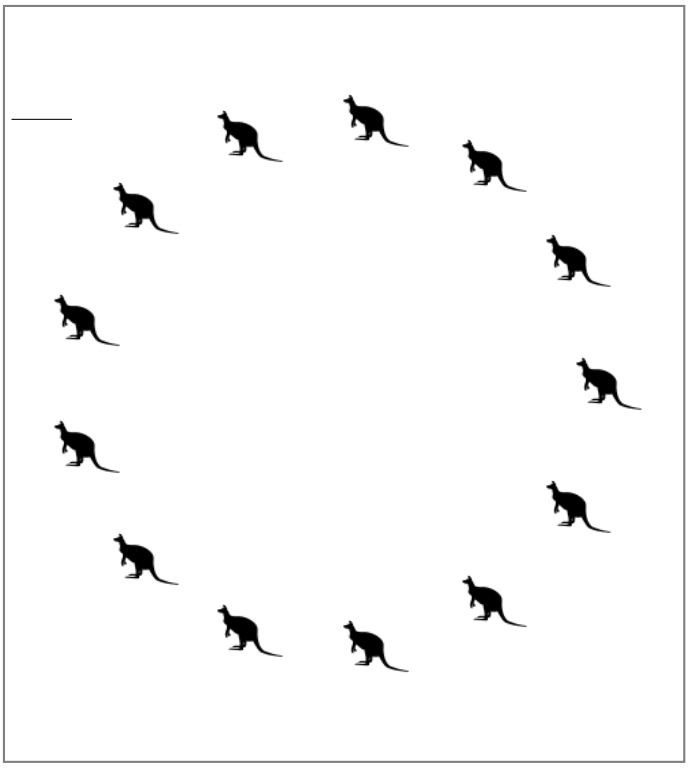

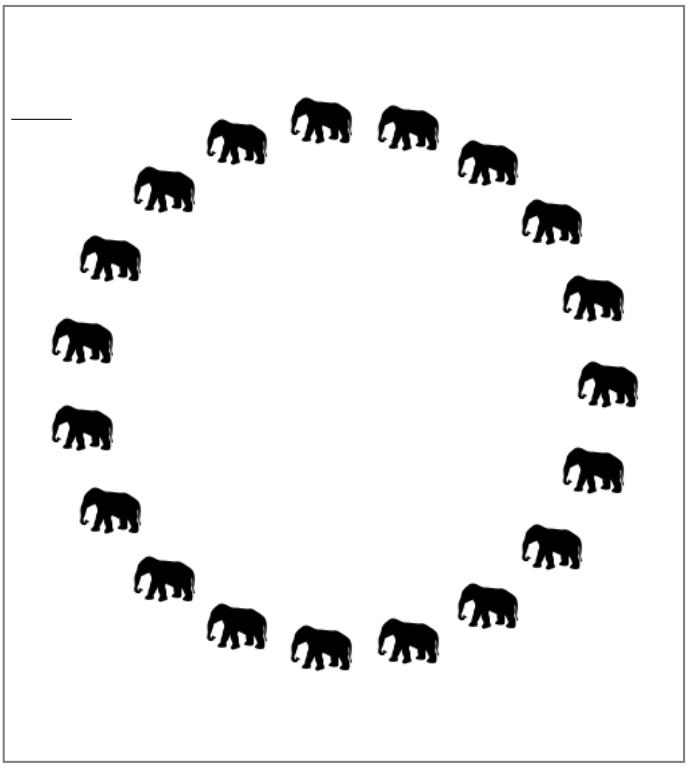

Count the number of animals in each group.

Counting Animals (C) Answers

Count the number of animals in each group.

11

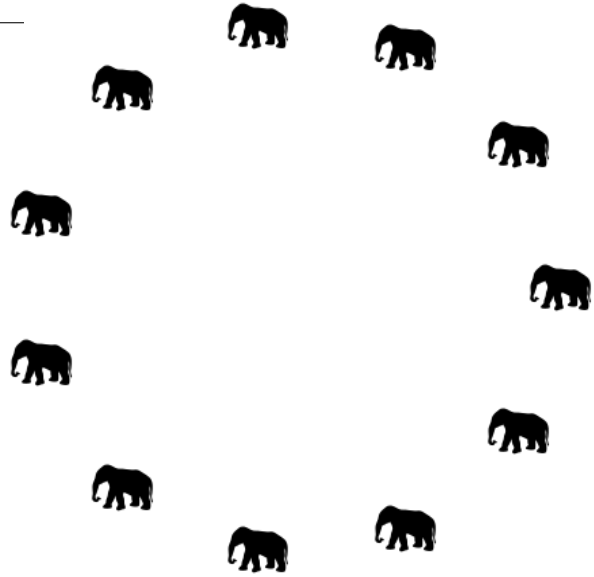

3

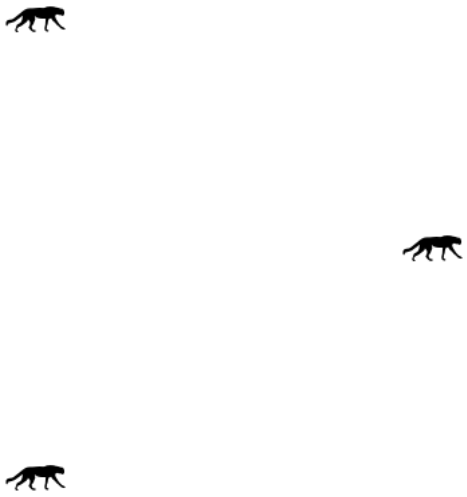

13

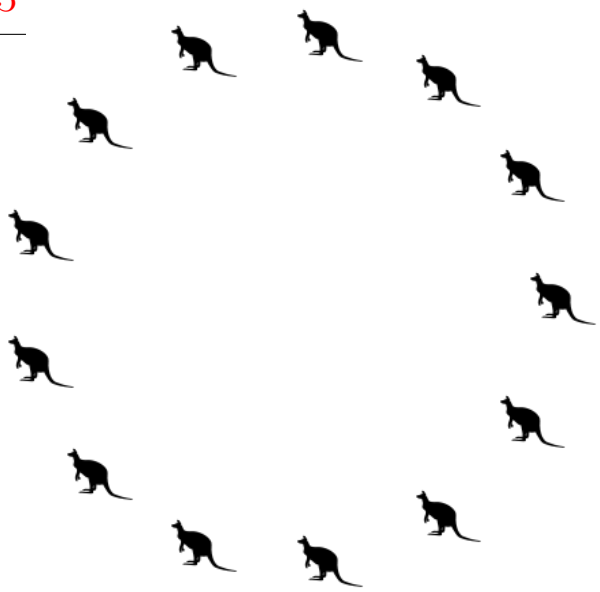

19

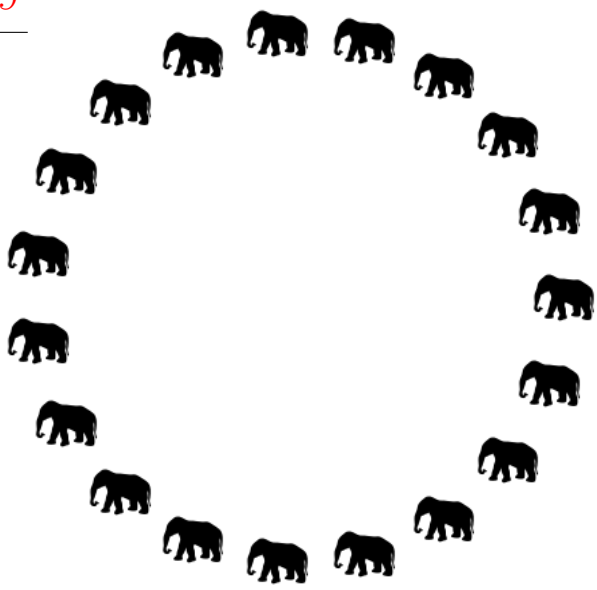

Counting Animals (D)

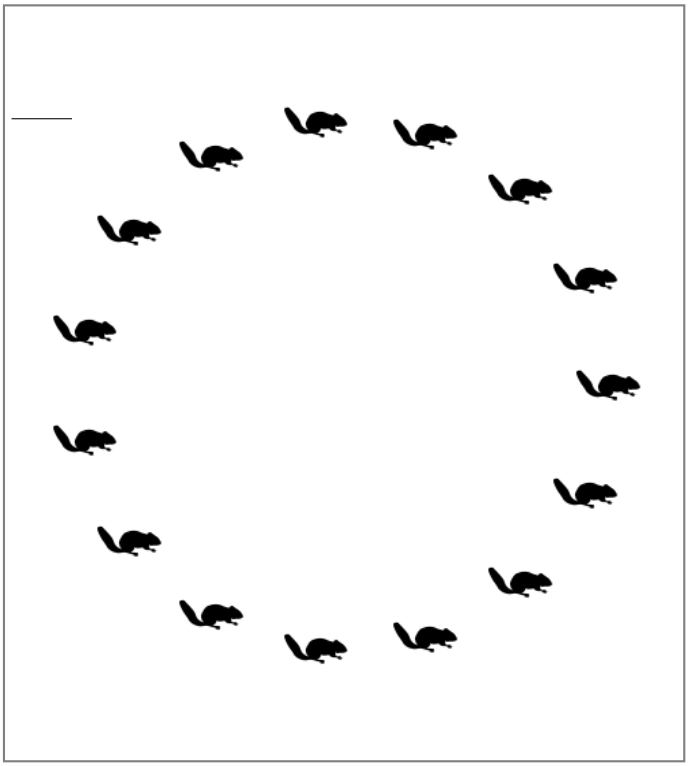

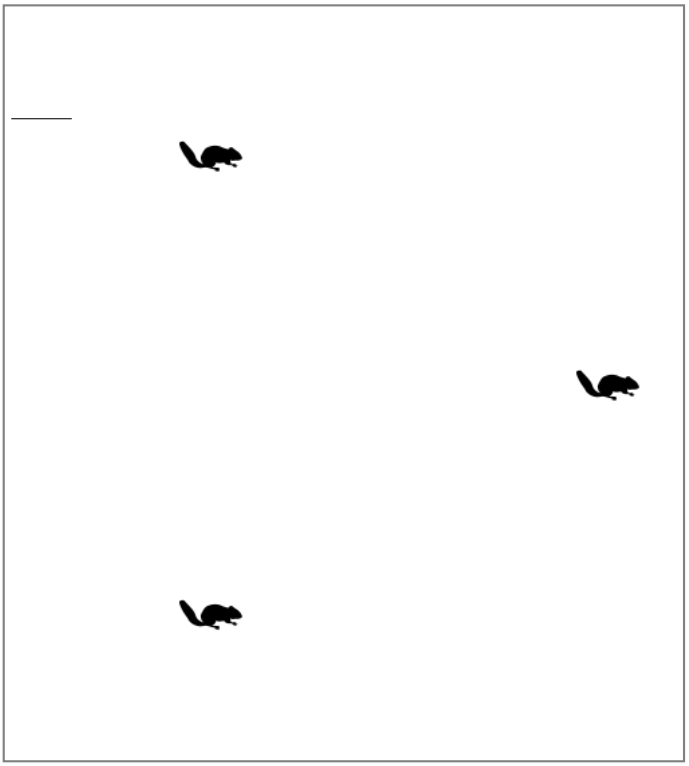

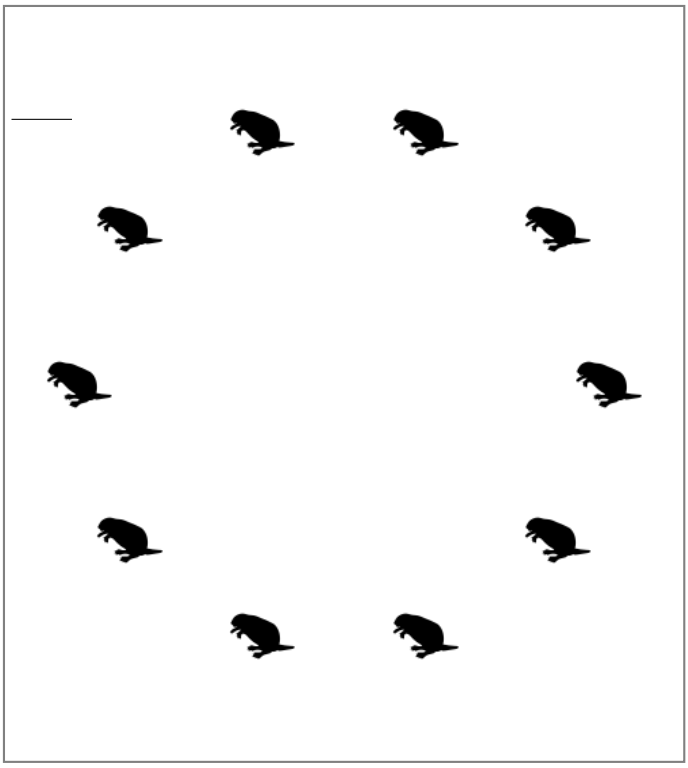

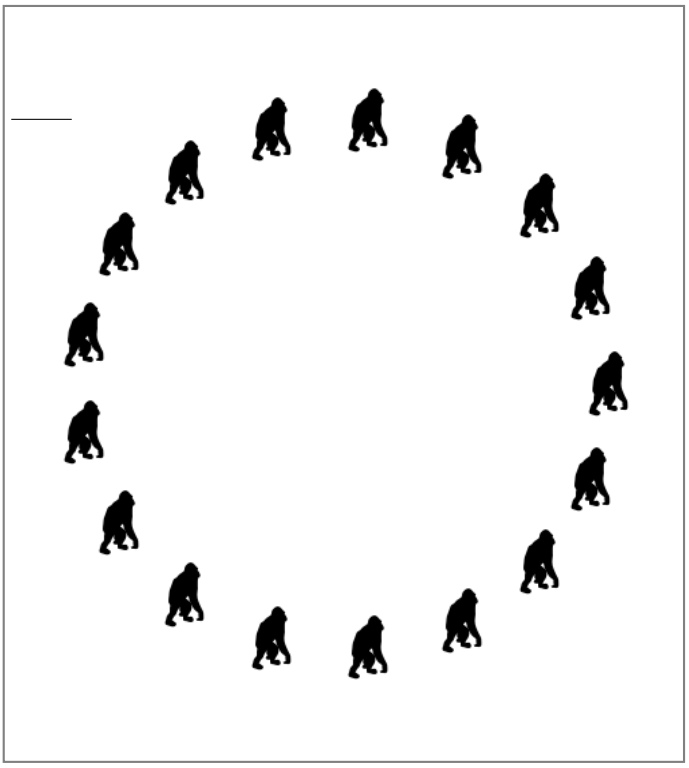

Count the number of animals in each group.

Counting Animals (D) Answers

Count the number of animals in each group.

15

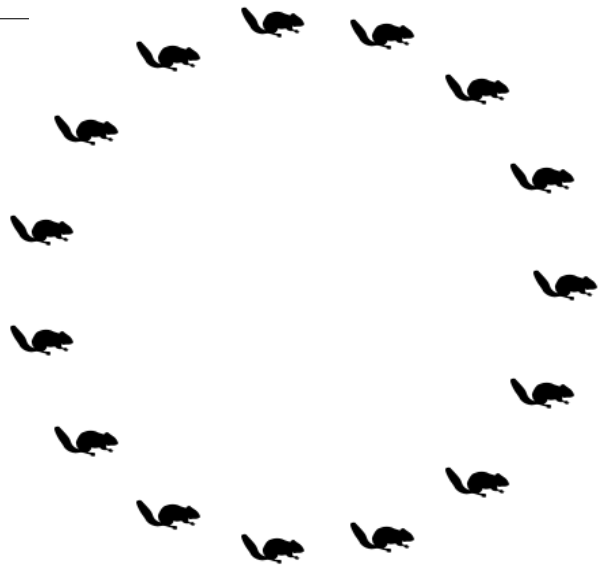

3

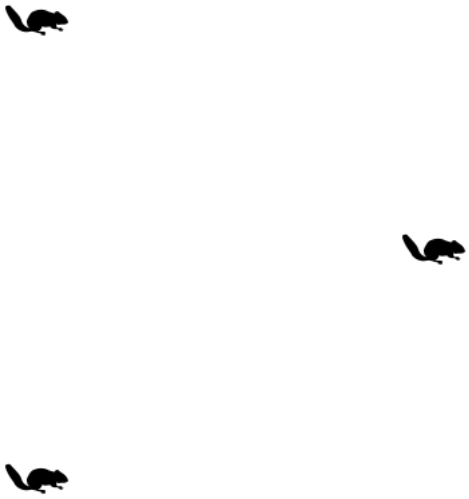

10

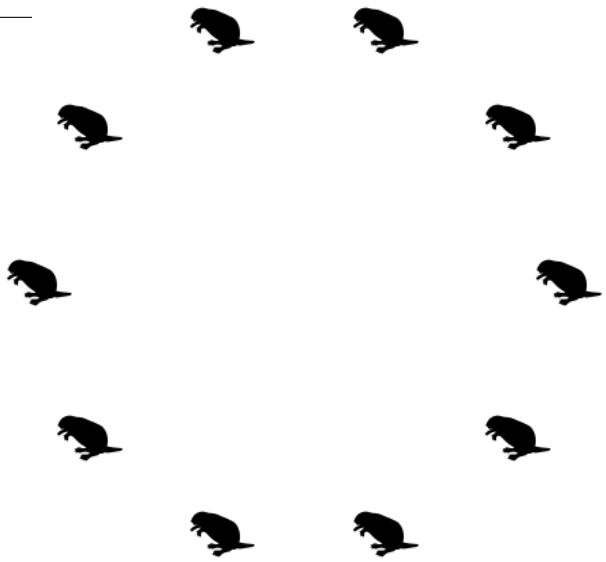

17

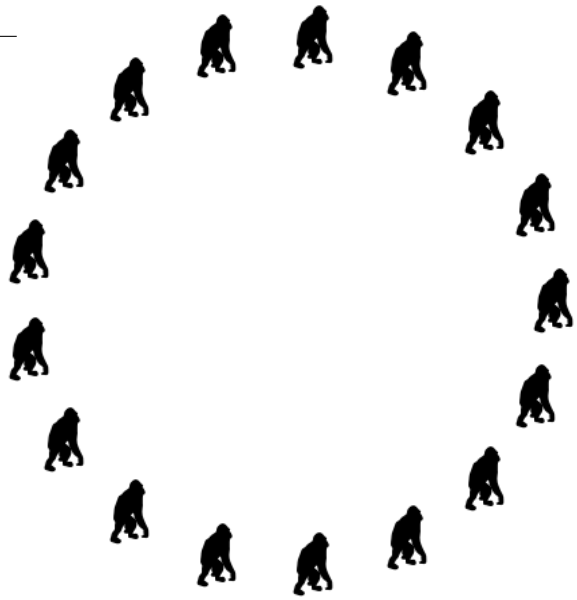

Counting Animals (E)

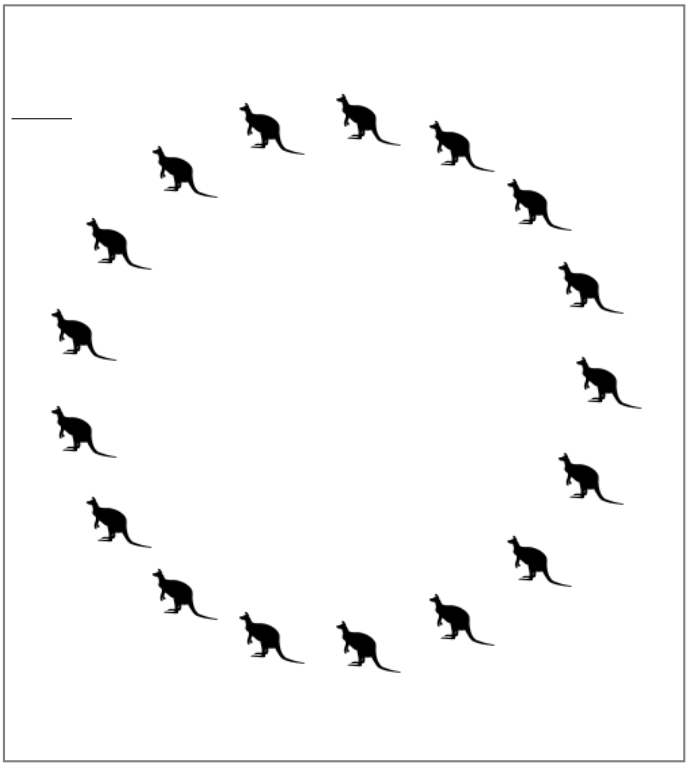

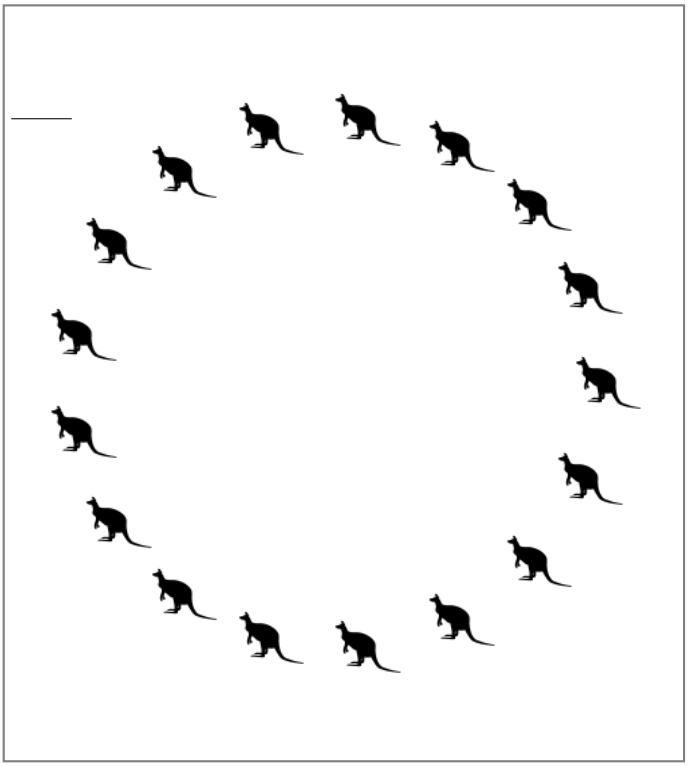

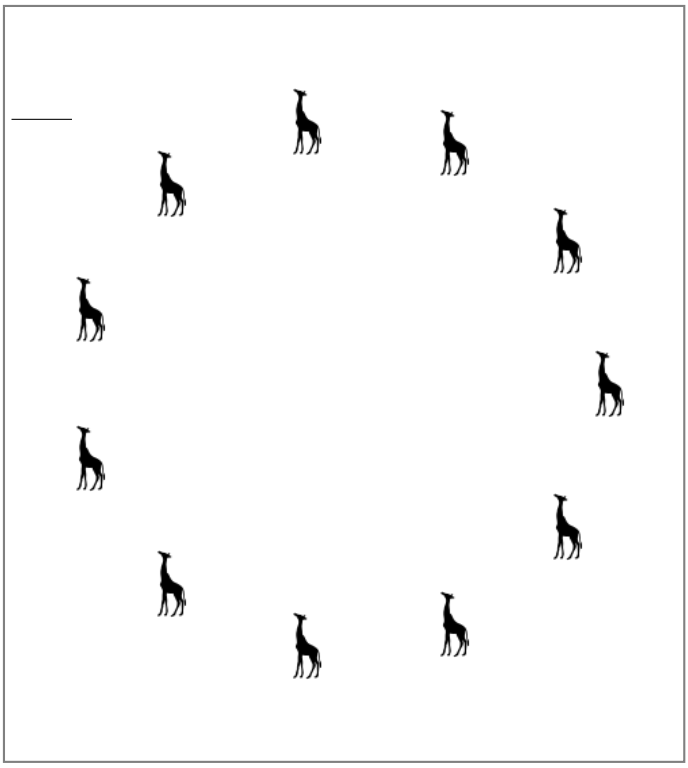

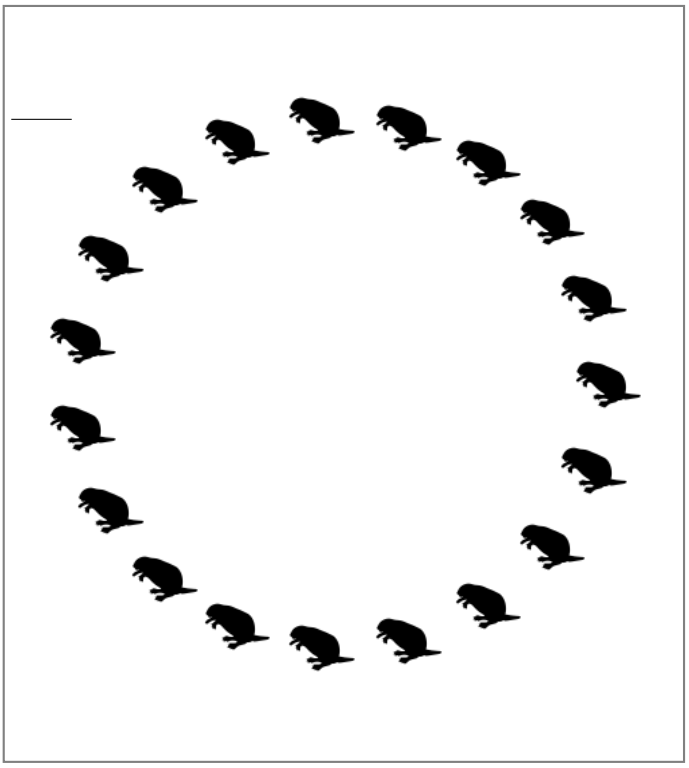

Count the number of animals in each group.

Counting Animals (E) Answers

Count the number of animals in each group.

17

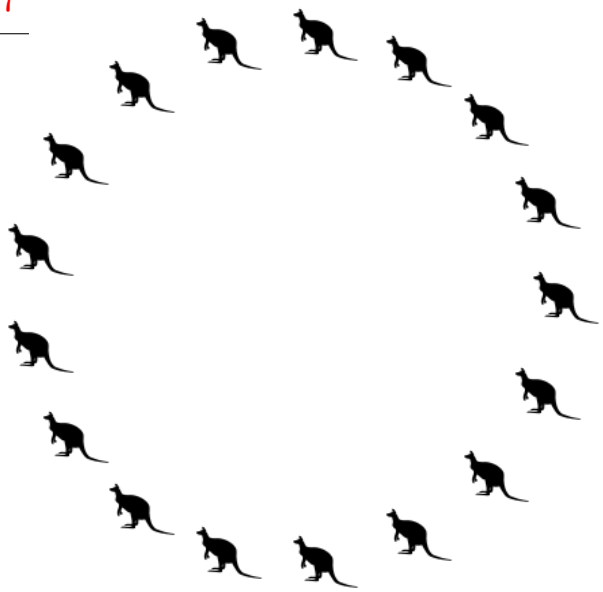

17

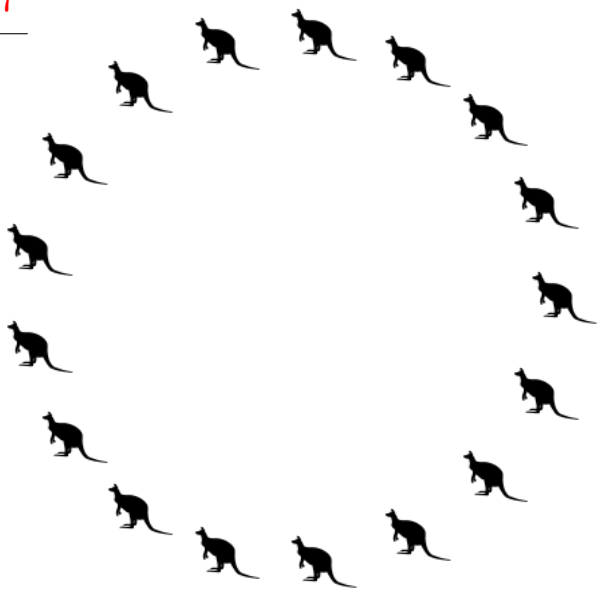

11

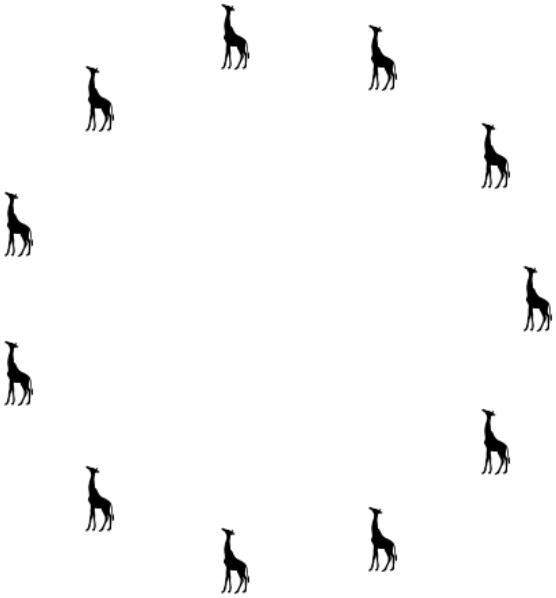

19

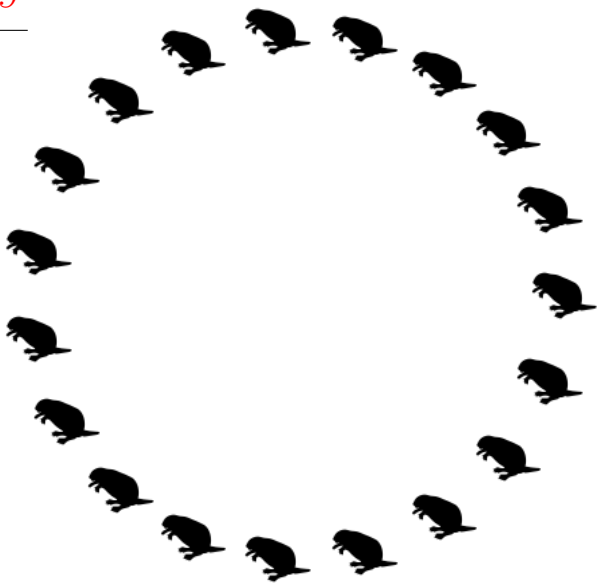

Counting Animals (F)

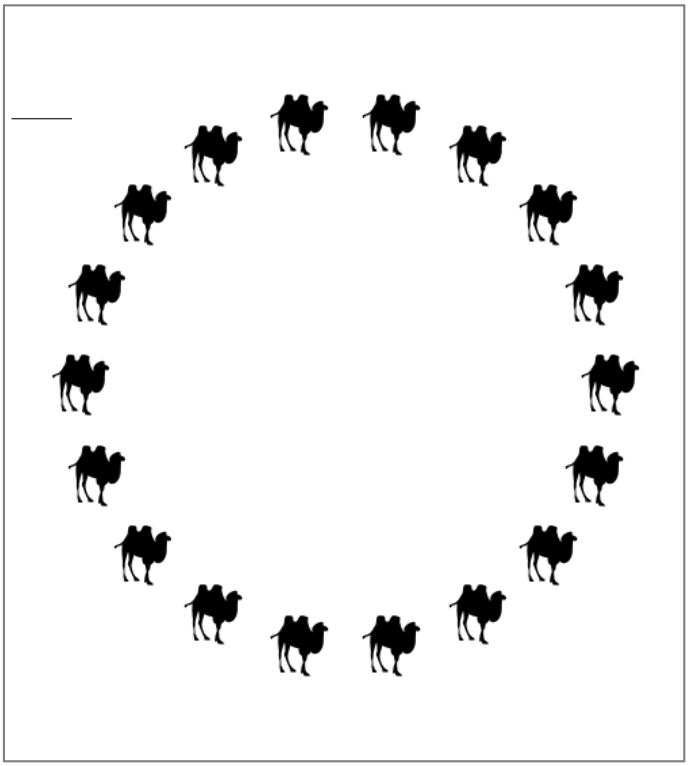

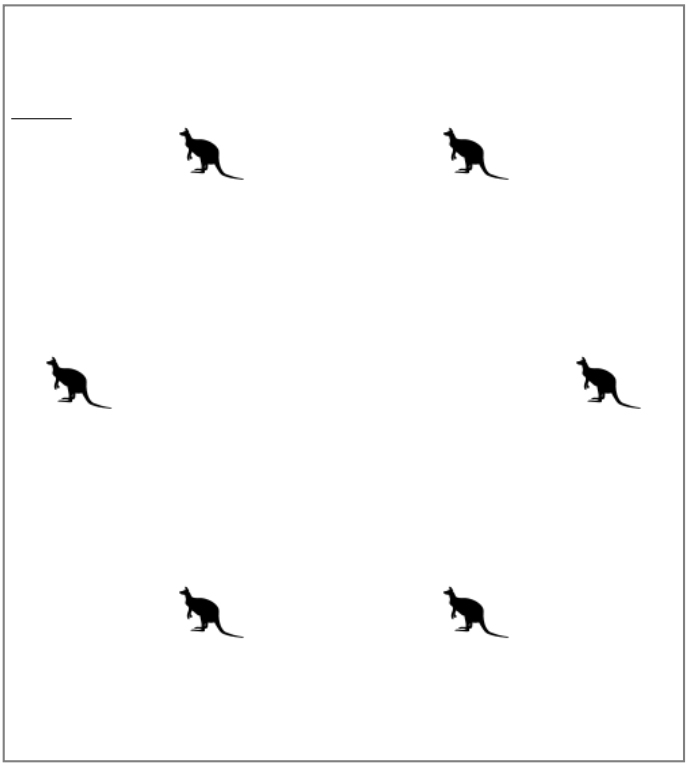

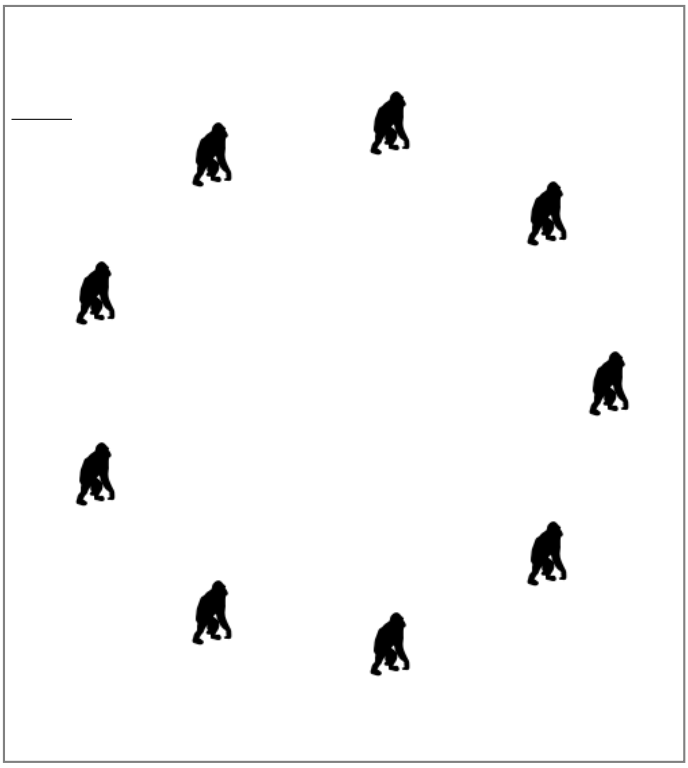

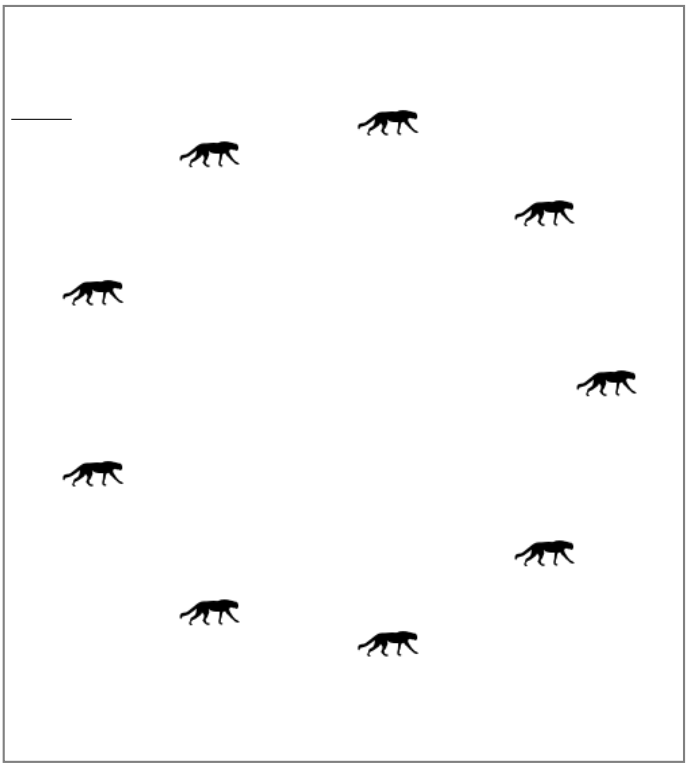

Count the number of animals in each group.

Counting Animals (F) Answers

Count the number of animals in each group.

18

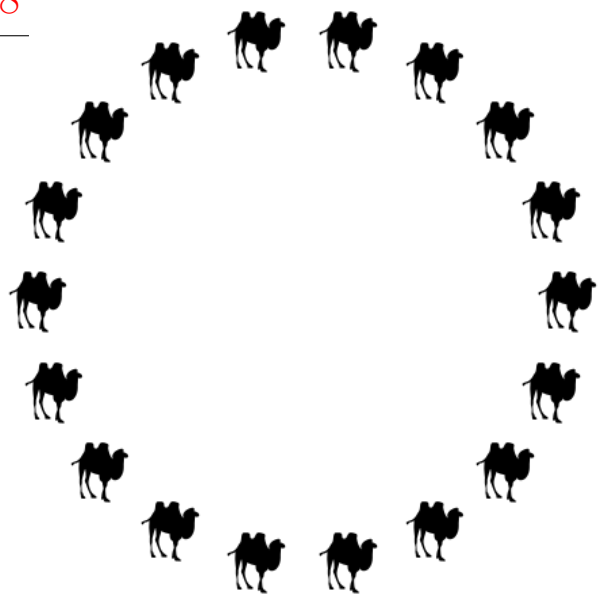

6

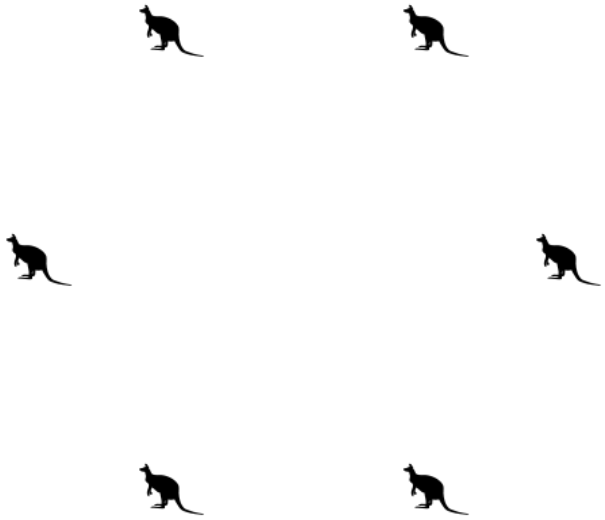

9

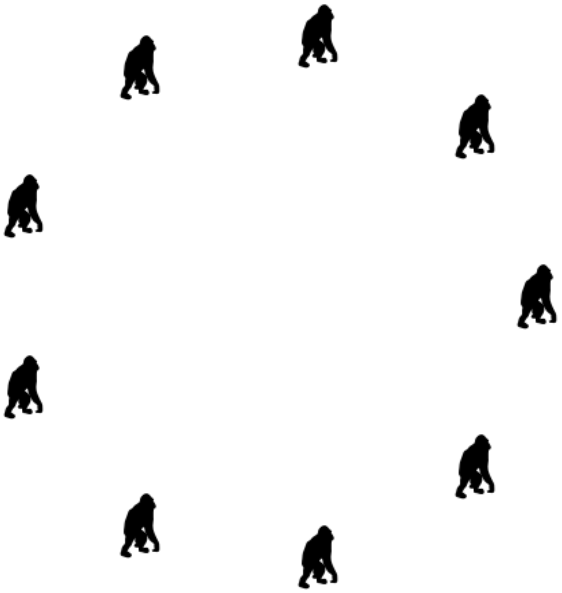

9

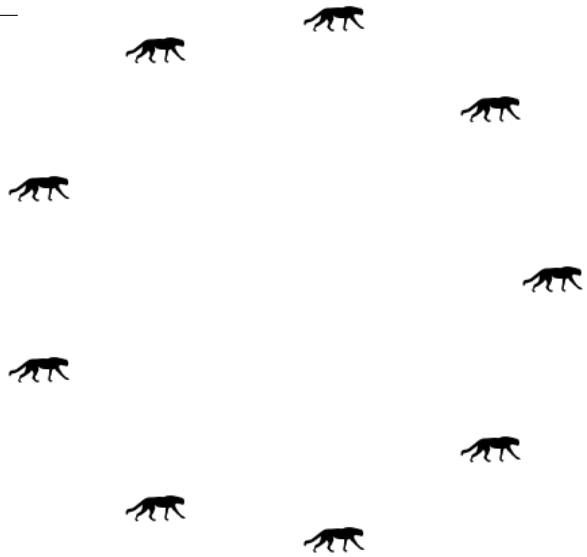

Counting Animals (G)

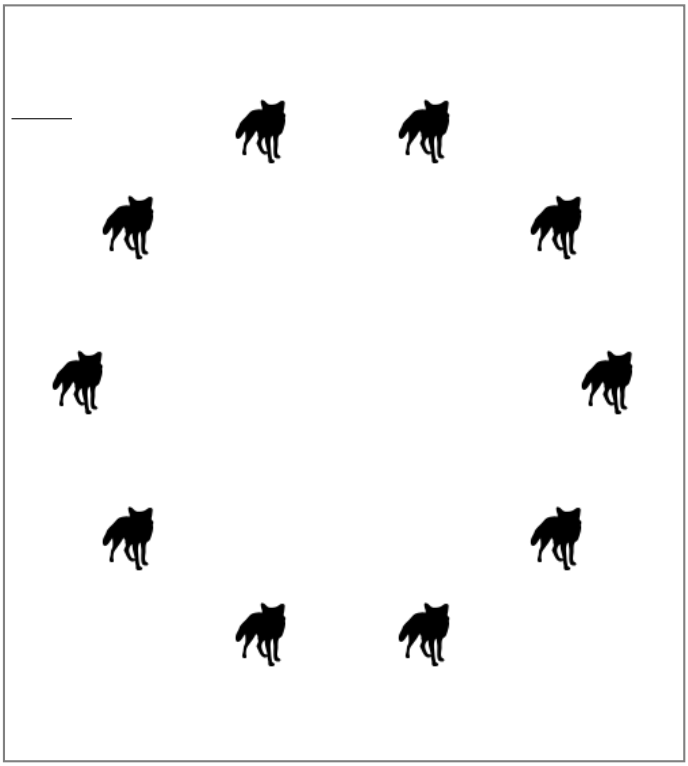

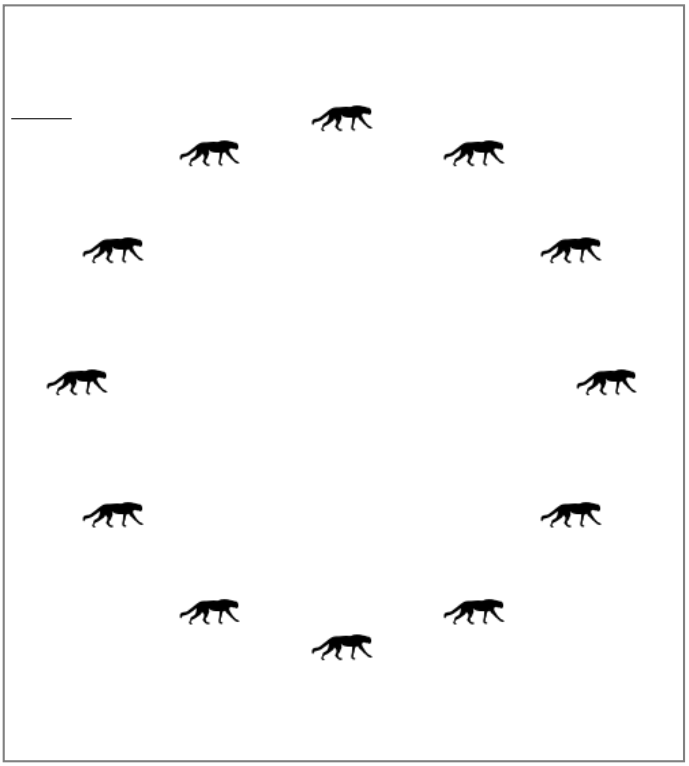

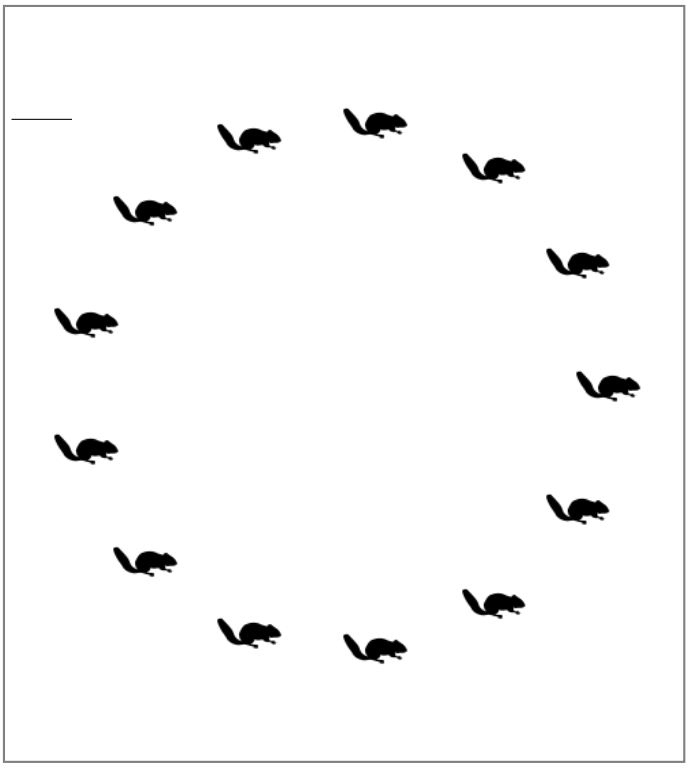

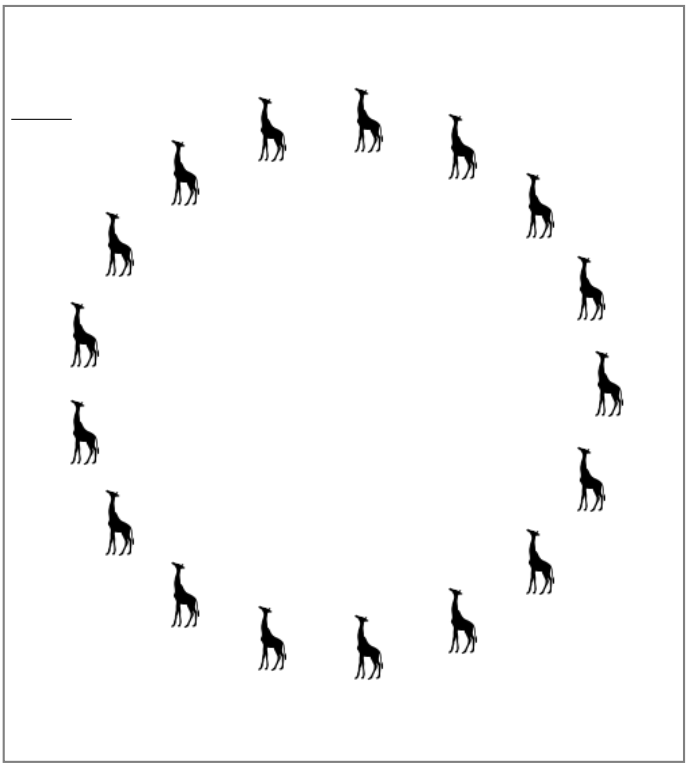

Count the number of animals in each group.

Counting Animals (G) Answers

Count the number of animals in each group.

10

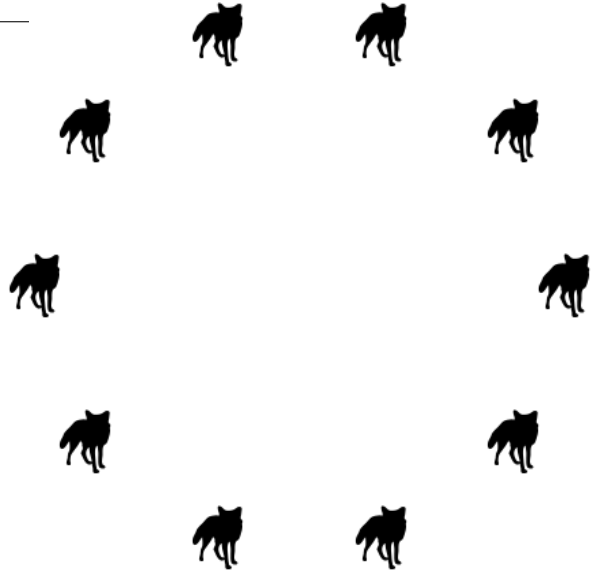

12

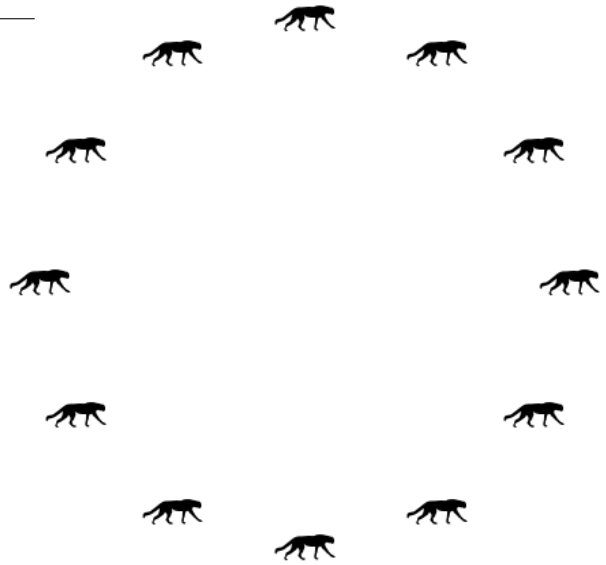

13

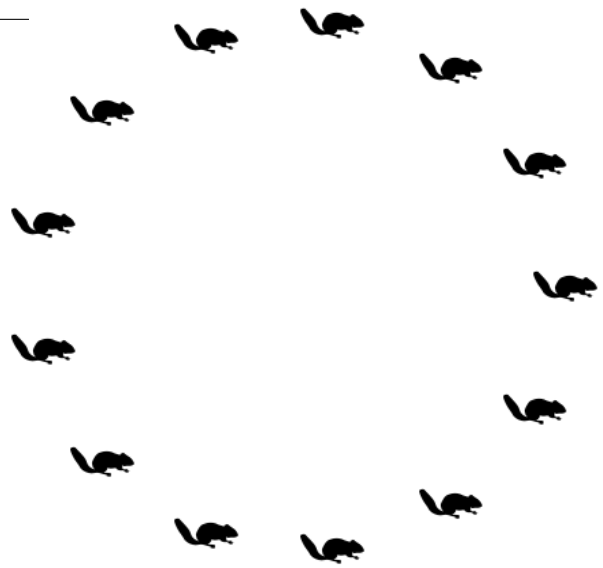

17

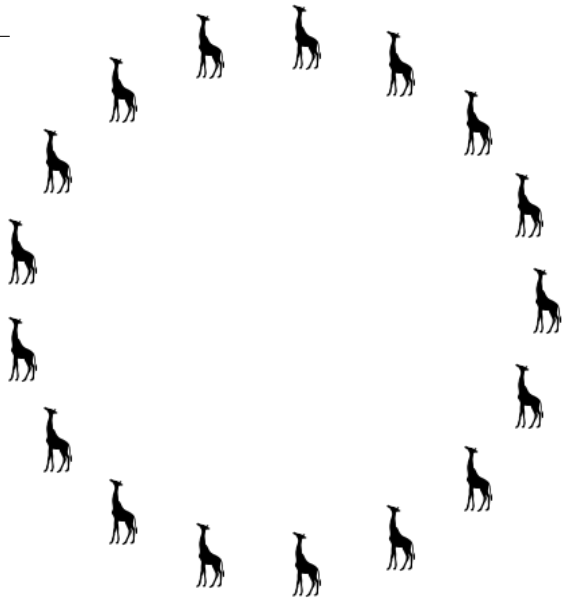

Counting Animals (H)

Count the number of animals in each group.

____

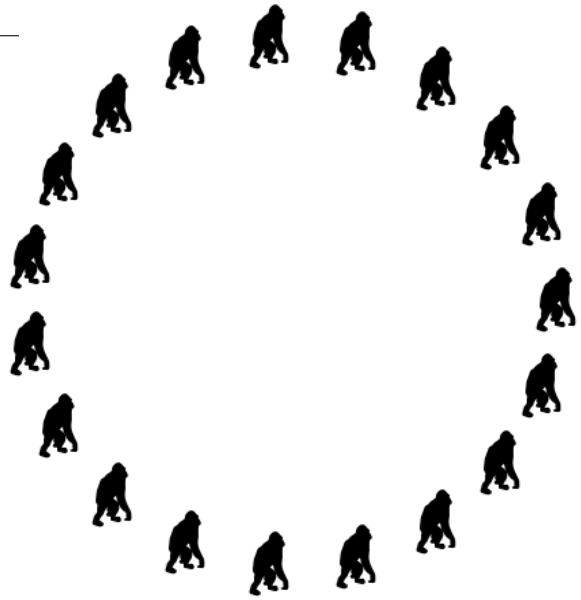

____

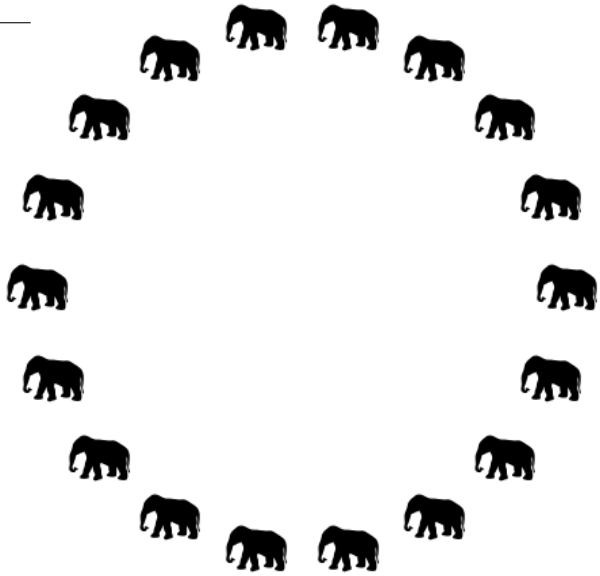

____

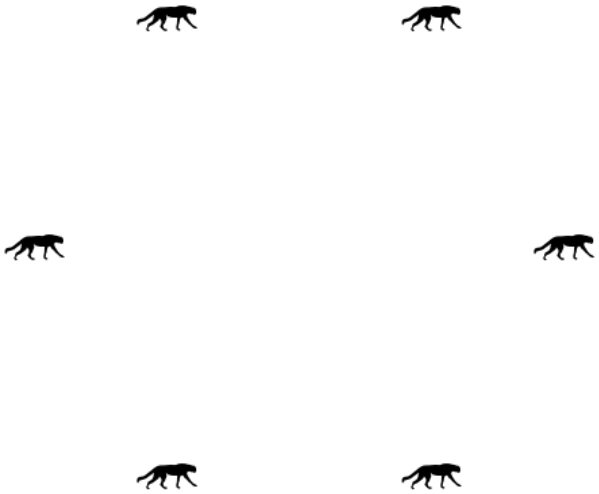

____

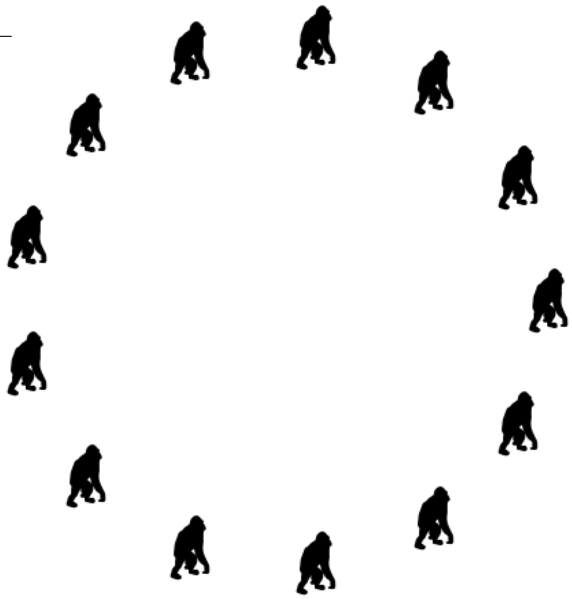

Counting Animals (H) Answers

Count the number of animals in each group.

19

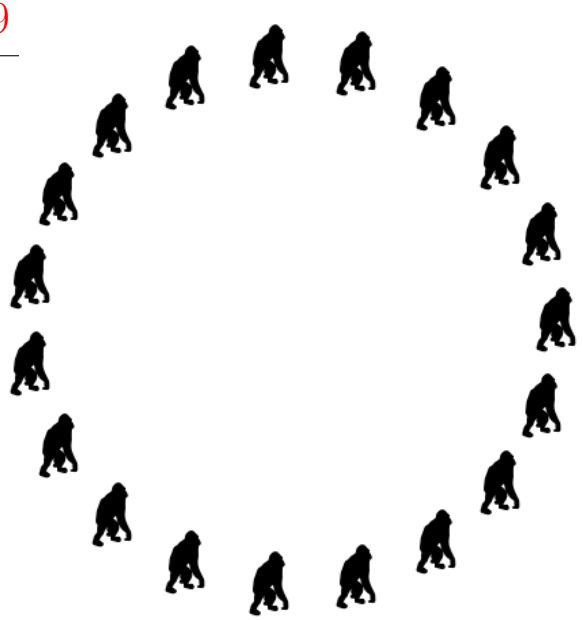

18

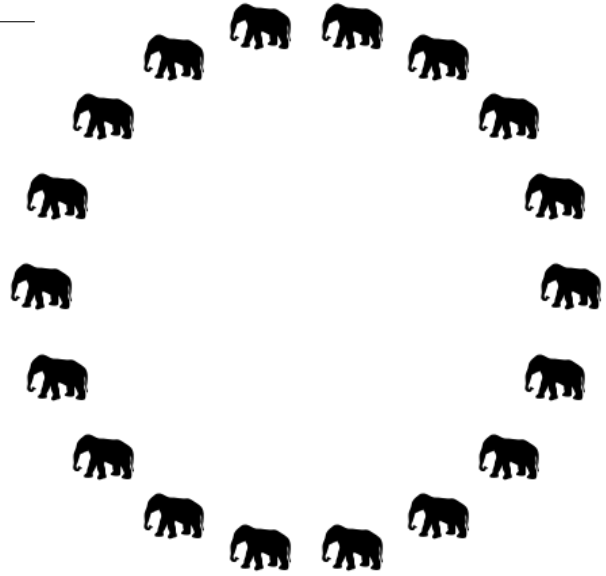

6

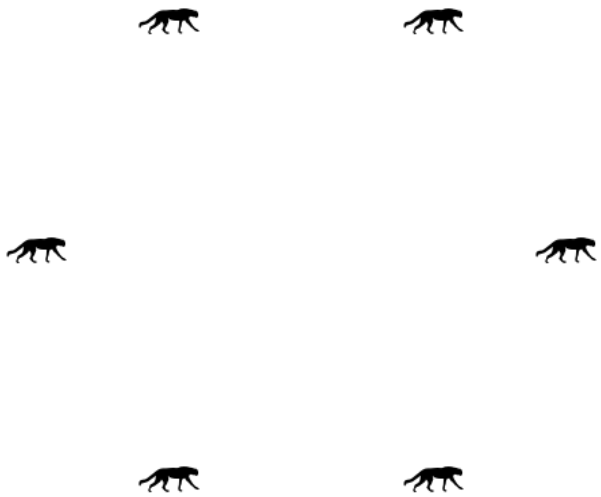

13

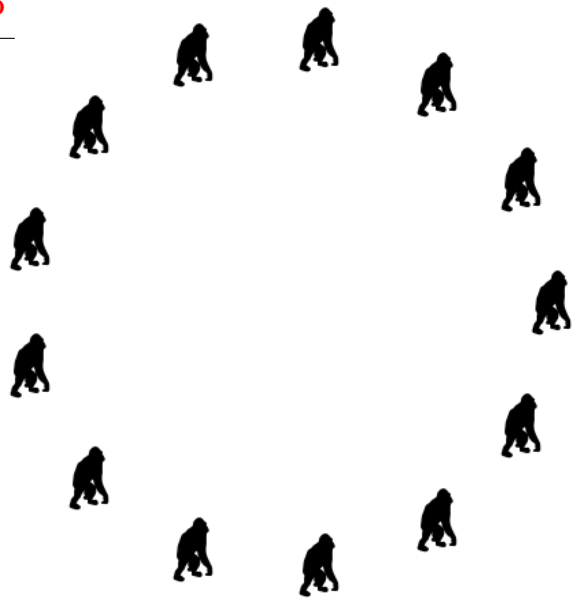

Counting Animals (I)

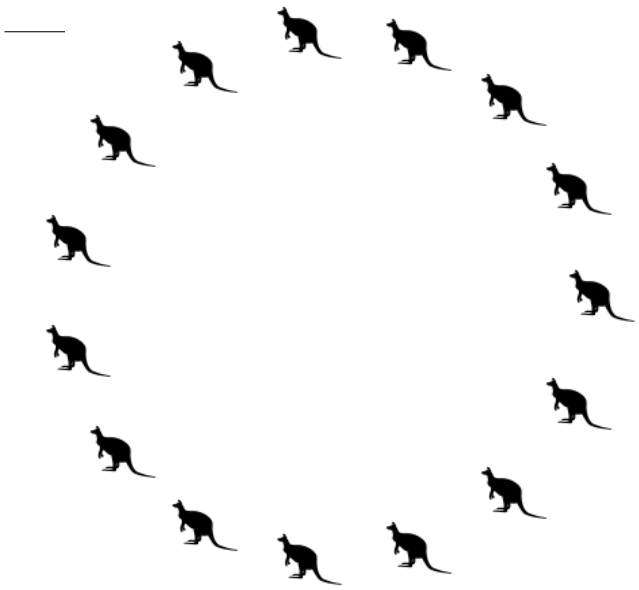

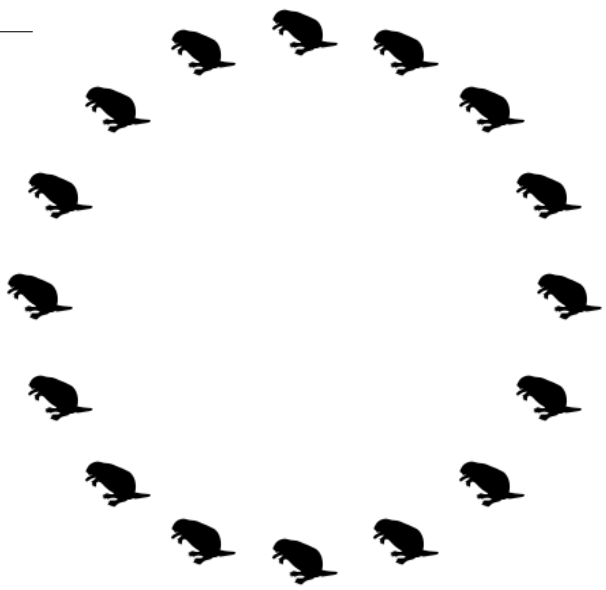

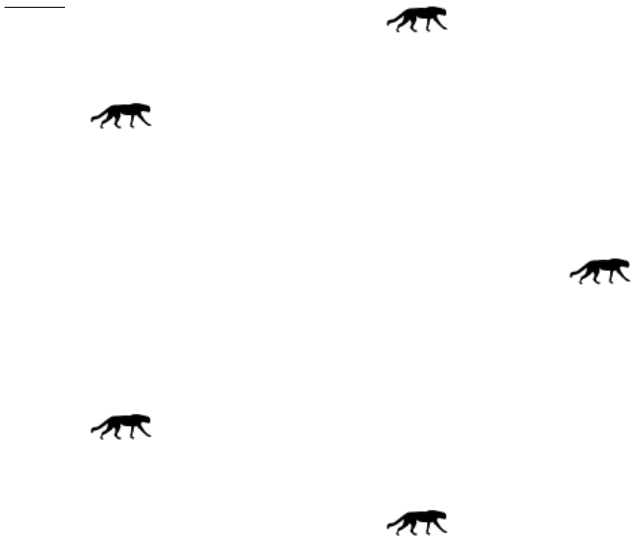

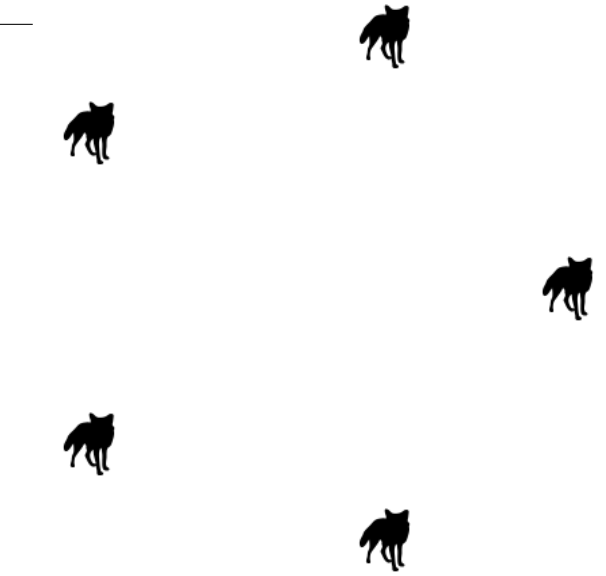

Count the number of animals in each group.

Counting Animals (I) Answers

Count the number of animals in each group.

15

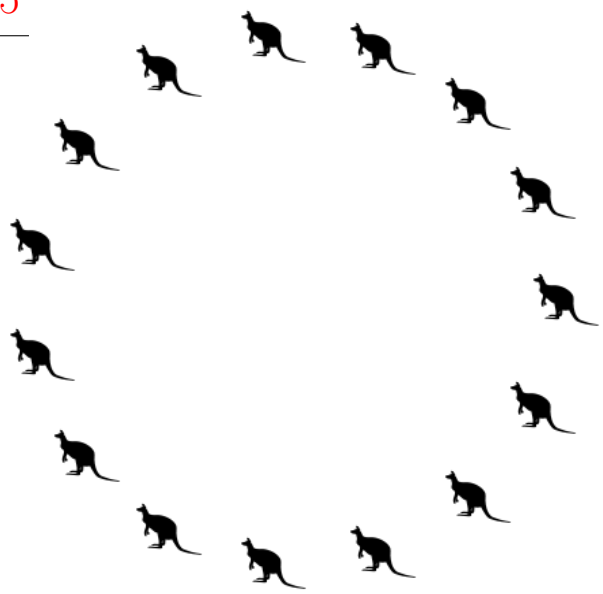

16

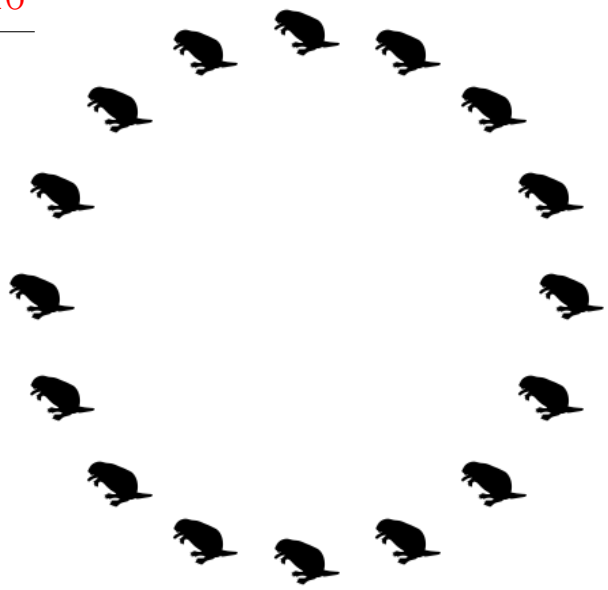

5

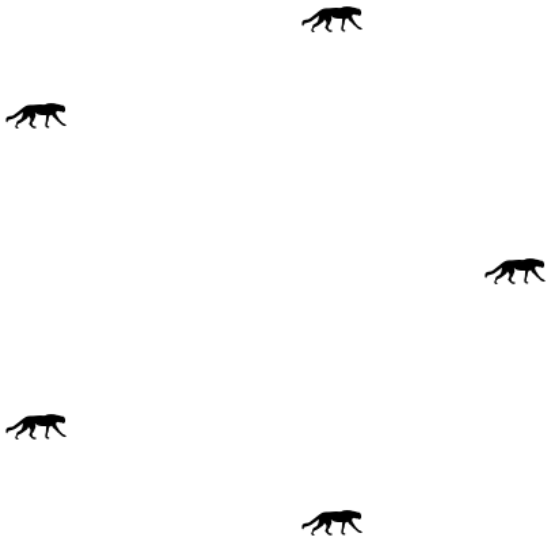

5

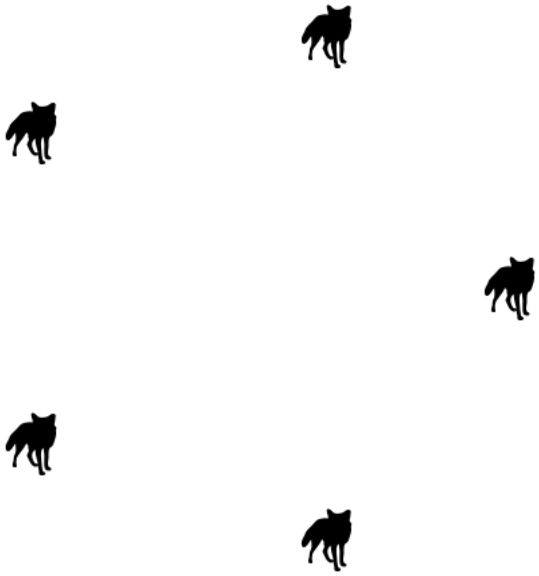

Counting Animals (J)

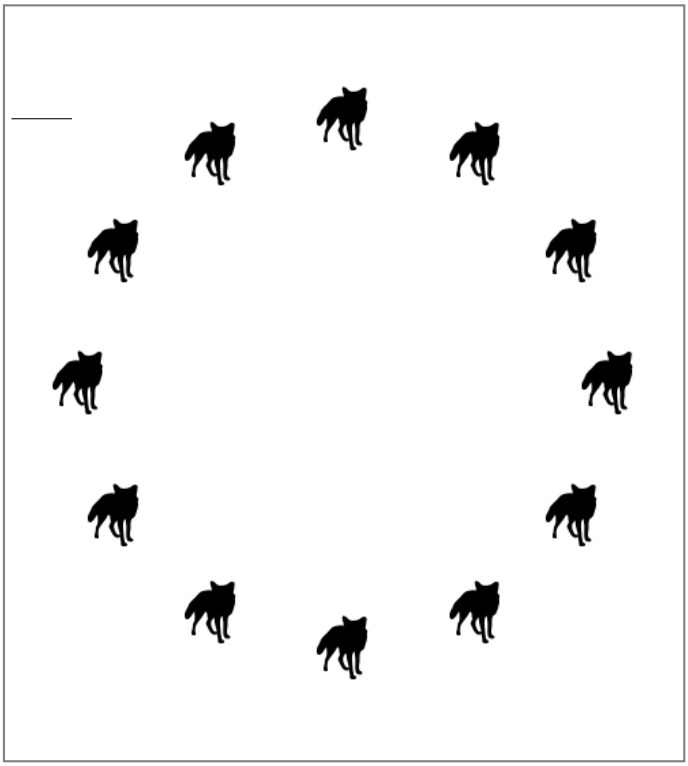

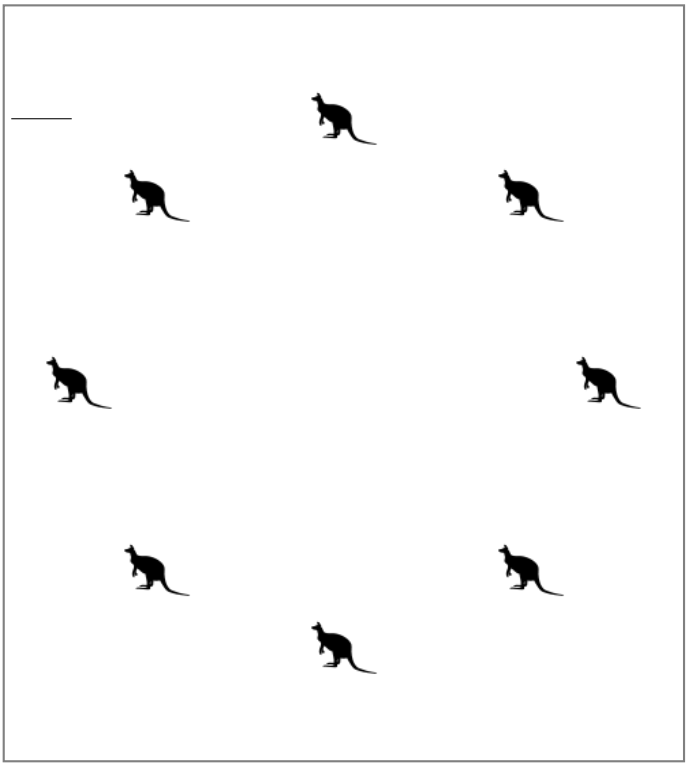

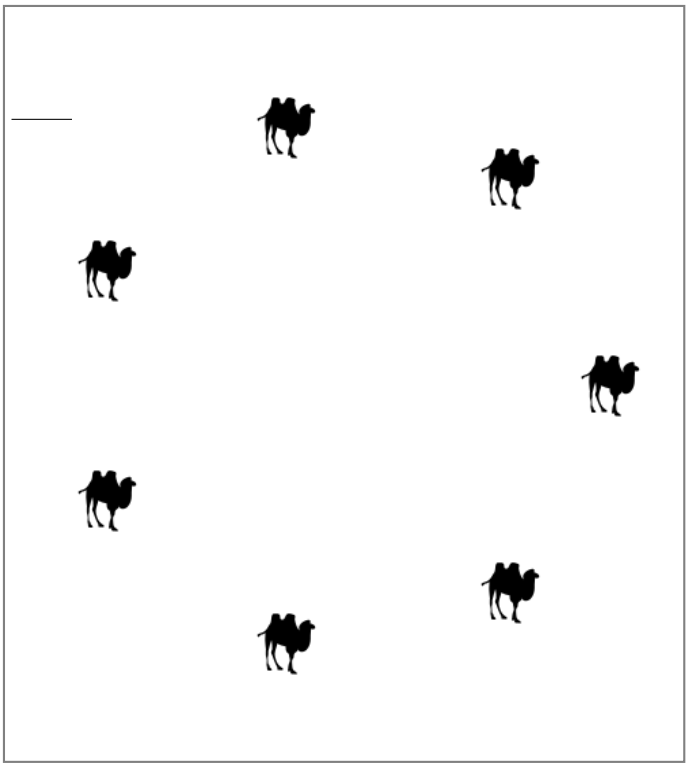

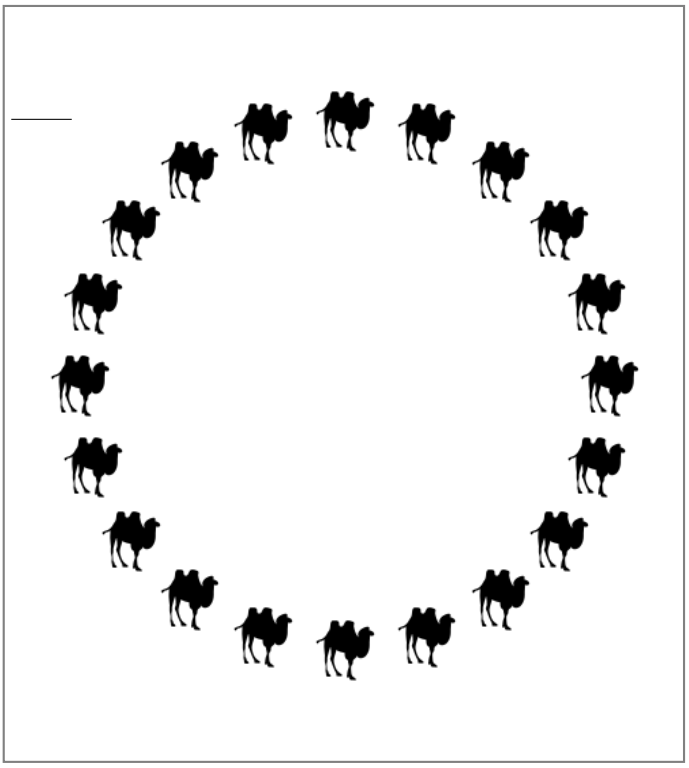

Count the number of animals in each group.

Counting Animals (J) Answers

Count the number of animals in each group.

12

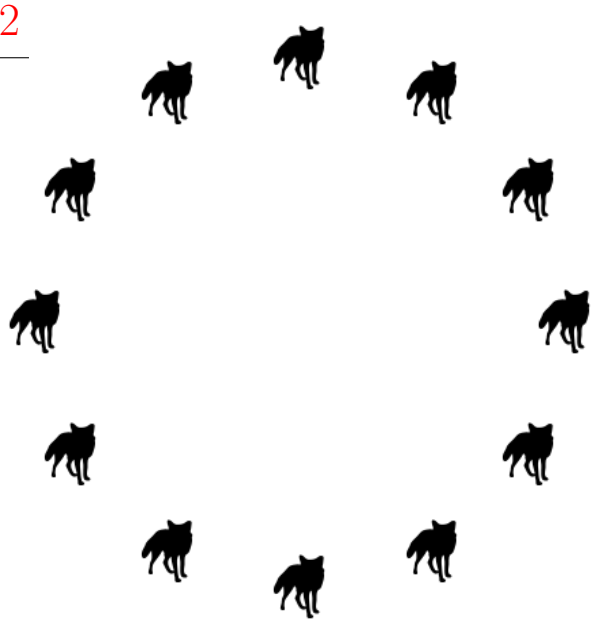

8

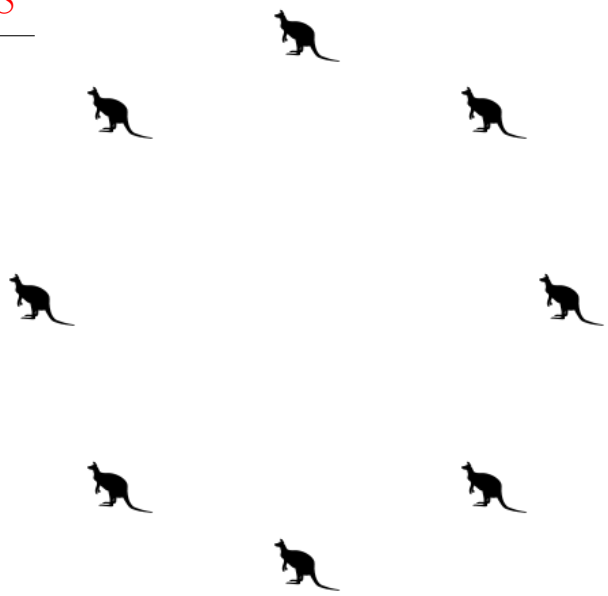

7

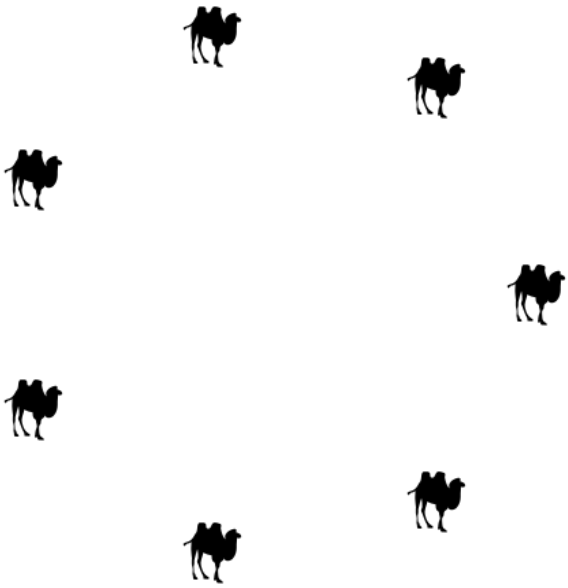

20

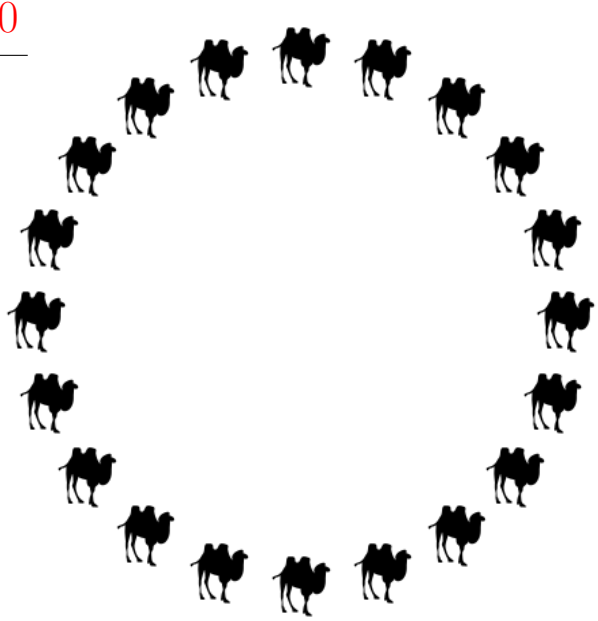