Counting Animals (C)

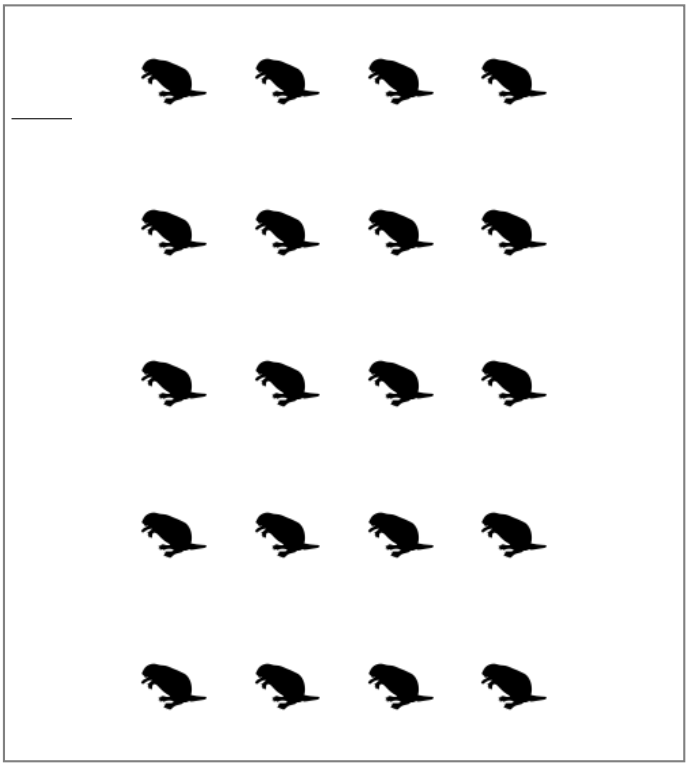

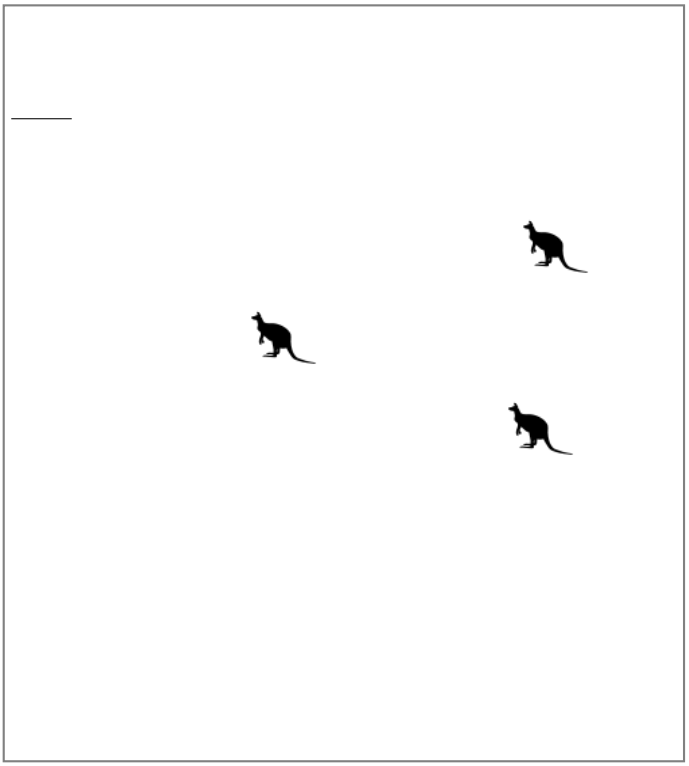

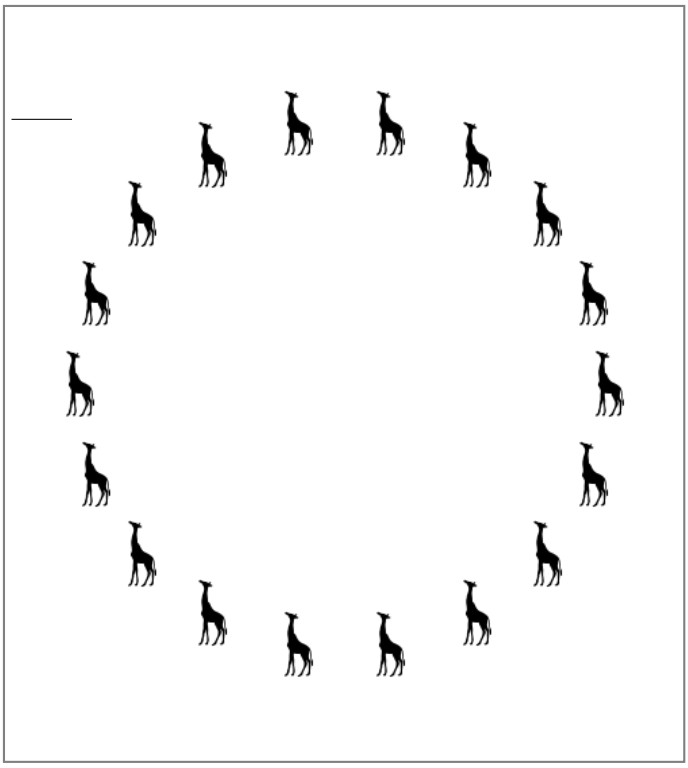

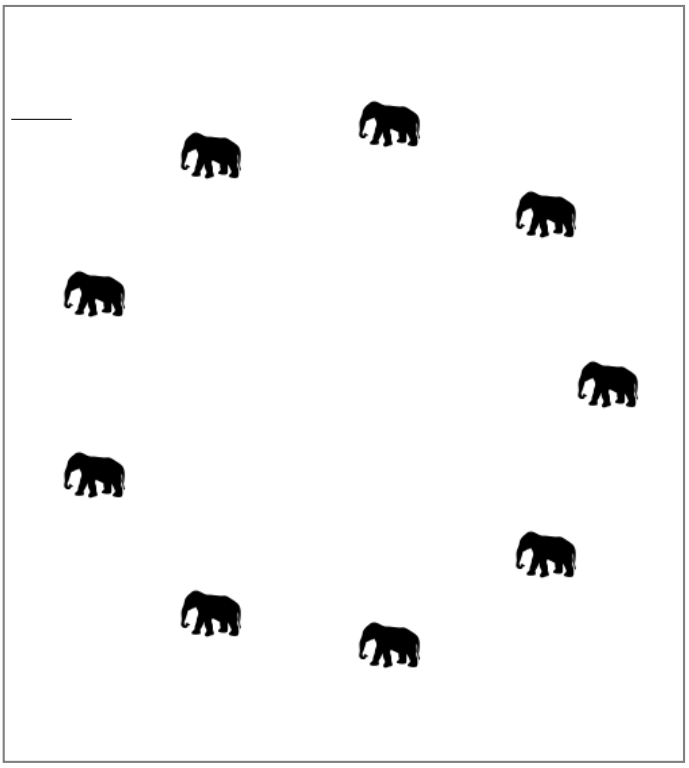

Count the number of animals in each group.

Counting Animals (C) Answers

Count the number of animals in each group.

20

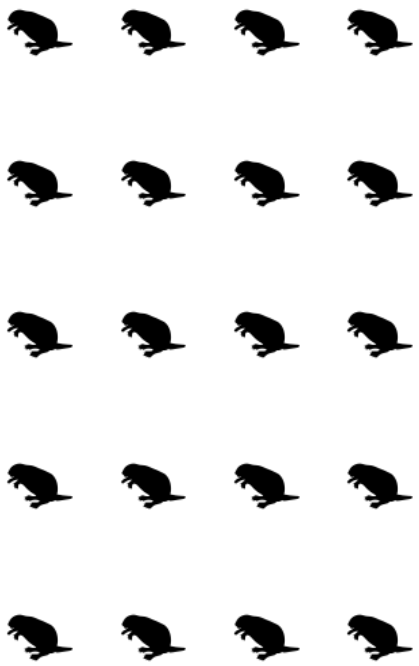

3

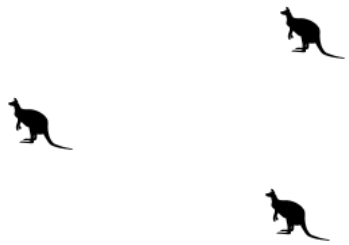

18

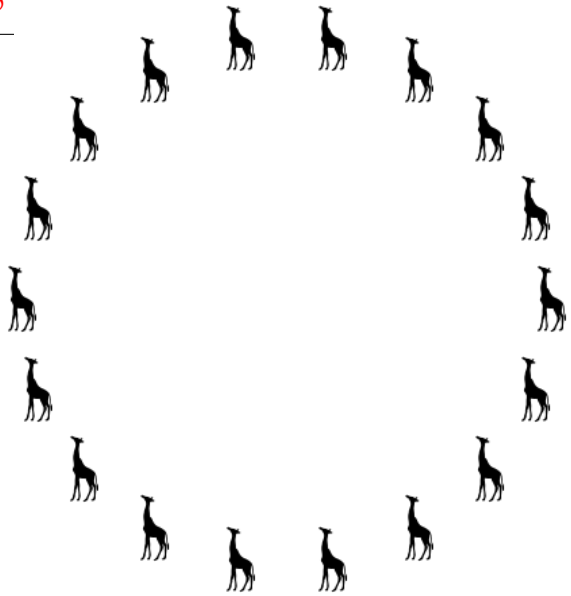

9

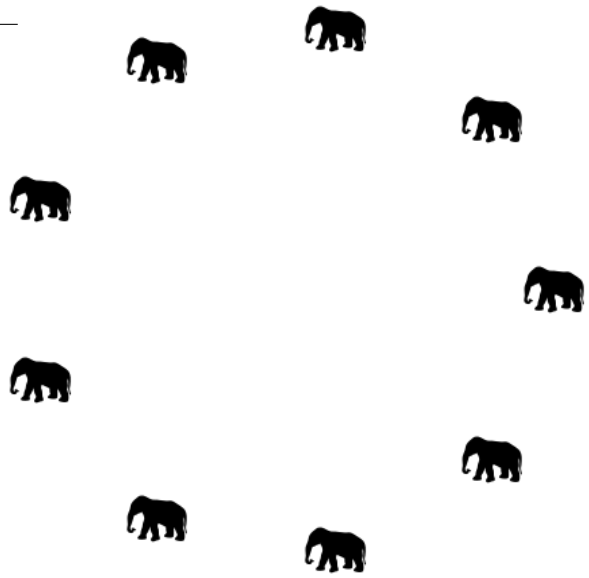