Counting Animals (F)

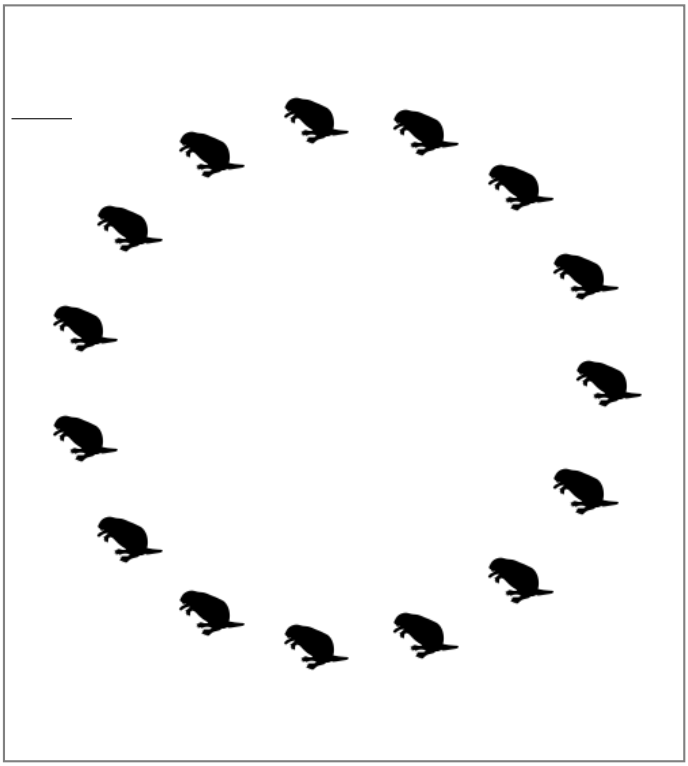

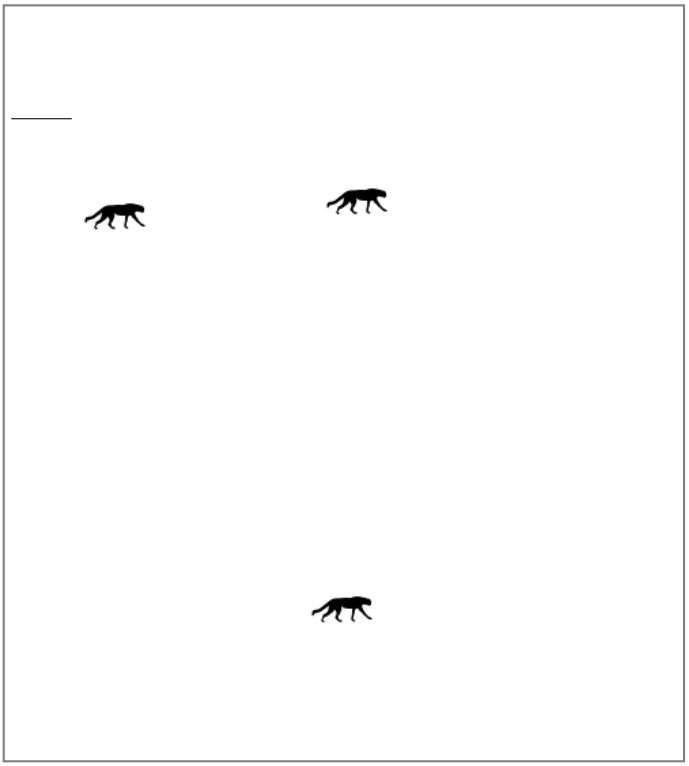

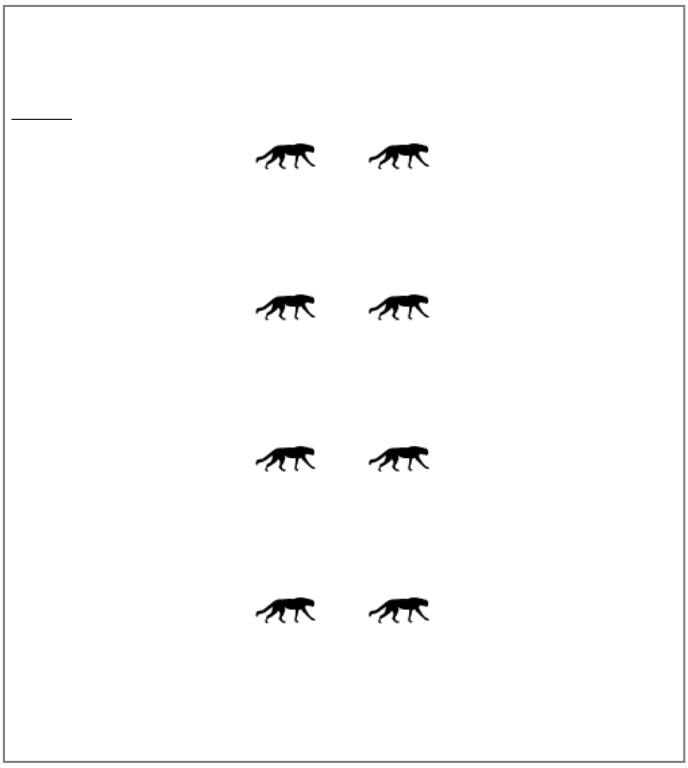

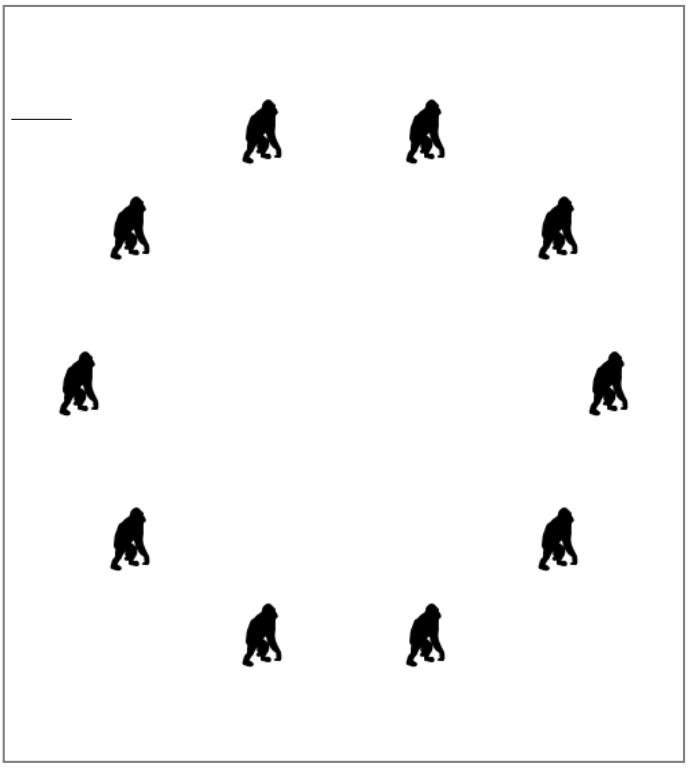

Count the number of animals in each group.

Counting Animals (F) Answers

Count the number of animals in each group.

15

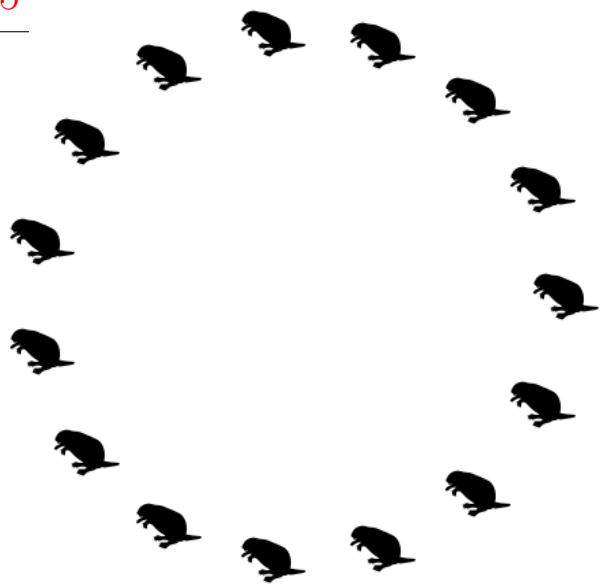

3

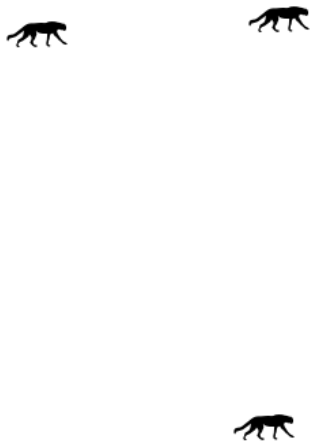

8

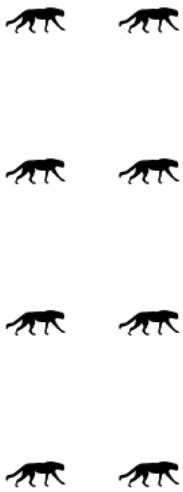

10

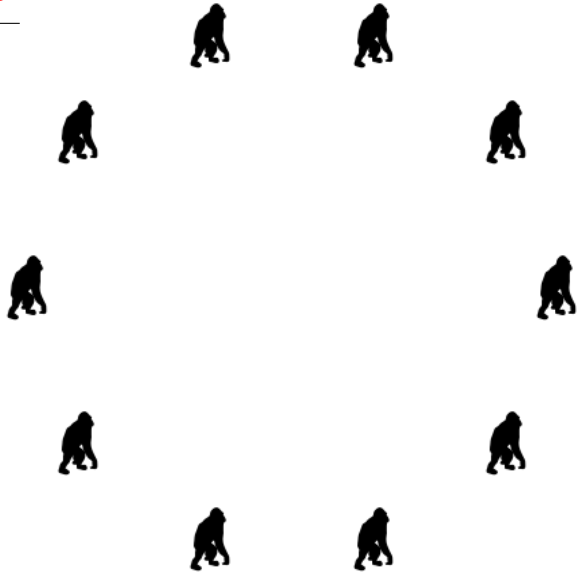