Counting Animals (G)

Count the number of animals in each group.

____

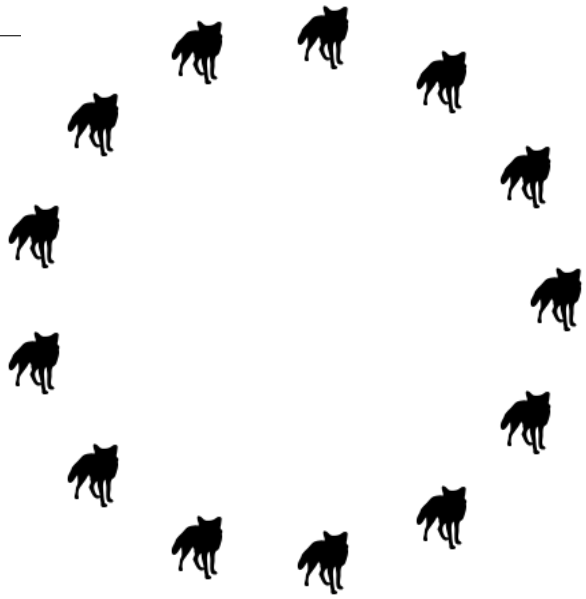

____

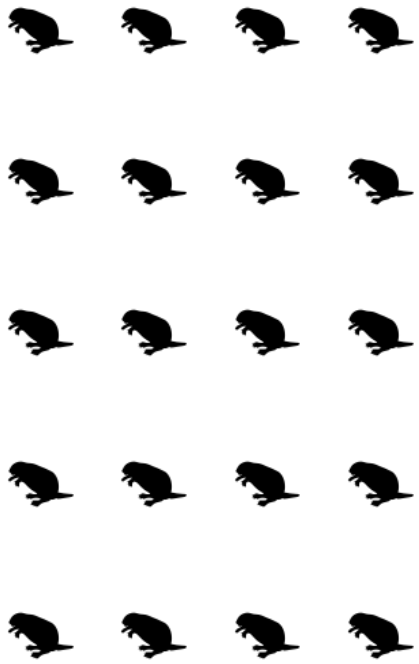

____

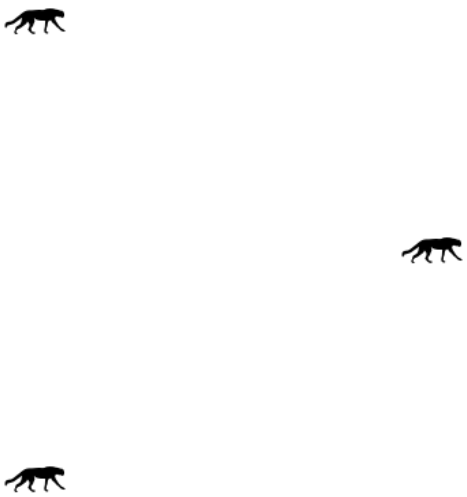

____

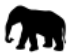

Counting Animals (G) Answers

Count the number of animals in each group.

13

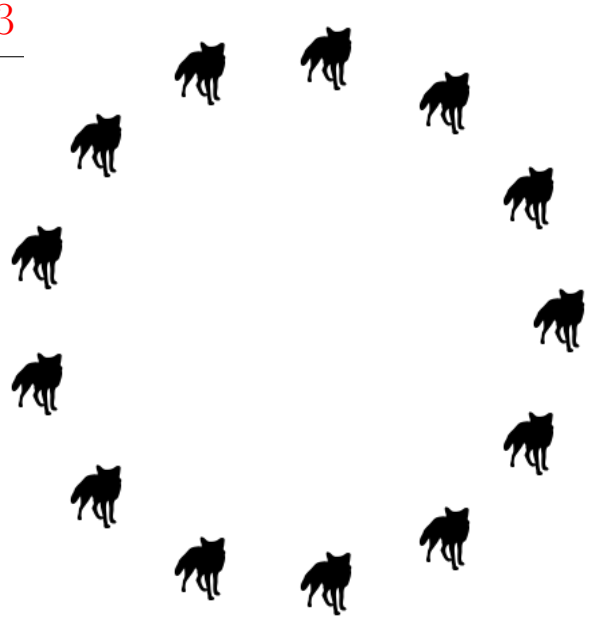

20

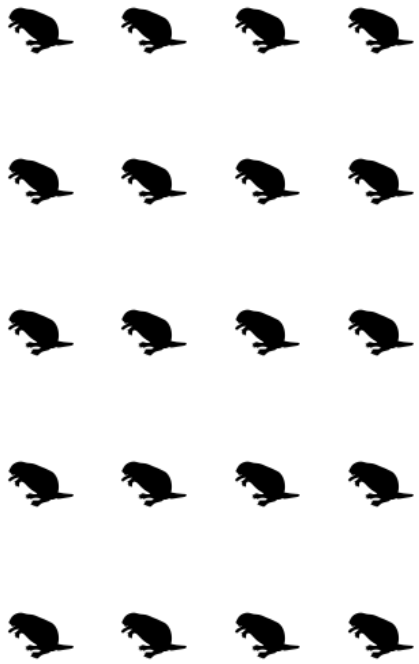

3

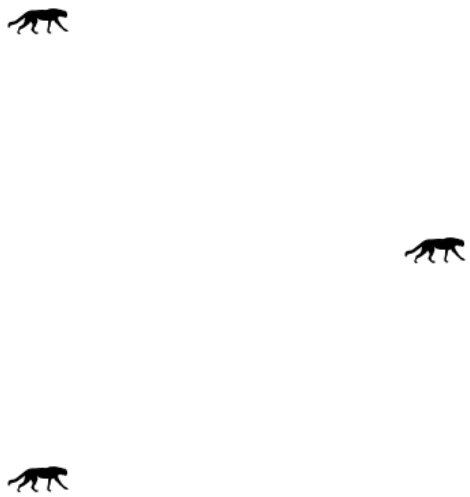

1

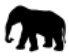