





# Counting Animals (J)

Count the number of animals in each group.




# Counting Animals (J) Answers

Count the number of animals in each group.

4



16



20



3

