Counting Animals (A)

Count the number of animals in each group.

____

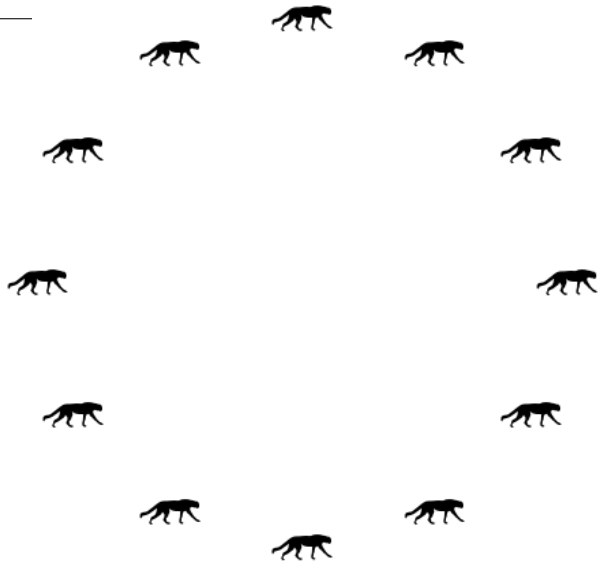

____

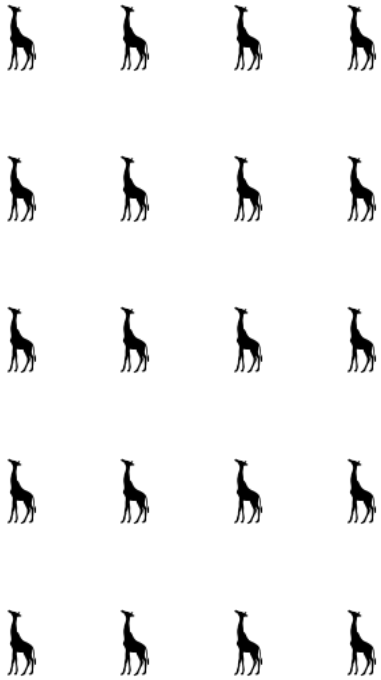

____

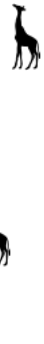

____

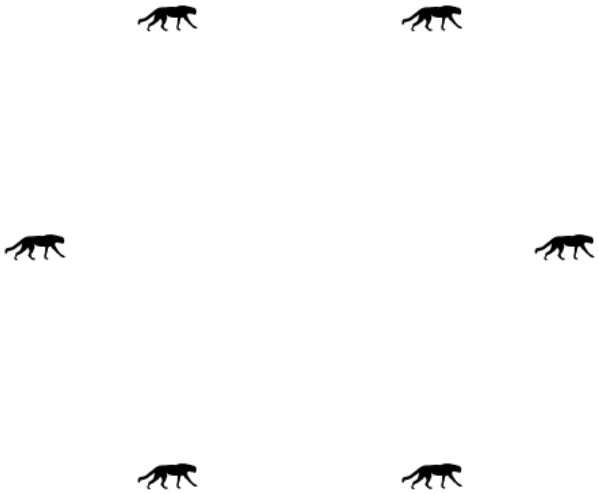

Counting Animals (A) Answers

Count the number of animals in each group.

12

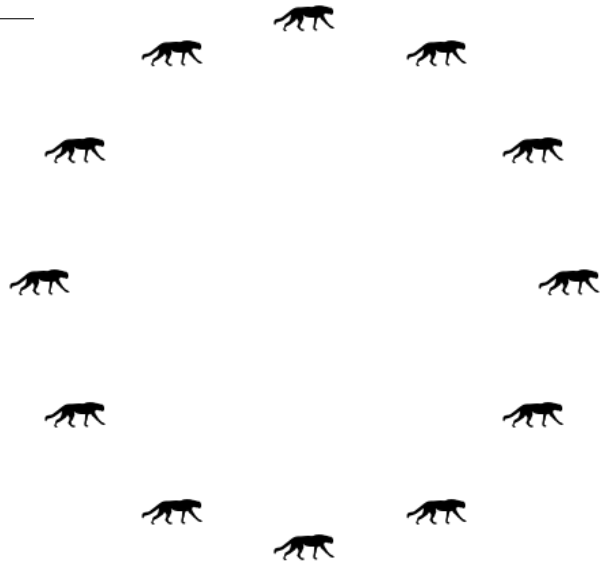

20

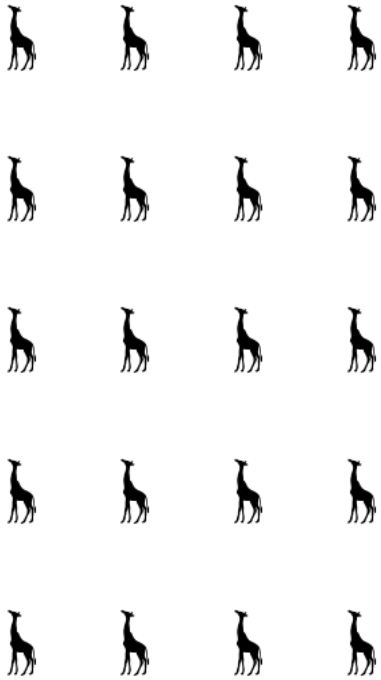

3

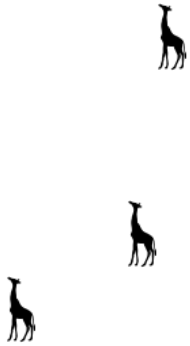

6

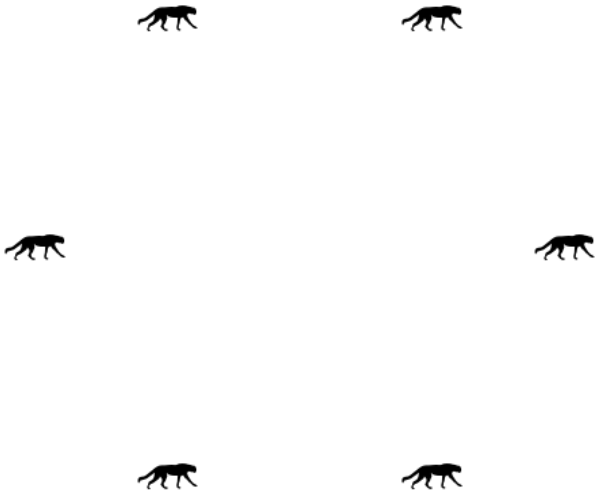

Counting Animals (B)

Count the number of animals in each group.

____

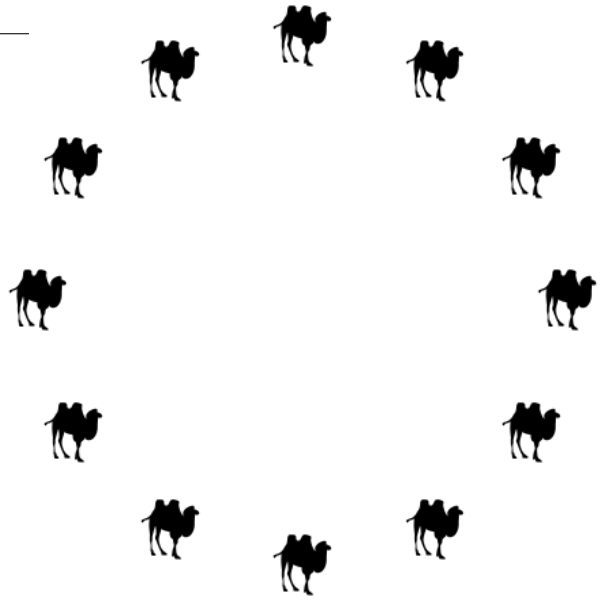

____

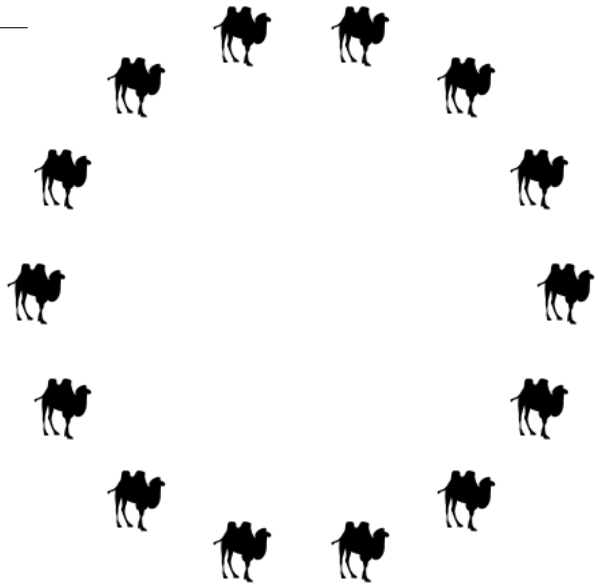

____

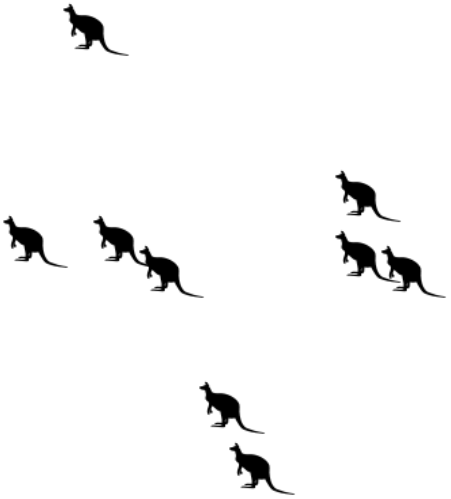

____

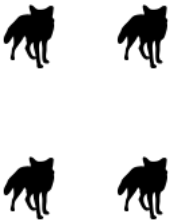

Counting Animals (B) Answers

Count the number of animals in each group.

12

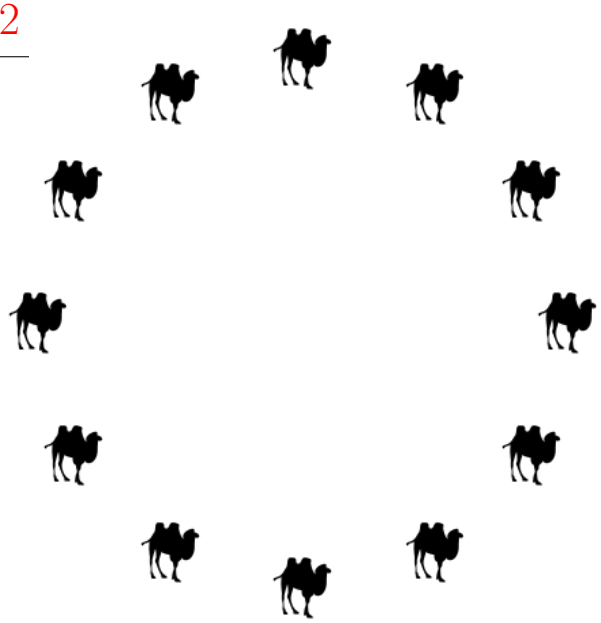

14

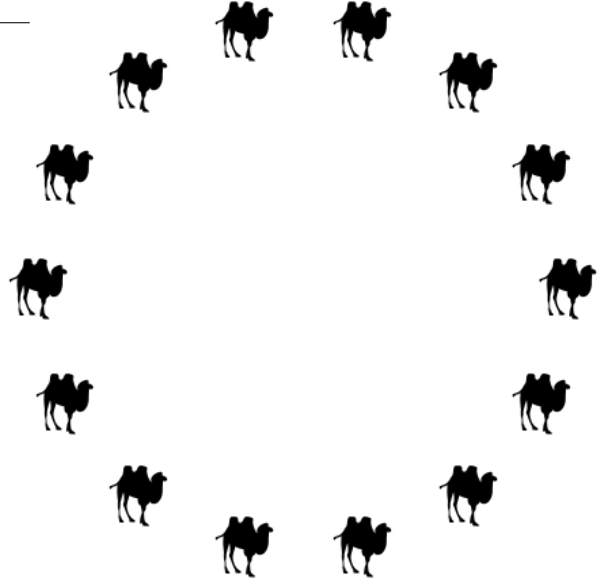

9

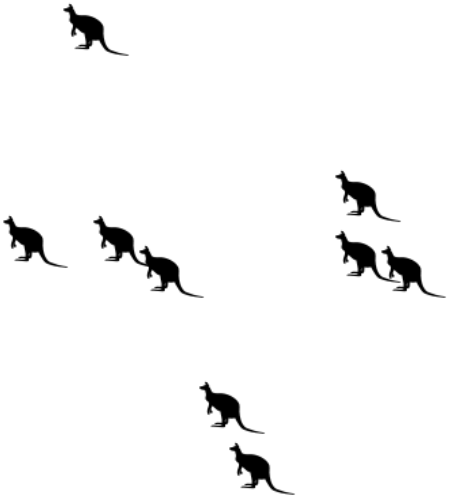

4

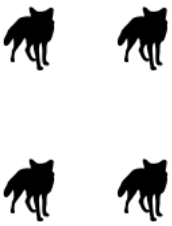

Counting Animals (C)

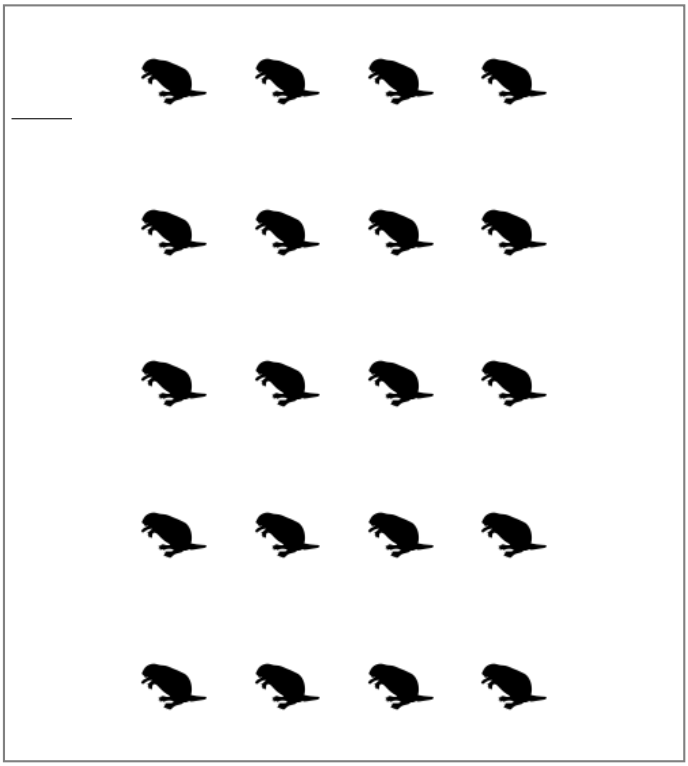

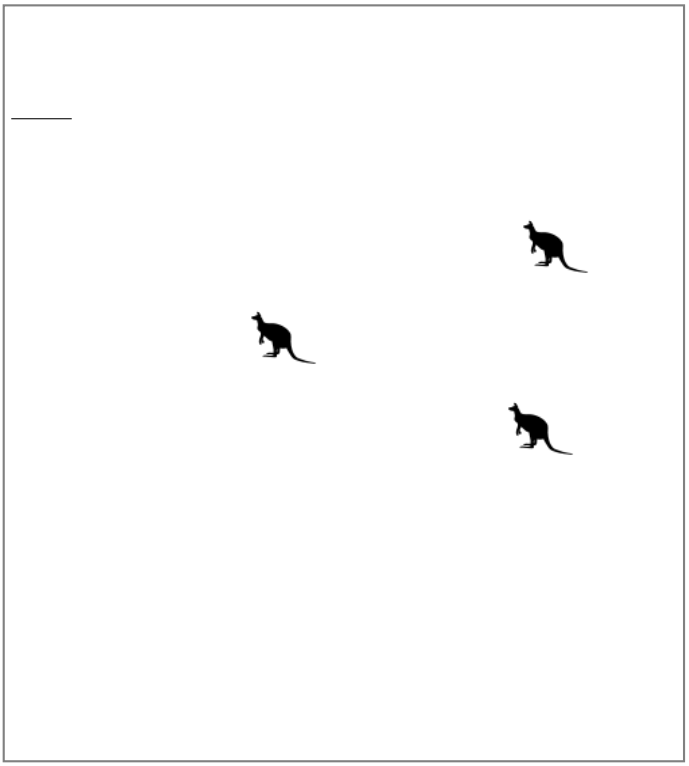

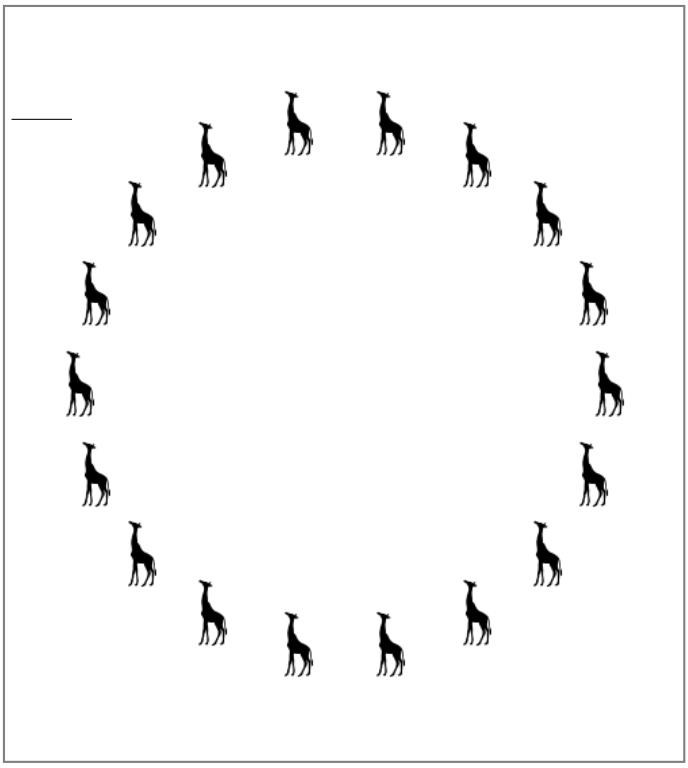

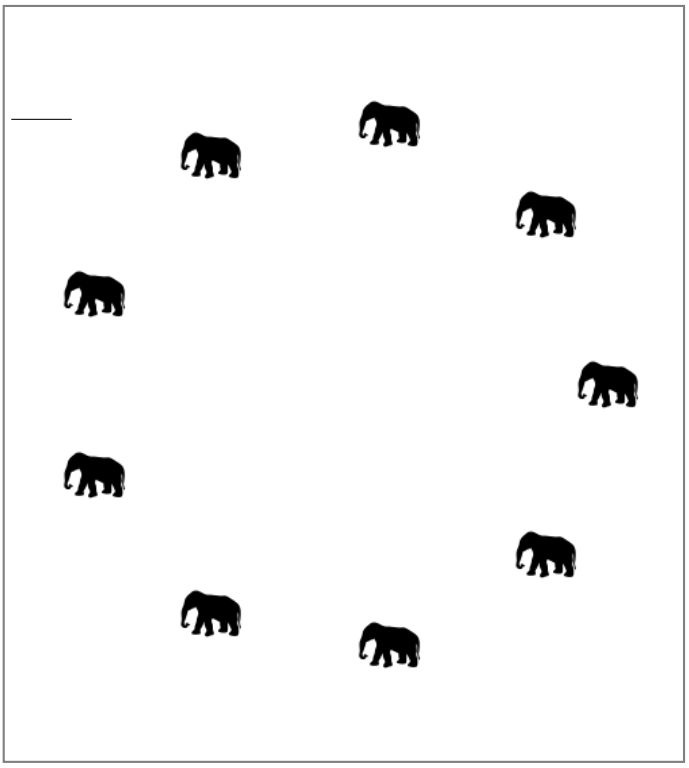

Count the number of animals in each group.

Counting Animals (C) Answers

Count the number of animals in each group.

20

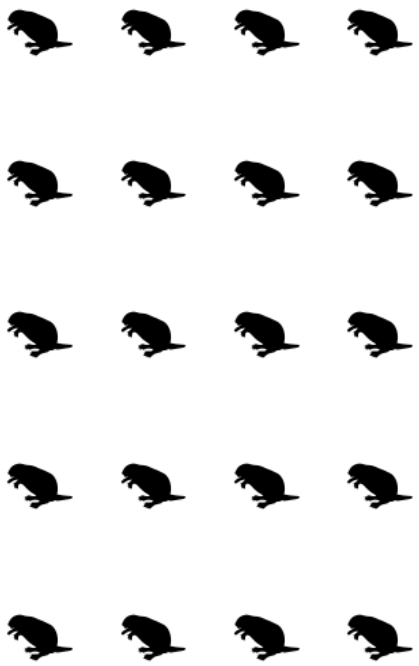

3

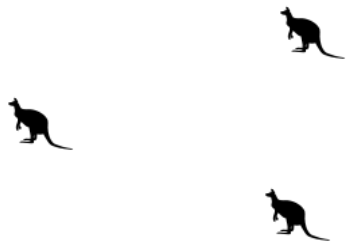

18

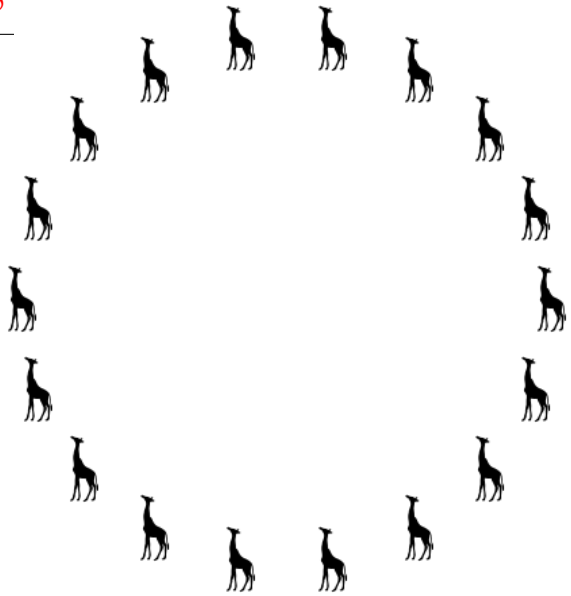

9

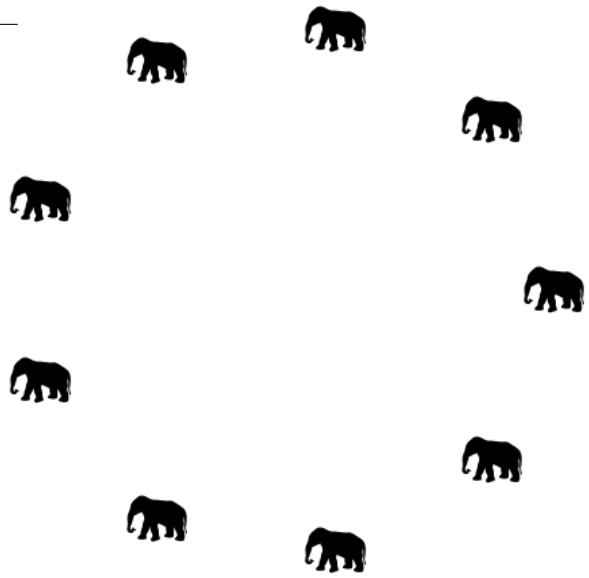

Counting Animals (D)

Count the number of animals in each group.

____

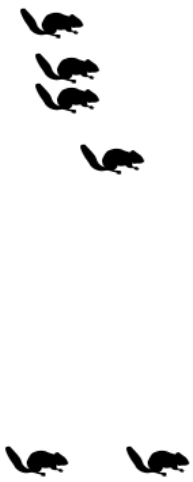

____

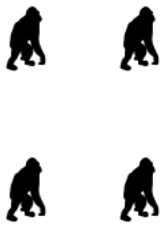

____

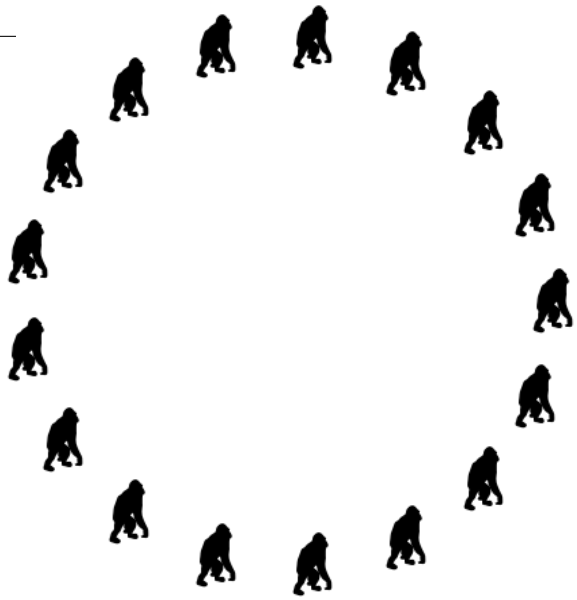

____

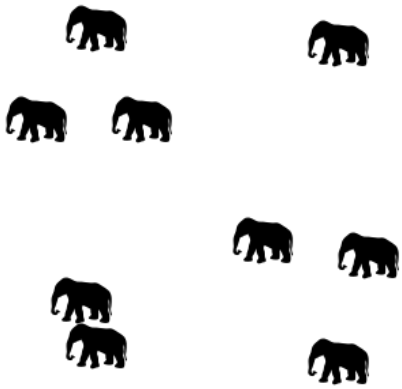

Counting Animals (D) Answers

Count the number of animals in each group.

6

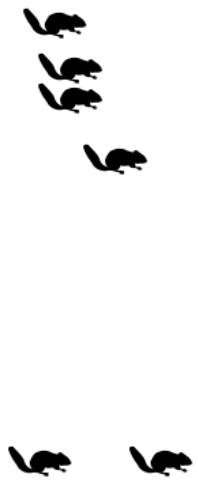

4

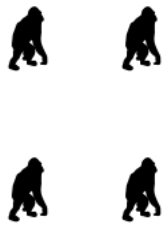

17

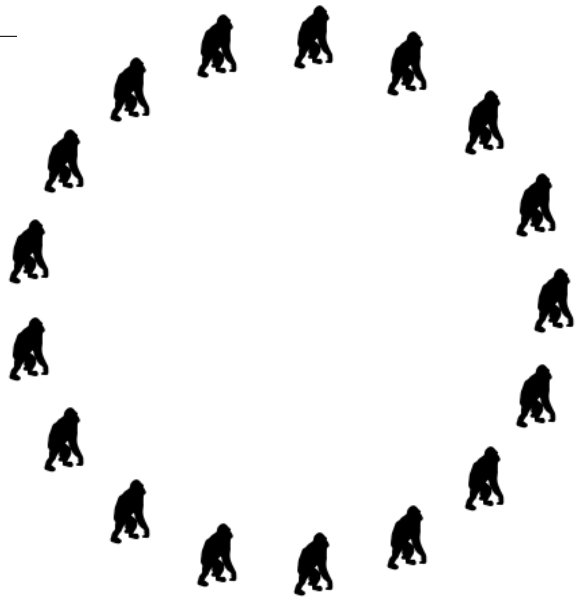

9

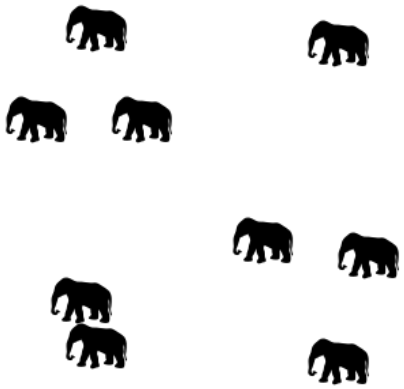

Counting Animals (E)

Count the number of animals in each group.

____

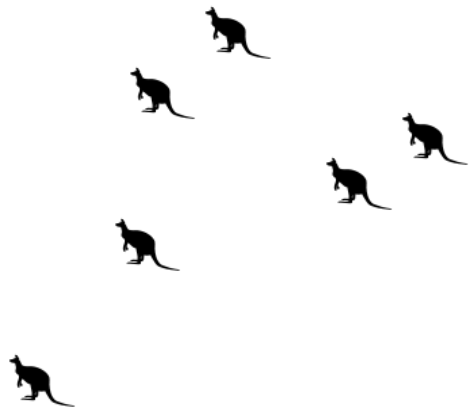

____

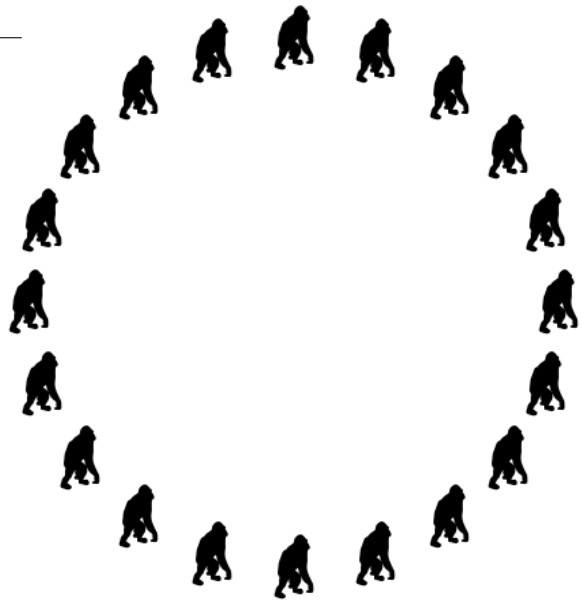

____

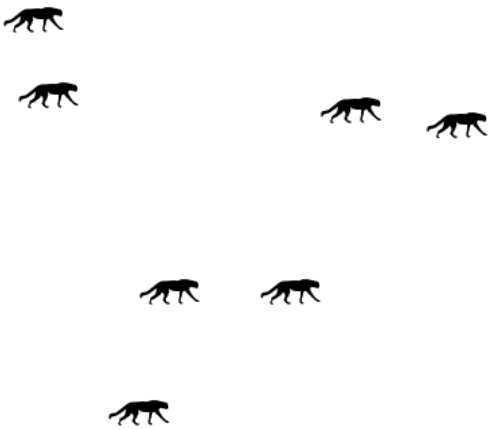

____

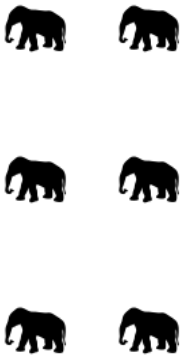

Counting Animals (E) Answers

Count the number of animals in each group.

6

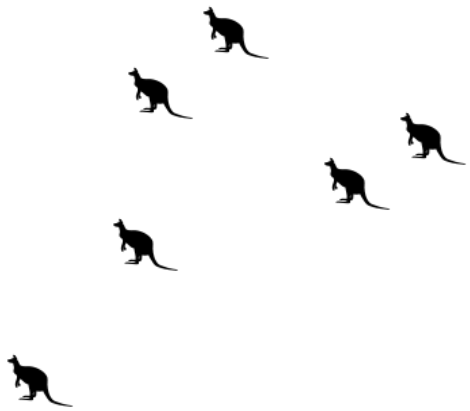

20

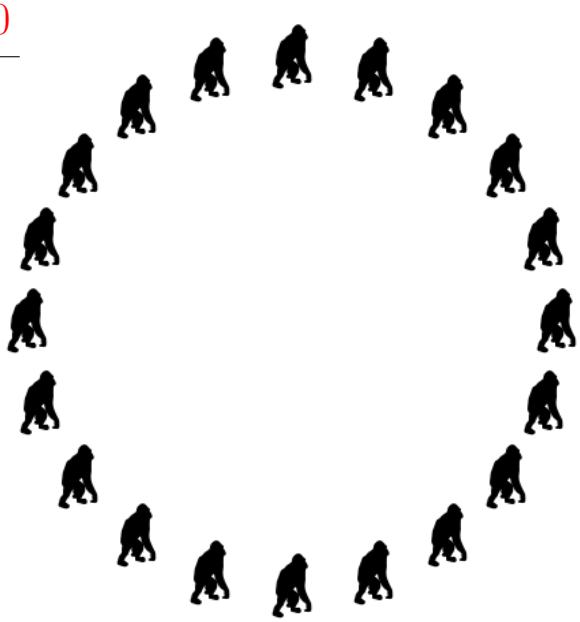

7

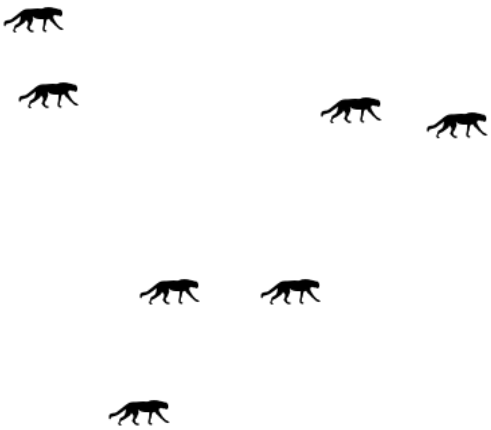

6

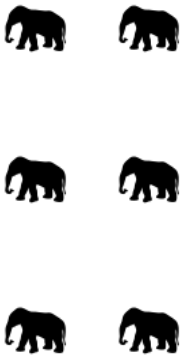

Counting Animals (F)

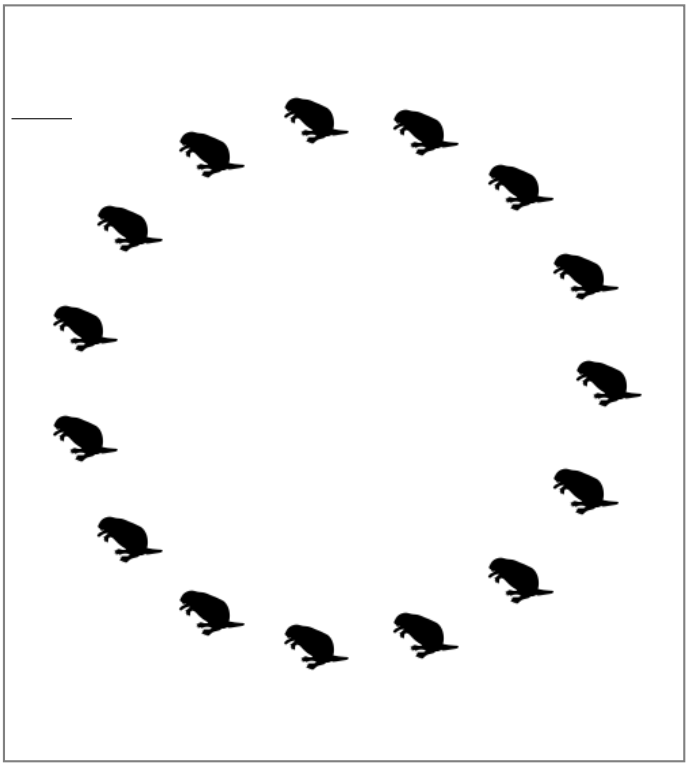

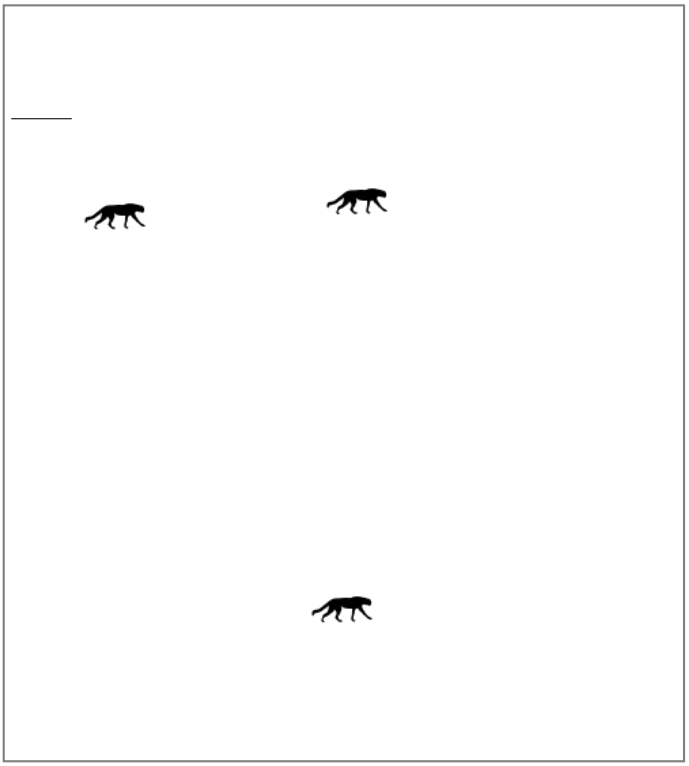

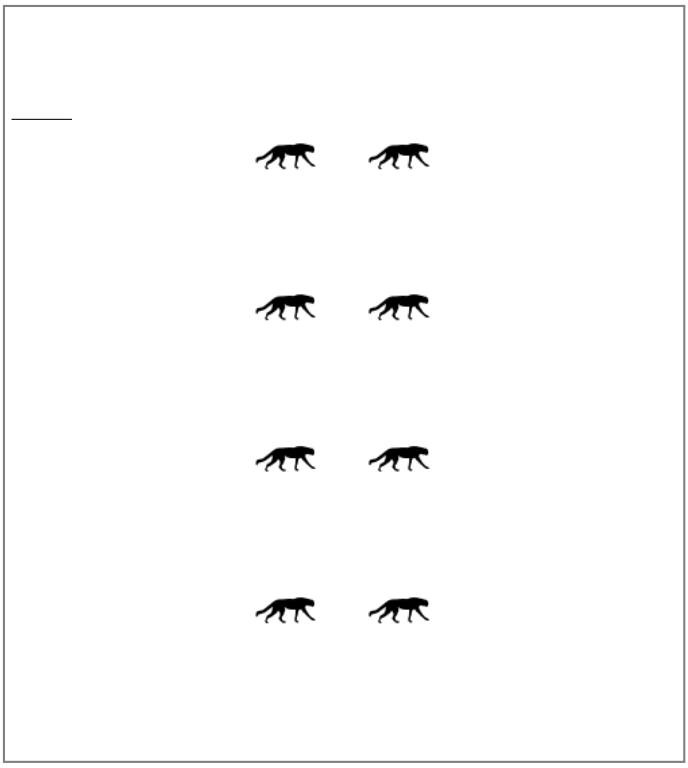

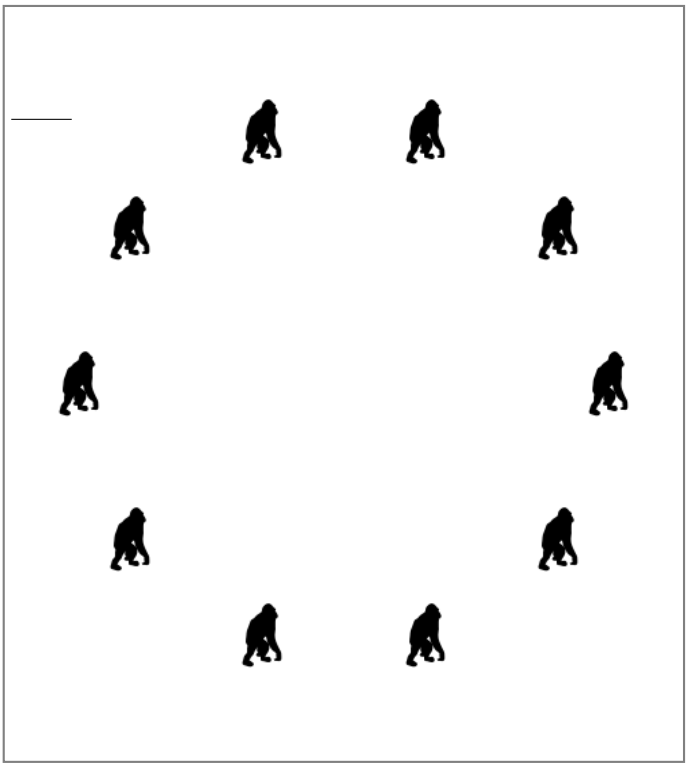

Count the number of animals in each group.

Counting Animals (F) Answers

Count the number of animals in each group.

15

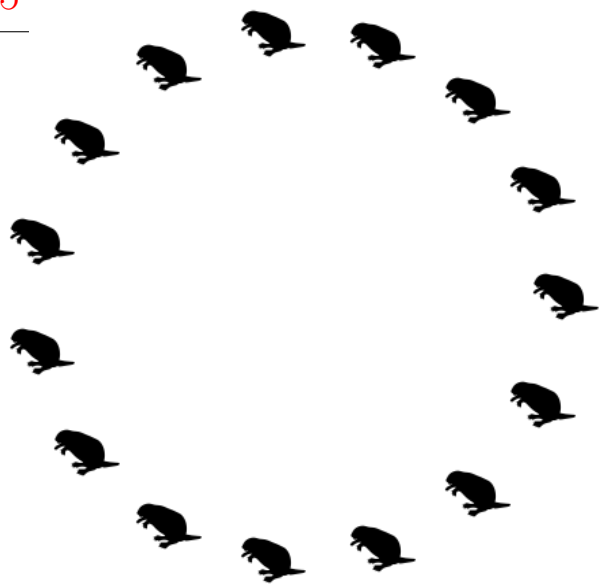

3

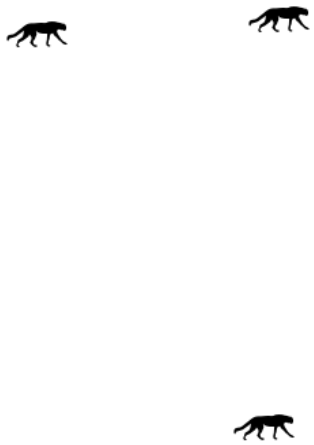

8

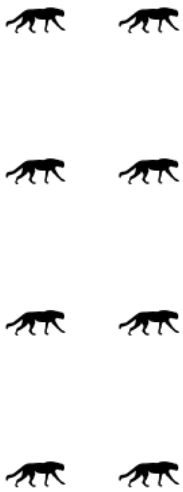

10

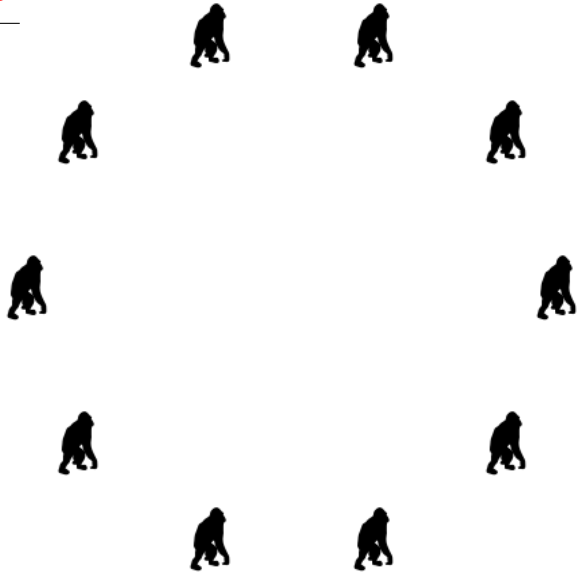

Counting Animals (G)

Count the number of animals in each group.

____

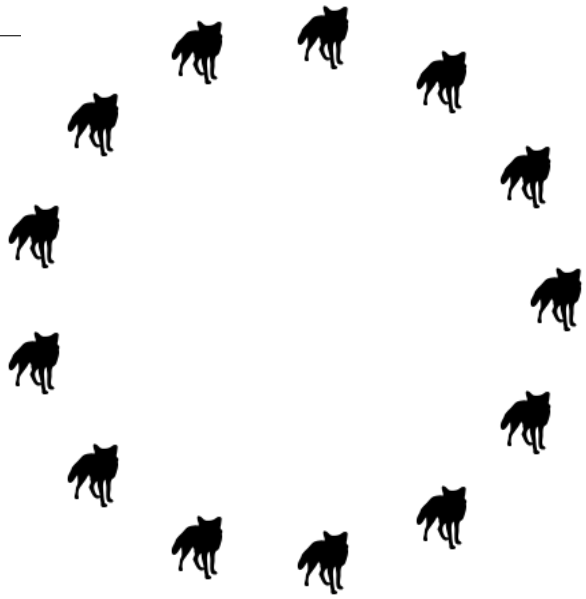

____

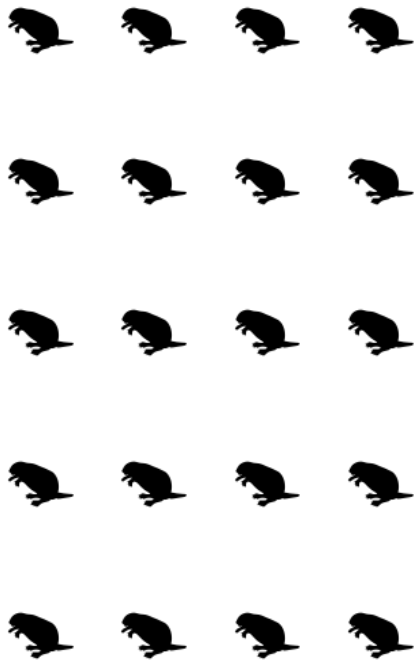

____

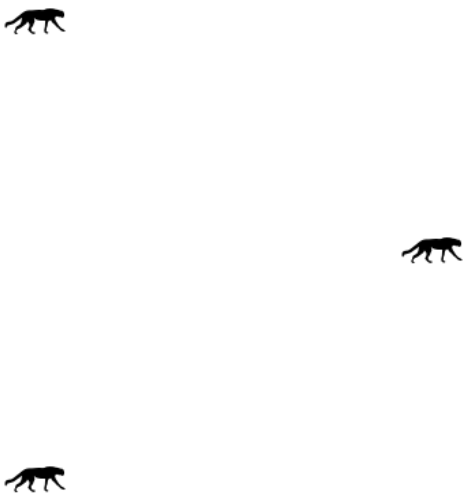

____

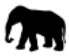

Counting Animals (G) Answers

Count the number of animals in each group.

13

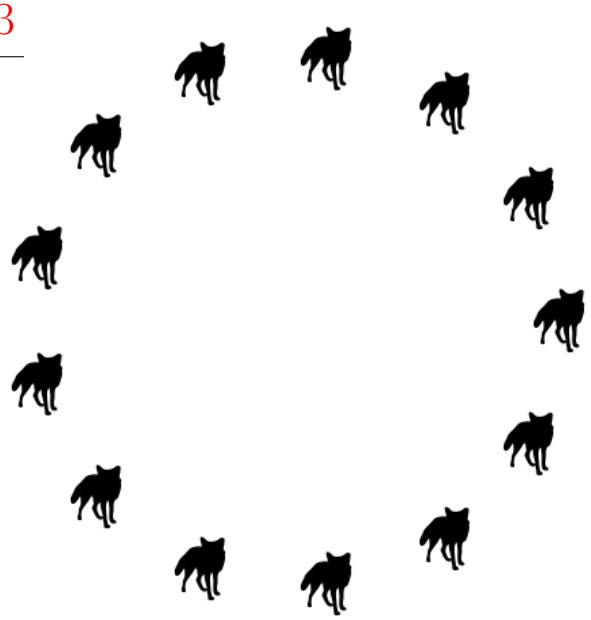

20

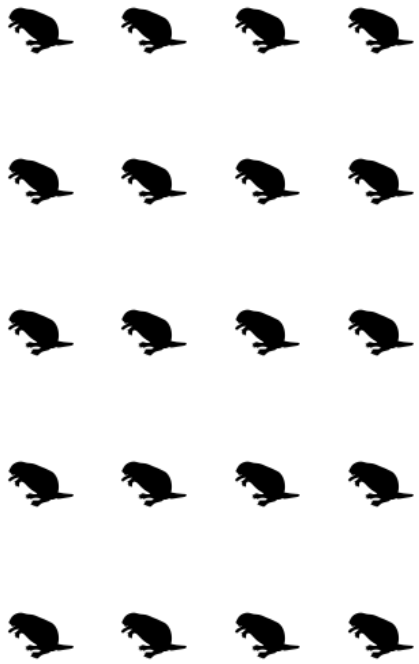

3

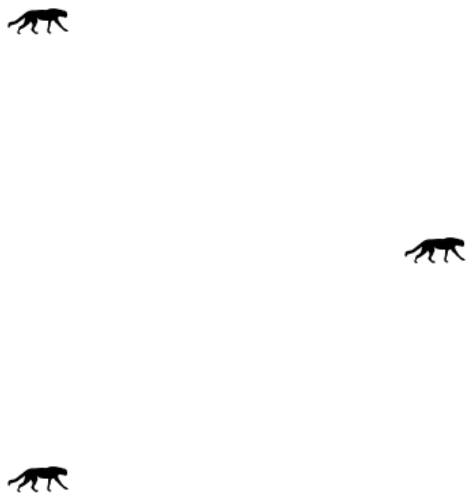

1

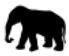

Counting Animals (H)

Count the number of animals in each group.

____

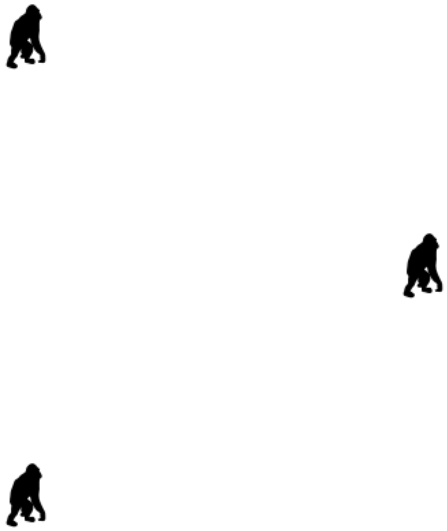

____

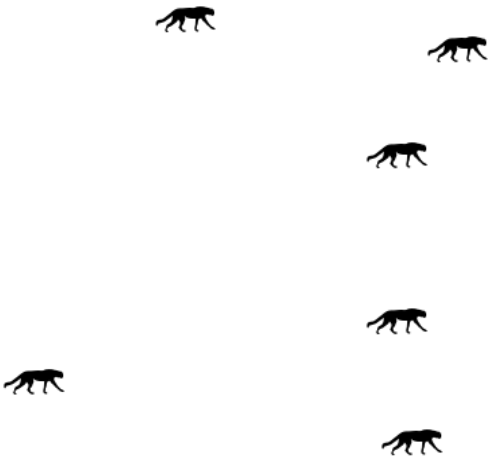

____

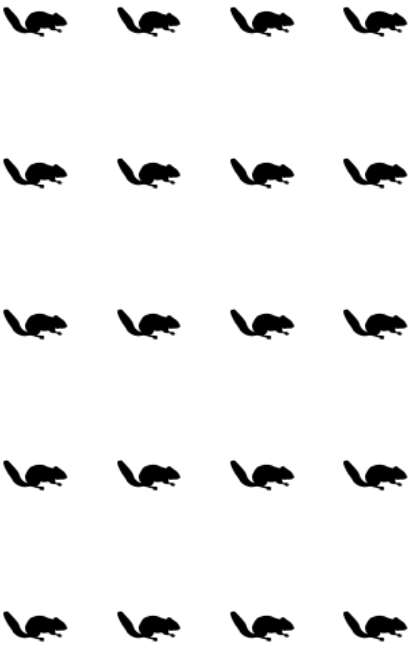

____

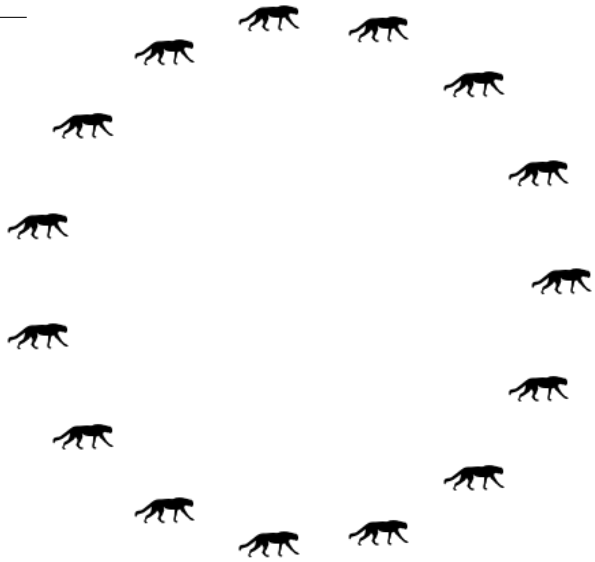

Counting Animals (H) Answers

Count the number of animals in each group.

3

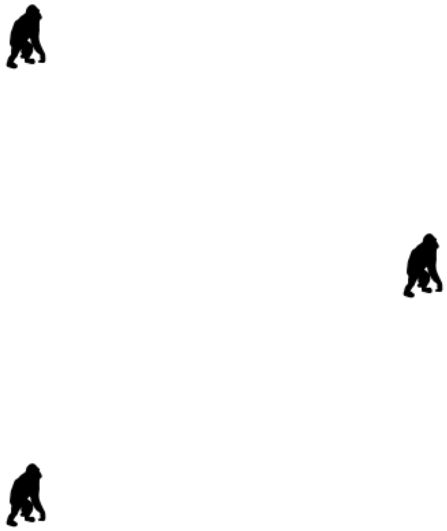

6

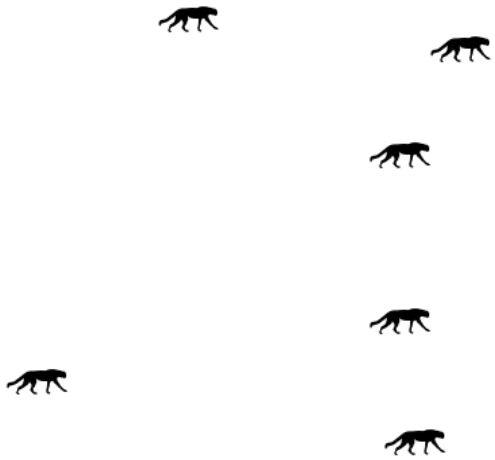

20

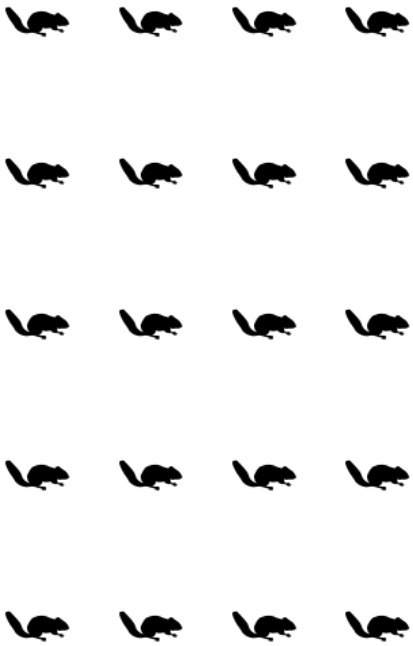

15

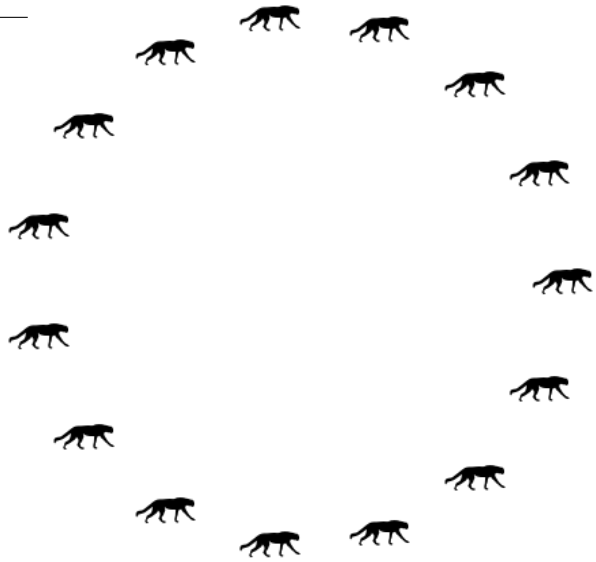

Counting Animals (I)

Count the number of animals in each group.

____

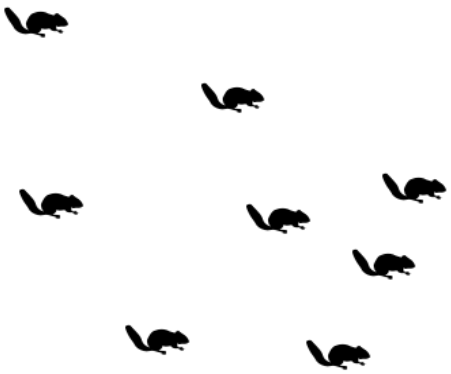

____

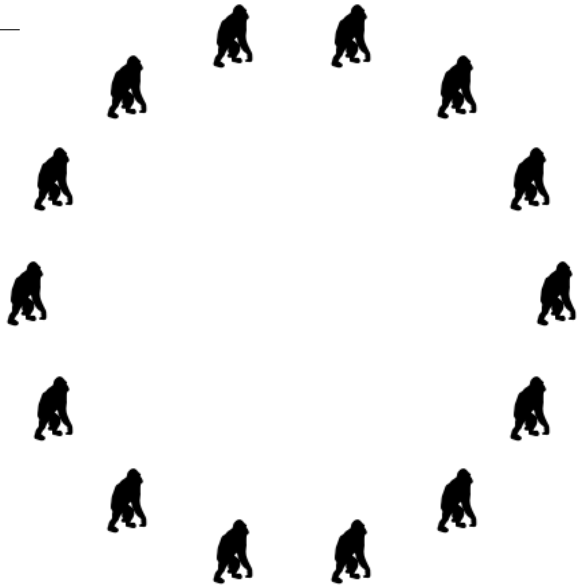

____

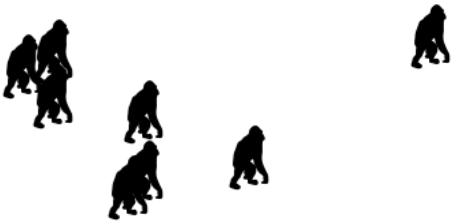

____

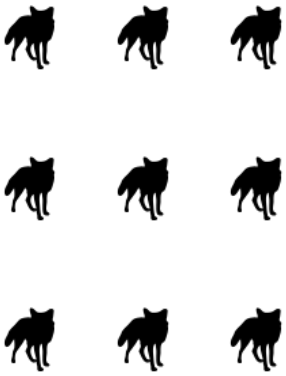

Counting Animals (I) Answers

Count the number of animals in each group.

8

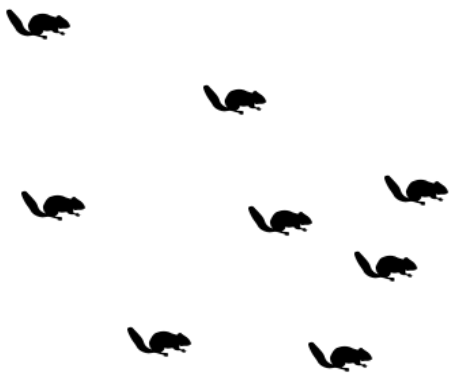

14

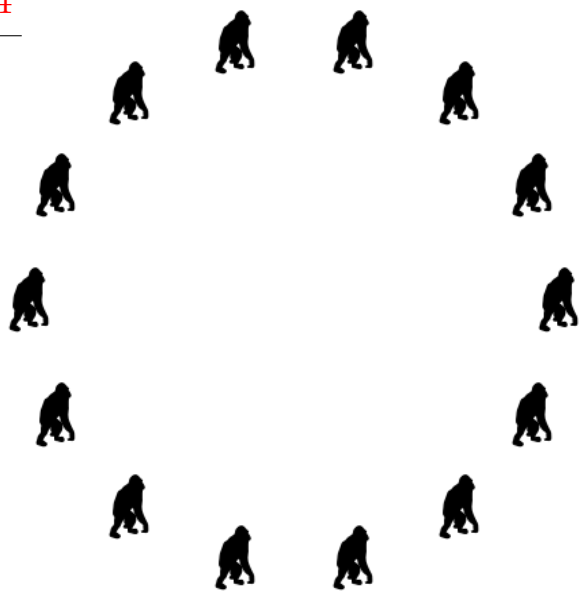

10

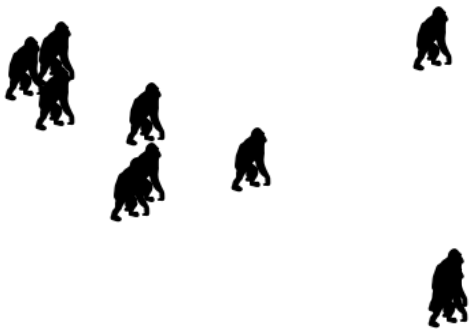

9

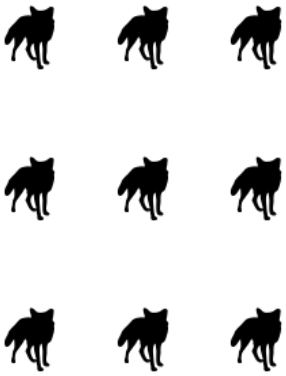

Counting Animals (J)

Count the number of animals in each group.

____

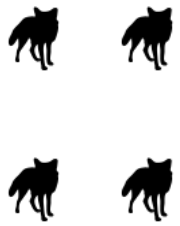

____

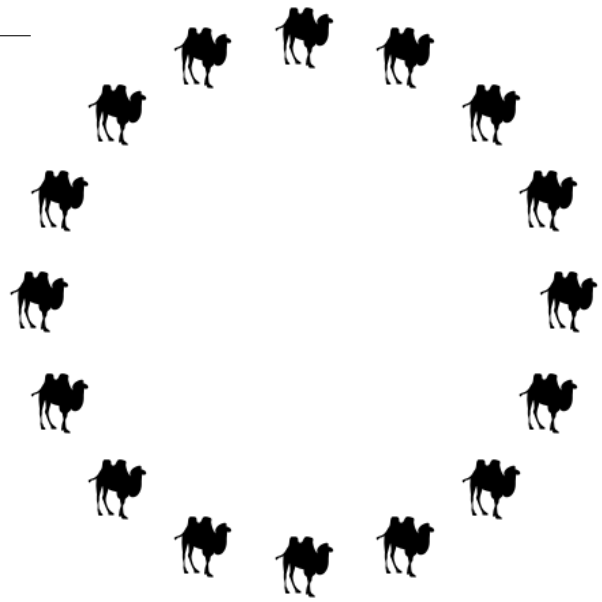

____

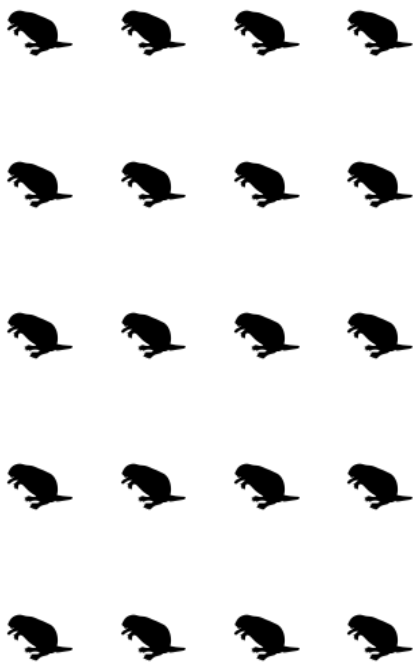

____

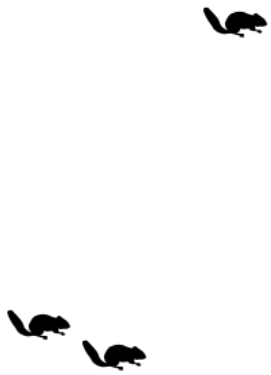

Counting Animals (J) Answers

Count the number of animals in each group.

4

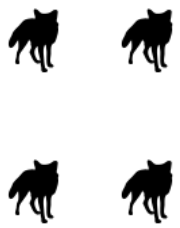

16

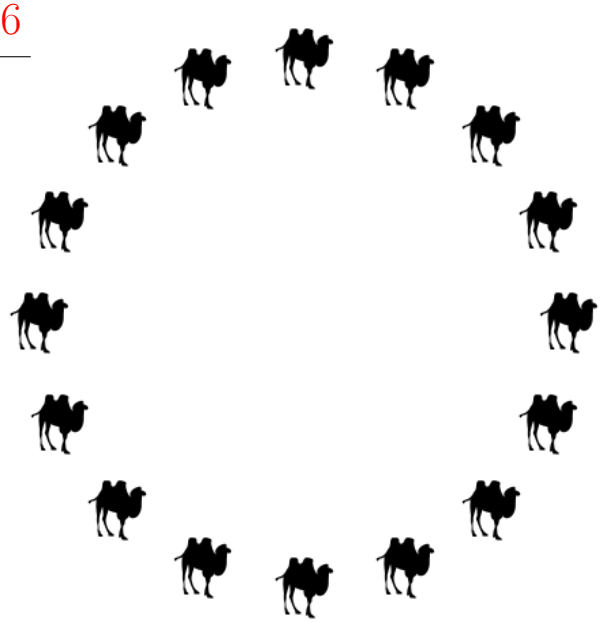

20

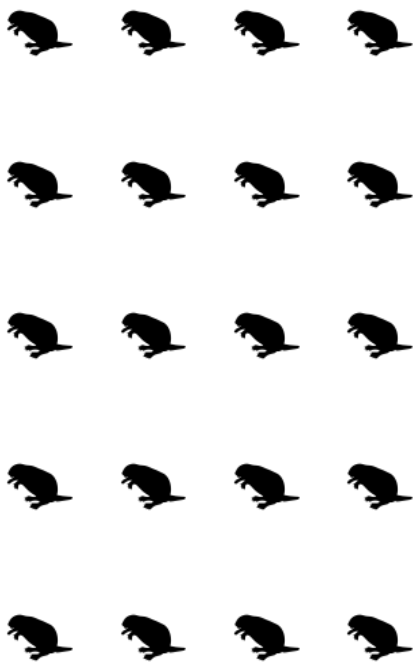

3

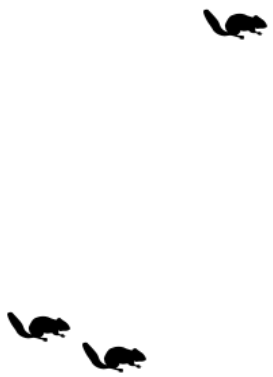