Counting Animals (B)

Count the number of animals in each group.

____

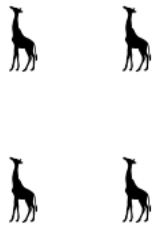

____

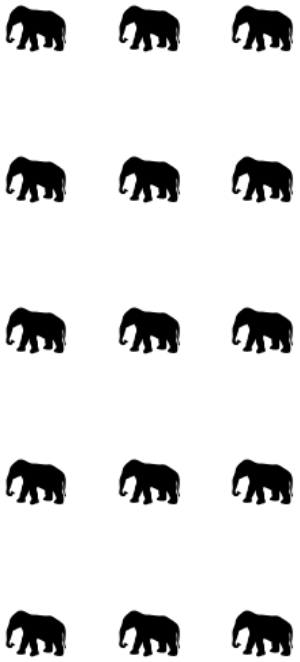

____

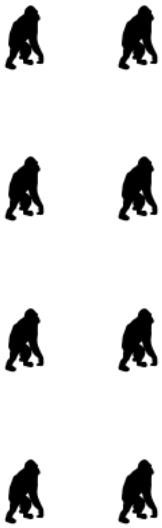

____

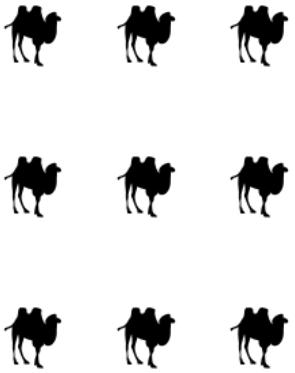

Counting Animals (B) Answers

Count the number of animals in each group.

4

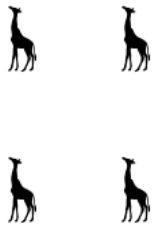

15

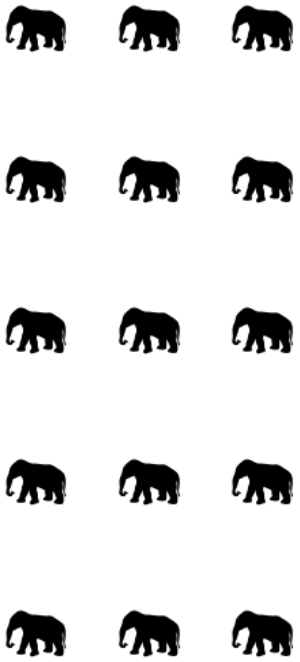

8

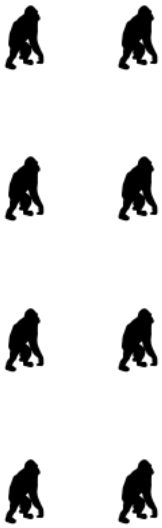

9

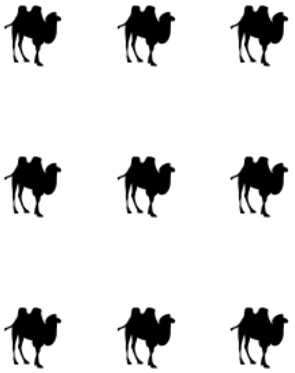