# Counting Animals (G)

Count the number of animals in each group.

____

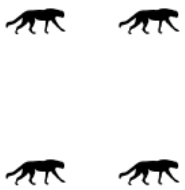

____

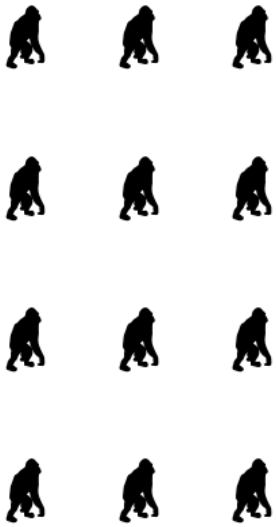

____

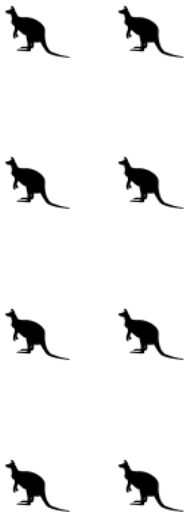

____

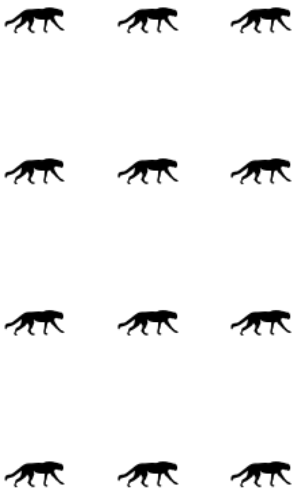

# Counting Animals (G) Answers

Count the number of animals in each group.

4

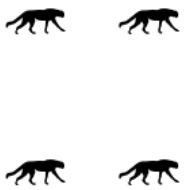

12

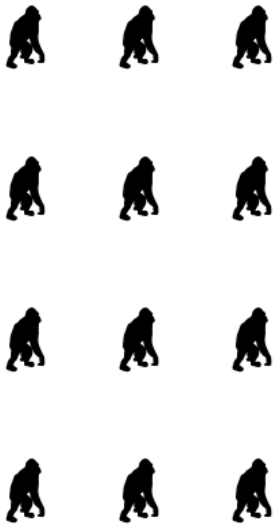

8

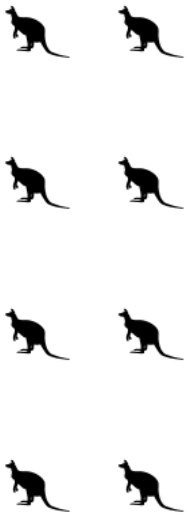

12

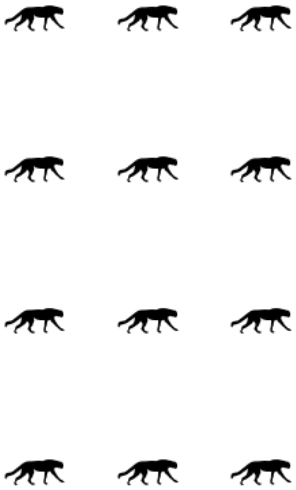