



Counting Animals (I)


Count the number of animals in each group.




A group of 12 mice arranged in a 4x3 grid. There are 4 rows and 3 columns of mice.



A group of 16 camels arranged in a 4x4 grid. There are 4 rows and 4 columns of camels.



A group of 12 monkeys arranged in a 4x3 grid. There are 4 rows and 3 columns of monkeys.



A group of 20 giraffes arranged in a 5x4 grid. There are 5 rows and 4 columns of giraffes.


Counting Animals (I) Answers

Count the number of animals in each group.


12



16



12



20

